PENSAMIENTO MATEMÁTICO

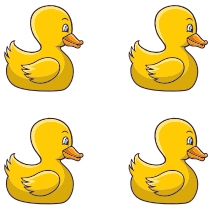

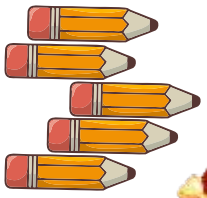

3 Y 4 AÑOS

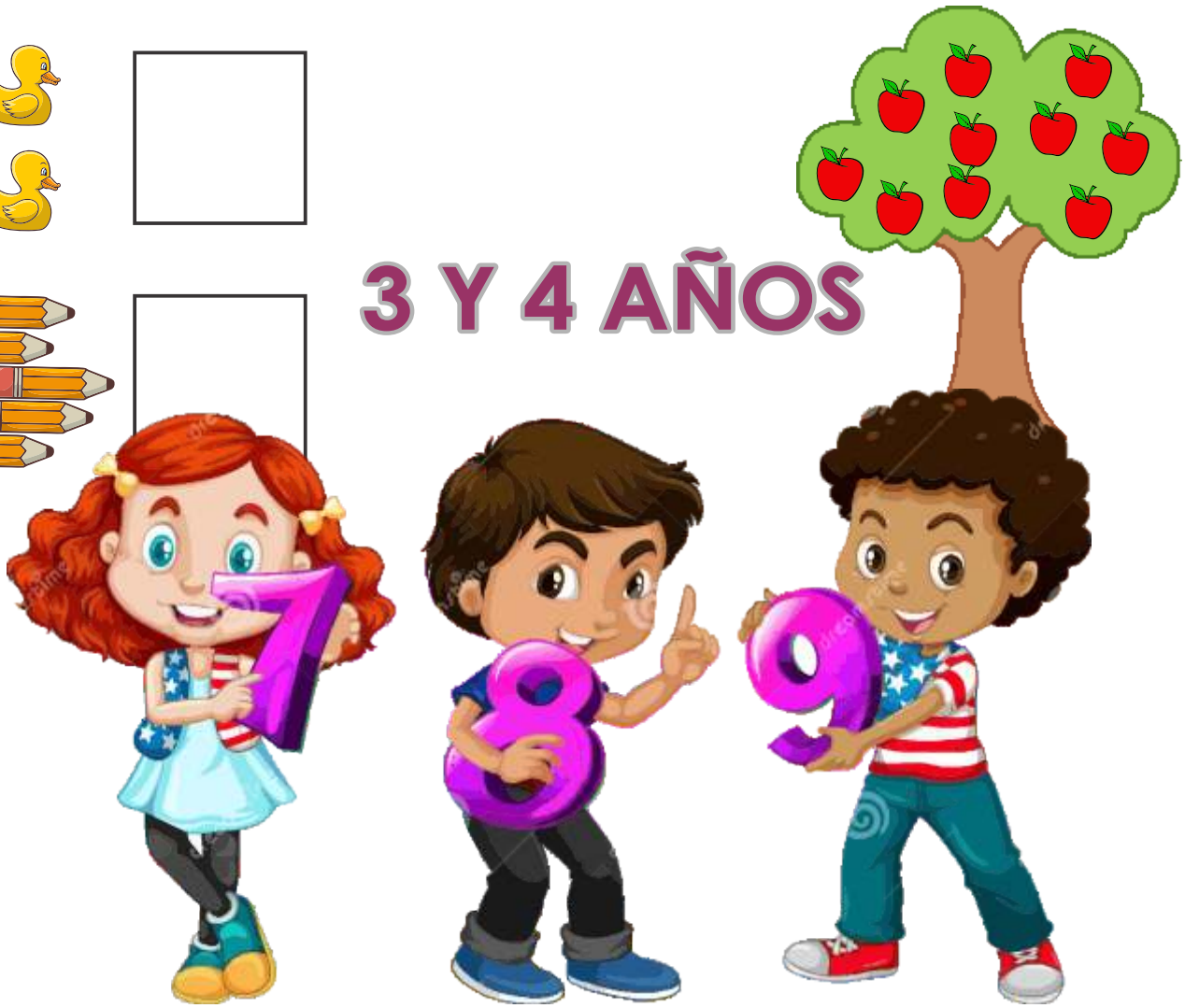

Escuela:_____

Nombre del alumno(a):_____

Grado:_____Grupo:_____

Manualidades Educativas

www.manualidadeseducativas.com

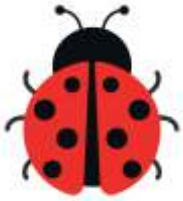

1

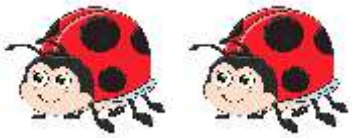

5

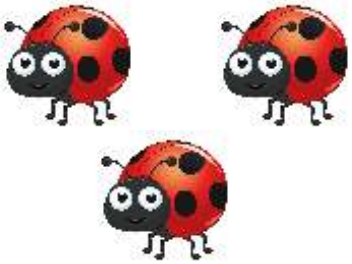

2

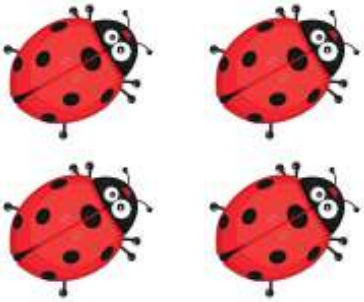

4

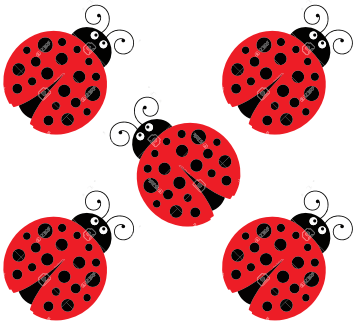

3

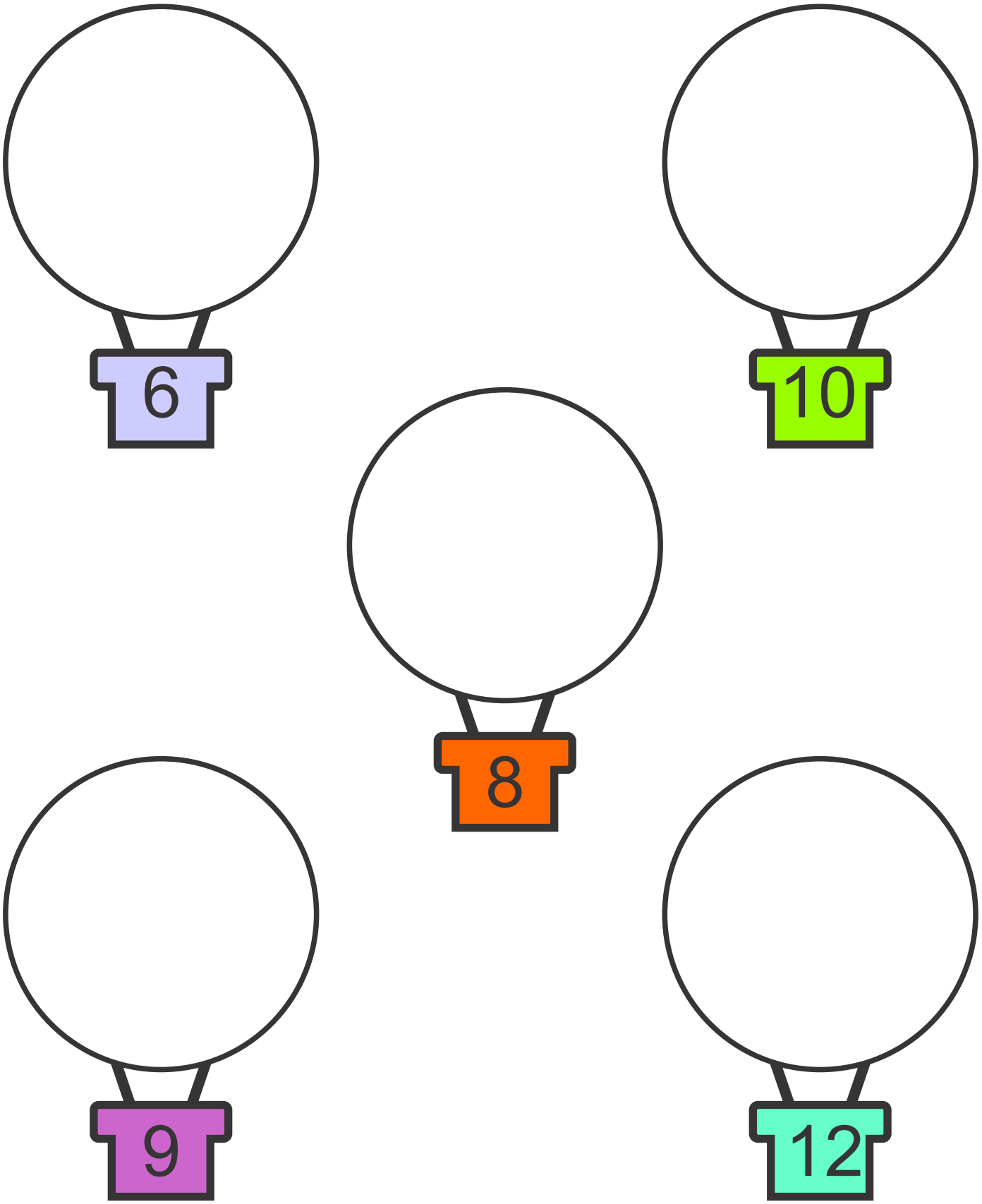

Manualidades Educativas
www.manualidadeseducativas.com

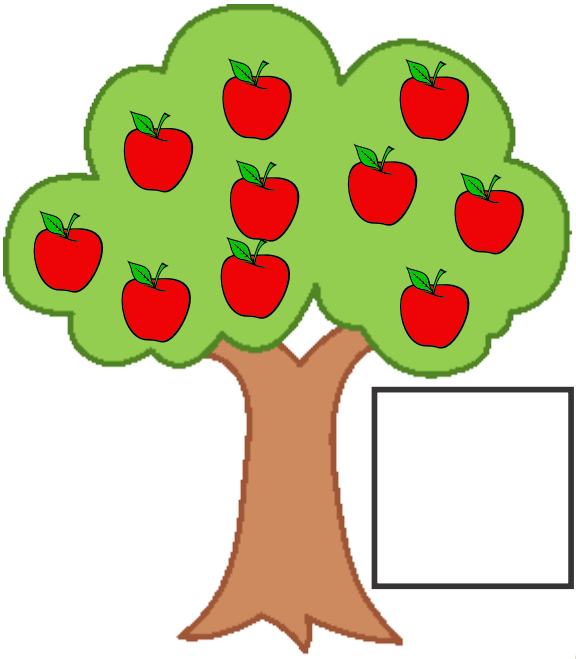

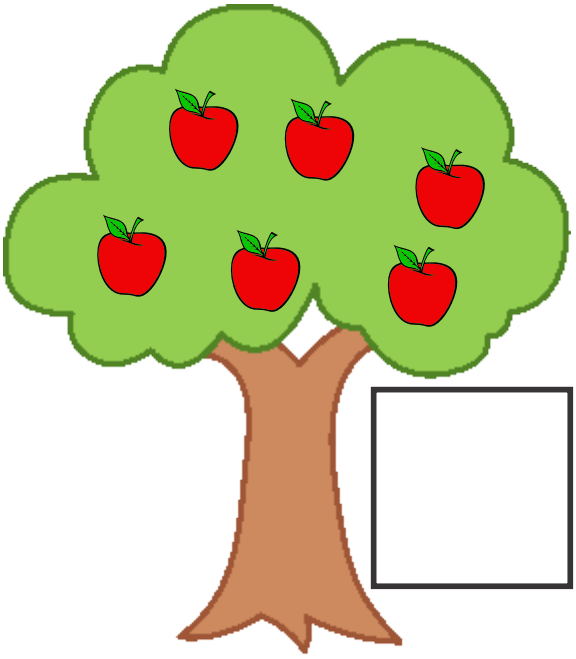

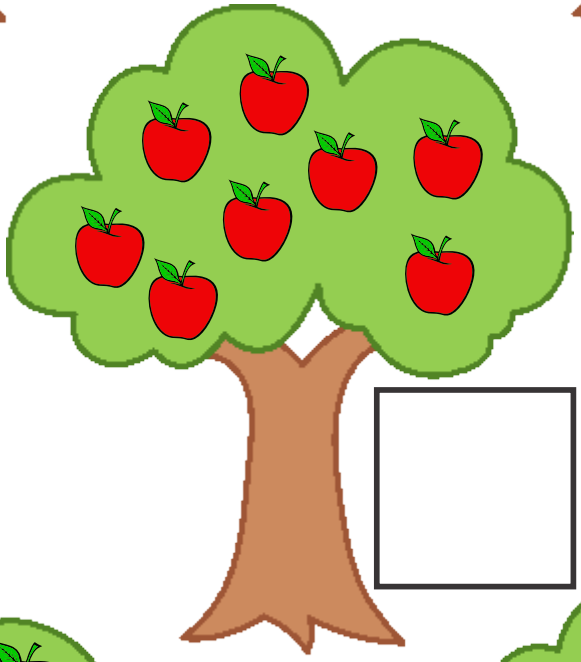

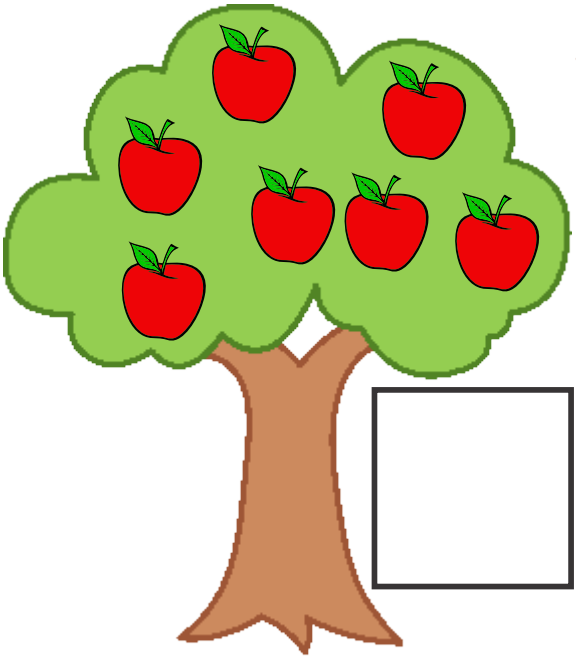

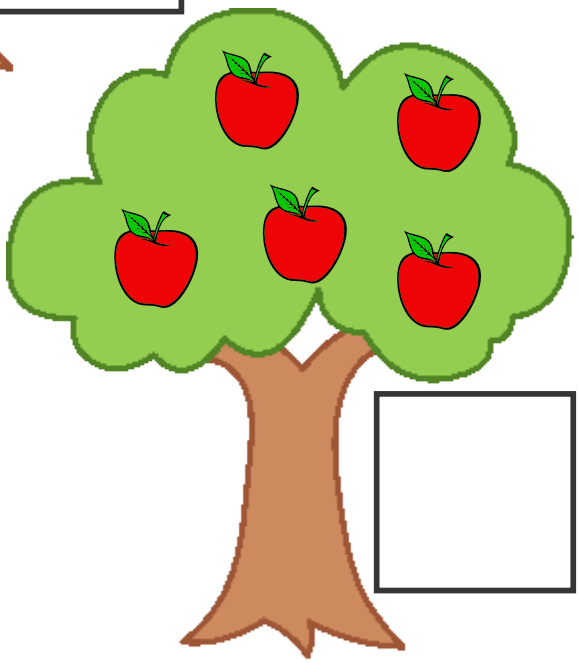

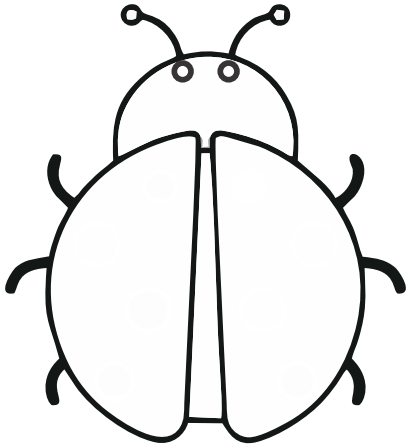

4

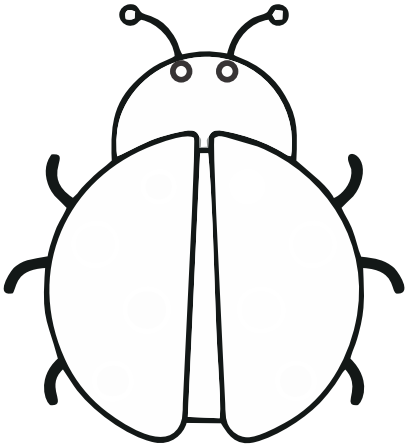

6

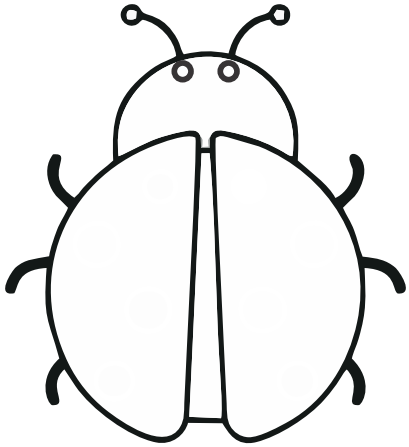

3

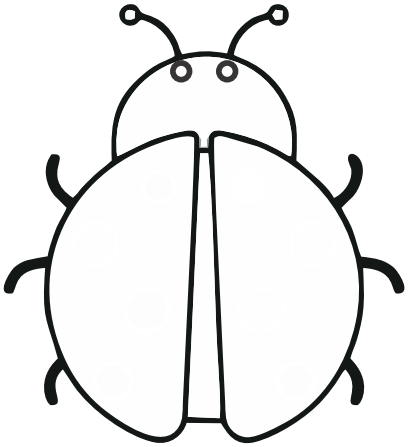

5

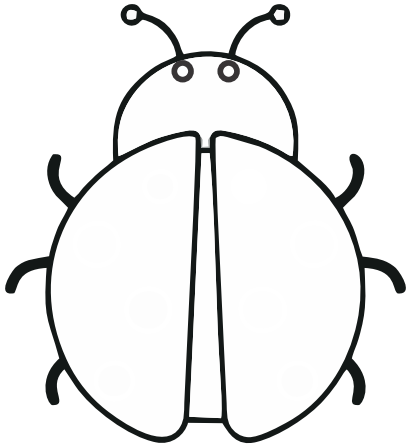

1

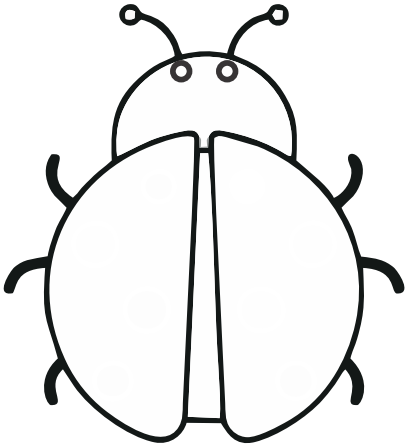

8

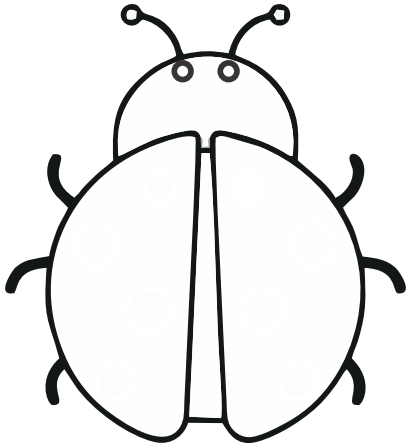

2

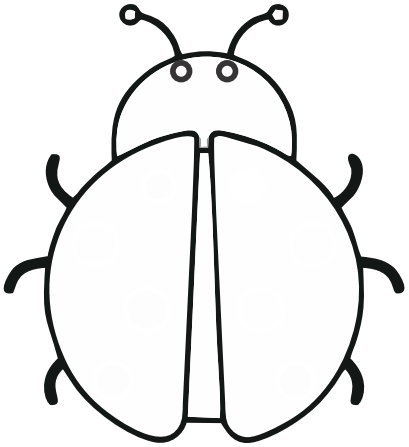

7

Manualidades Educativas

www.manualidadeseducativas.com

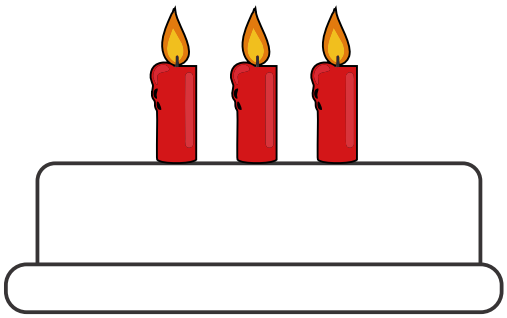

3

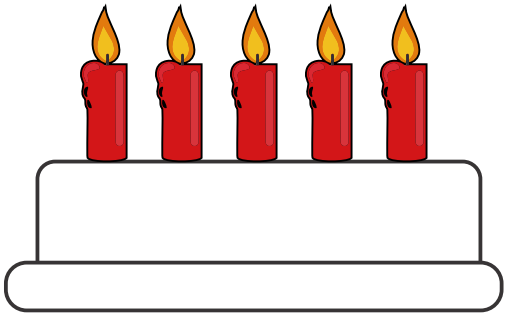

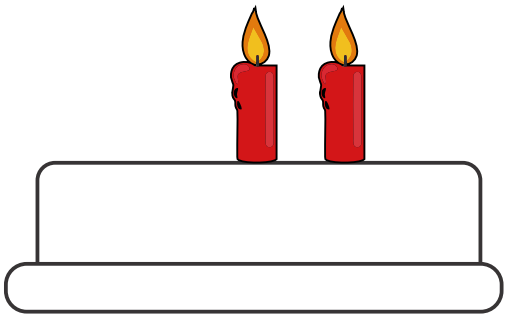

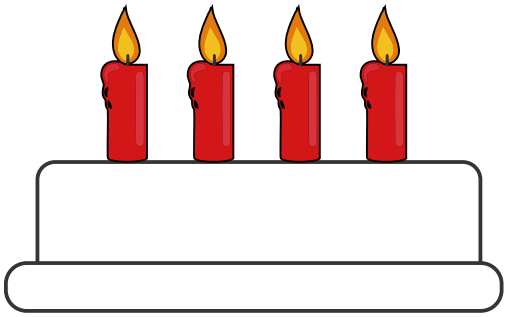

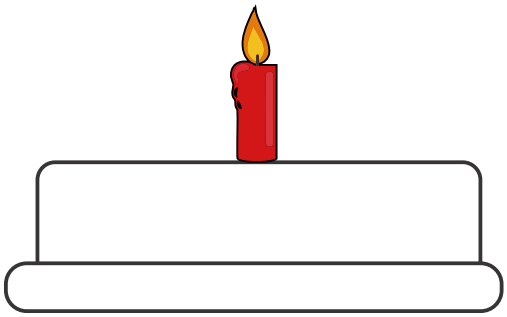

Actividades de número y cantidad

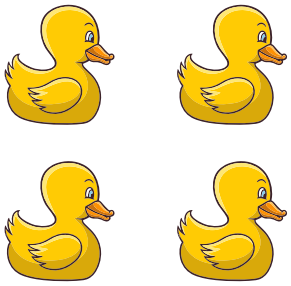

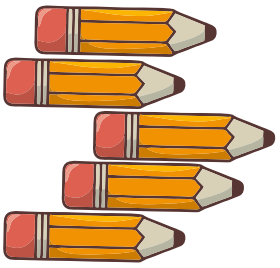

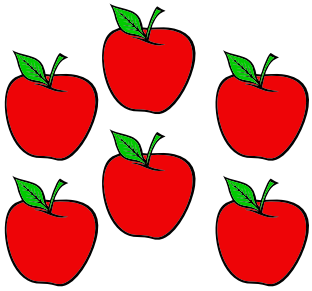

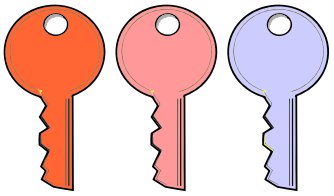

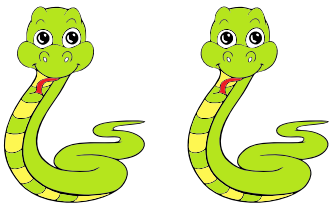

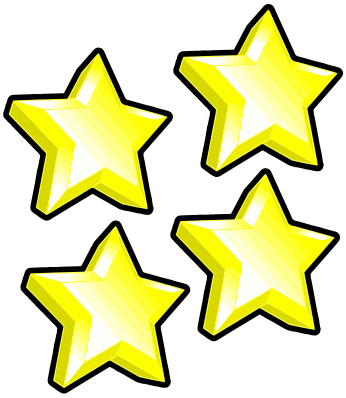

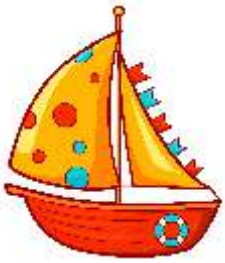

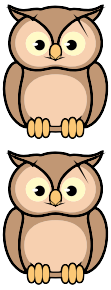

Manualidades Educativas

www.manualidadeseducativas.com

Dibuja canicas dentro de los sacos según se indica.

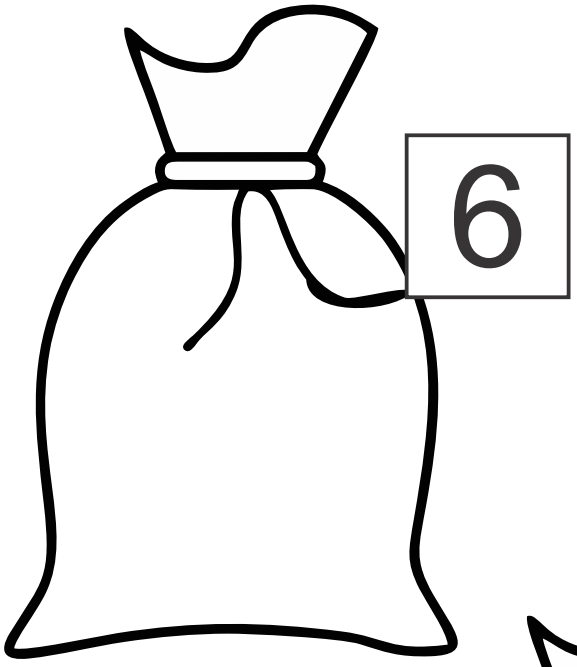

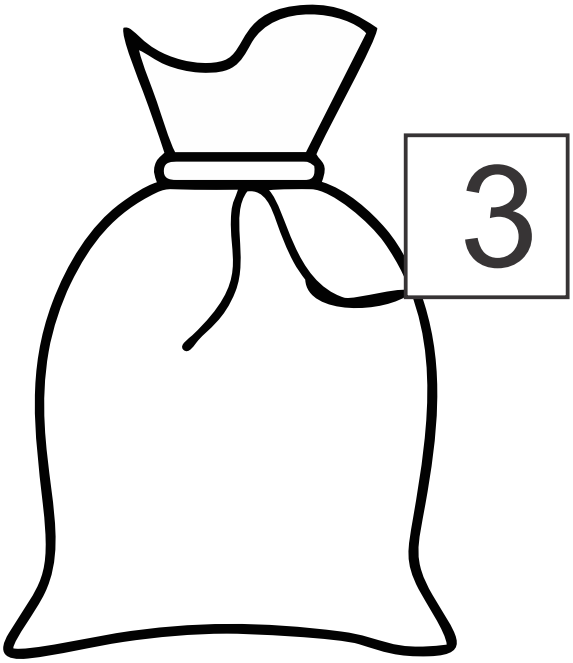

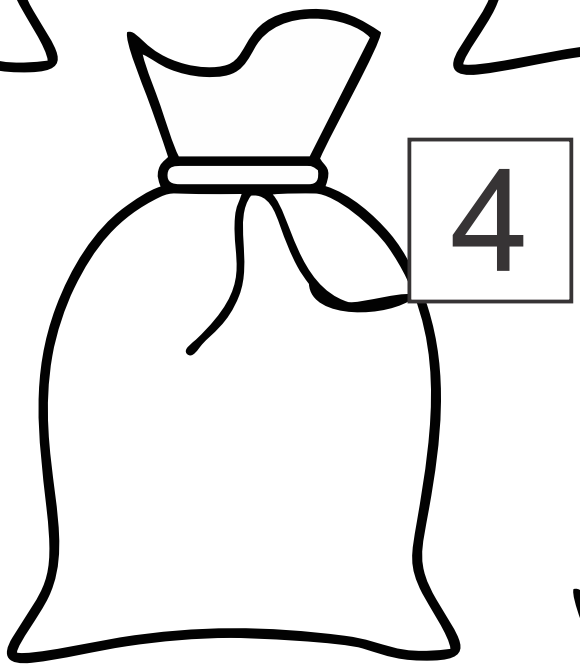

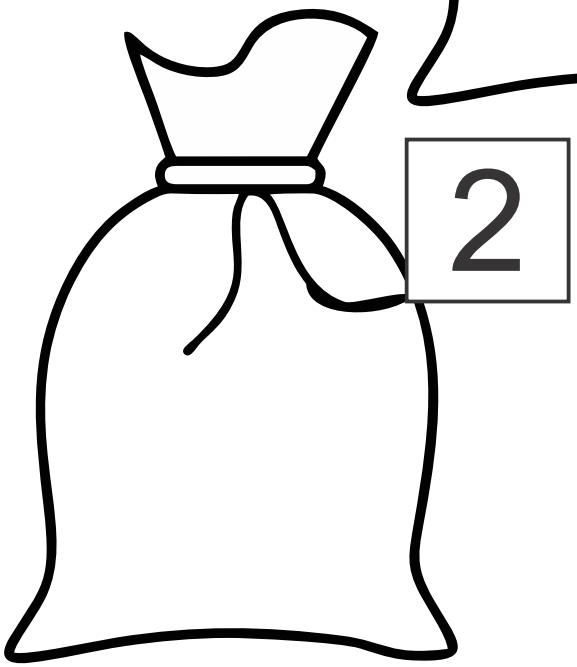

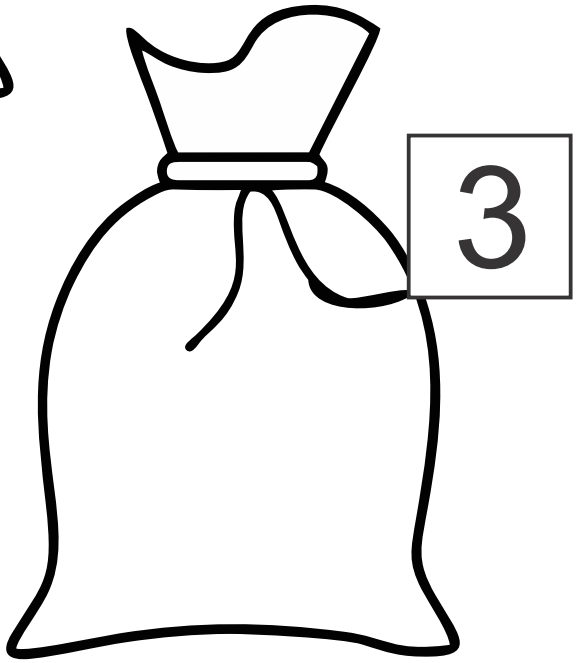

Manualidades Educativas
www.manualidadeseducativas.com

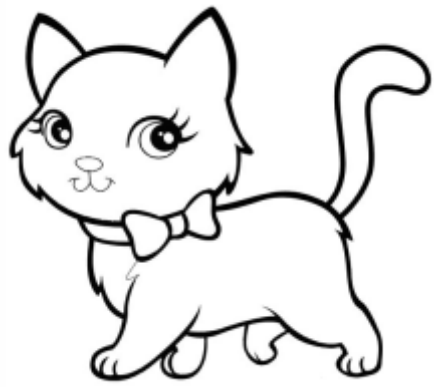

1 2 3

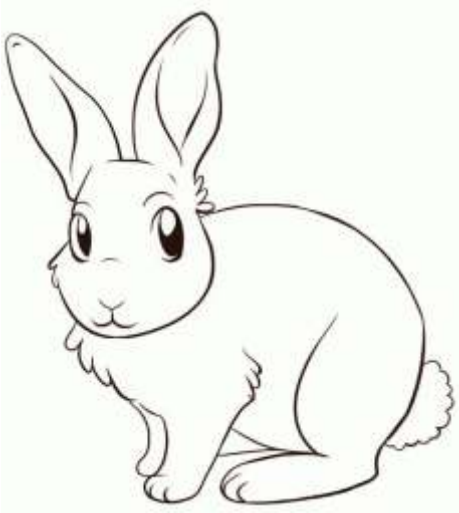

1 2 3

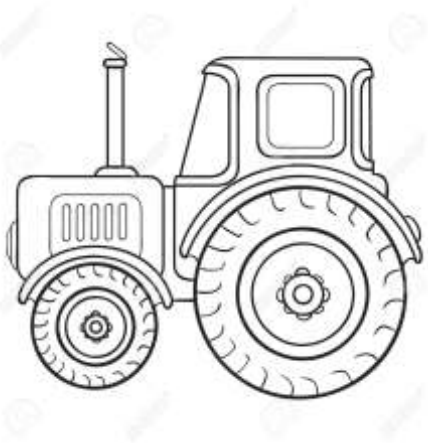

1 2 3

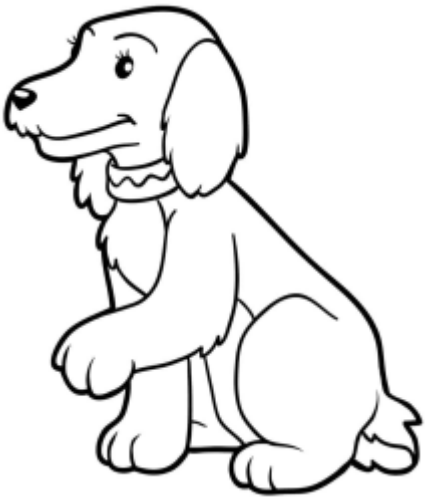

1 2 3

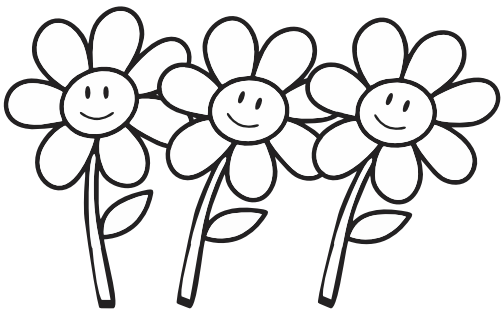

1 2 3

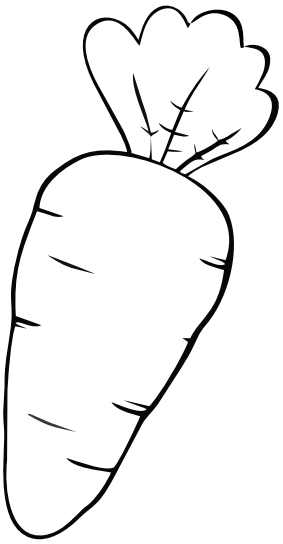

1 2 3

Manualidades Educativas
www.manualidadeseducativas.com

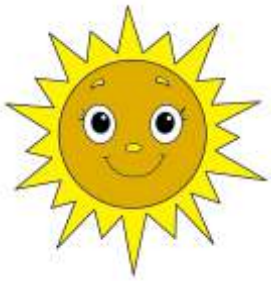

1
2
3

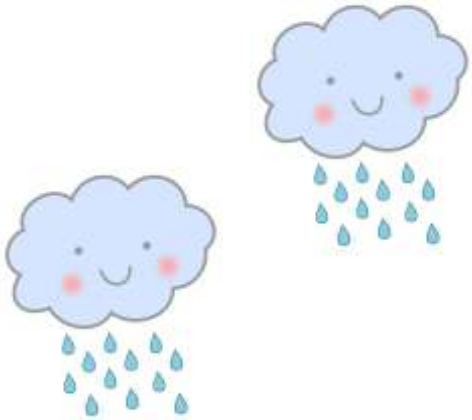

1
2
3

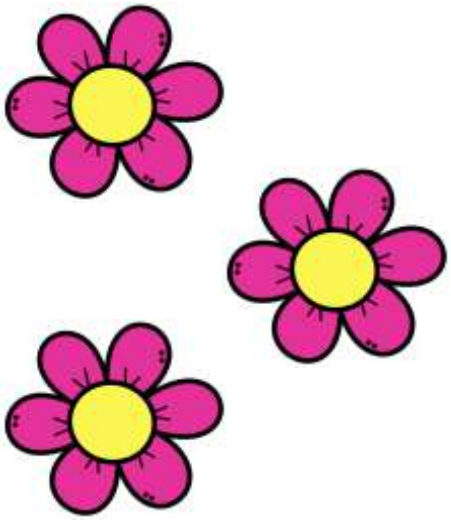

1
2
3

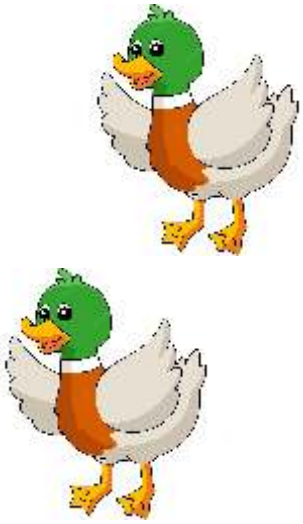

1
2
3

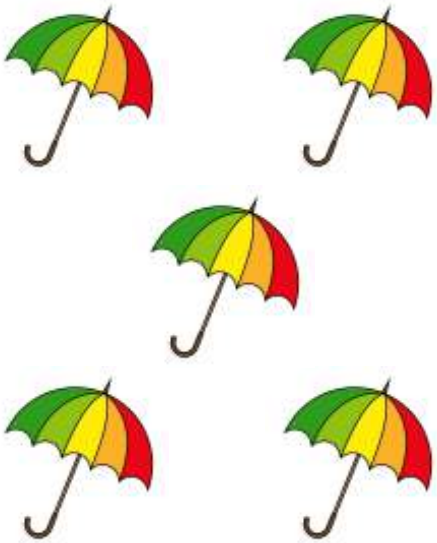

1
2
5

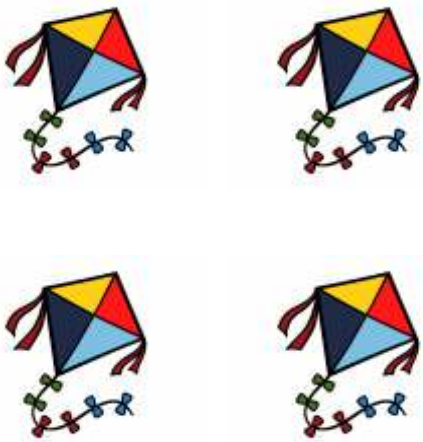

2
3

Manualidades Educativas
www.manualidadeseducativas.com

3	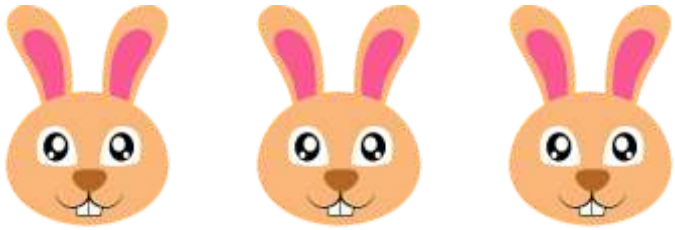
	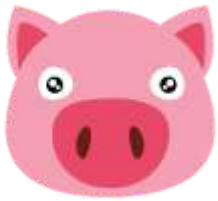
	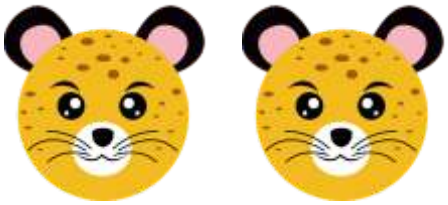
	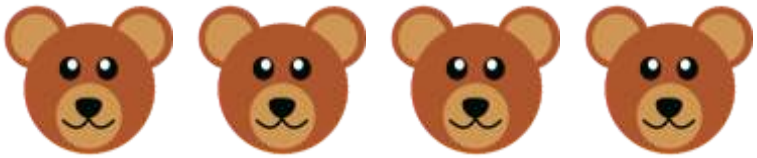
	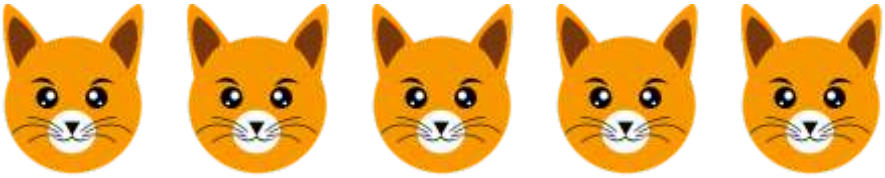

Manualidades Educativas
www.manualidadeseducativas.com

1	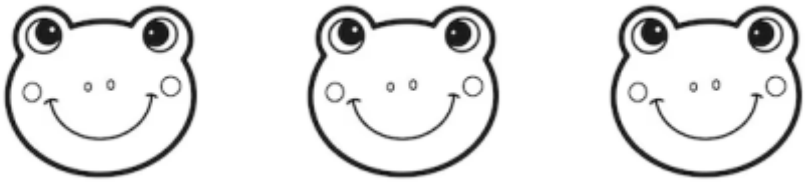
2	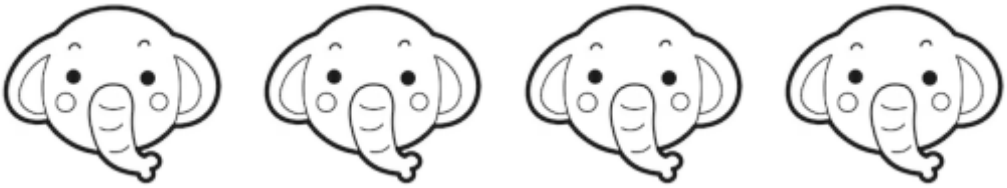
3	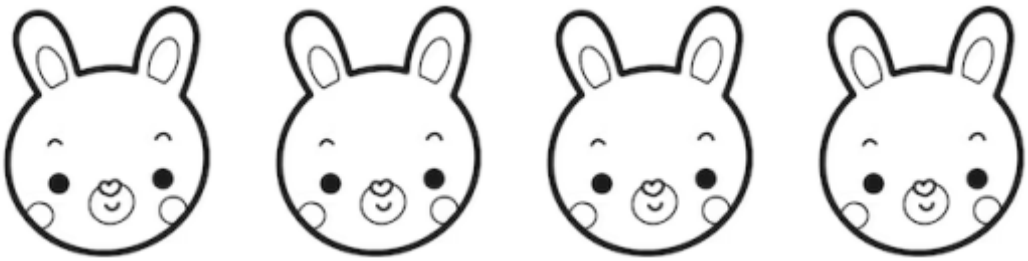
4	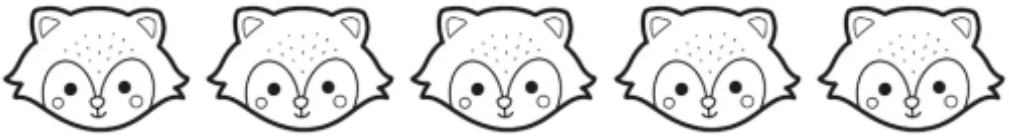
5	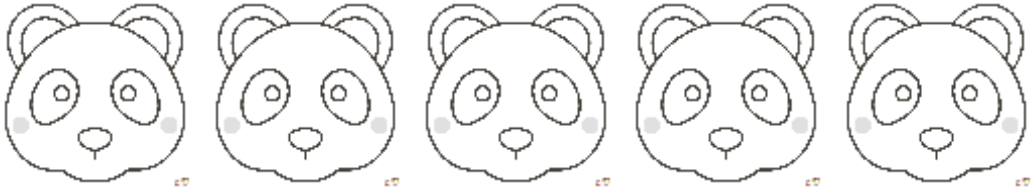

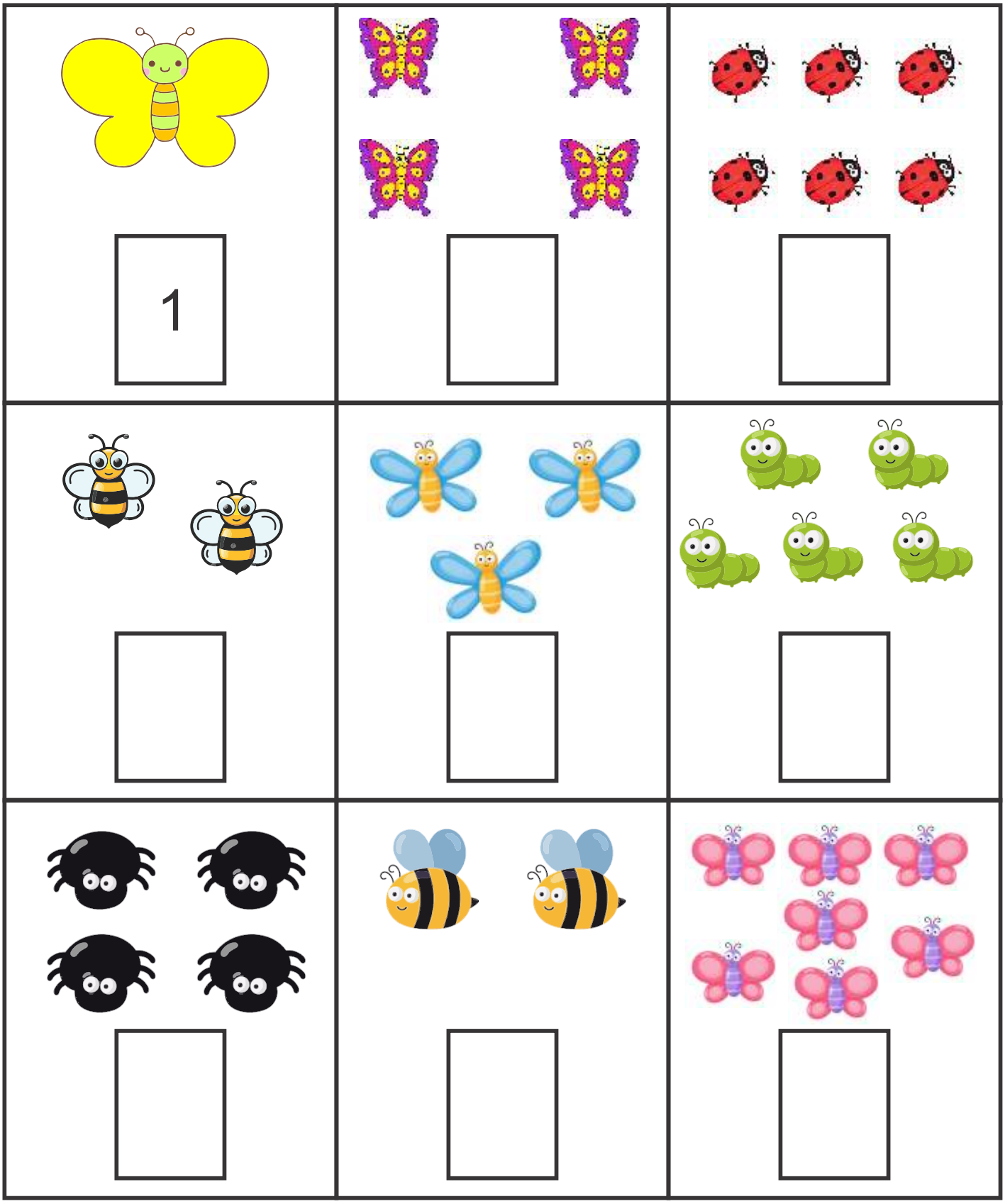

Manualidades Educativas
www.manualidadeseducativas.com

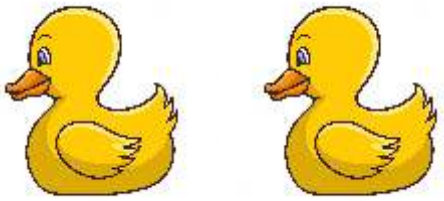

1 2 3

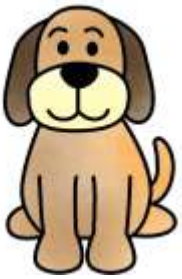

1 2 3

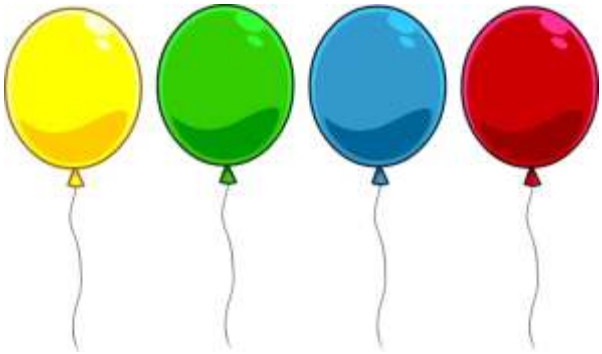

3 4 5

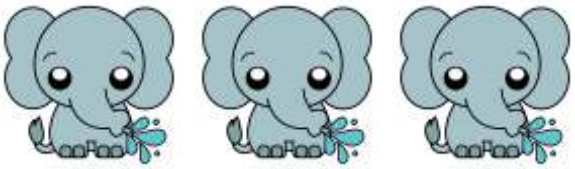

3 4 5

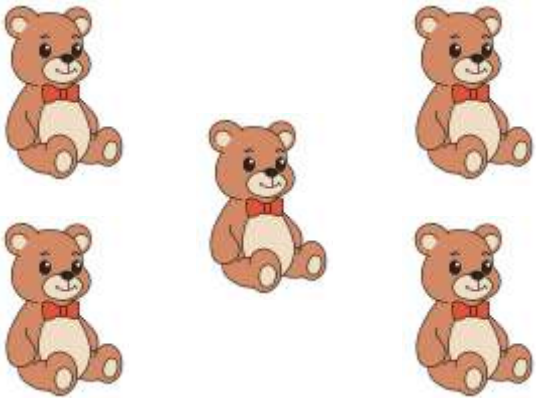

4 5 6

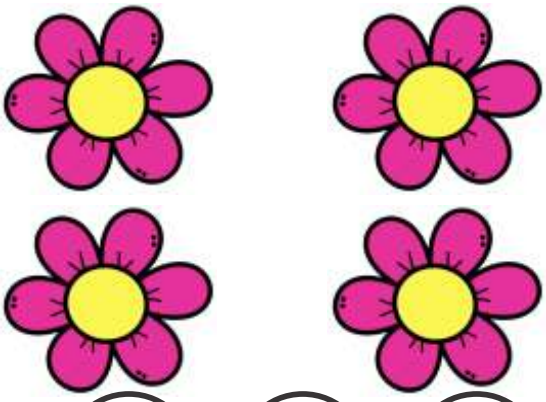

4 5 6

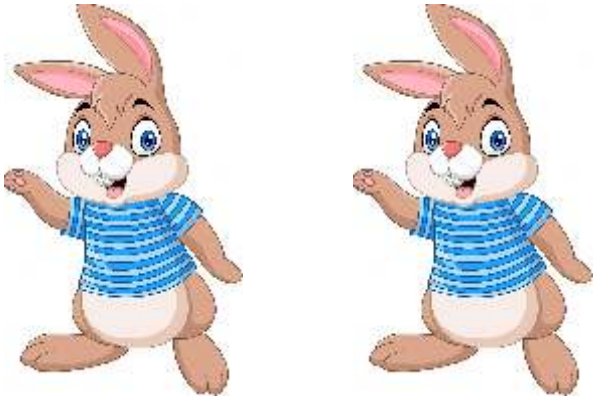

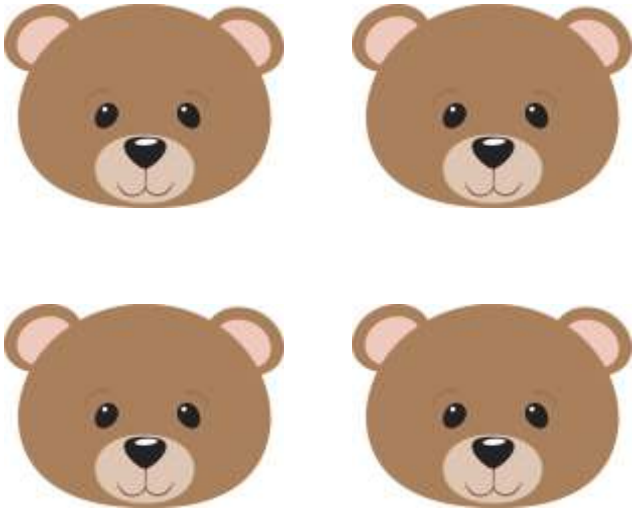

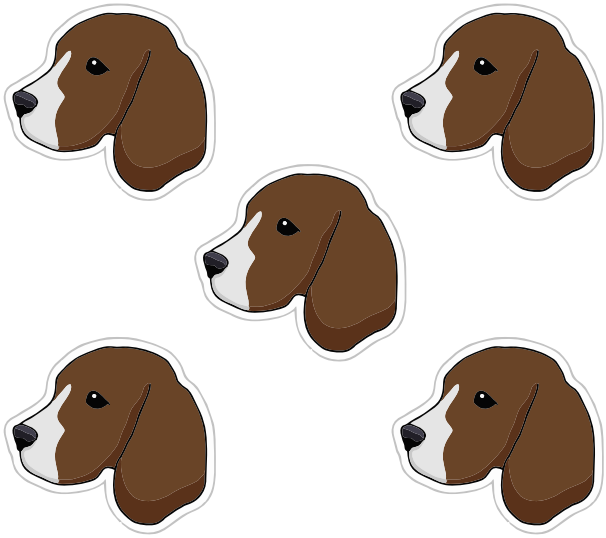

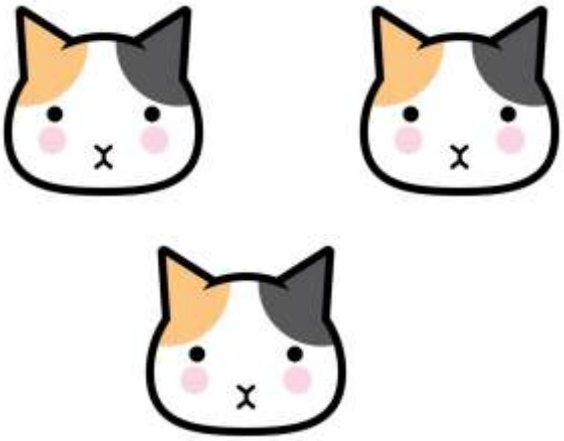

Manualidades Educativas
www.manualidadeseducativas.com

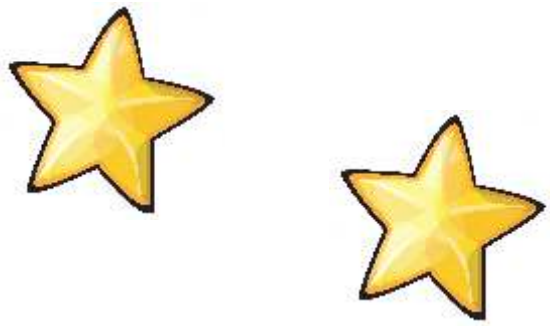

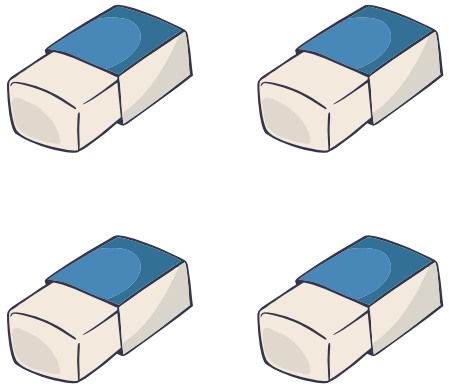

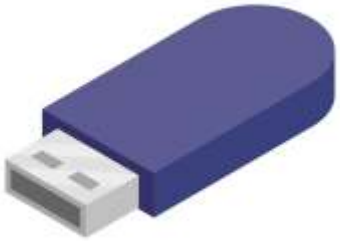

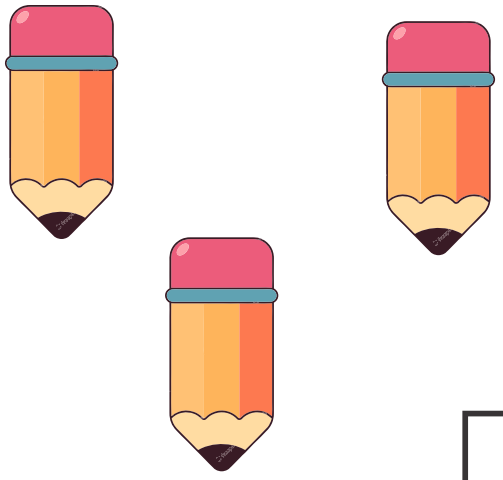

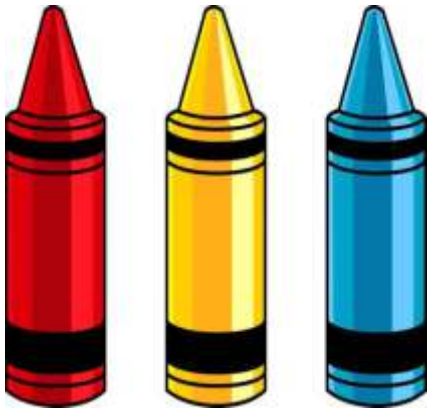

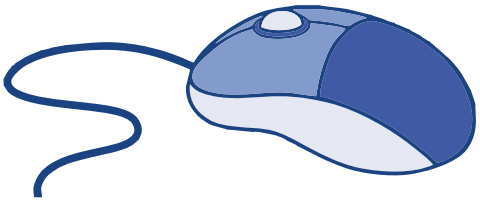

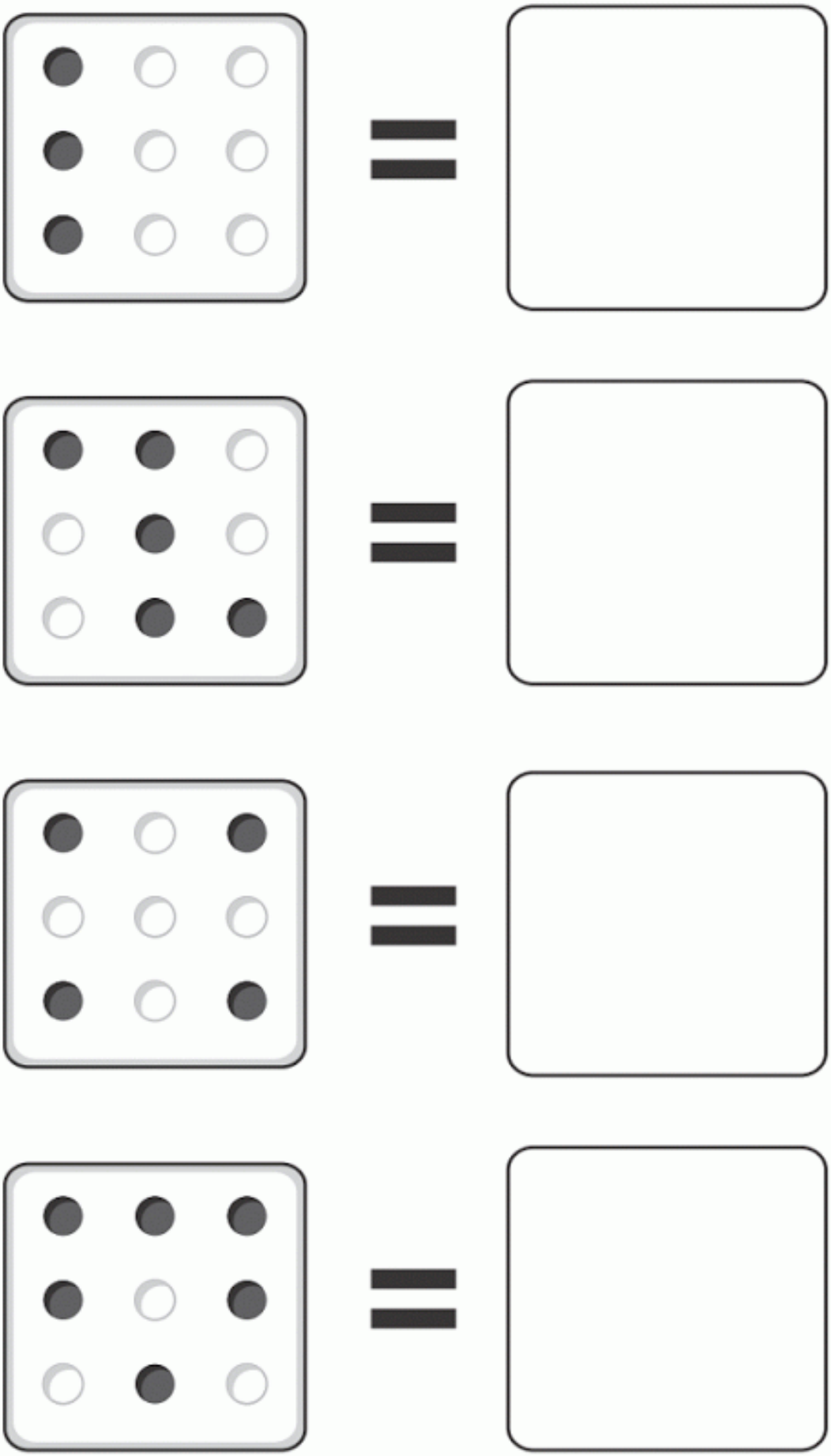

Manualidades Educativas
www.manualidadeseducativas.com

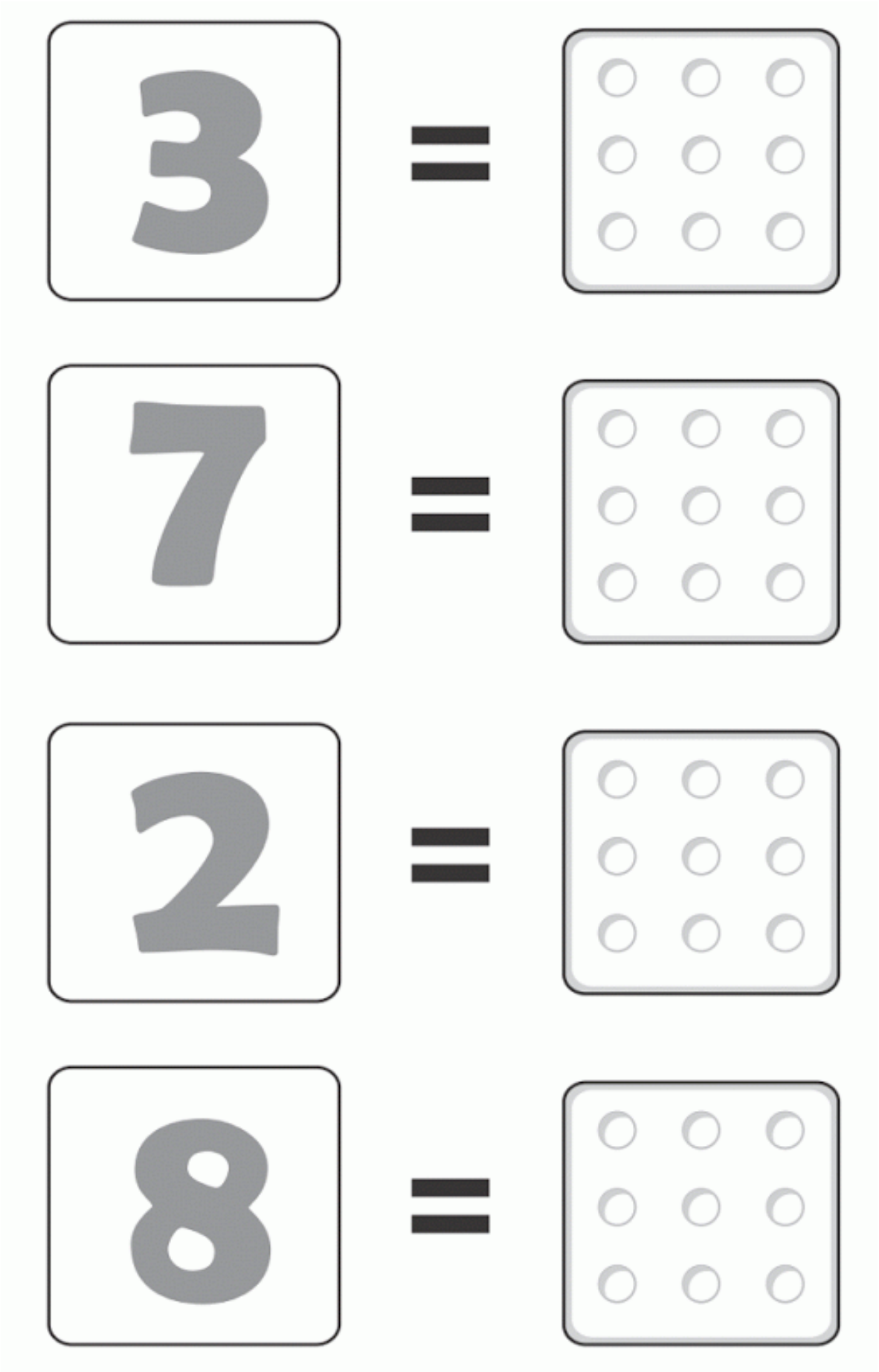

Manualidades Educativas
www.manualidadeseducativas.com

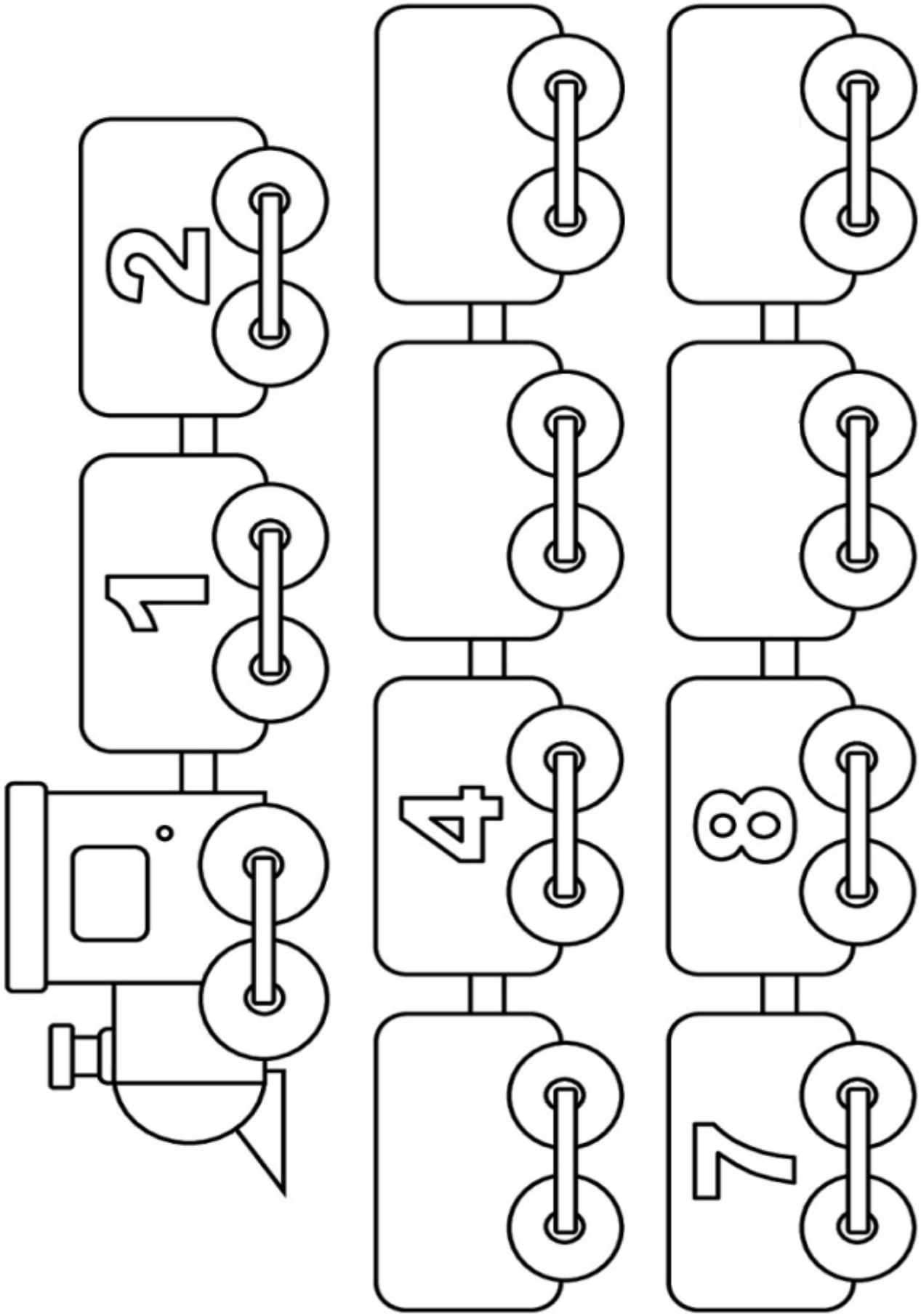

Manualidades Educativas
www.manualidadeseducativas.com

Traza los siguientes números y menciona sus nombre:

1 2 3 4 5

6 7 8 9 10

11 12 13 14 15

16 17 18 19 20

Manualidades Educativas

www.manualidadeseducativas.com

Manualidades Educativas

BANCO DE MATERIALES GRATIS

INGRESAR A NUESTRA WEB:

www.manualidadeseducativas.com

ME Manualidades Educativas

https://www.facebook.com/MEmanualidadeseducativas

Material Educativo

https://www.facebook.com/MEmaterialeducativope