Contenido

Los colores 3
Círculo 4
Cuadrado 5
Cuadrado 6
Hola soy el triángulo 7
El réctangulo 9
Rectángulo 10
Ovalo 11
Arriba – Abajo 15
Dentro – Fuera 16
Grande – Mediano – Pequeño 17
Encima – Debajo 18
Abierto – Cerrado 19
Alto – Bajo 20
Blanco 21
Negro 22
Junto – separado 23
Muchos – Pocos 24
Delante – detrás 25
Juguemos con la secuencia de colores 26
Más – menos 27
Secuencia de tamaño 28
Secuencia de tamaño y forma 30
Mayor – Menor – Igual (>, <, =) 31
Juguemos con los numerales y números 32
Unión de numerales del 1 al 5 34
¡ A contar ! 35
Los numerales del 6 al 10 36
¿ Qué numeral falta ? 38
La decena 41
Anterior 44
Posterior 45
Entre 46
Cuenta 48
Lateralidad 50
Derecha – Izquierda 52
Conjunto de números 56
No pertenece 58
Largo - corto 60
Mezcla de colores 61
Aprendo a contar en forma descendente 63
Recta numérica 64
Cerca – Lejos 68

Los colores

¿De qué color es?. Colorea las imágenes.

Rojo

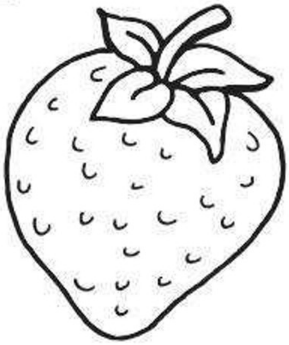

Amarillo

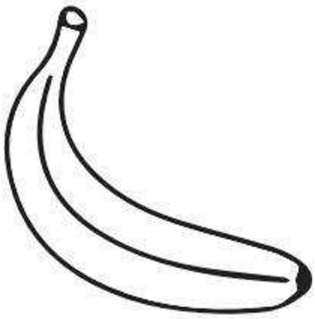

Verde

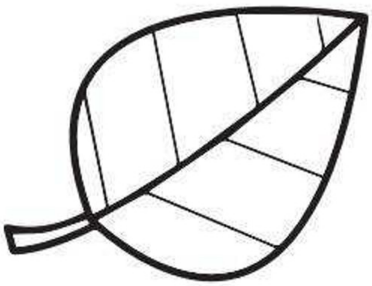

Azul

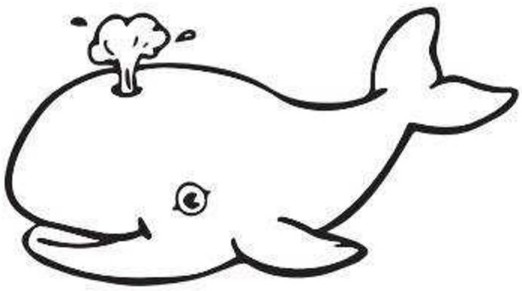

Anaranjado

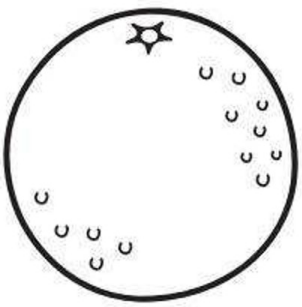

Morado

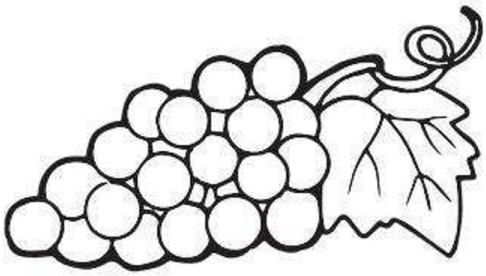

Círculo

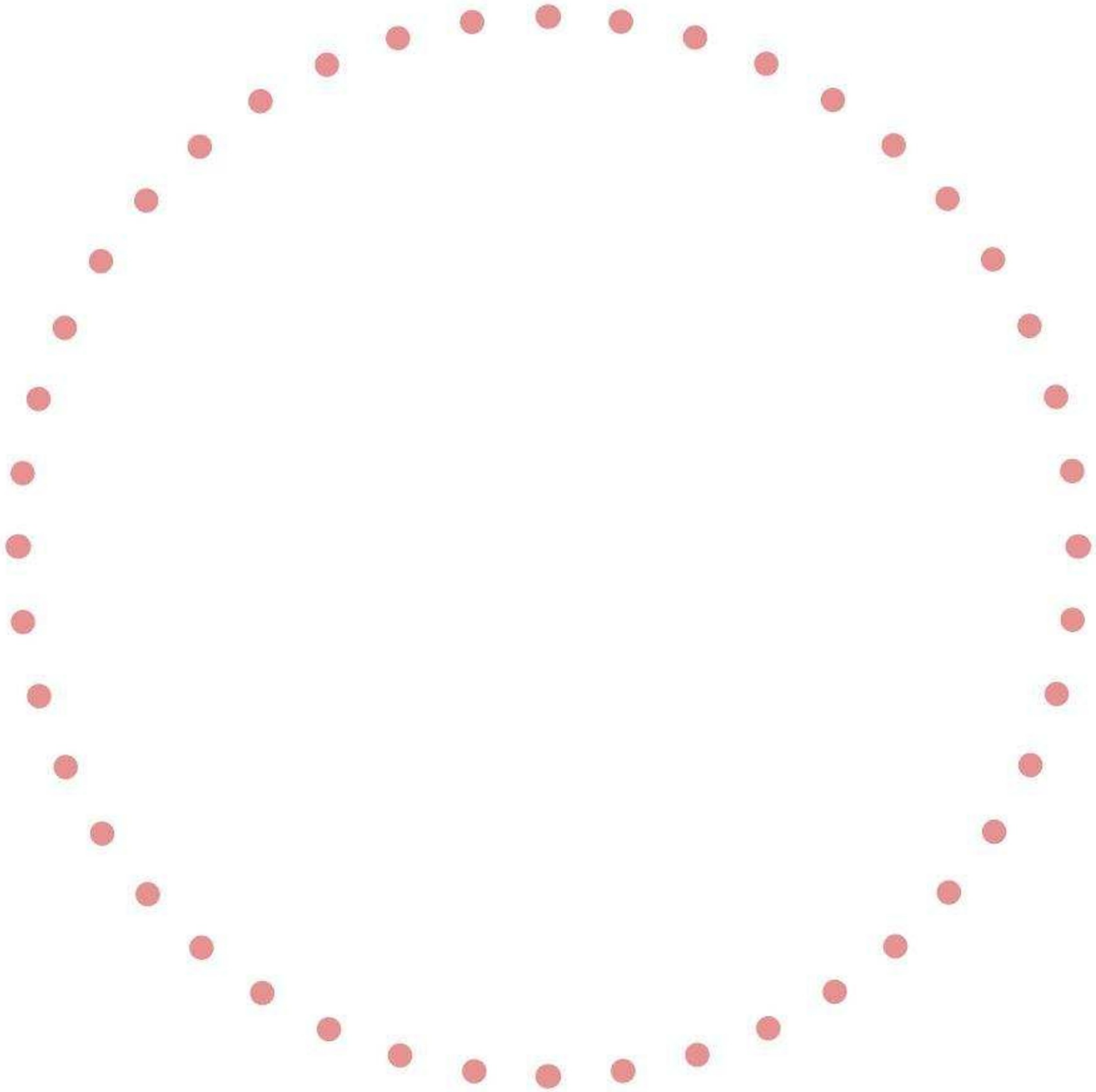

Punza y saca el círculo luego pega papel lustre por detrás para que veas el círculo de color.

Cuadrado

Esparce plástilina en el cuadrado.

Cuadrado

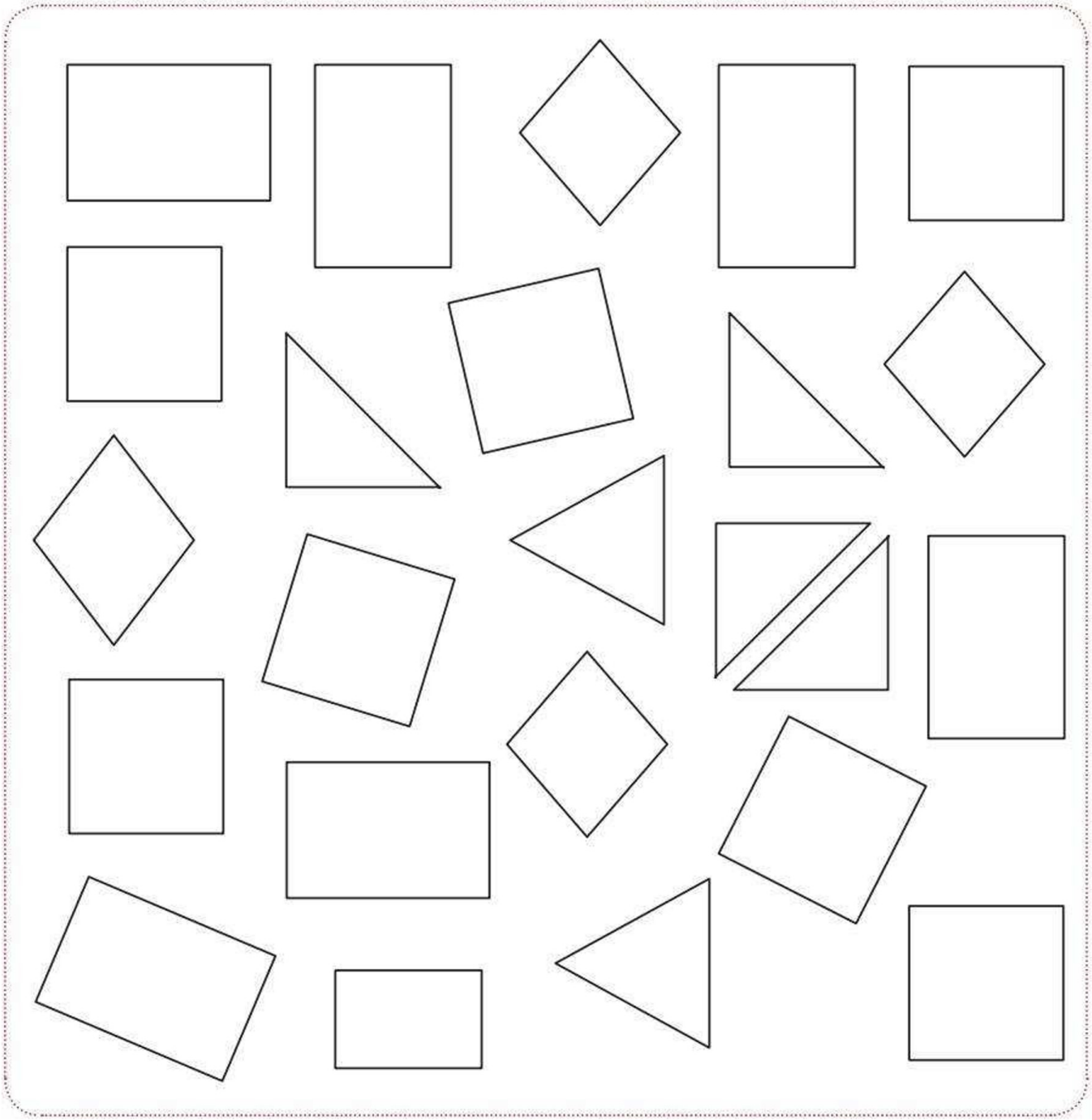

Identifica y colorea los cuadrados.

Hola soy el triángulo

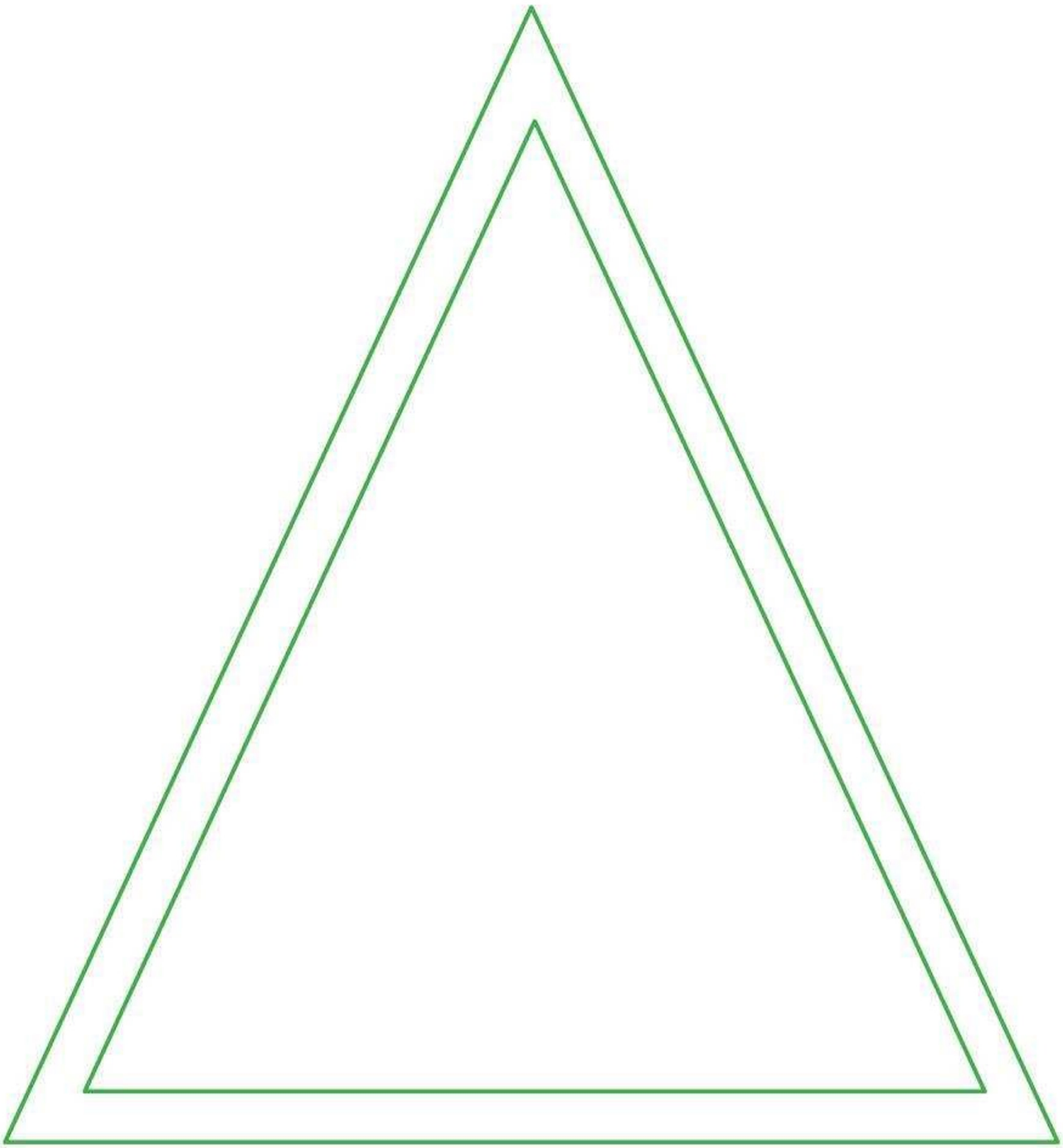

Pinta y pega serpentina al borde del triángulo.

Triángulo

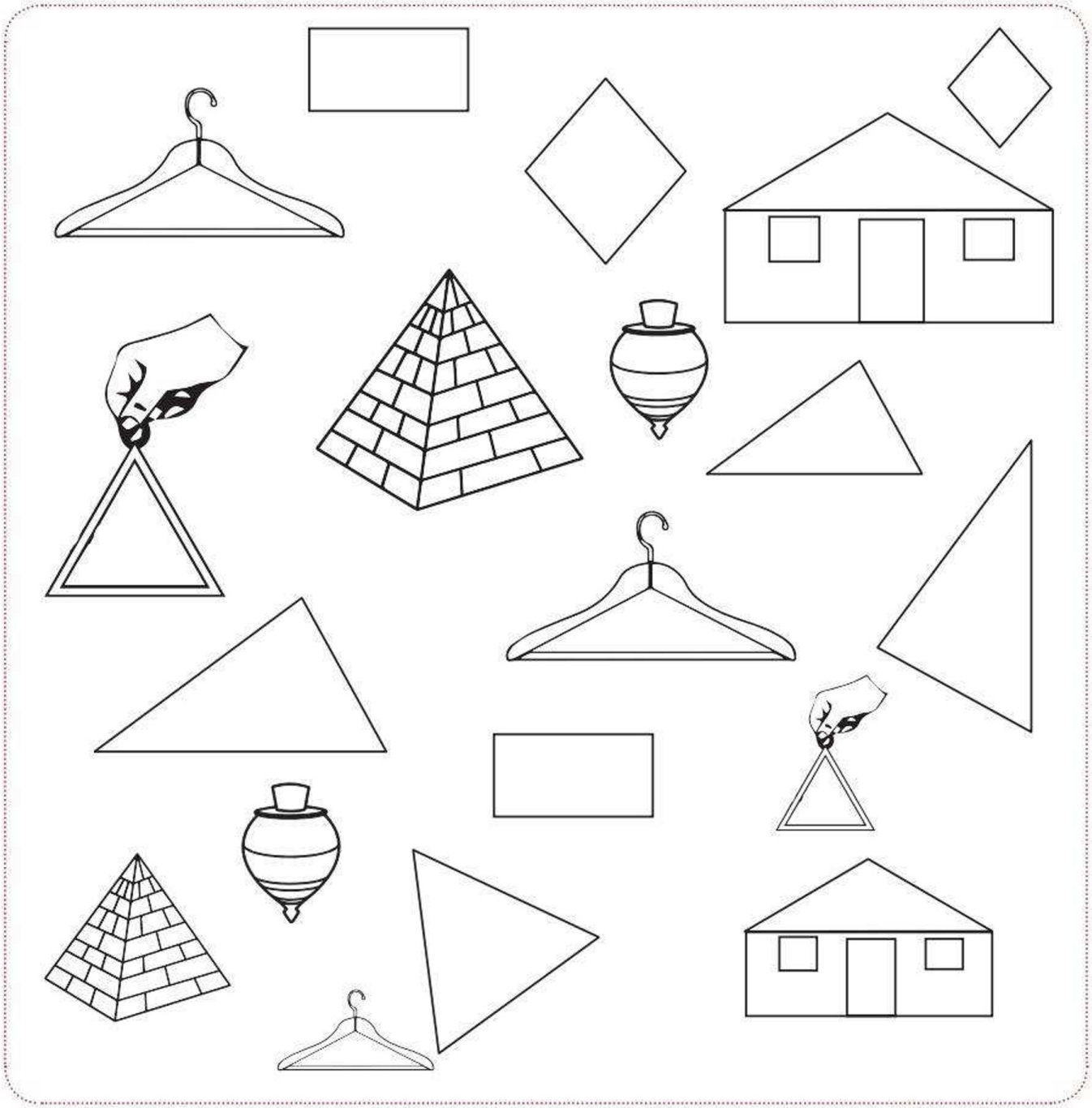

Deja puntitos con el plumón en las figuras de forma triangular.

El réctangulo

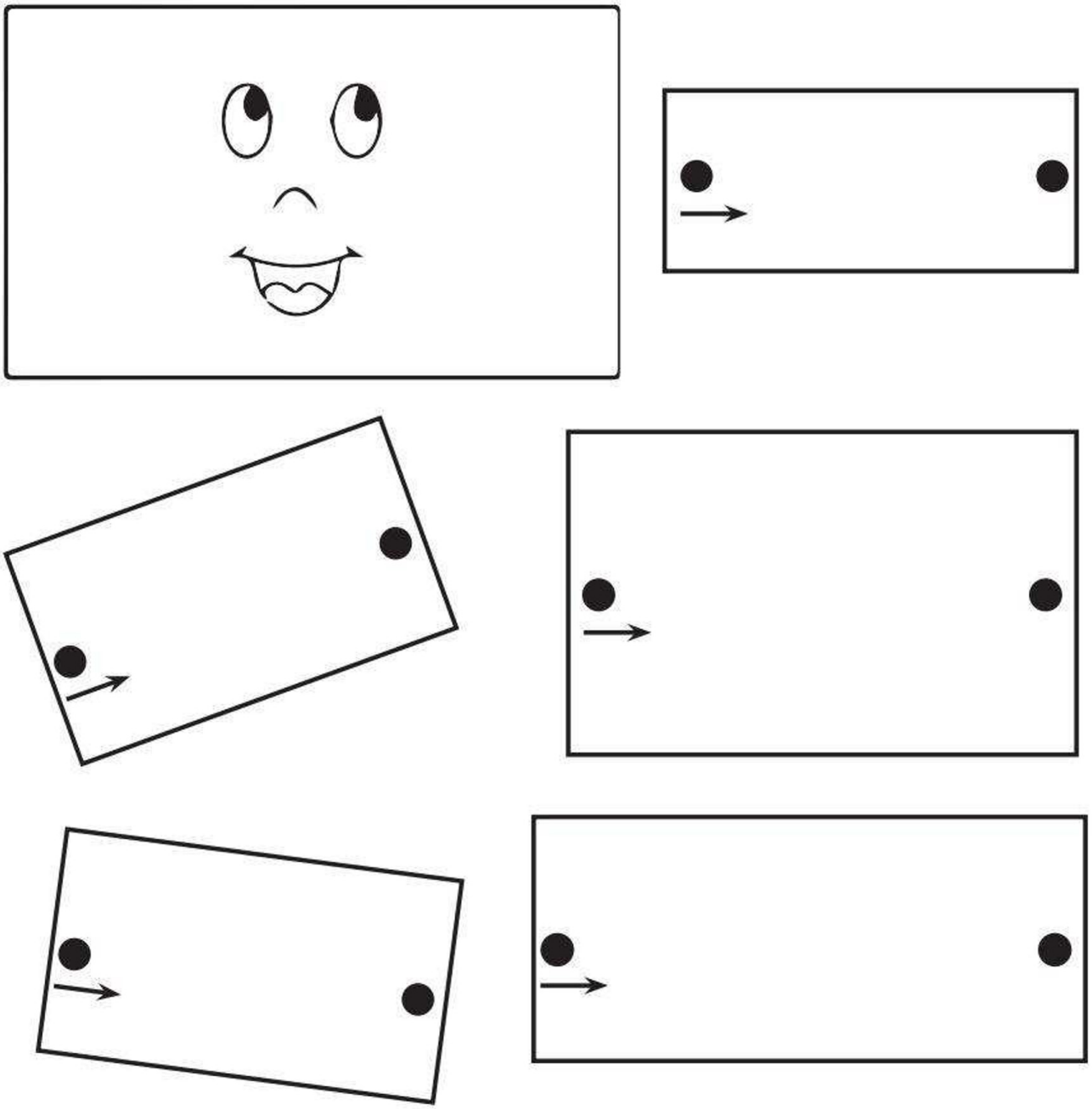

Pinta el réctangulo grande de color morado.
Une con líneas los puntos que se encuentran en los rectángulos.

Rectángulo

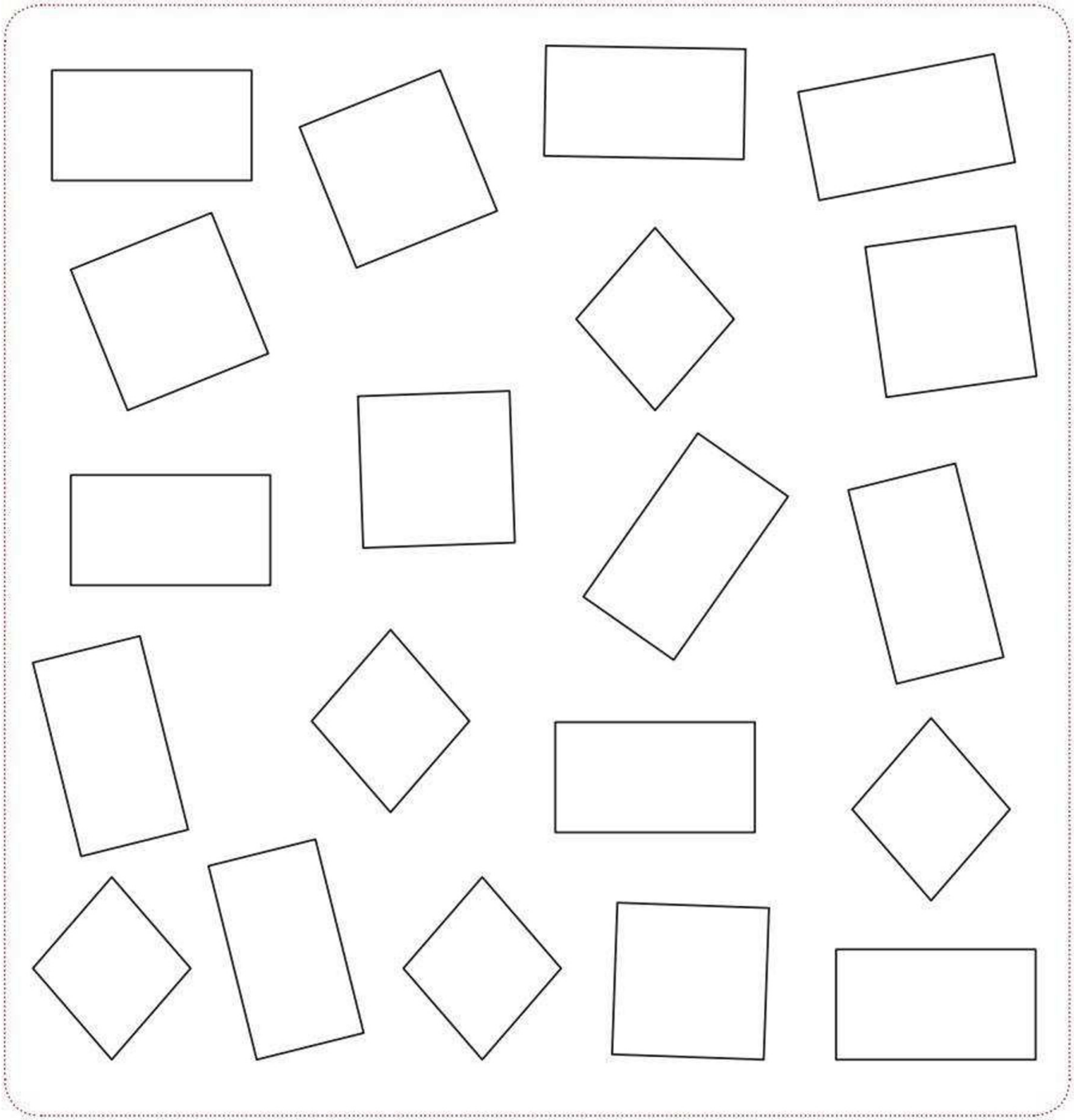

Pega plastilina dentro del rectángulo.

Ovalo

Pega cascara de huevo dentro del huevo.

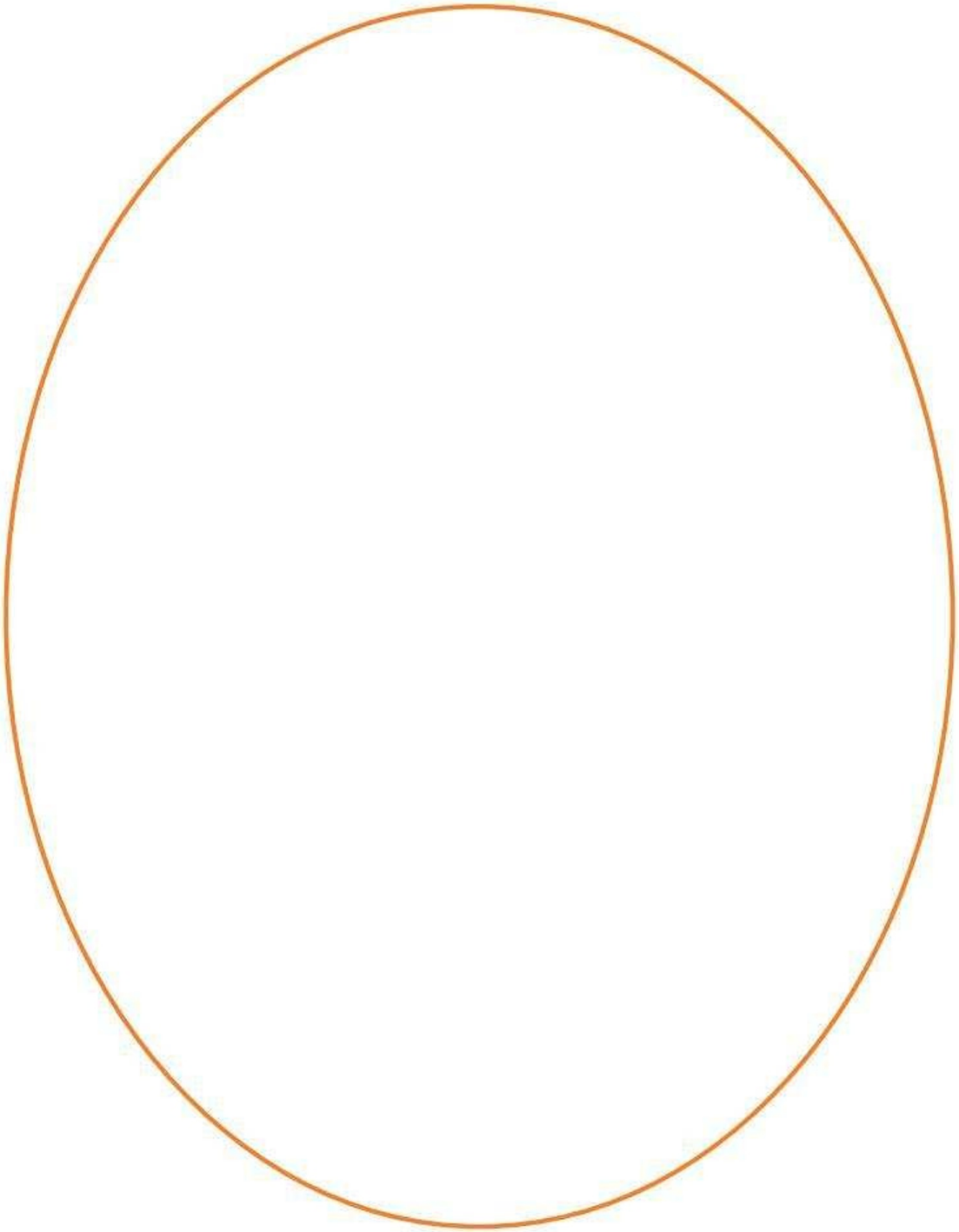

Marca las imágenes que tengan forma de ovalo.

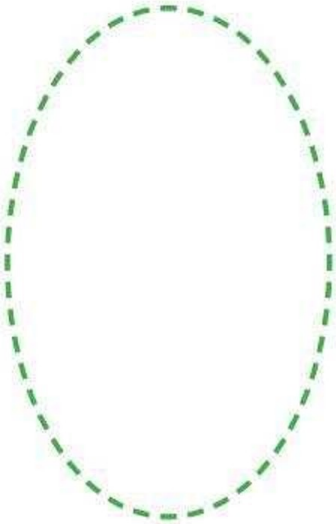

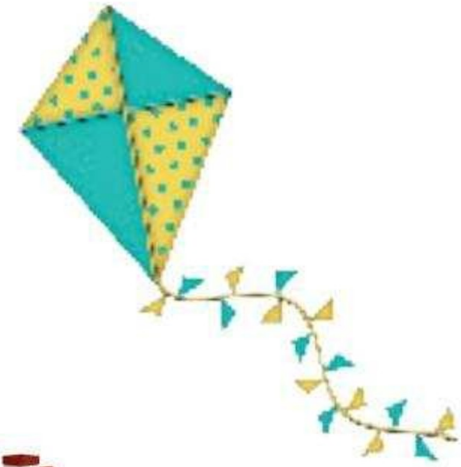

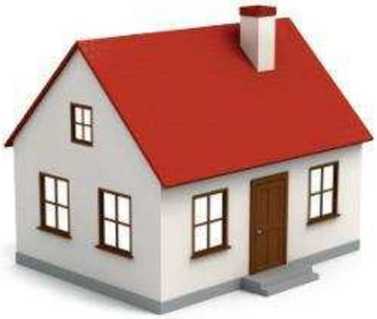

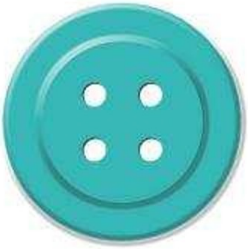

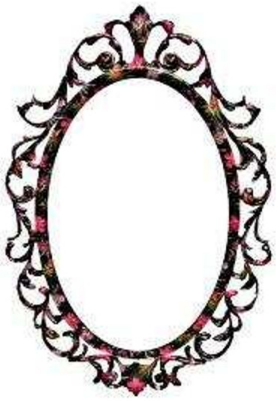

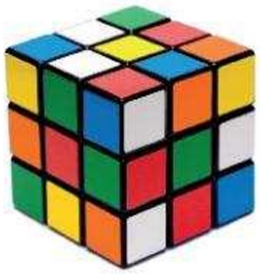

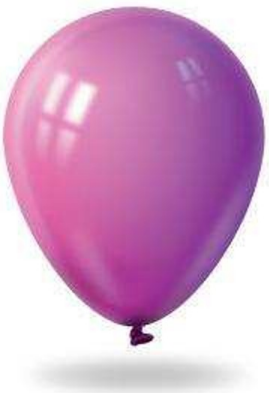

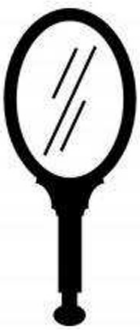

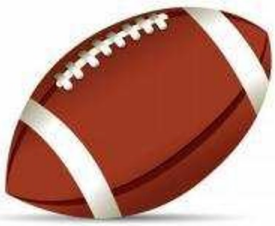

Entre Rombos

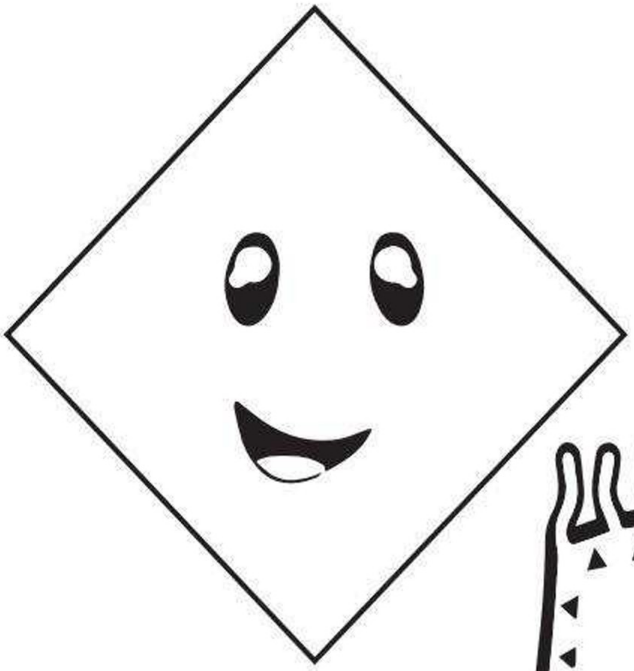

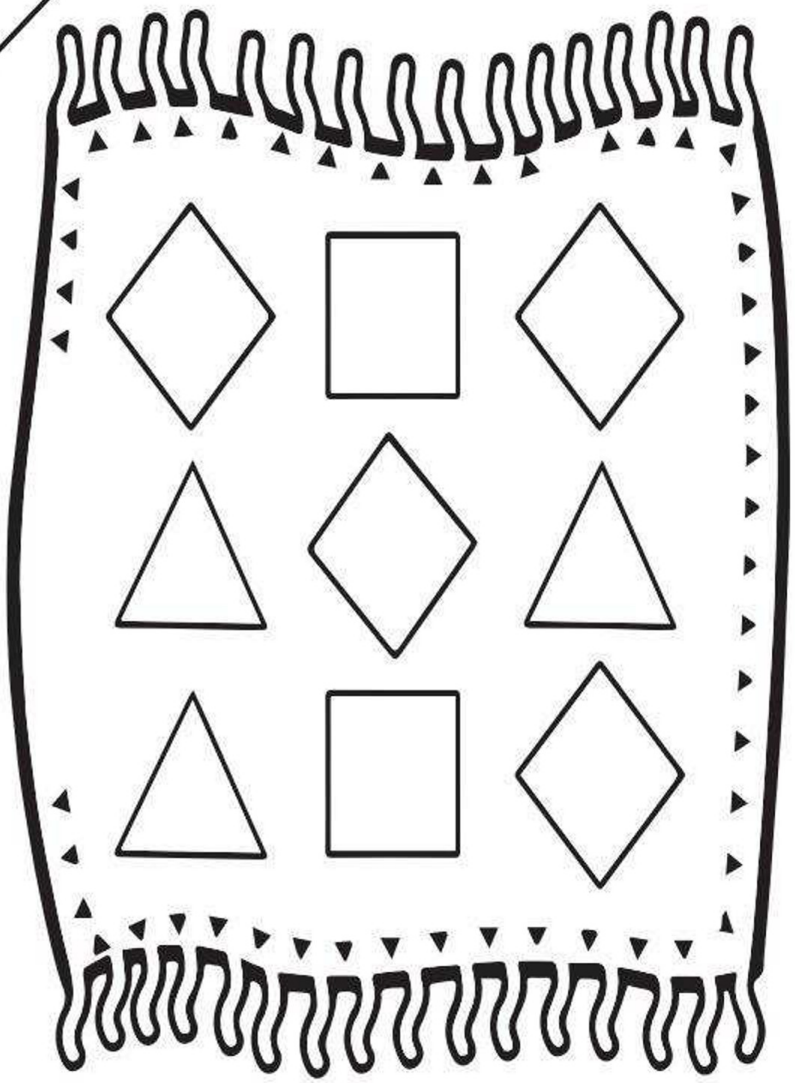

Pinta el rombo de color verde.

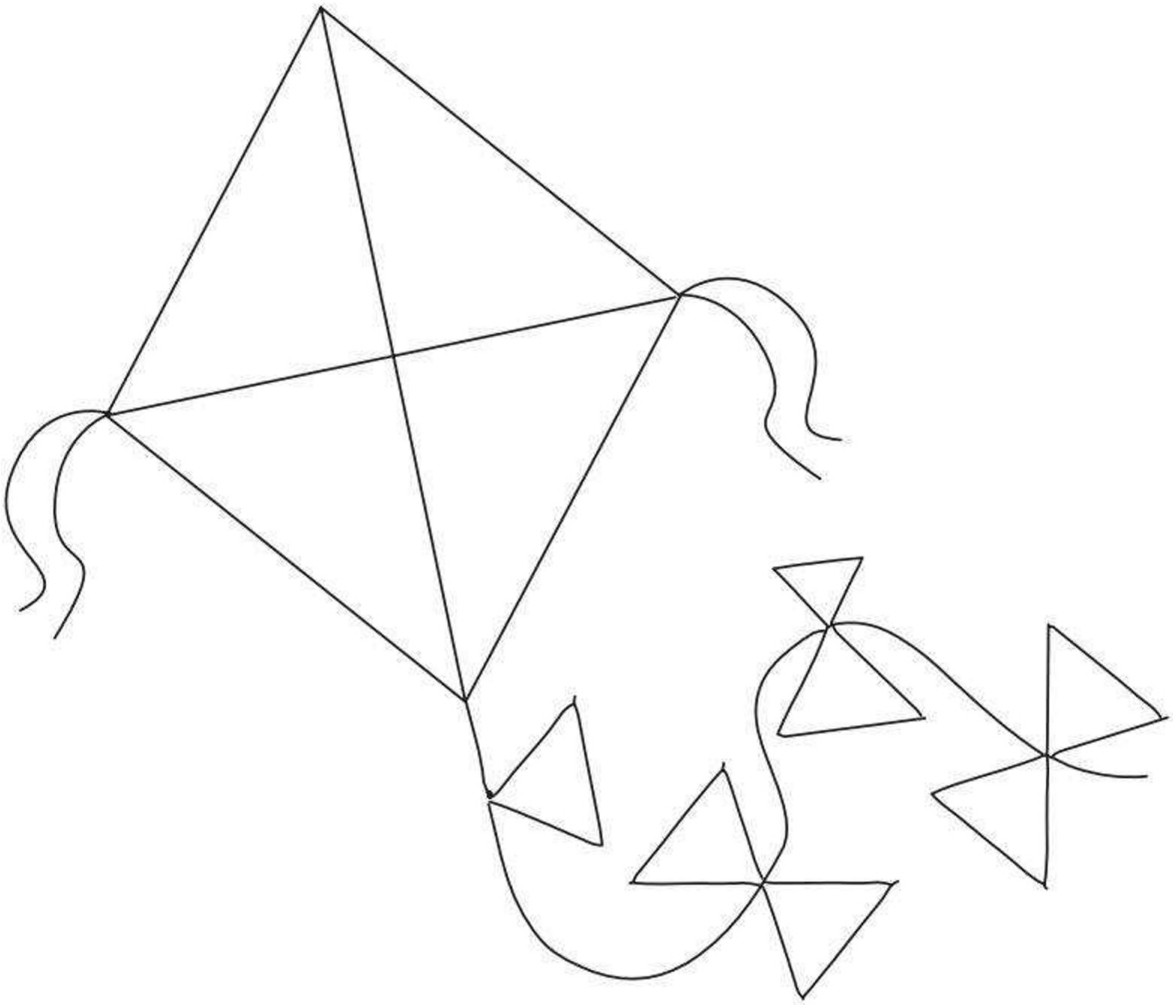

Pega papel crepe en la cometa

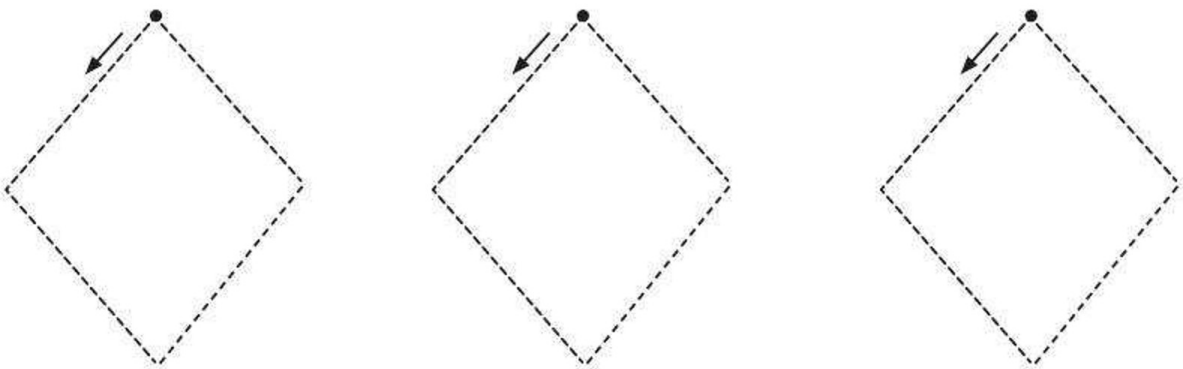

Repasa y colorea el rombo.

Arriba – Abajo

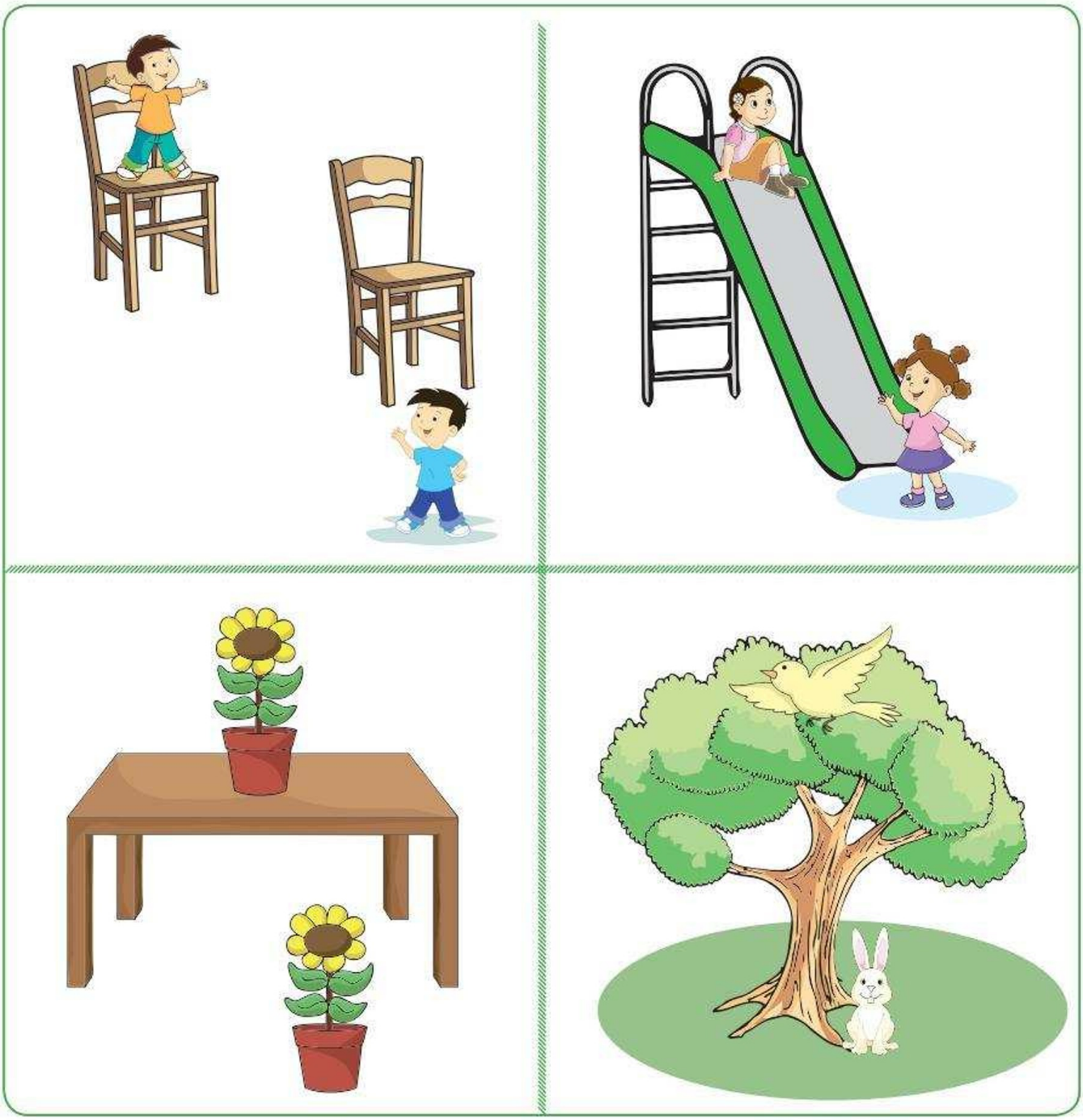

❖ Marca los que están arriba y encierra los que están abajo.

Dentro – Fuera

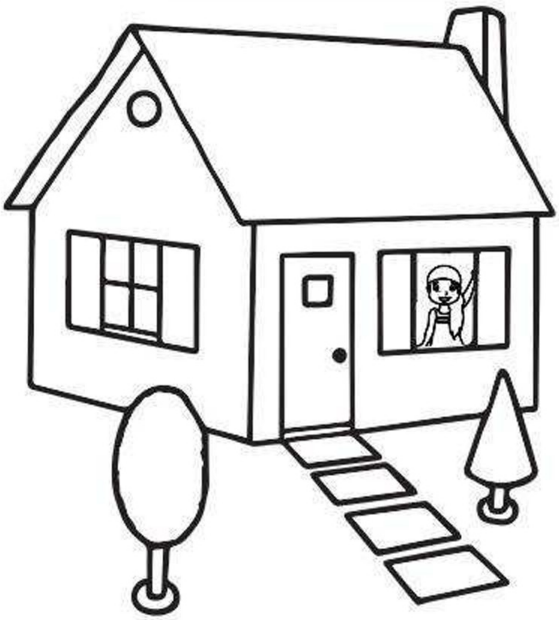

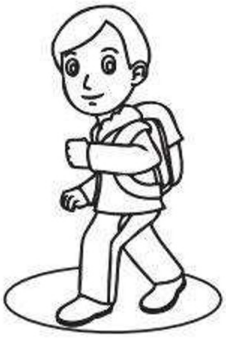

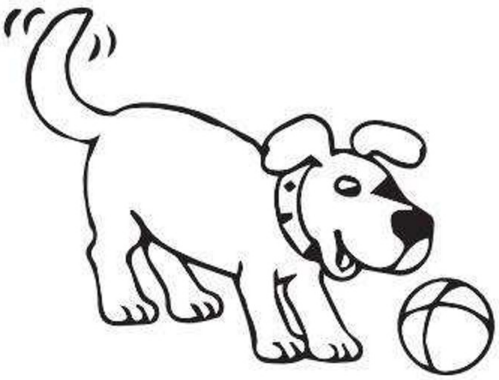

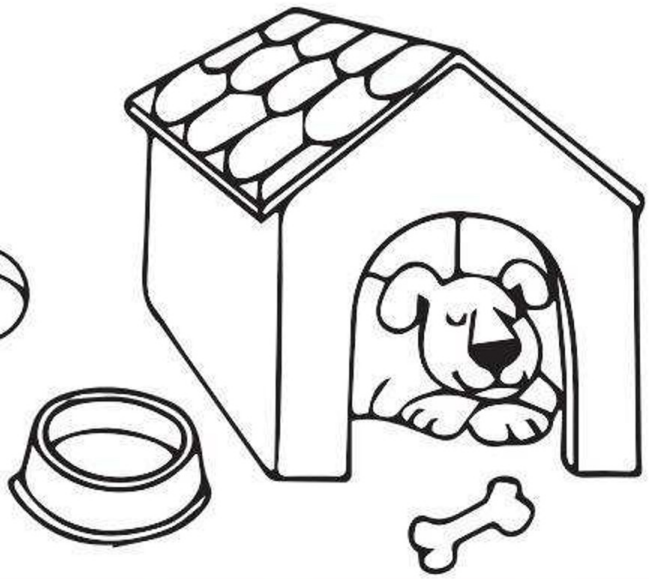

Marca (X) los que están dentro de la casa y colorea los que están fuera..

Tamaños

Grande – Mediano – Pequeño

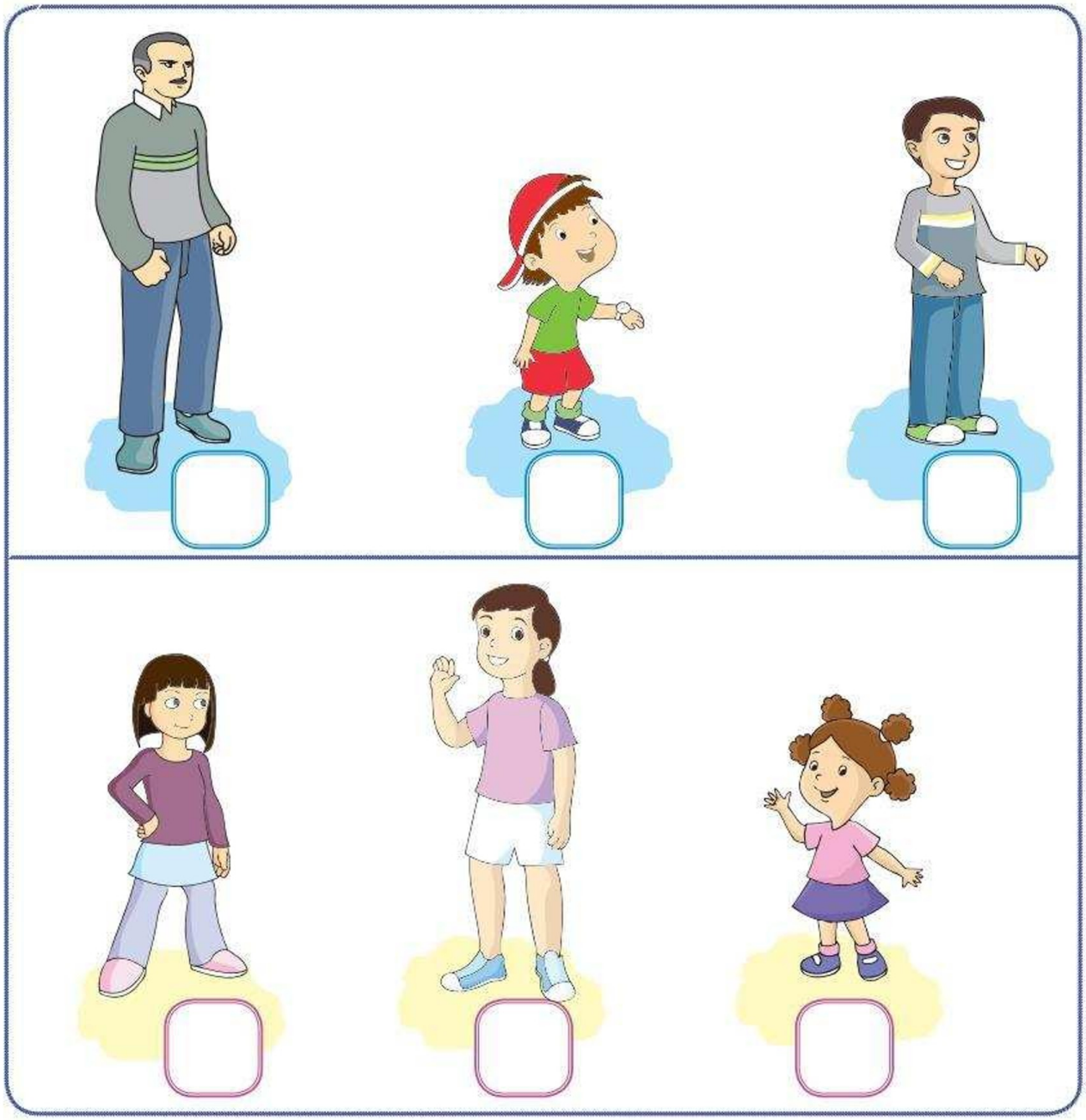

Enumera en orden de grande a pequeño a las personas.

Encima – Debajo

Encierra la niña que está debajo de la mesa y marca (X) la niña que encima de la mesa.

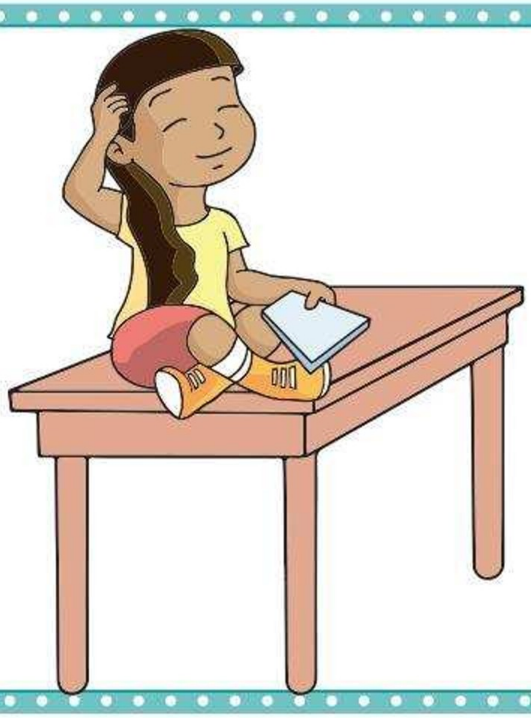

encima

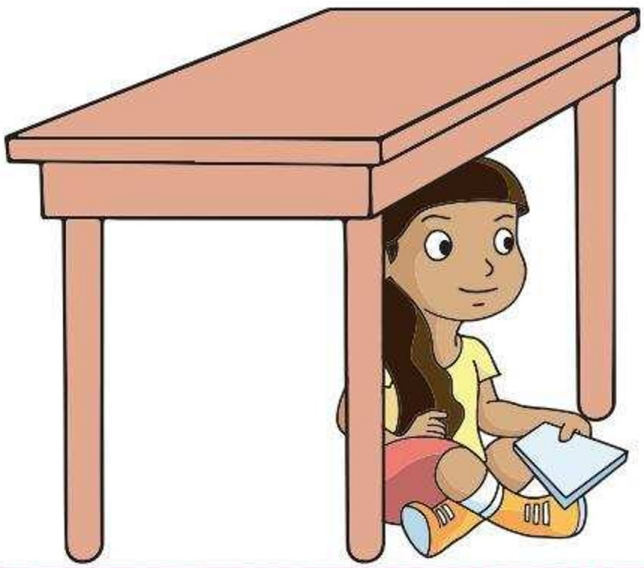

debajo

Abierto – Cerrado

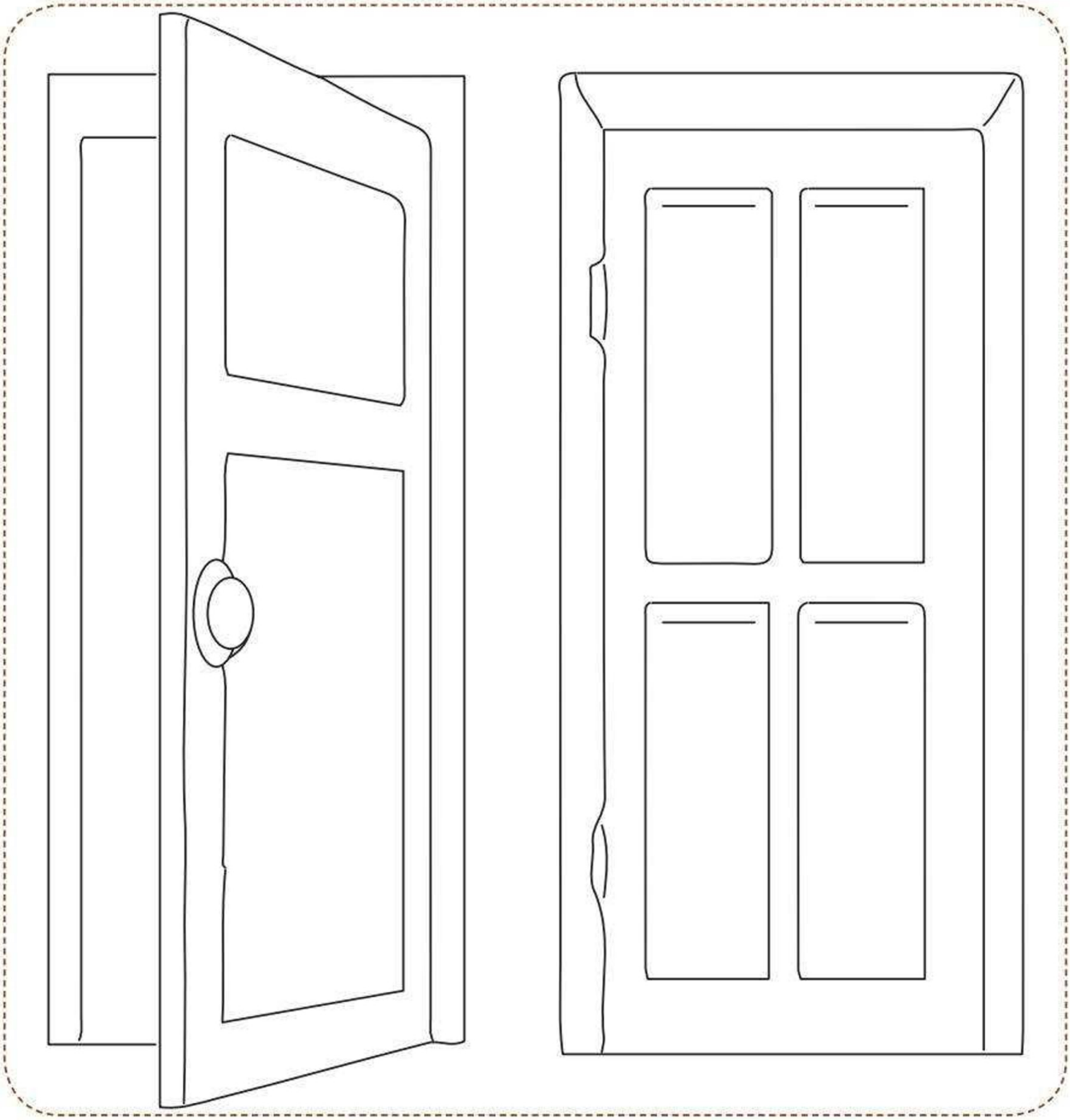

Deja tus huellitas de tempera en la puerta cerrada.

abierto

cerrado

Alto – Bajo

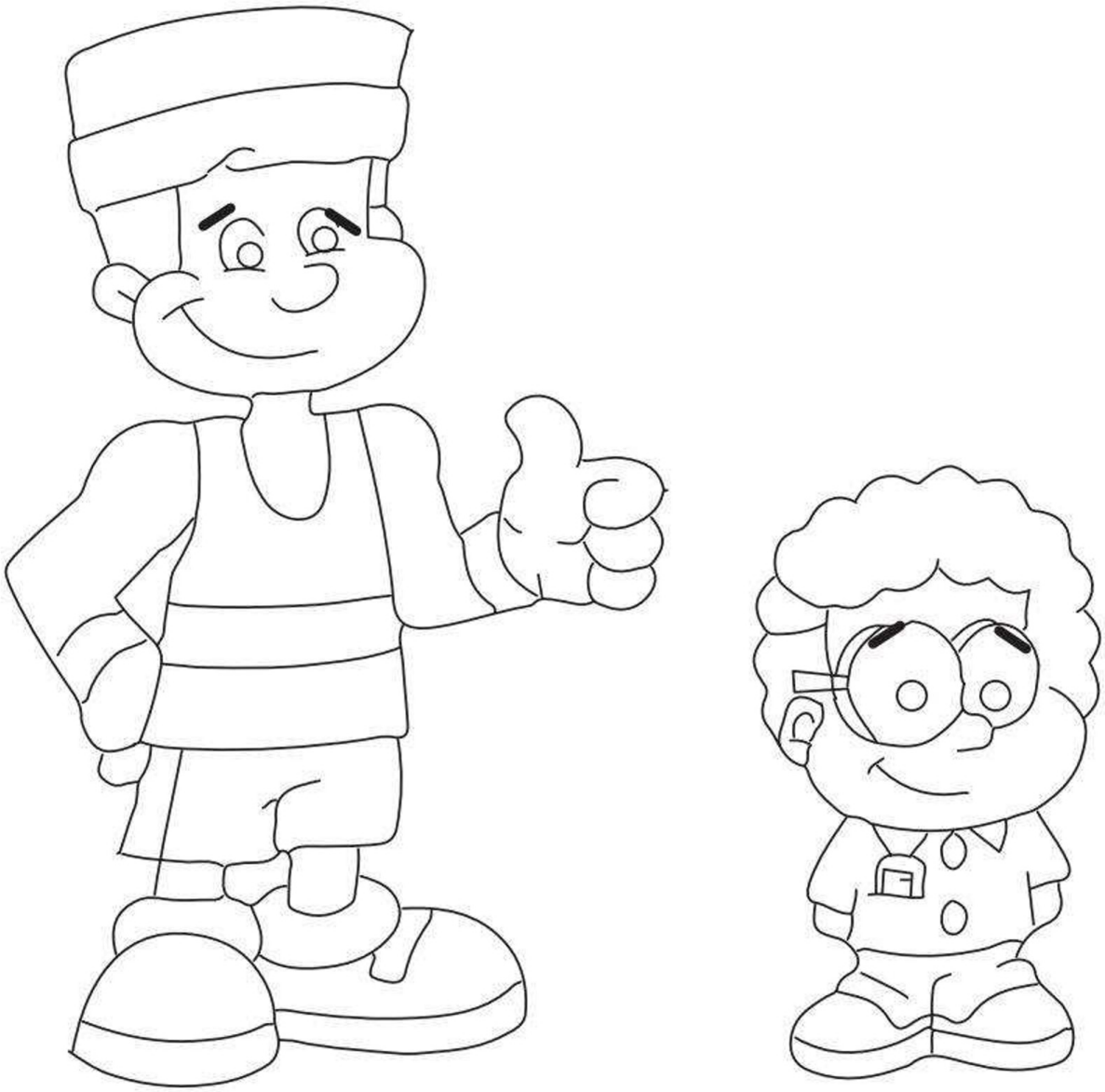

Encierra a la persona alta y marca a la persona baja.

alto

bajo

Blanco

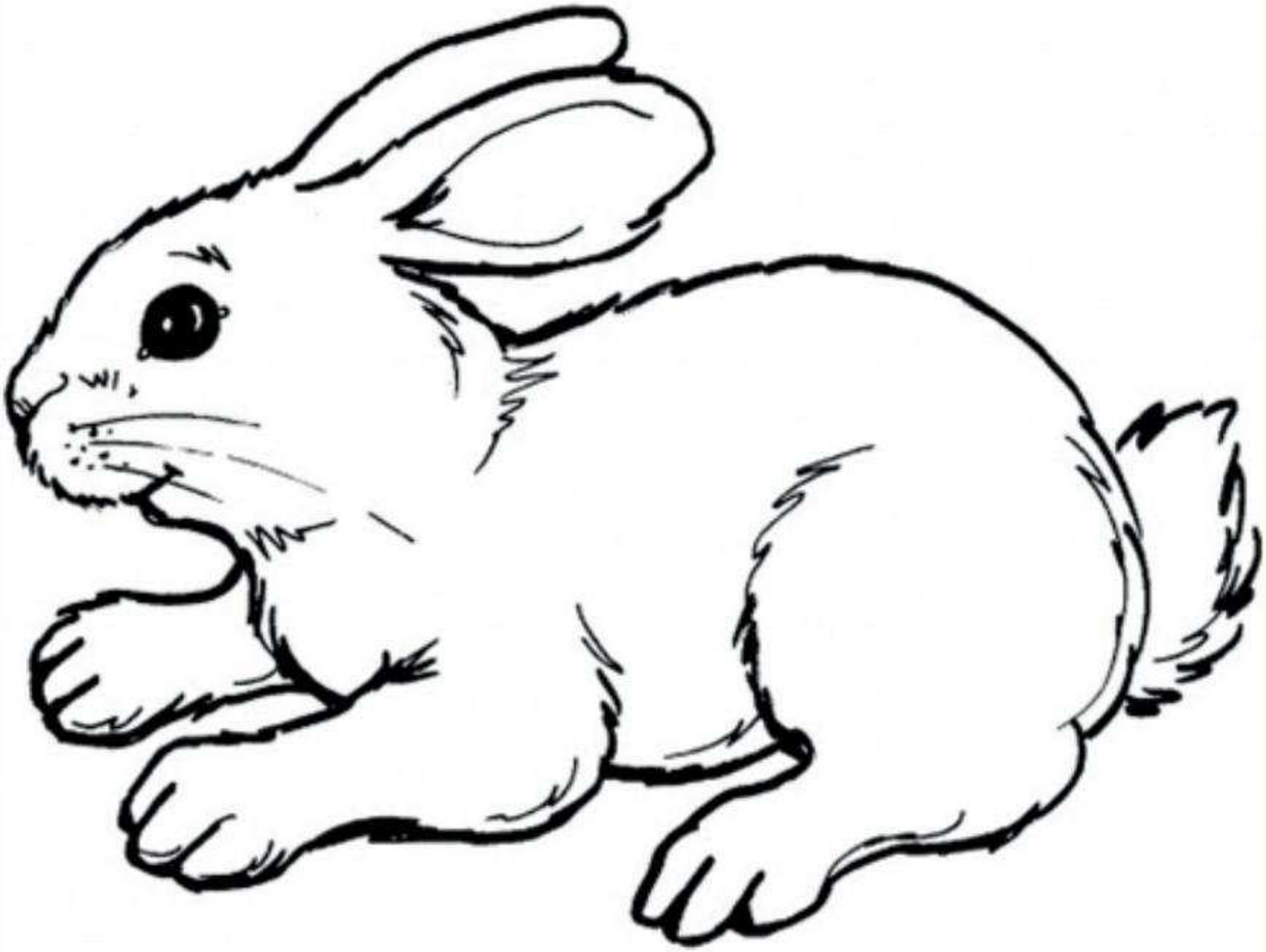

Pega algodón en el conejo.

Negro

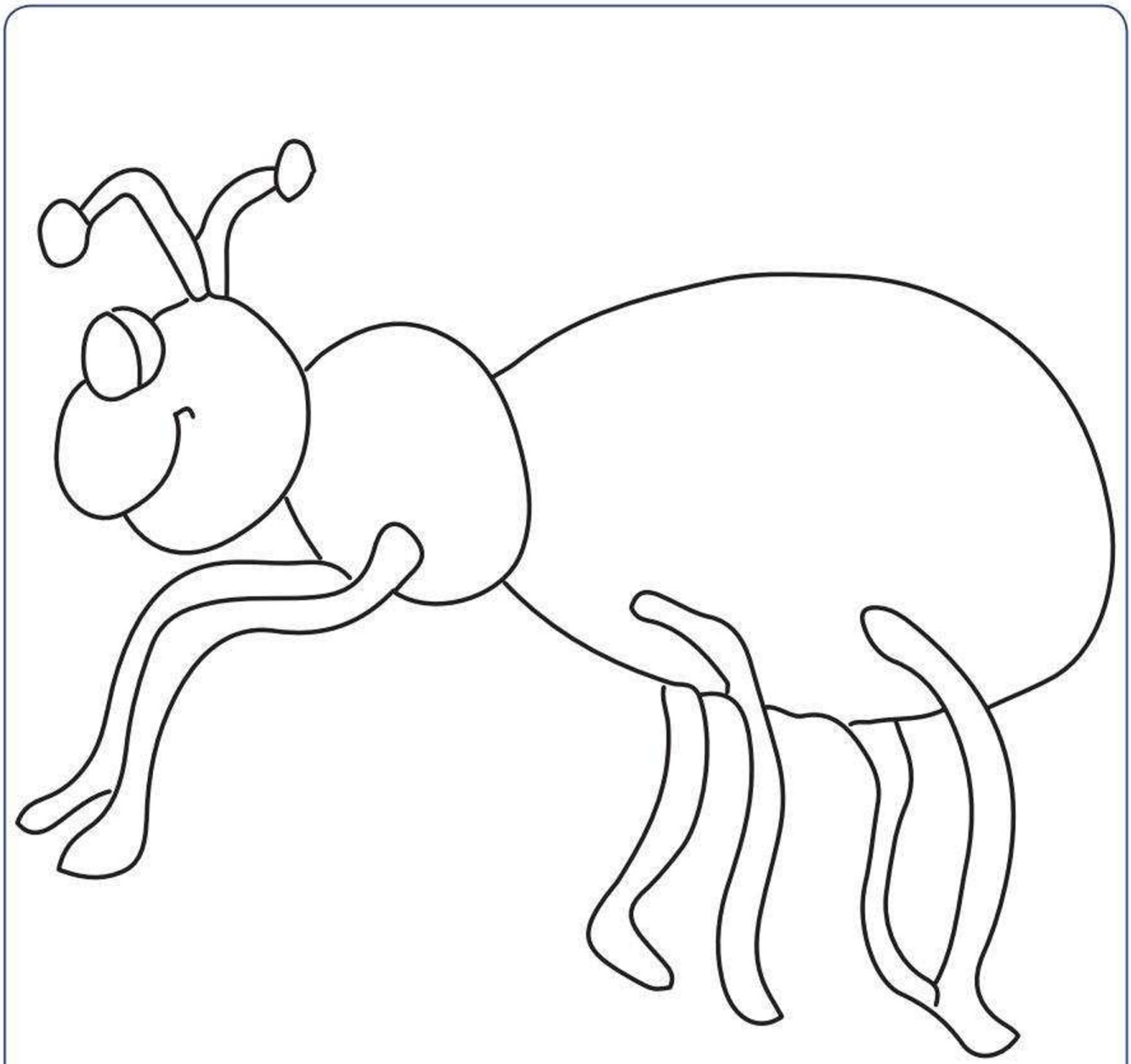

Pinta la hormiga de color negro.

Junto – separado

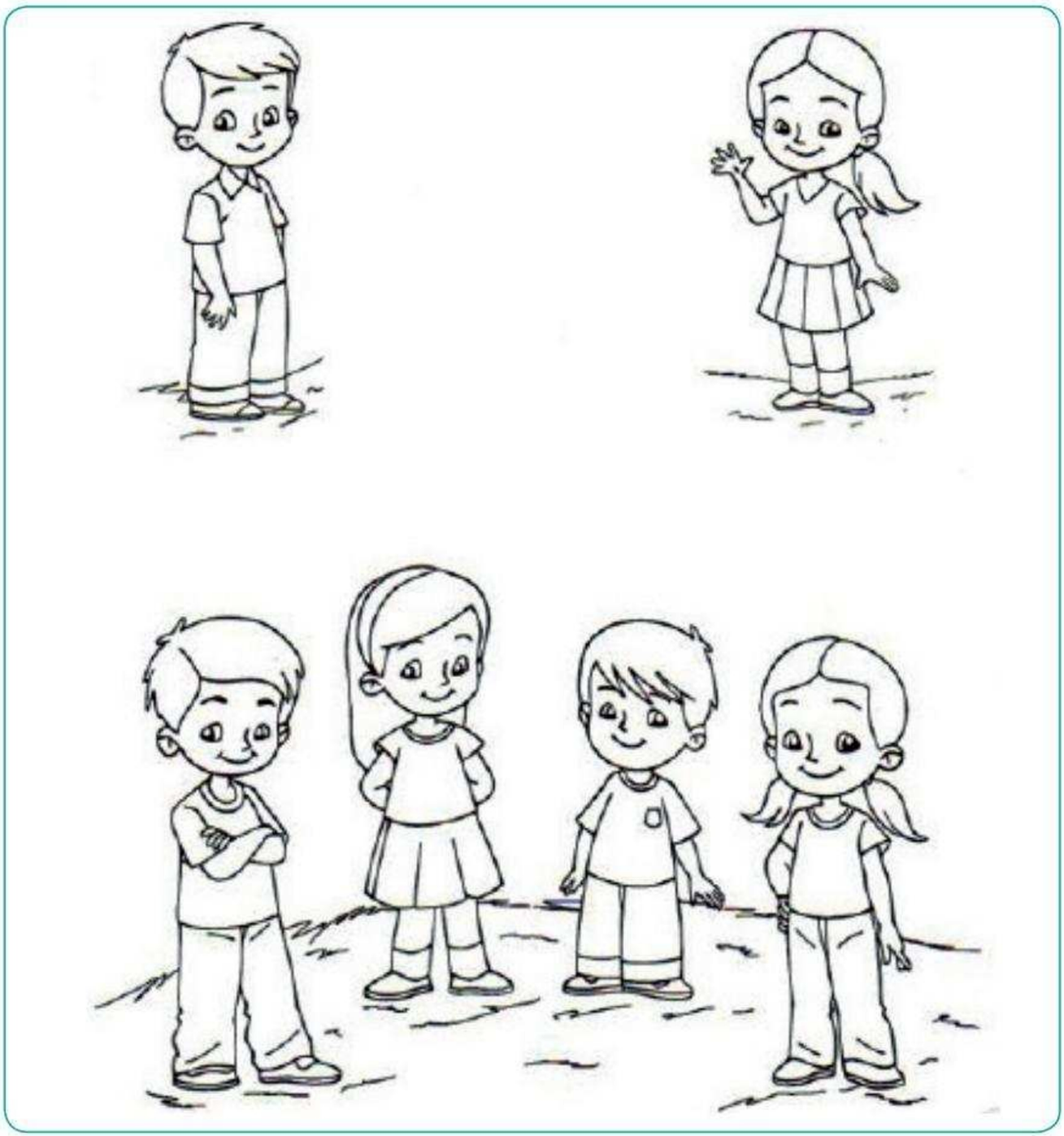

Encierra y colorea a los niños que se encuentran juntos: luego, marca con aspa (X) a los que se hallan separados del grupo.

Muchos – Pocos

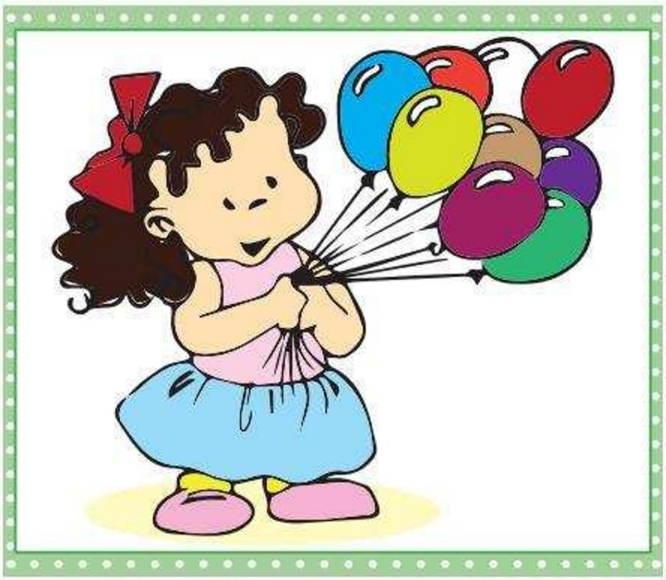

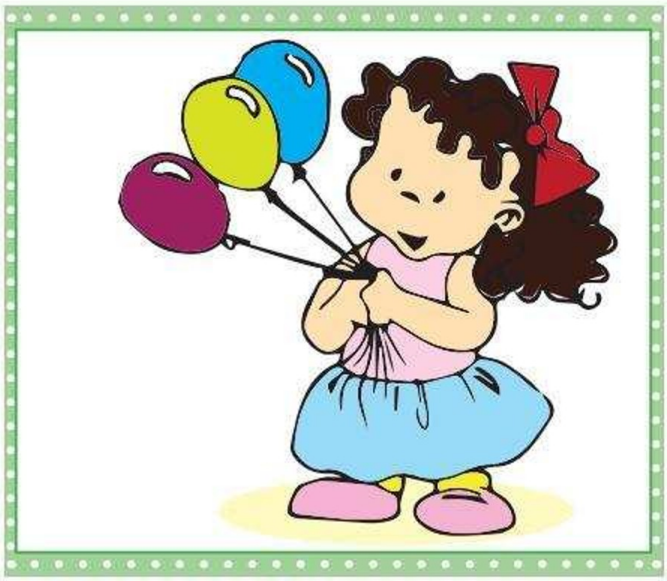

❖ En una alcancía dibuja pocas monedas y en la otra muchas monedas.

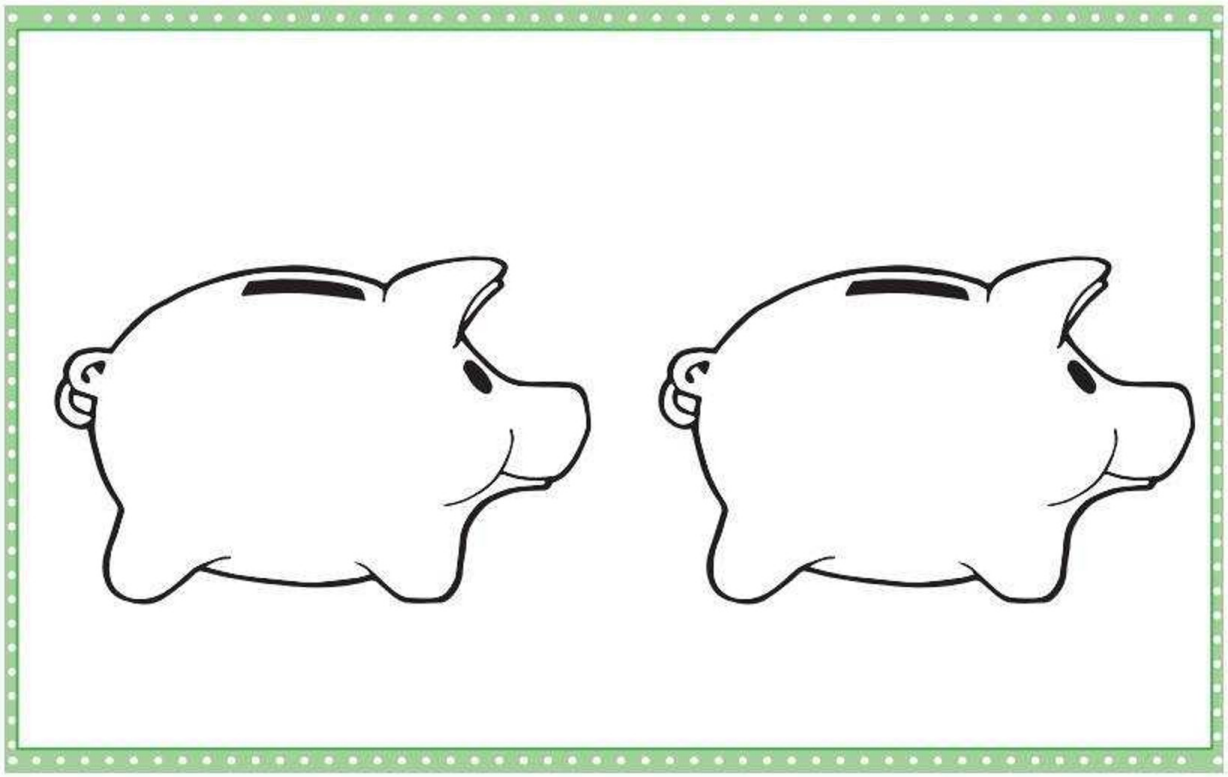

Delante – detrás

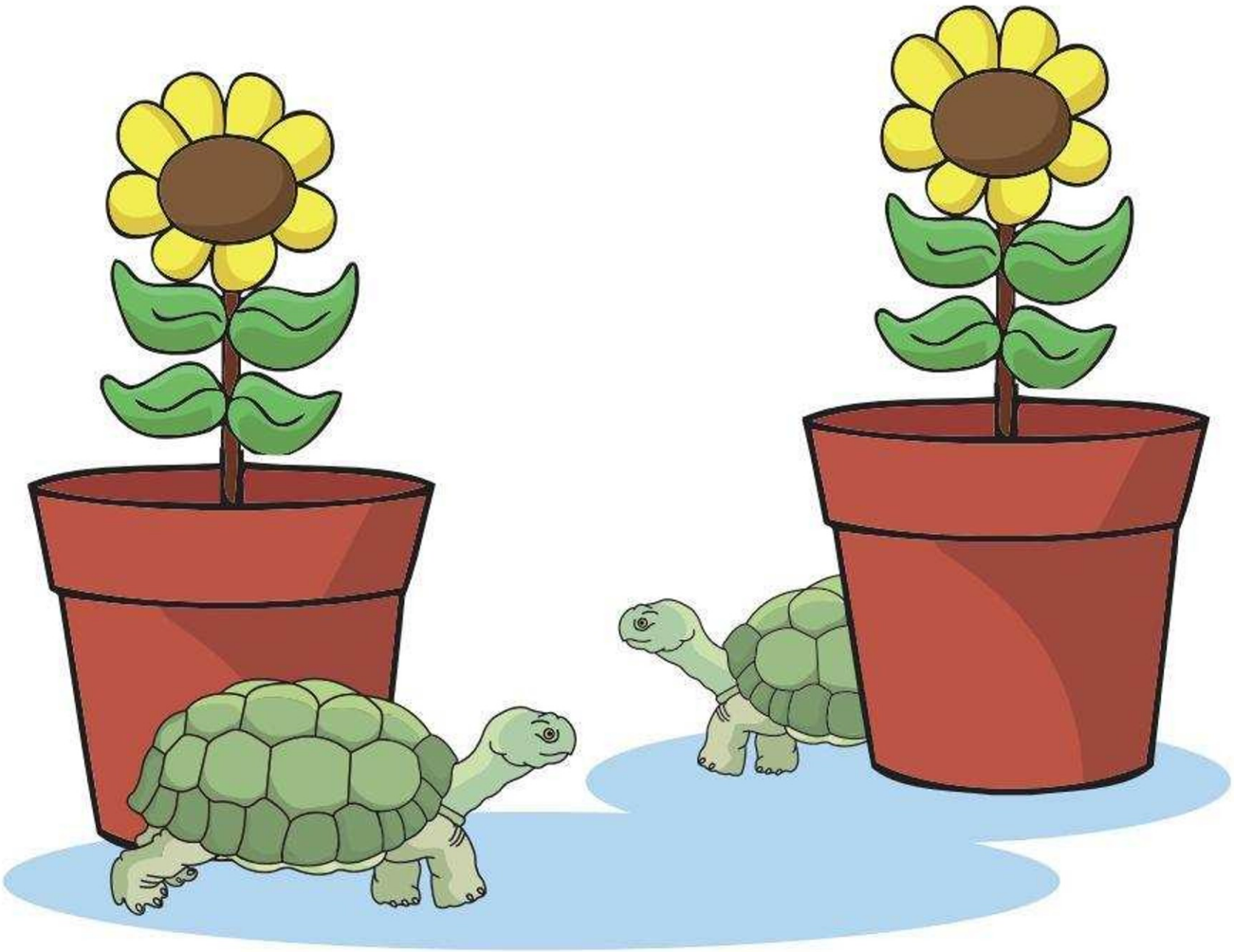

Pega plastilina alrededor del masetero que está delante de la tortuga.

Juguemos con la secuencia de colores

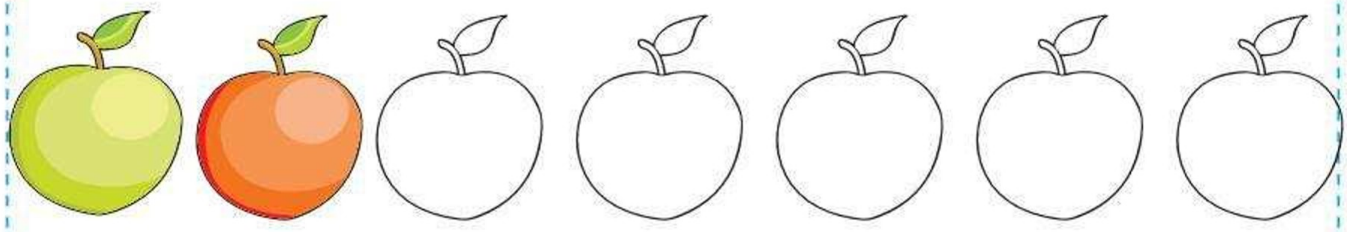

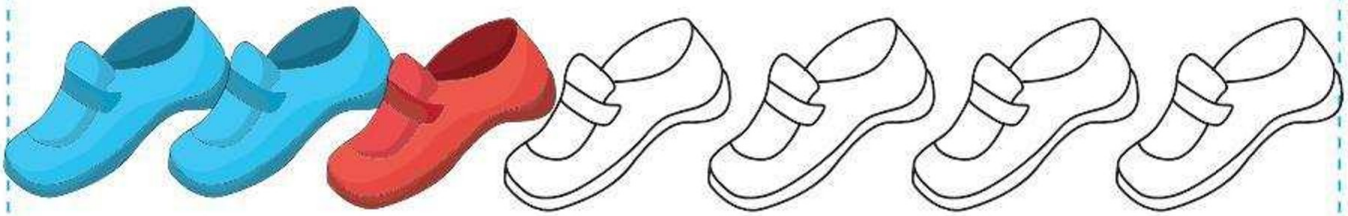

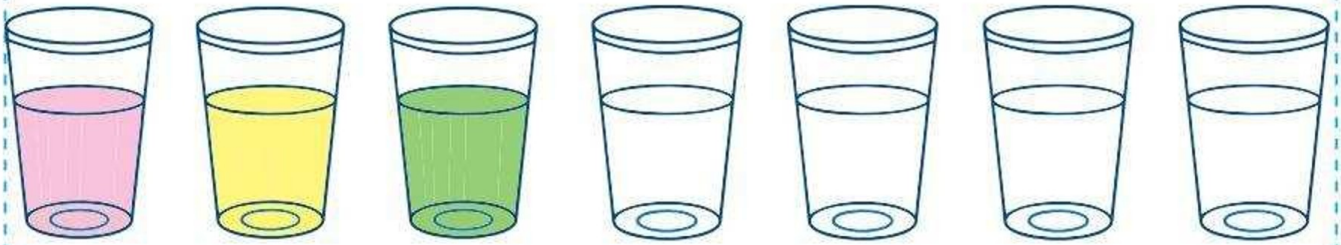

Colorea según la secuencia.

Más – menos

Rodea el grupo que tiene MENOS frutas:

1

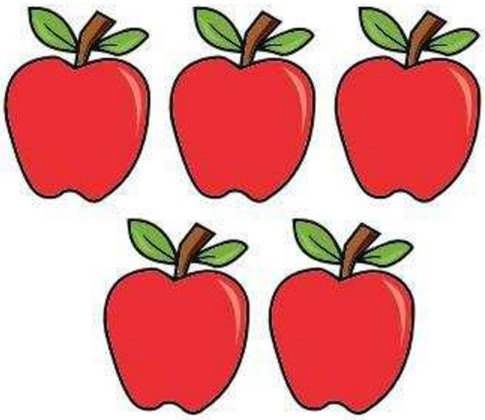

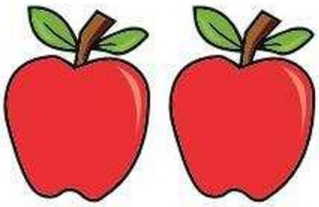

2

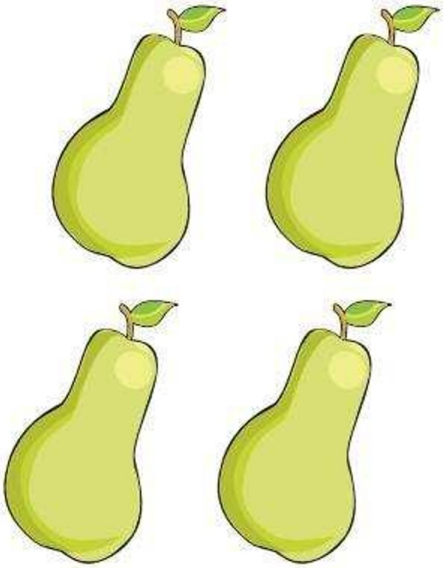

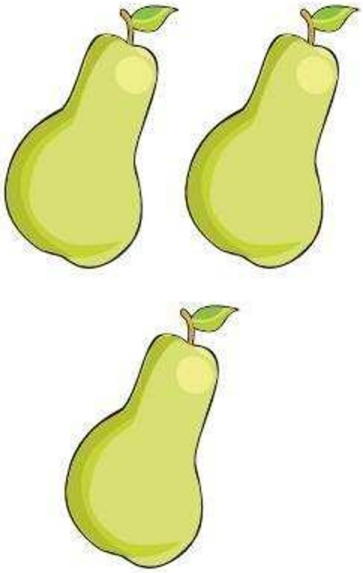

Secuencia de tamaño

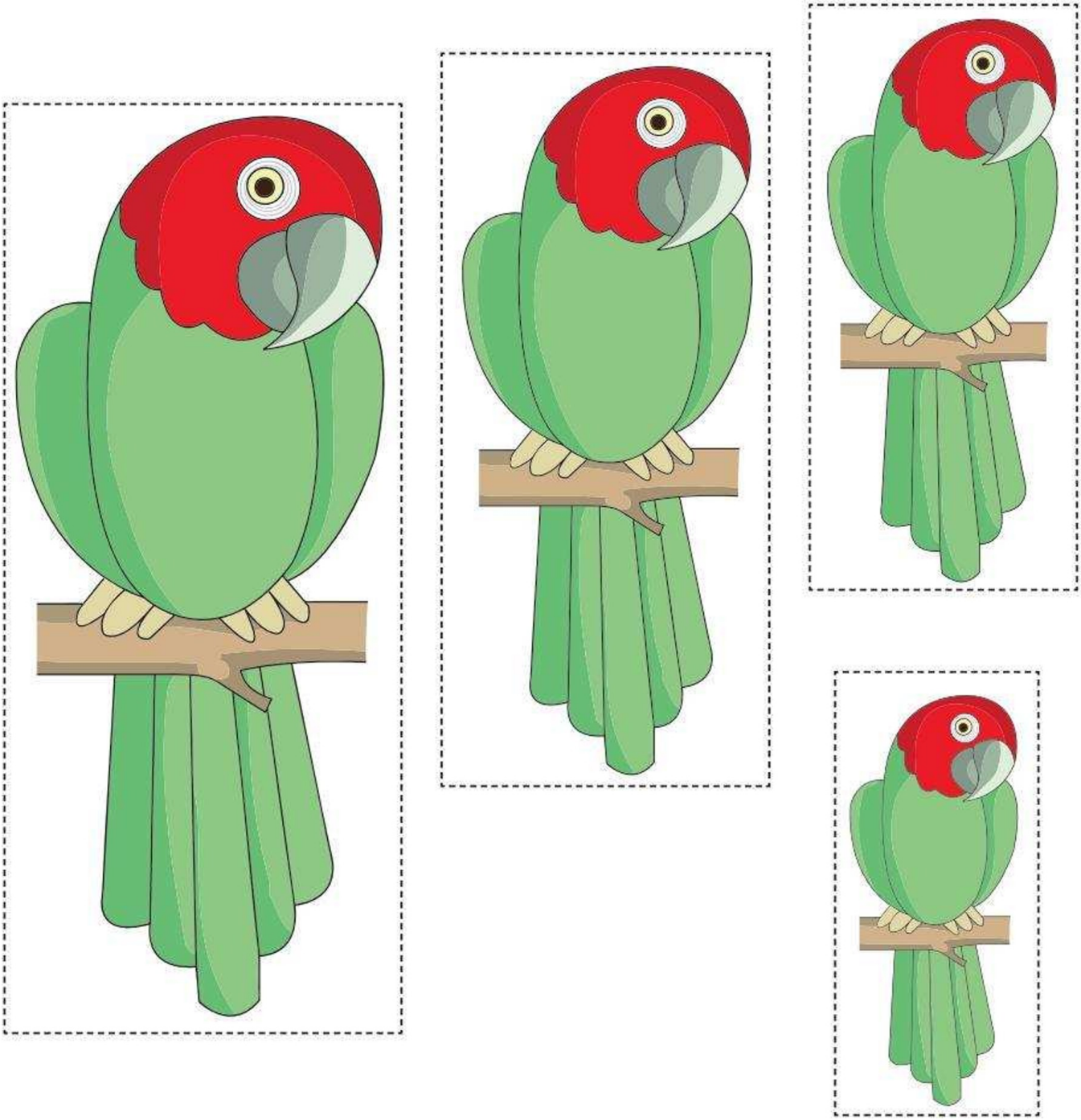

Recorta las imágenes y pega de pequeño a grande.

Juguemos con la secuencia de formas y color

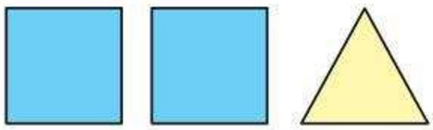

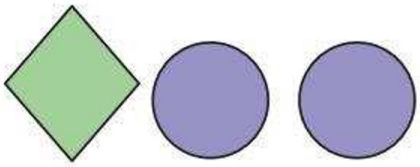

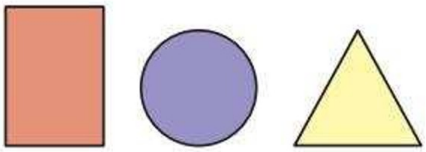

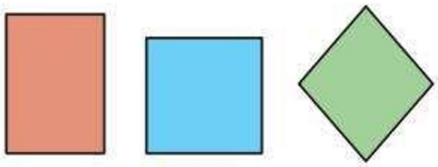

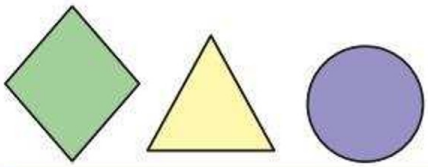

Dibuja según la secuencia teniendo en cuenta las formas.

Secuencia de tamaño y forma

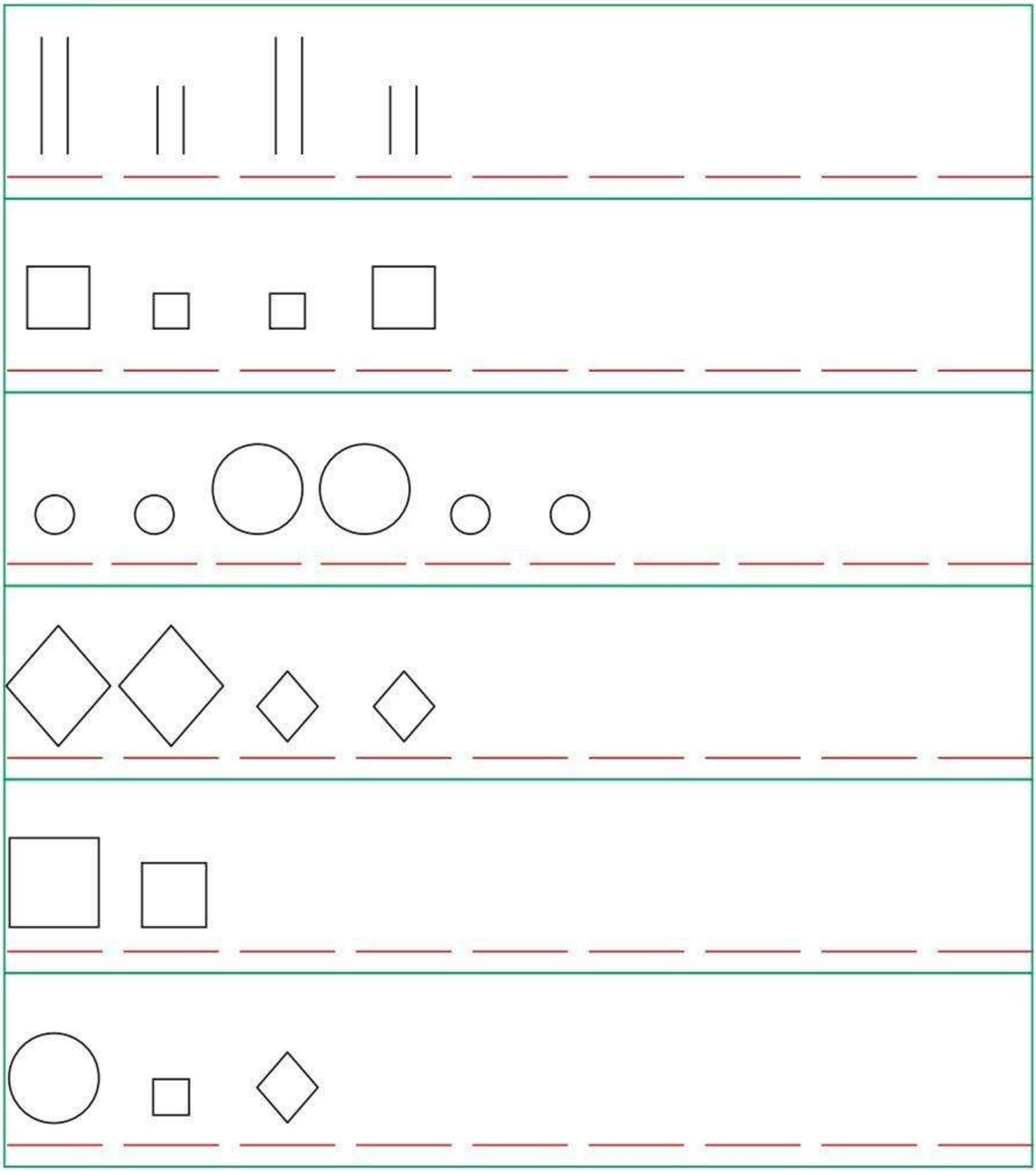

Observa y completa cada secuencia.

Mayor – Menor – Igual (>, <, =)

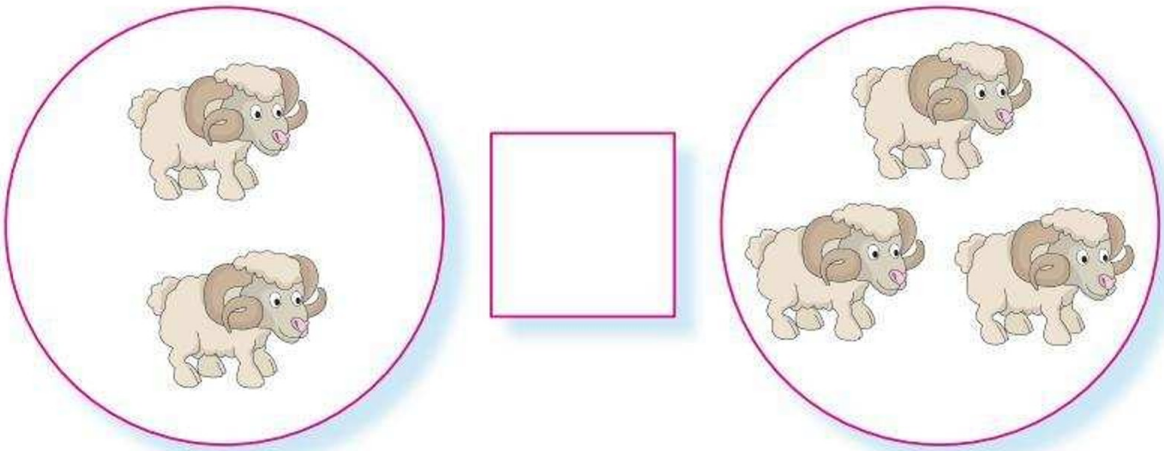

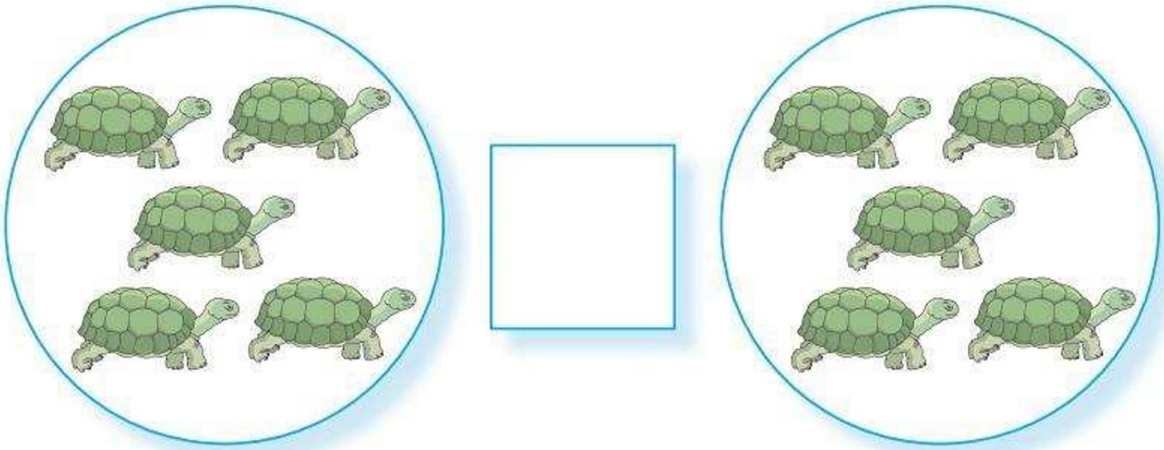

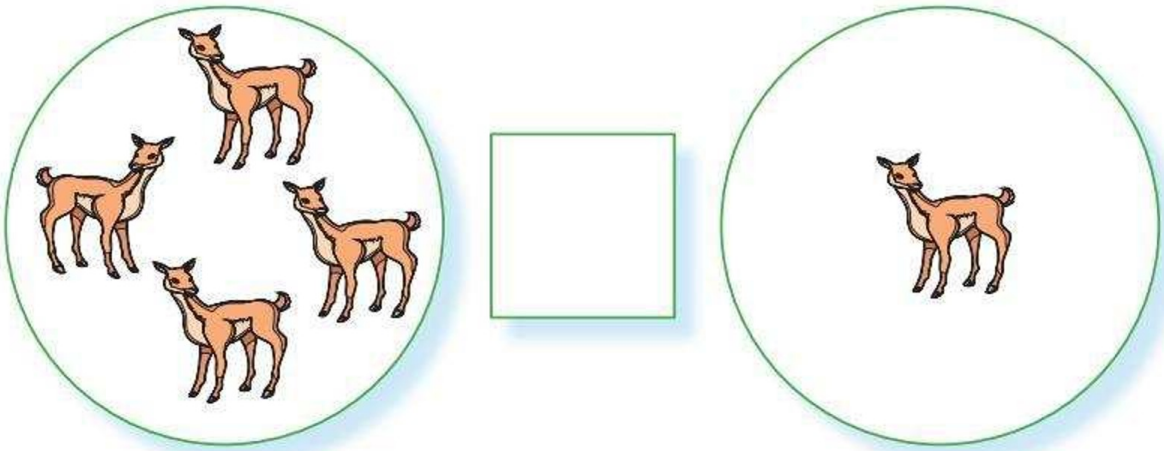

Cuenta y luego coloca el signo.

Números

Juguemos con los numerales y números

Los numerales representan la gráfica, símbolo.	Los números representan la cantidad.

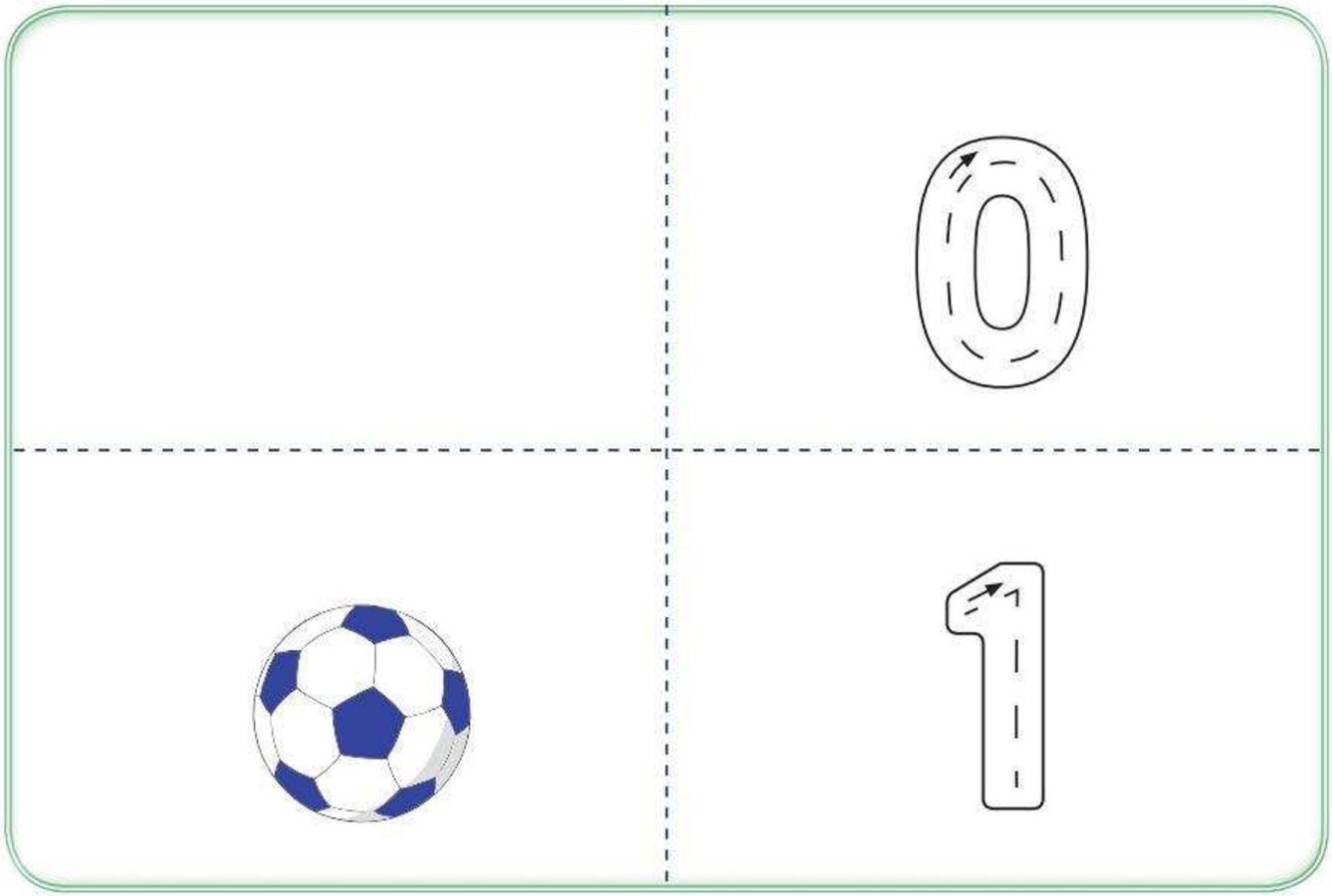

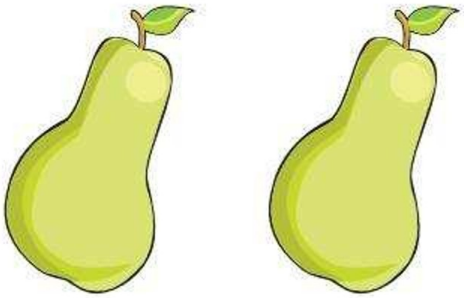

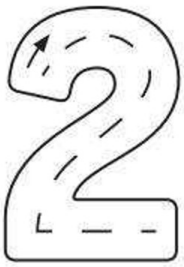

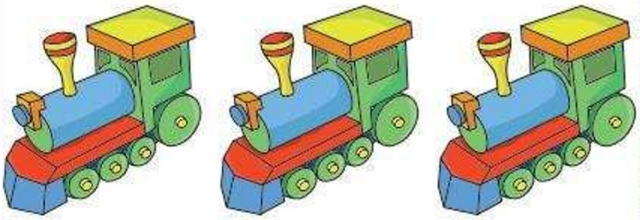

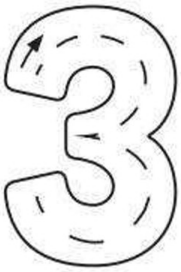

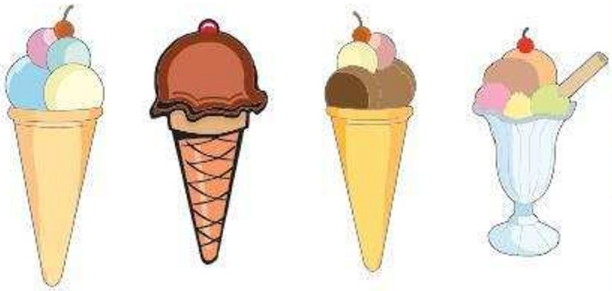

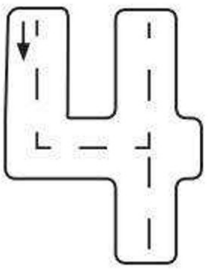

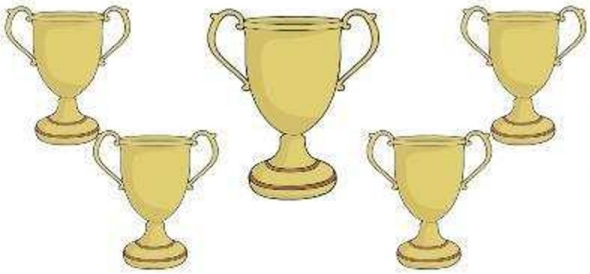

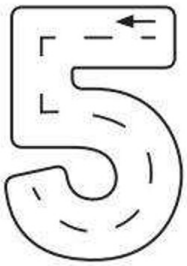

Cuenta colorea y traza.

Unión de numerales del 1 al 5

Une los puntos y colorea.

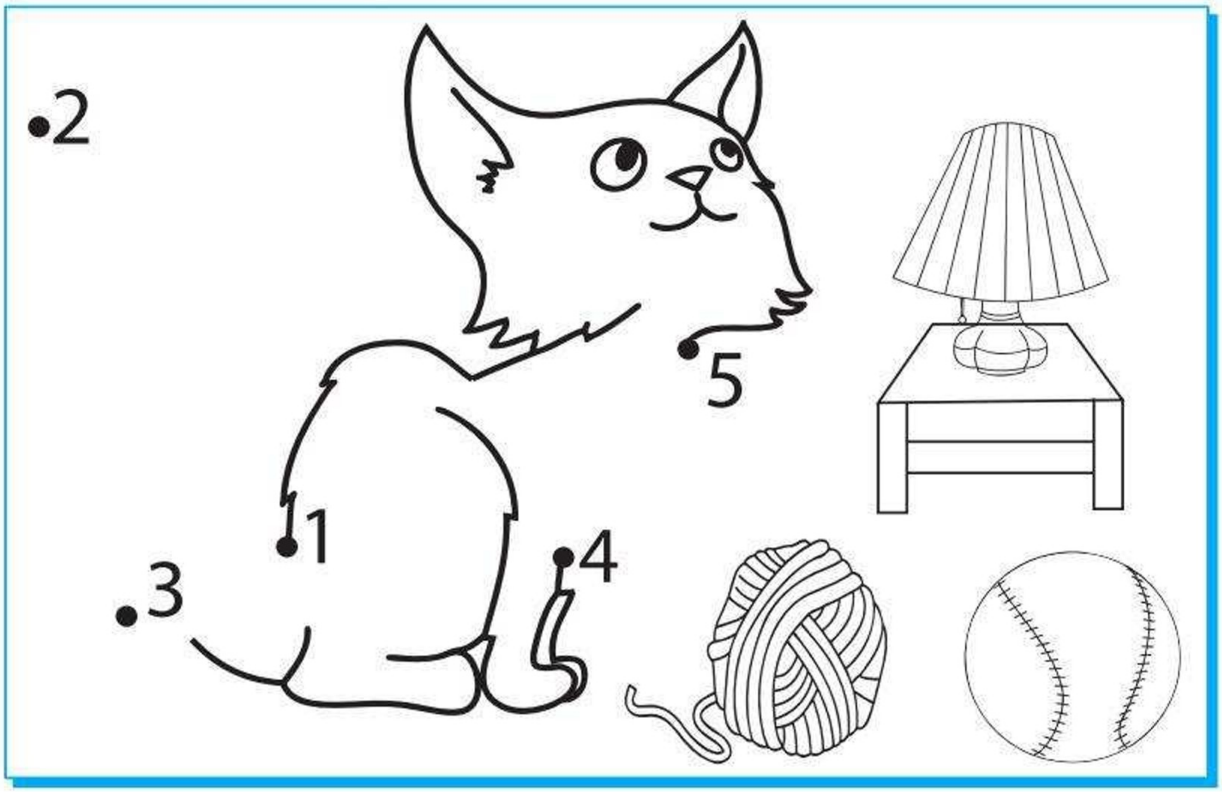

Completa la recta numérica del 1 al 5 saltando con color ■.

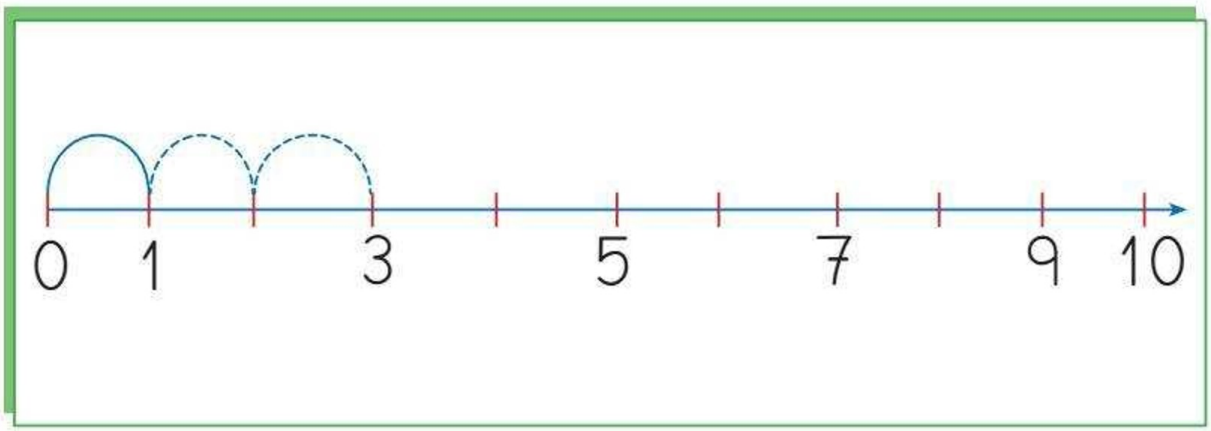

¡A contar!

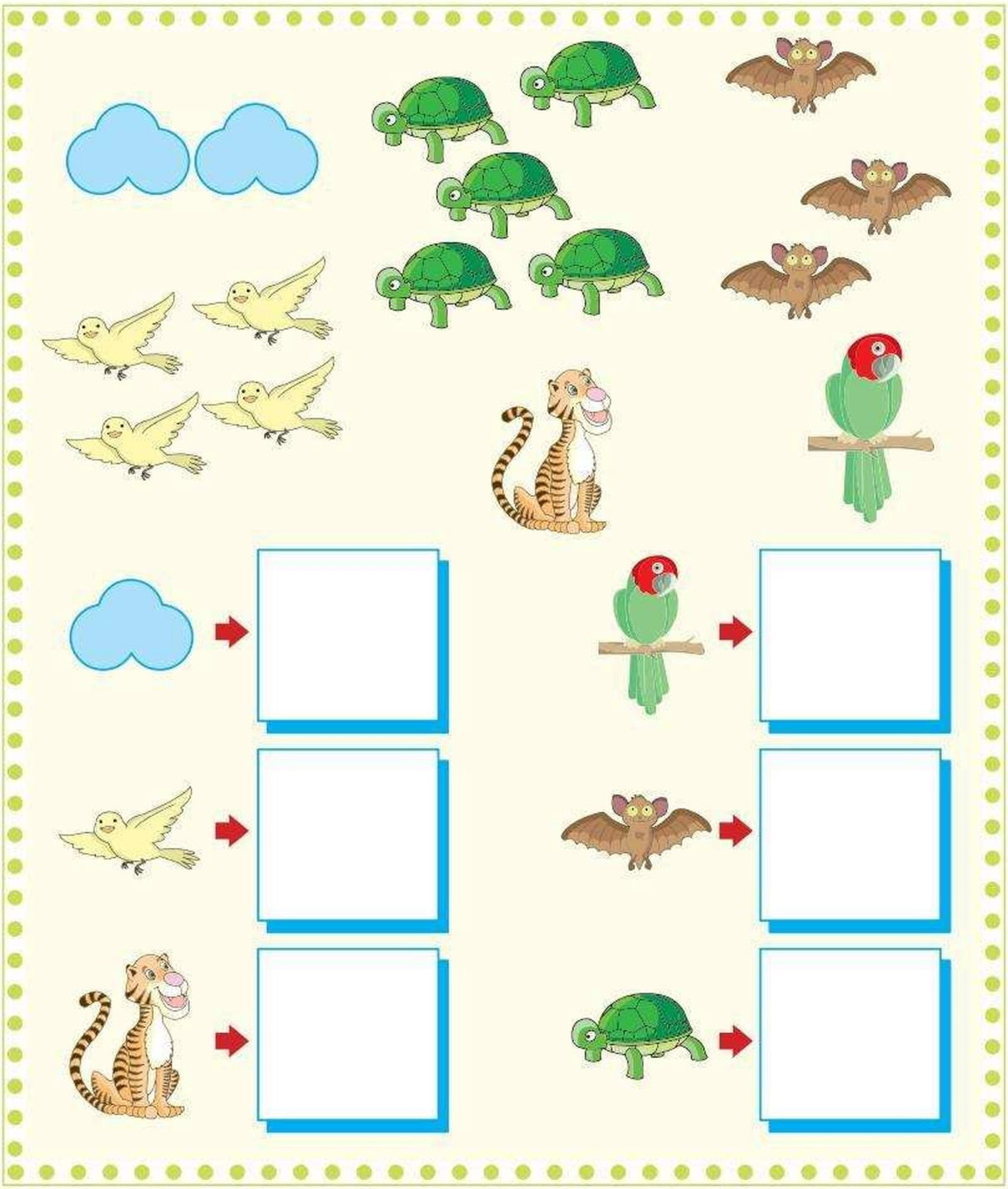

Escribe en el recuadro el numeral que corresponde.

Los numerales del 6 al 10

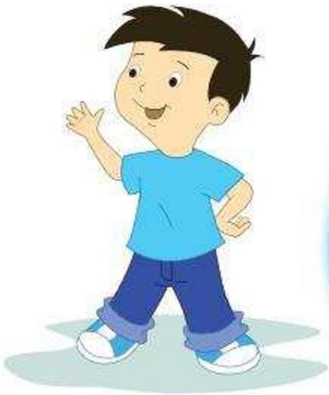

Colorea de ■ el número 7, de ■ el número 10, de ■ el número 9, de ■ el número 8 y de ■ el número 6.

10

6

9

7

8

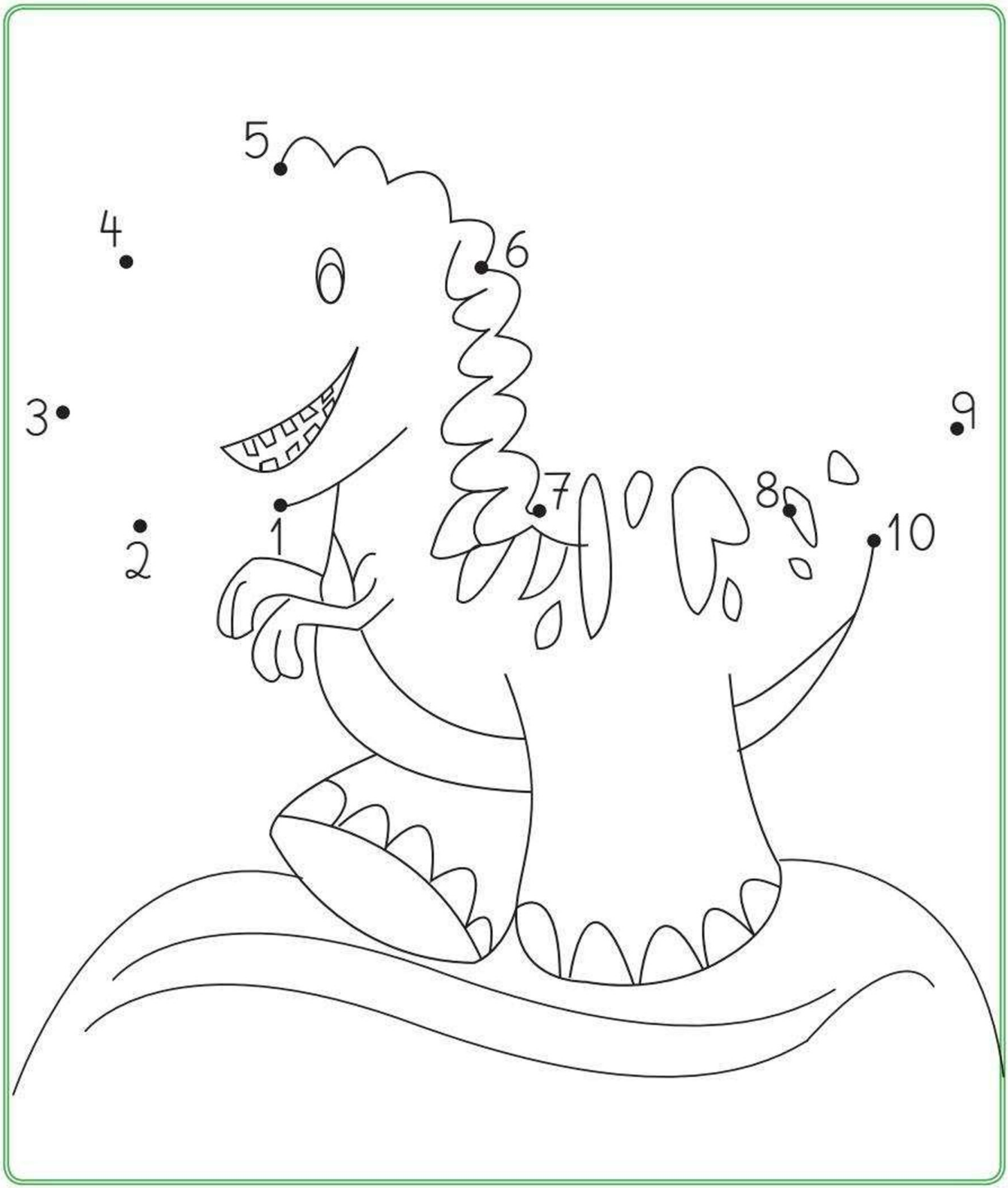

Une los puntos luego colorea.

¿ Qué numeral falta ?

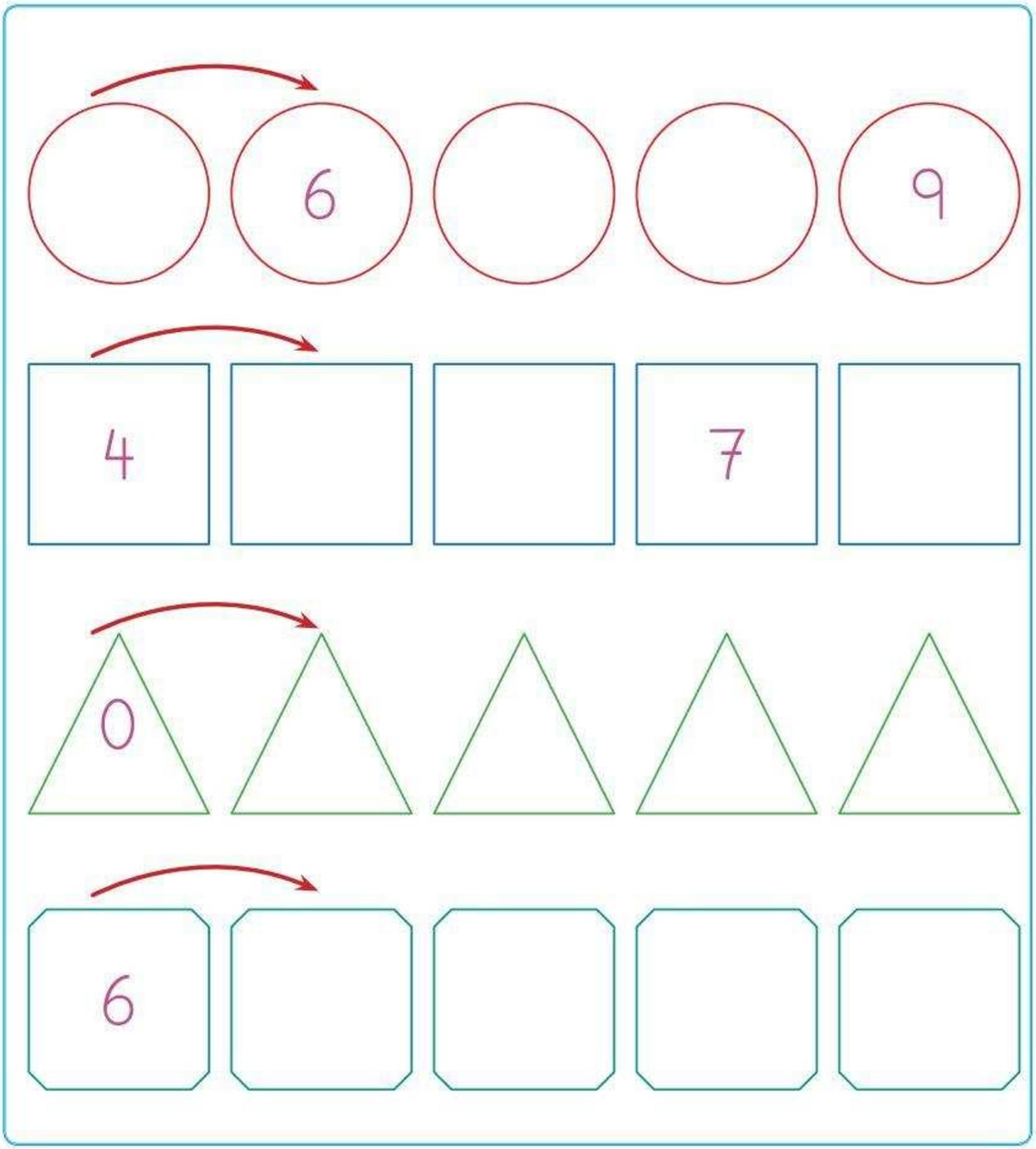

Escribe el numeral que falta para completar en cada serie.

Del uno al diez

Cuenta y relaciona según corresponda cada número.

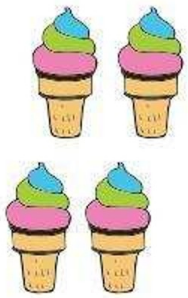

3

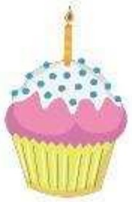

5

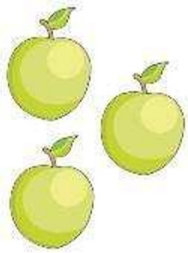

4

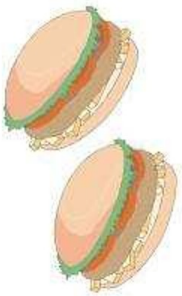

1

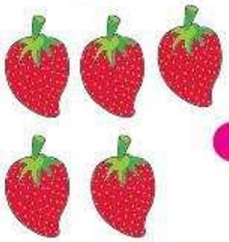

2

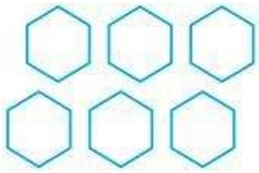

8

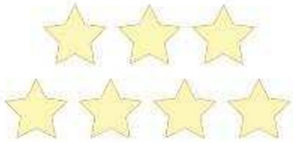

9

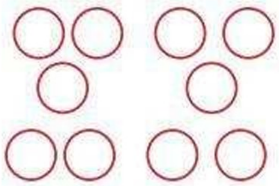

7

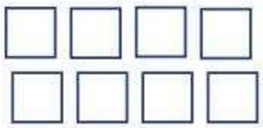

6

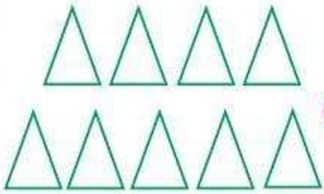

10

¡A contar!

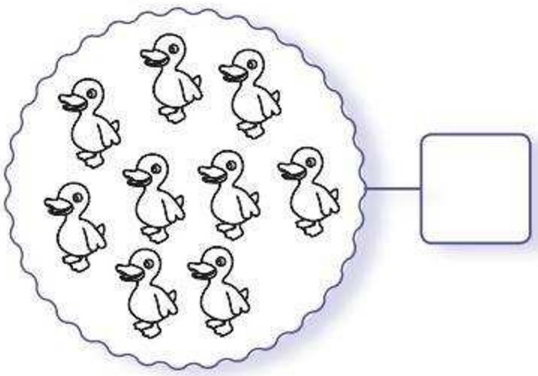

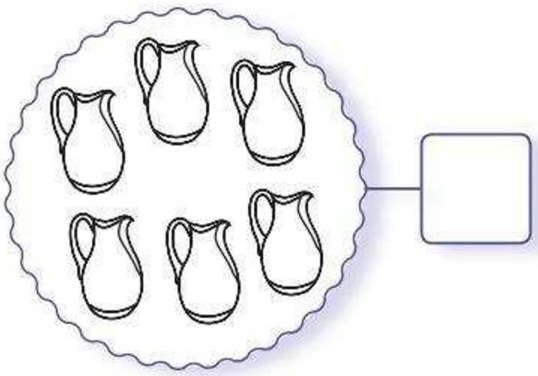

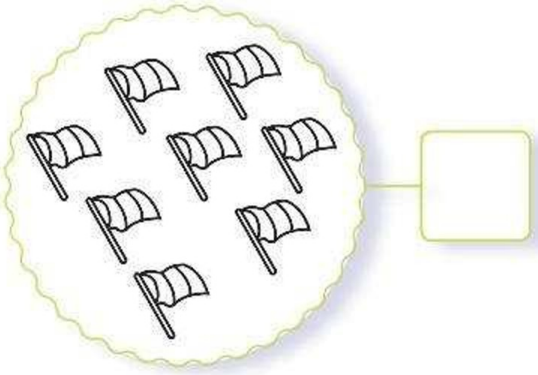

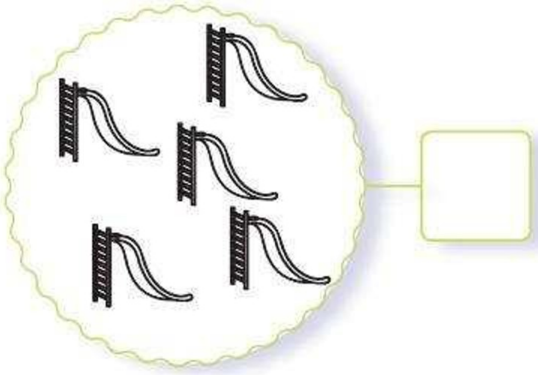

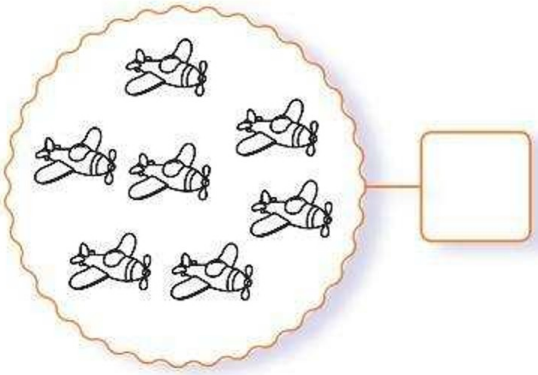

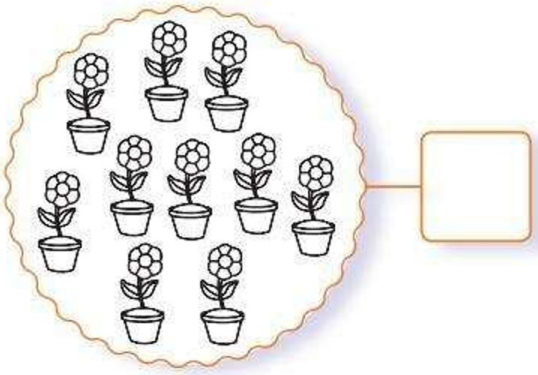

Cuenta y escribe el numeral que corresponde luego colorea.

La decena

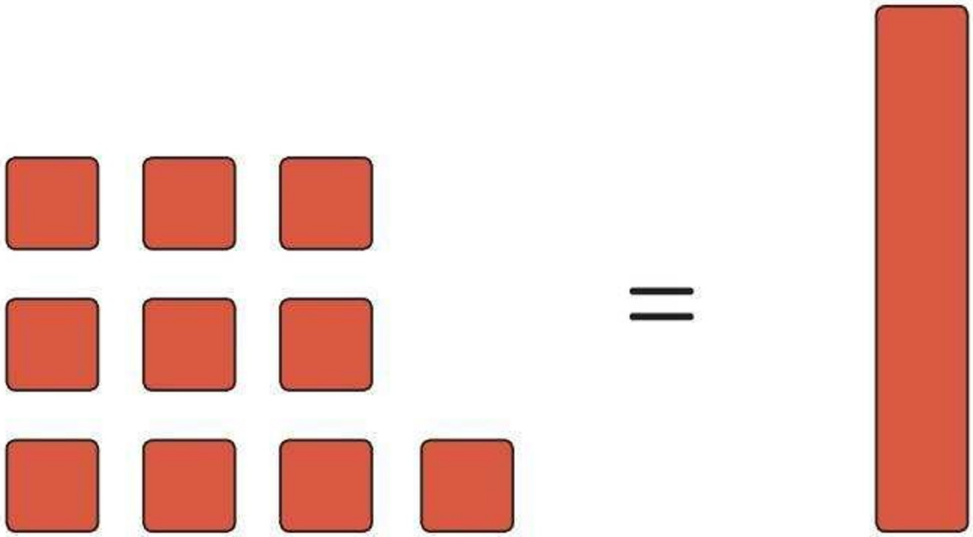

10 unidades

1 decena

Decena	Unidades
1	0

10 unidades una decena

Una decena son 10 unidades.

1 decena = 10 unidades <..> 1D =10U

La decena

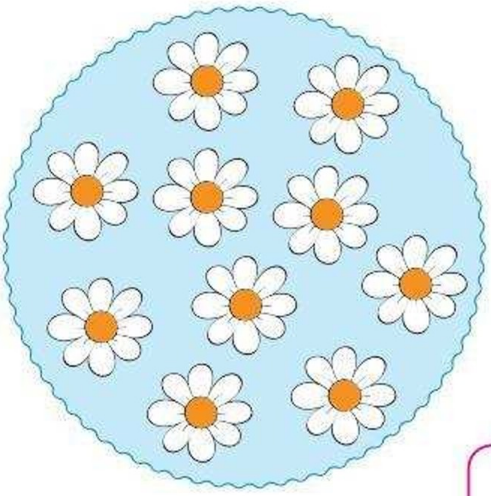

En cada recuadro agrupa los elementos de 10 en 10; luego, escribe el número de decenas que encontraste:

Decena	Unidades
1	0

10 unidades = 1 decena

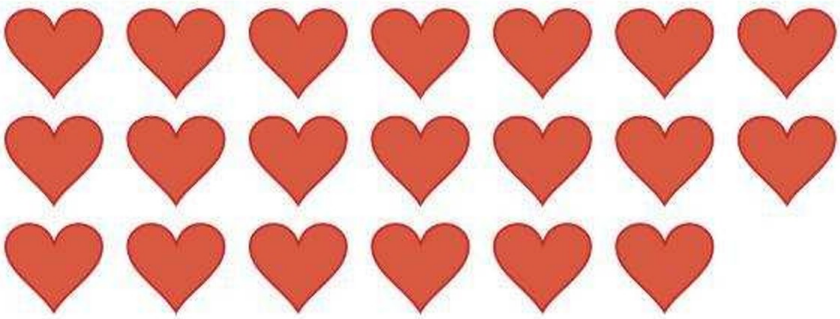

decenas

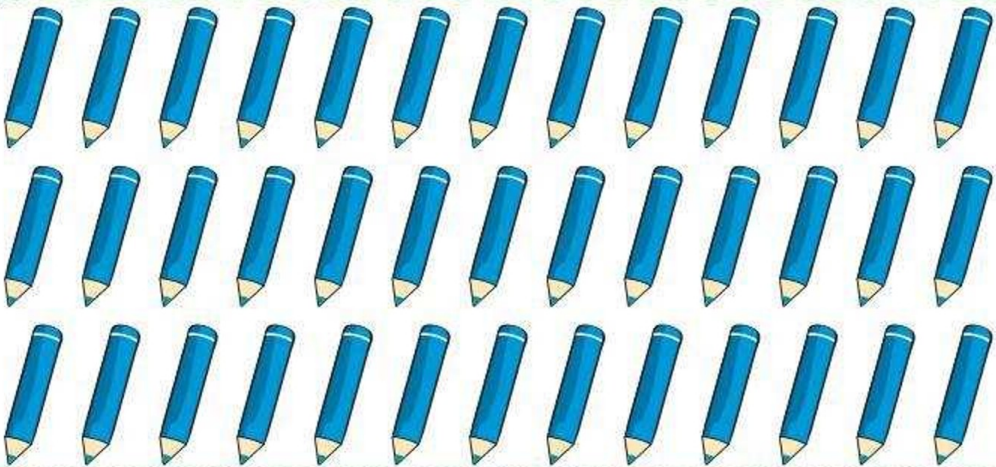

decenas

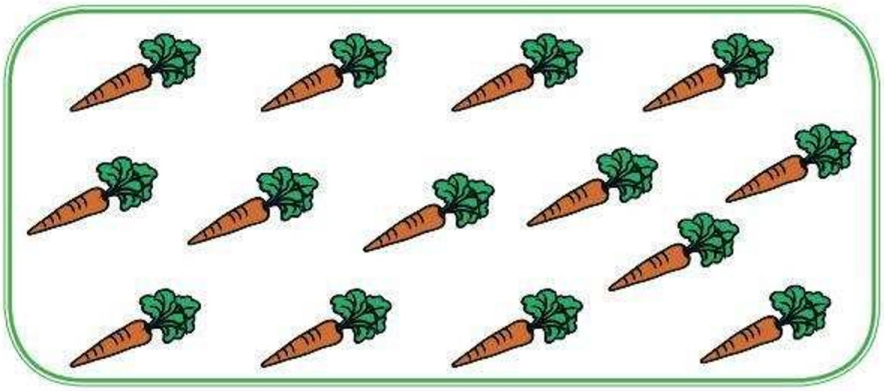

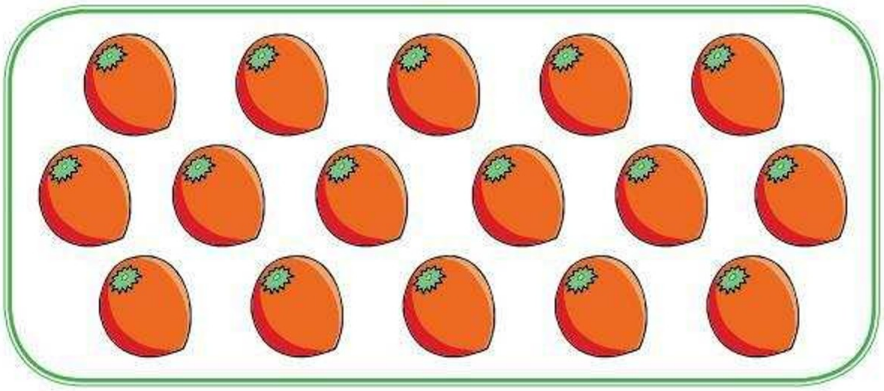

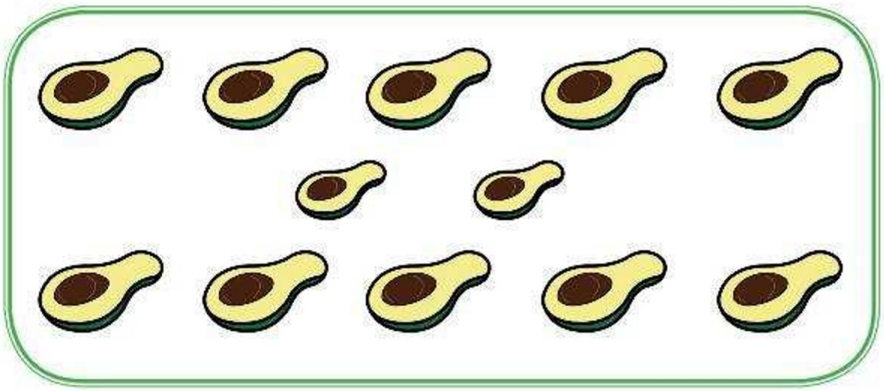

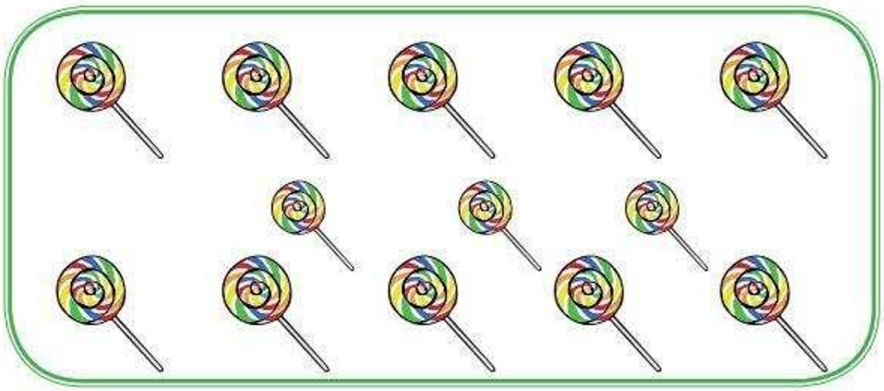

Rodea una decena y escribe cuántos hay.

Anterior

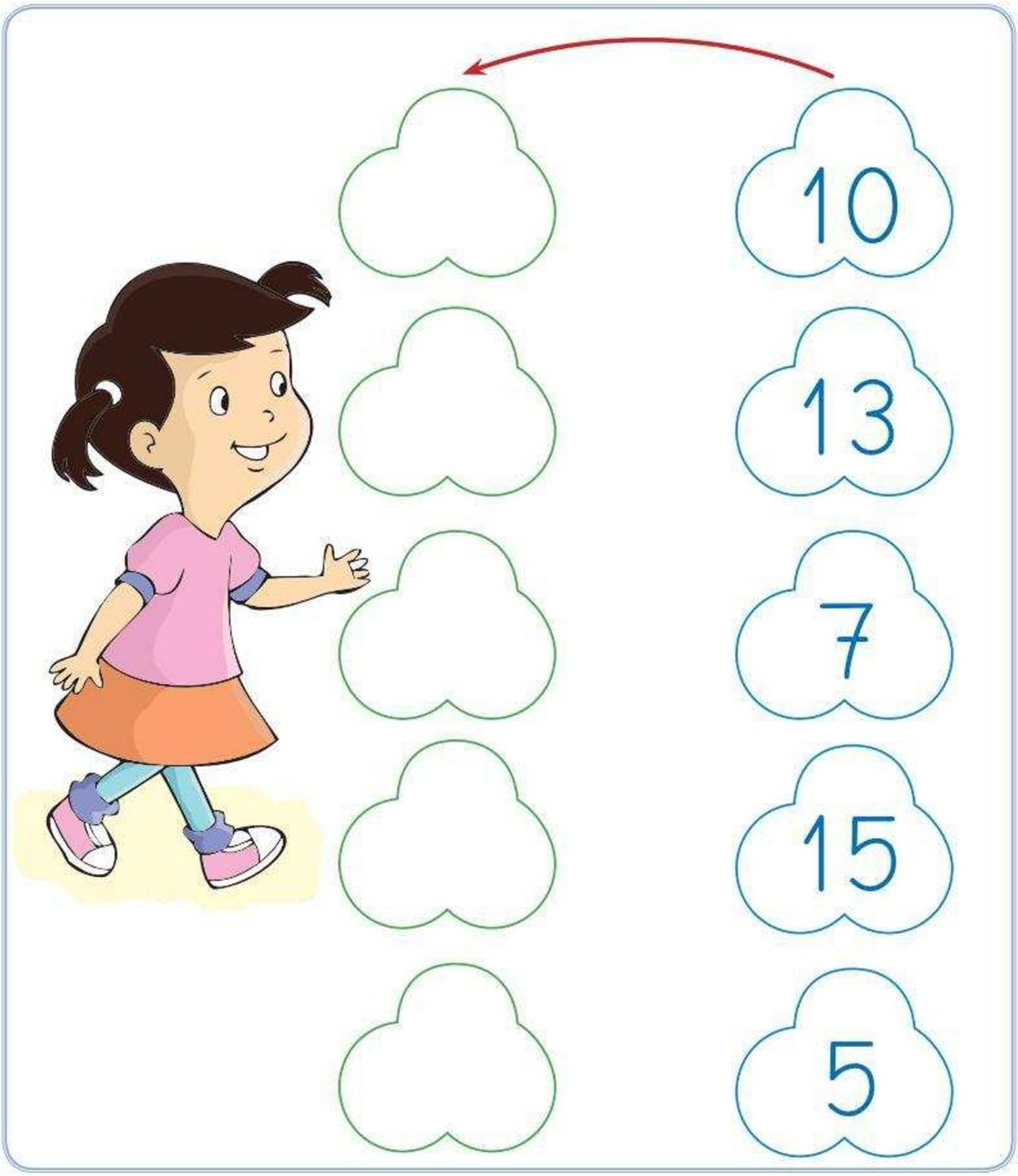

Escribe el numeral anterior.

Posterior

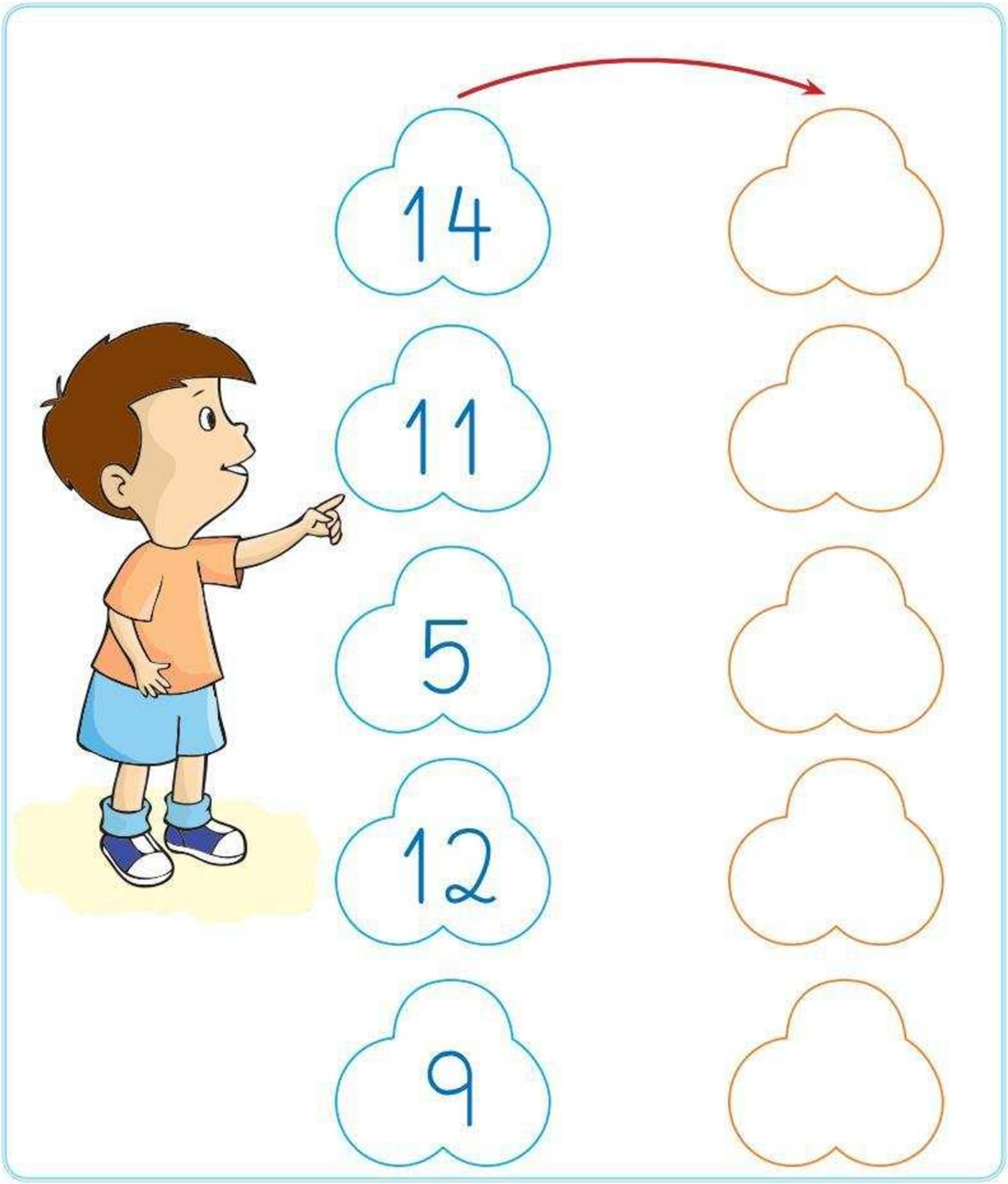

Escribe el numeral posterior.

Entre

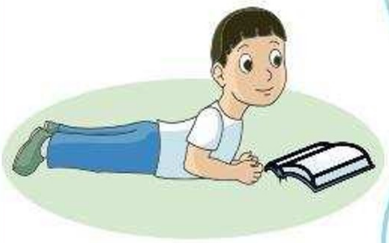

Escribe el numeral que esta entre.

14 ☐ 16

11 ☐ 13

9 ☐ 11

5 ☐ 7

18 ☐ 20

Anterior y Posterior

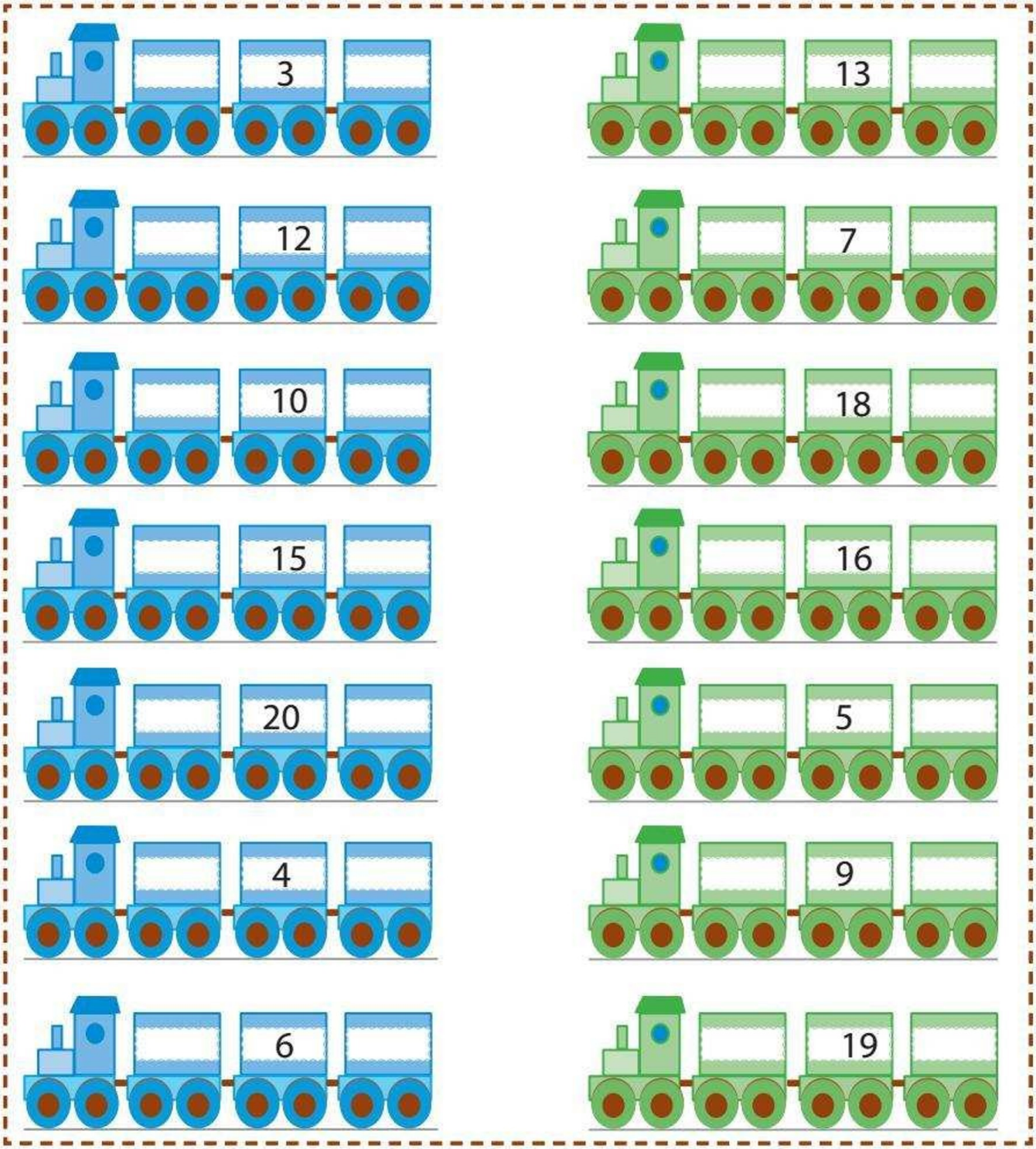

Escribe los números, según corresponde.

Cuenta

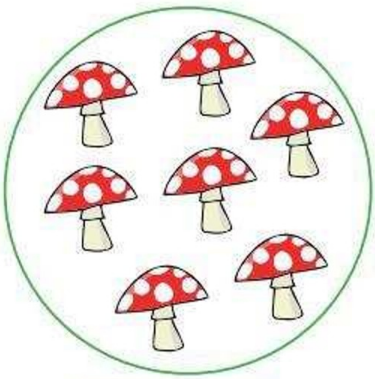

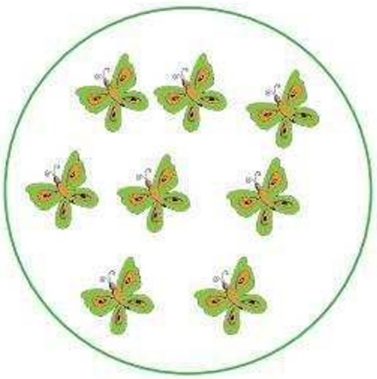

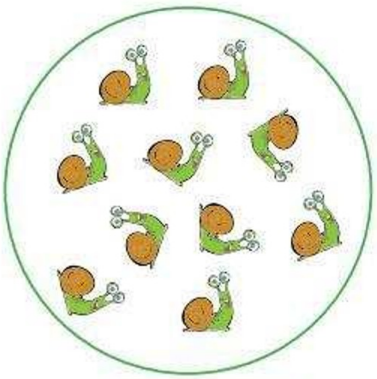

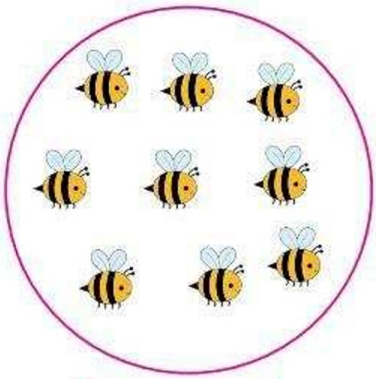

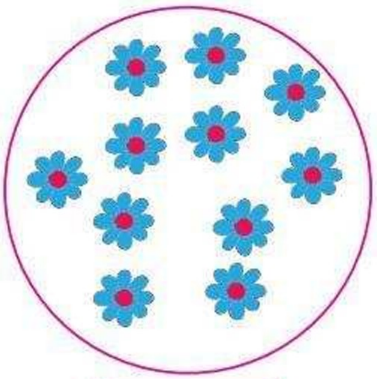

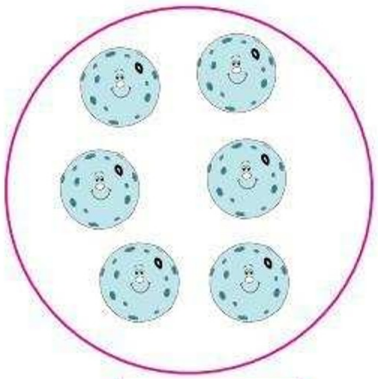

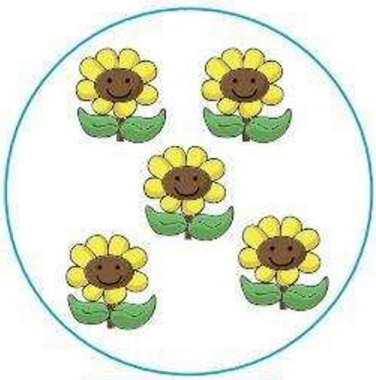

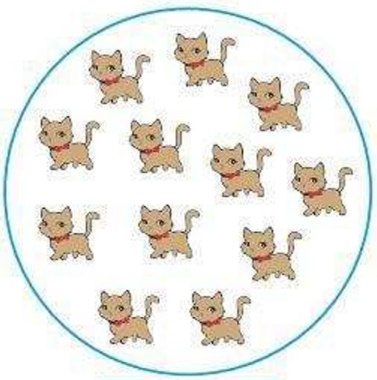

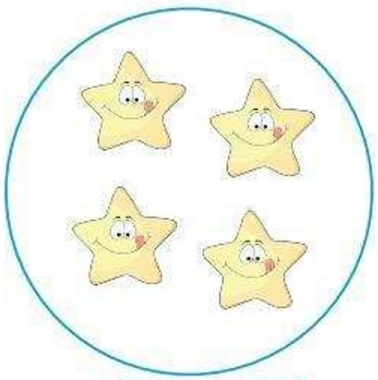

Cuenta los elementos de cada conjunto de figuras y escribe en el recuadro el número correspondiente.

Absurdos

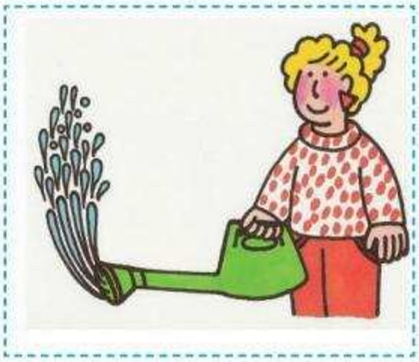

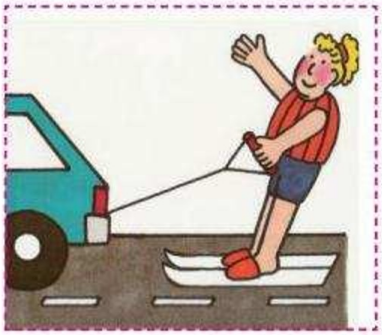

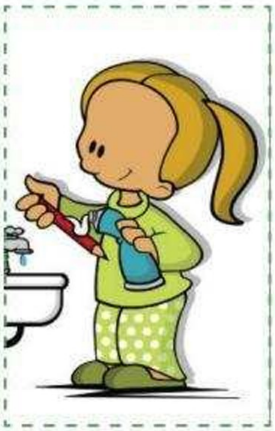

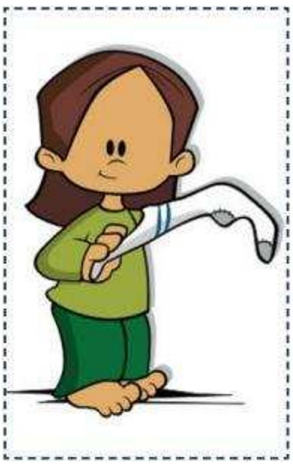

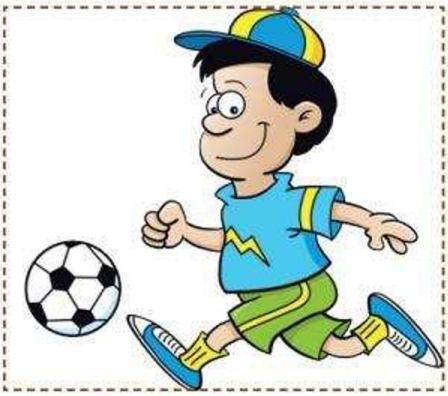

Observa y encierra las imágenes absurdas que encuentras.

Lateralidad

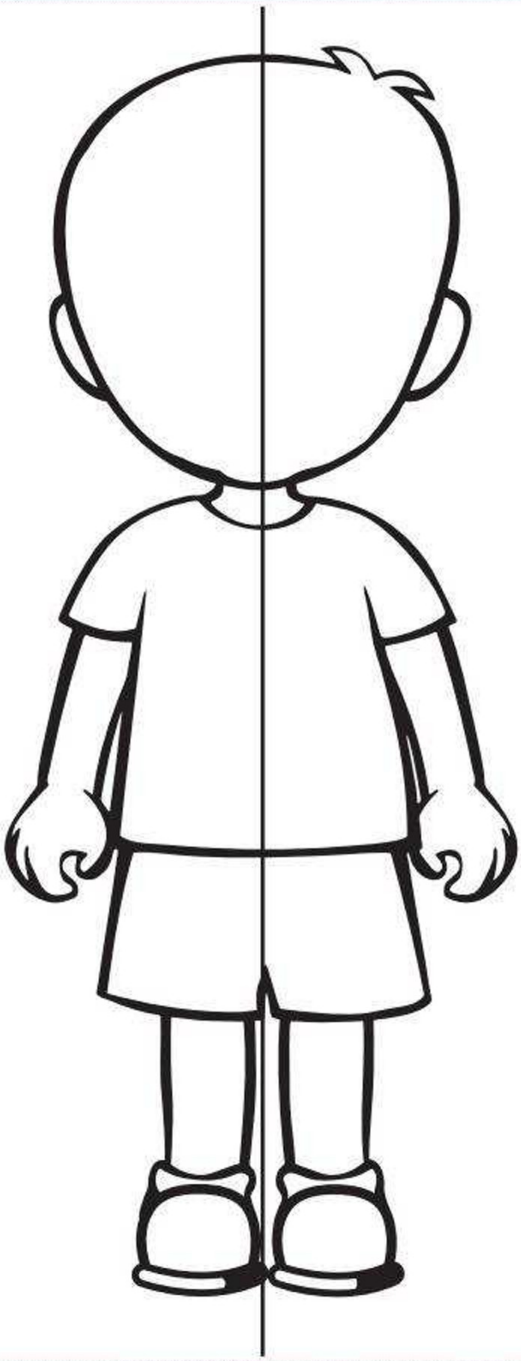

Identificar los lados derecho, izquierdo. Coloreamos el lado derecho de ■ y el lado izquierdo de ■.

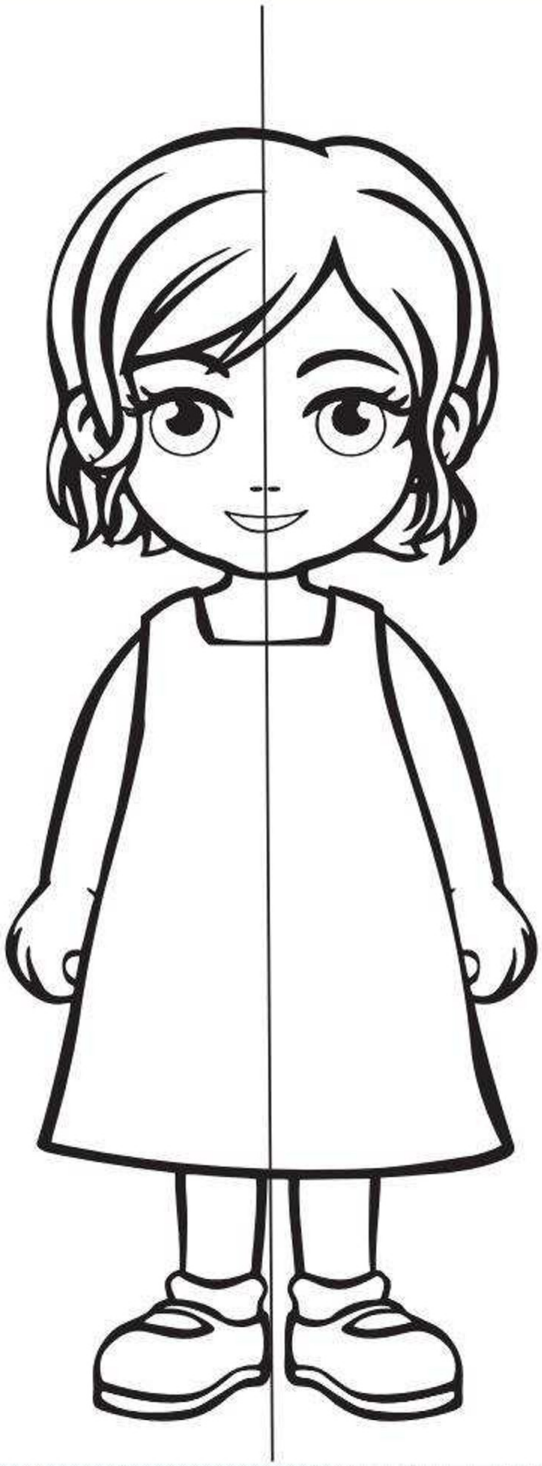

Identificar los lados derecho, izquierdo. Coloreamos el lado derecho de y el lado izquierdo de .

Derecha – Izquierda

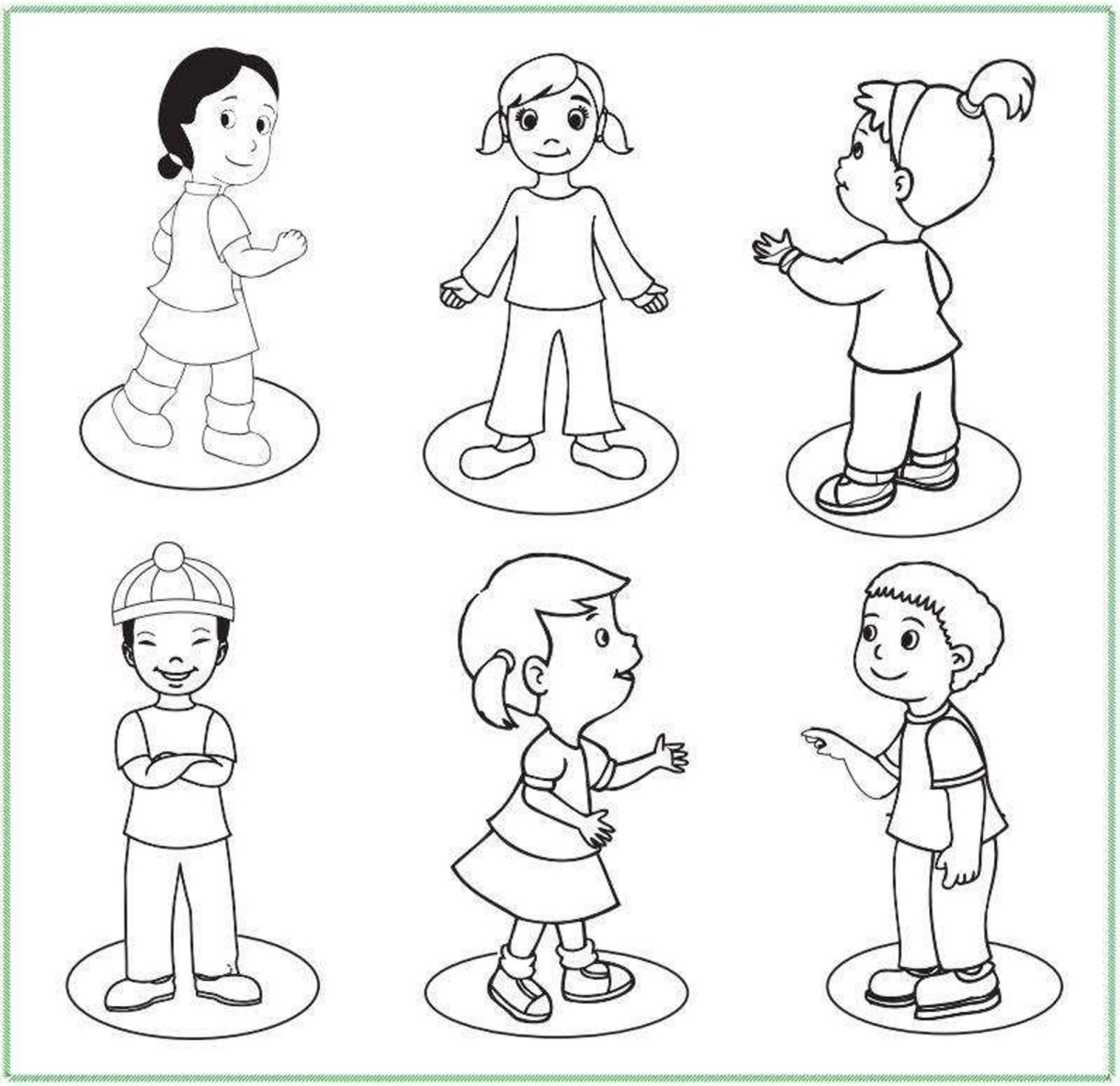

Nuestro cuerpo puede ir en diversas direcciones, ¡Vamos a descubrirlas!

Colorea los que van a la derecha y marca (X) los que van hacia la izquierda.

Percepción Visual

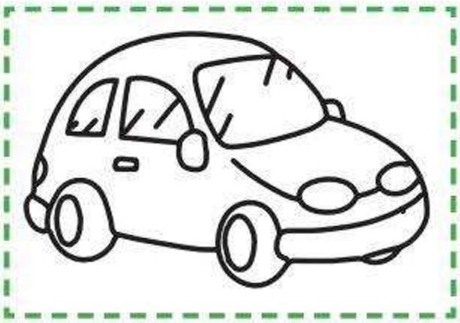

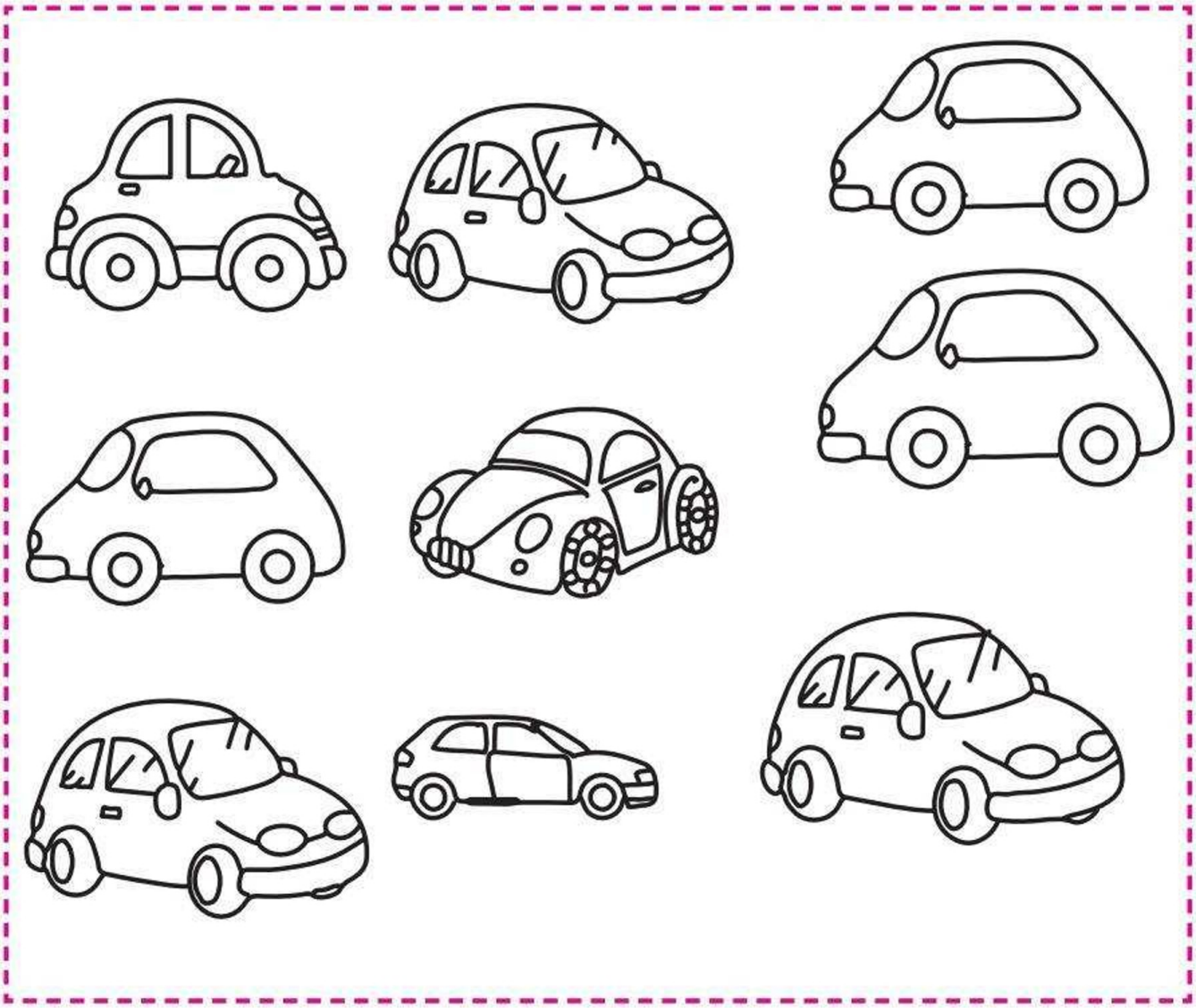

Colorea los coches iguales al modelo.

Veo- Veo

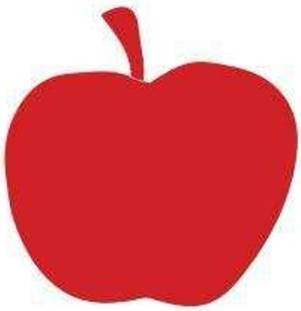

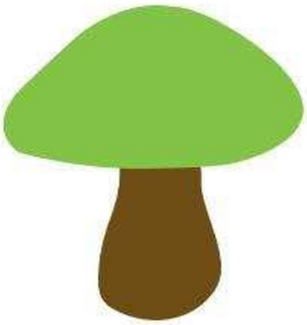

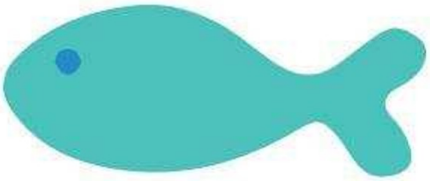

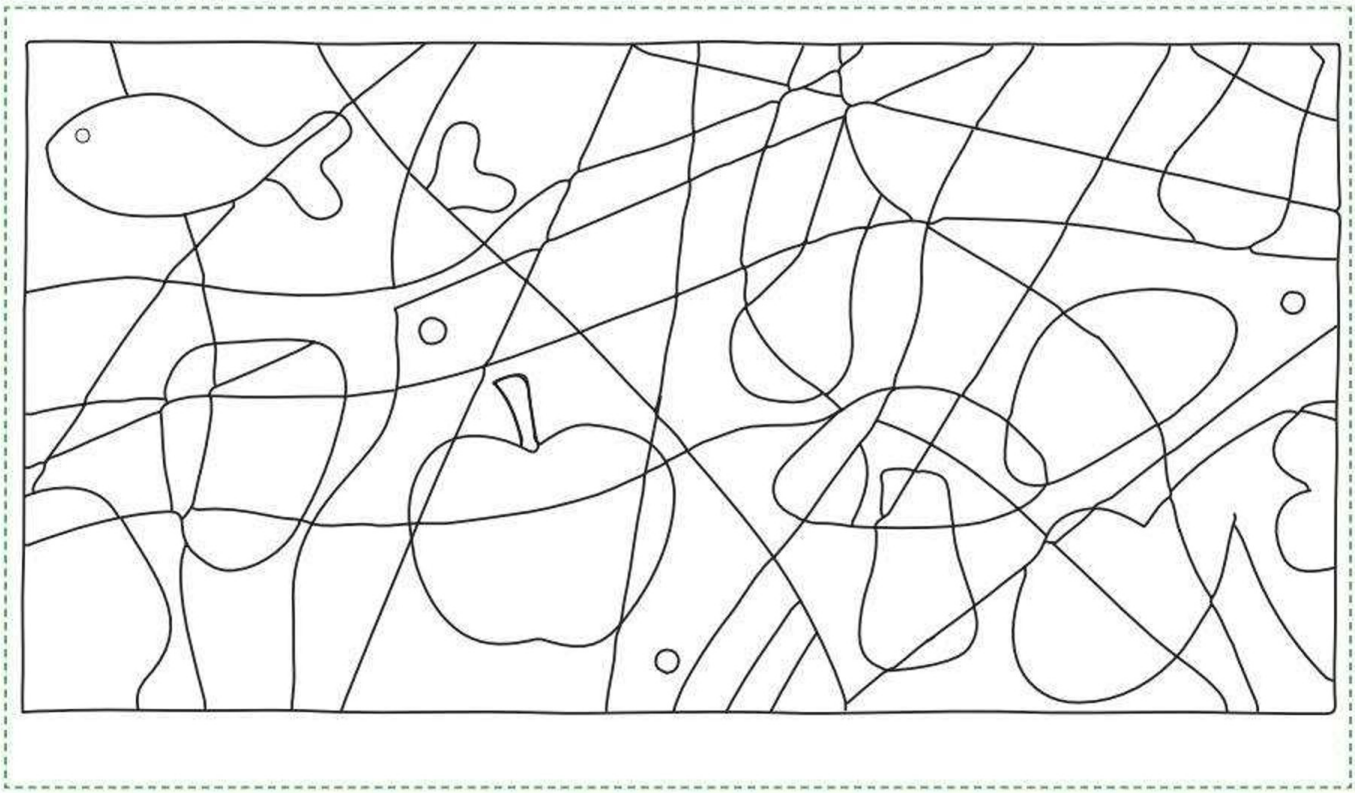

Observa y pinta según el modelo.

Series numéricas

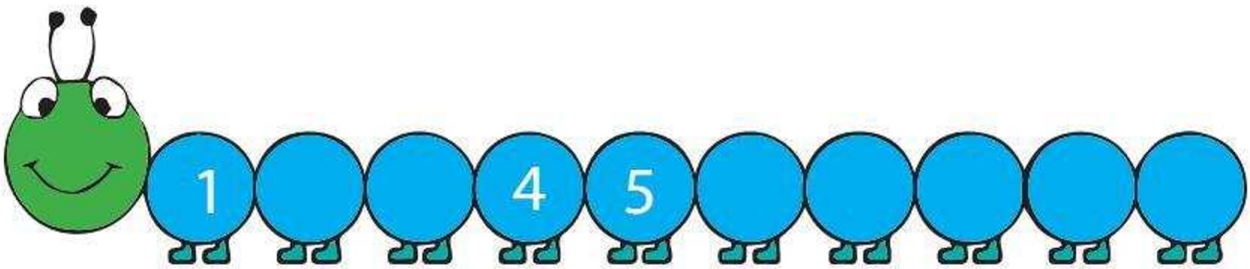

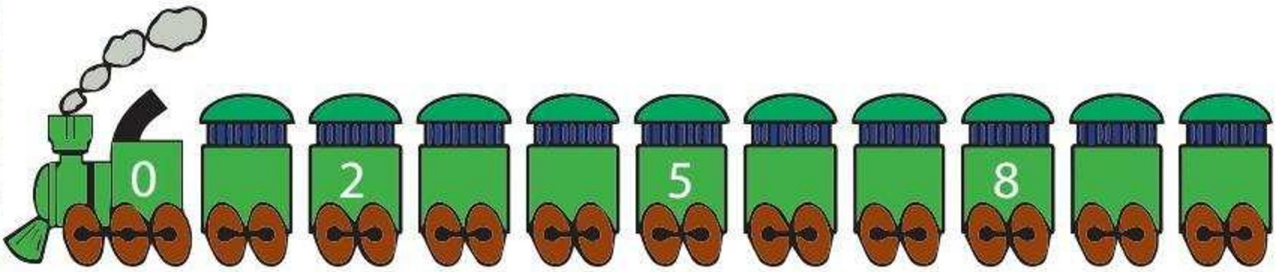

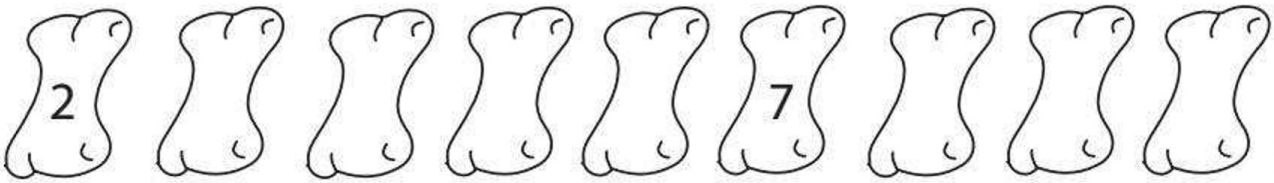

Completa los números que faltan.

Conjunto de números

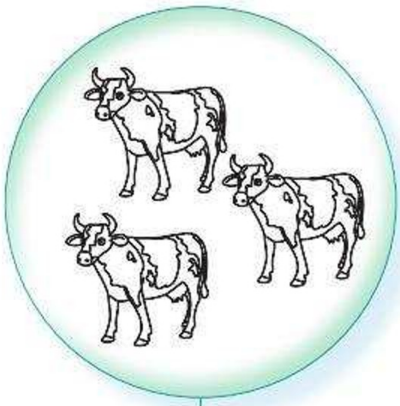

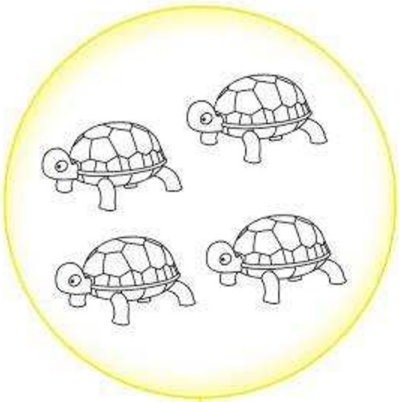

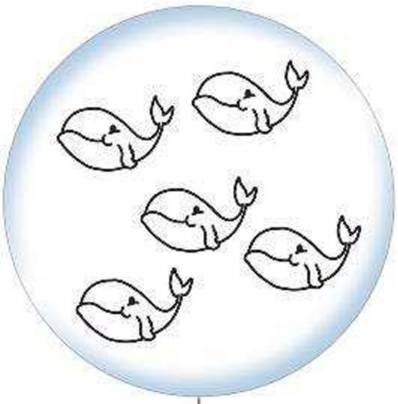

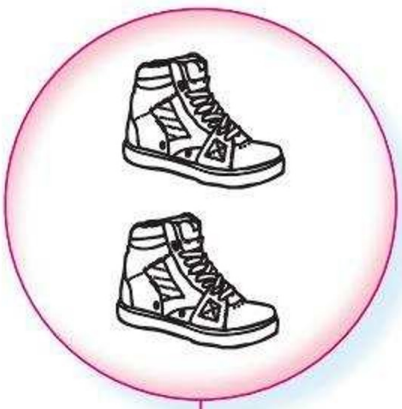

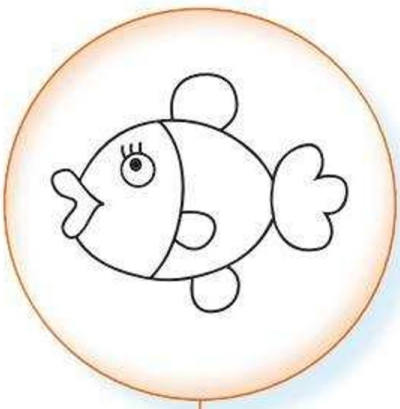

Cuenta, colorea y escribe los numerales en cada conjunto.

Pertenencias

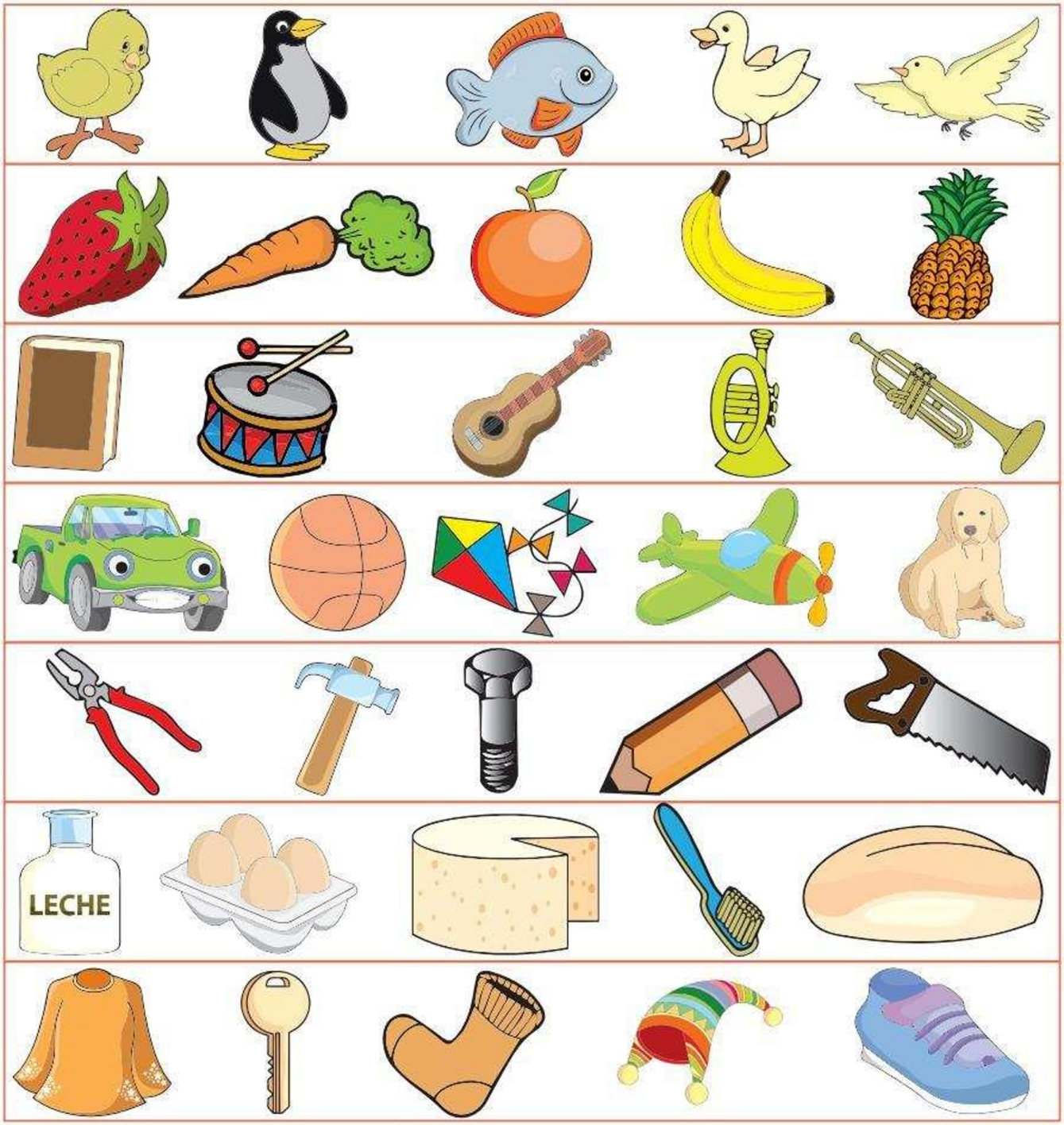

❖ Tacha en cada fila la figura que no se relaciona con los demás.

∉ No pertenece

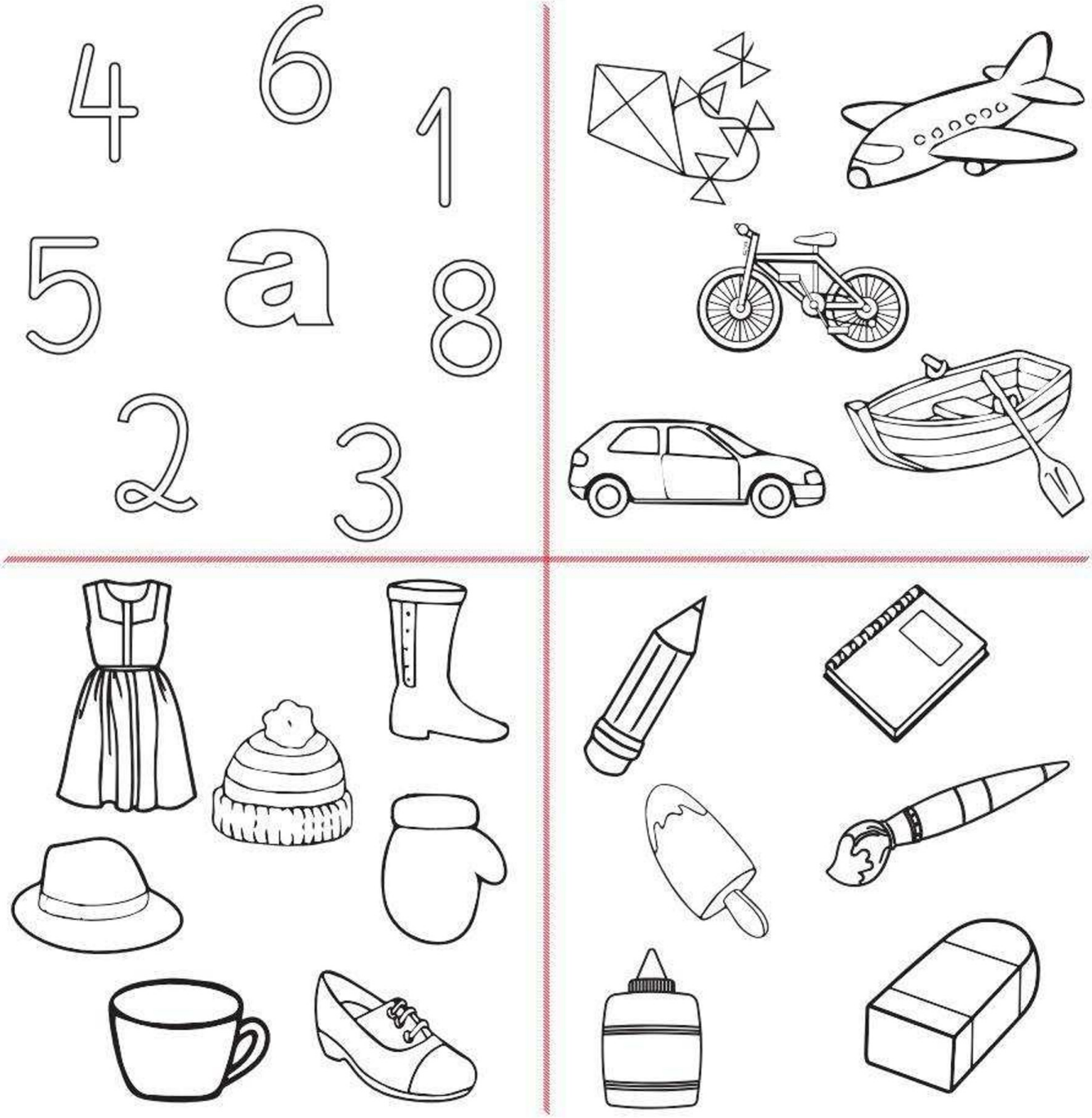

❖ En cada espacio, colorea la figura que no corresponde al grupo.

Pertenece - No pertenece

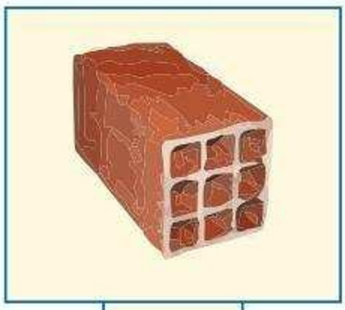

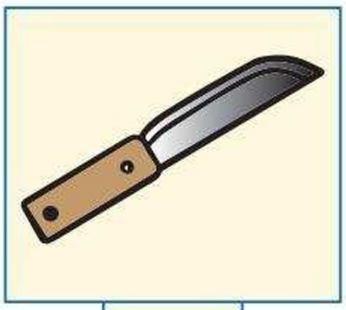

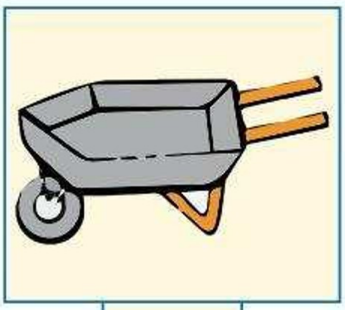

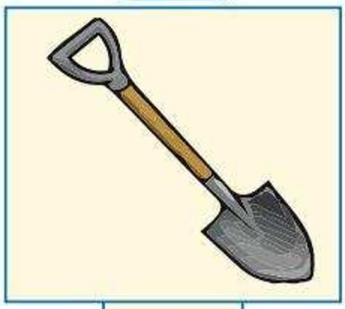

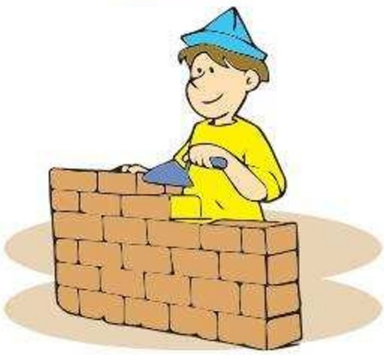

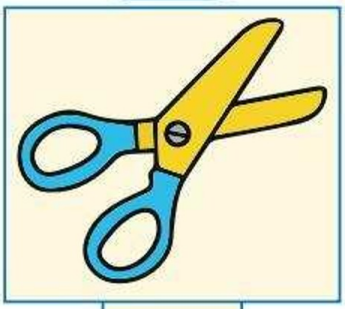

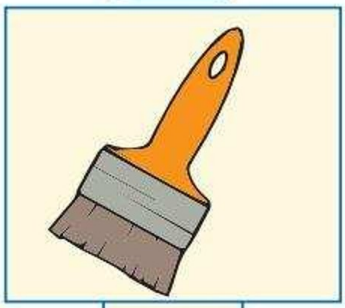

$\in$ $\notin$

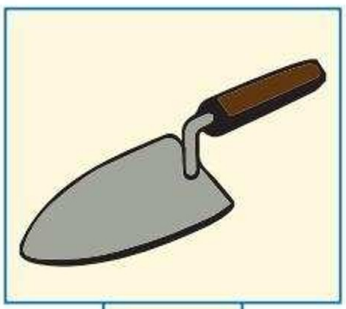

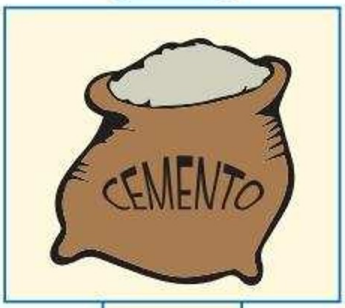

❖ Observa e identifica las herramientas y materiales que utiliza el albañil, y escribe el signo de pertenencia - no pertenencia donde corresponda.

Largo - corto

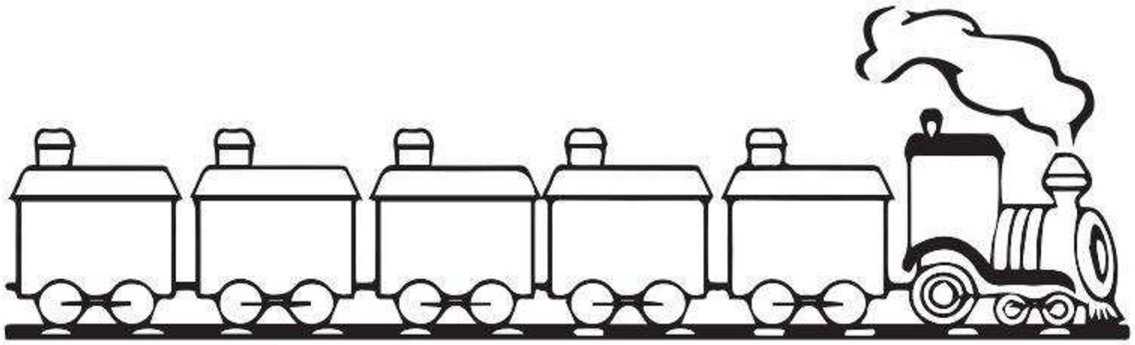

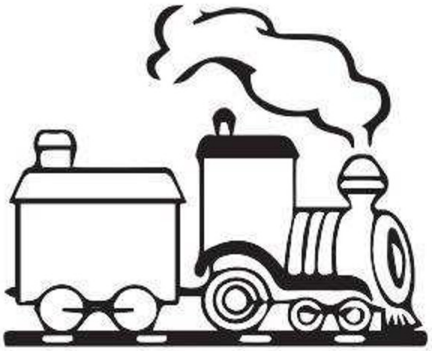

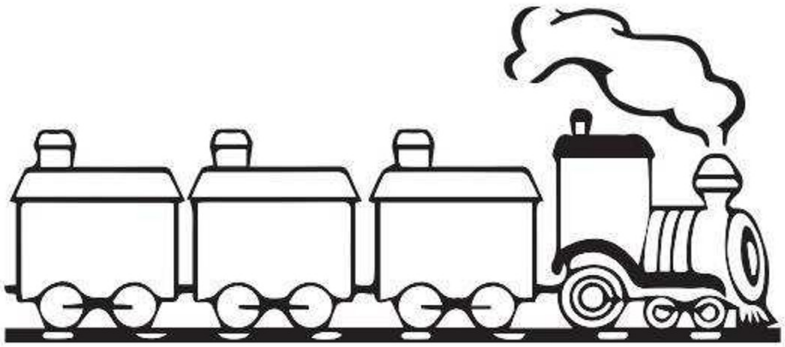

Rodear el tren corto. Colorear el tren largo.

Mezcla de colores

Rojo	Amarillo	Anaranjado
Azul	Amarillo	Verde
Azul	Rojo	Morado
Verde	Azul	Celeste

Ascendente y Descendente

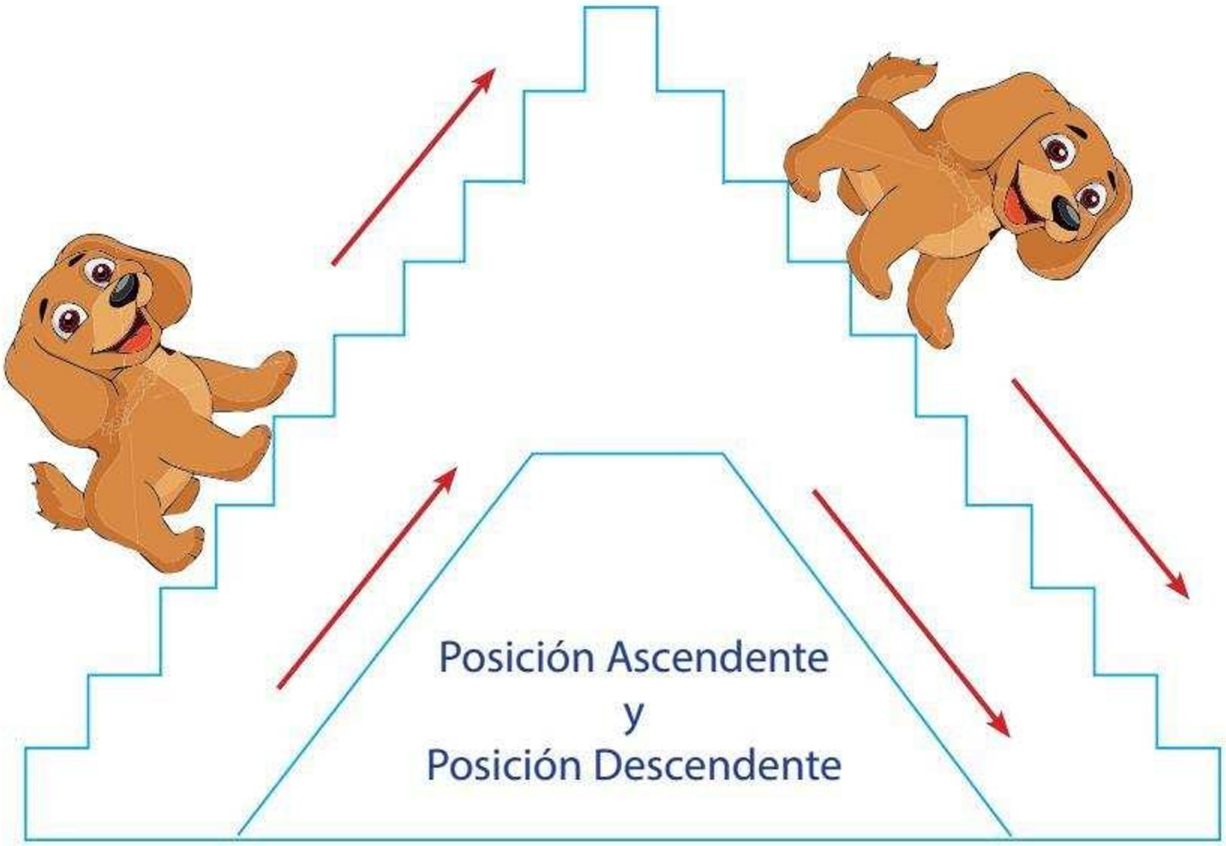

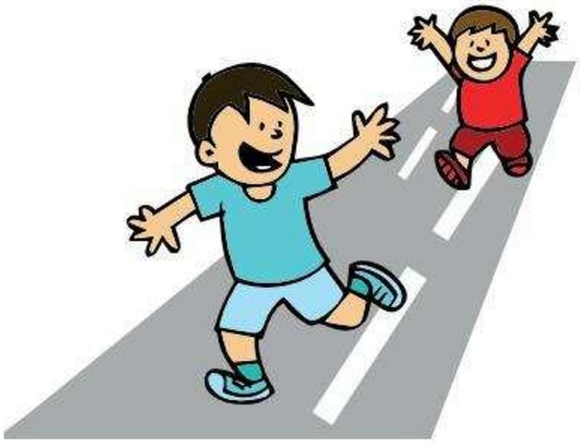

Aprendo a contar en forma descendente

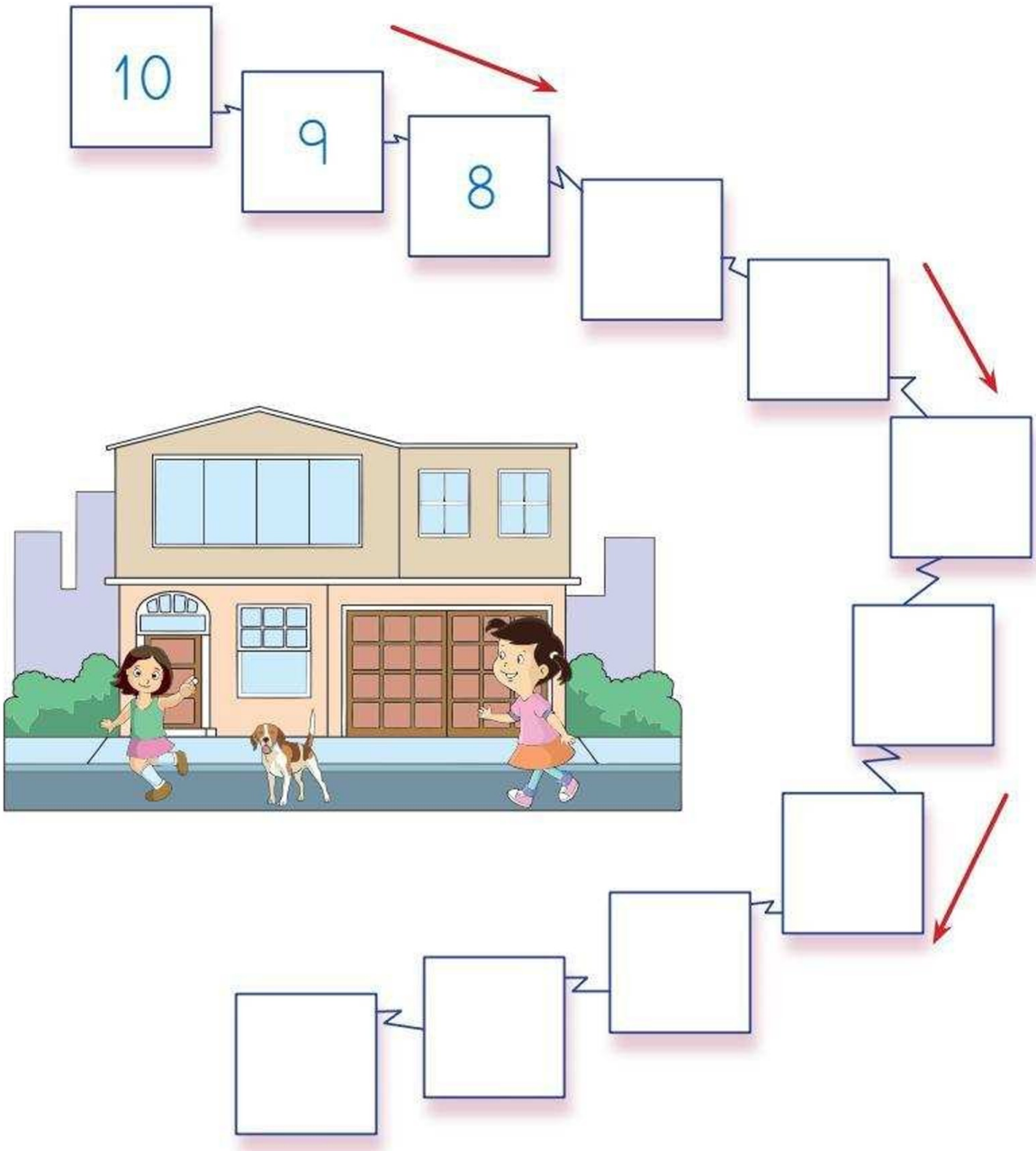

Observa con atención y escribe la secuencia numérica.

Recta numérica

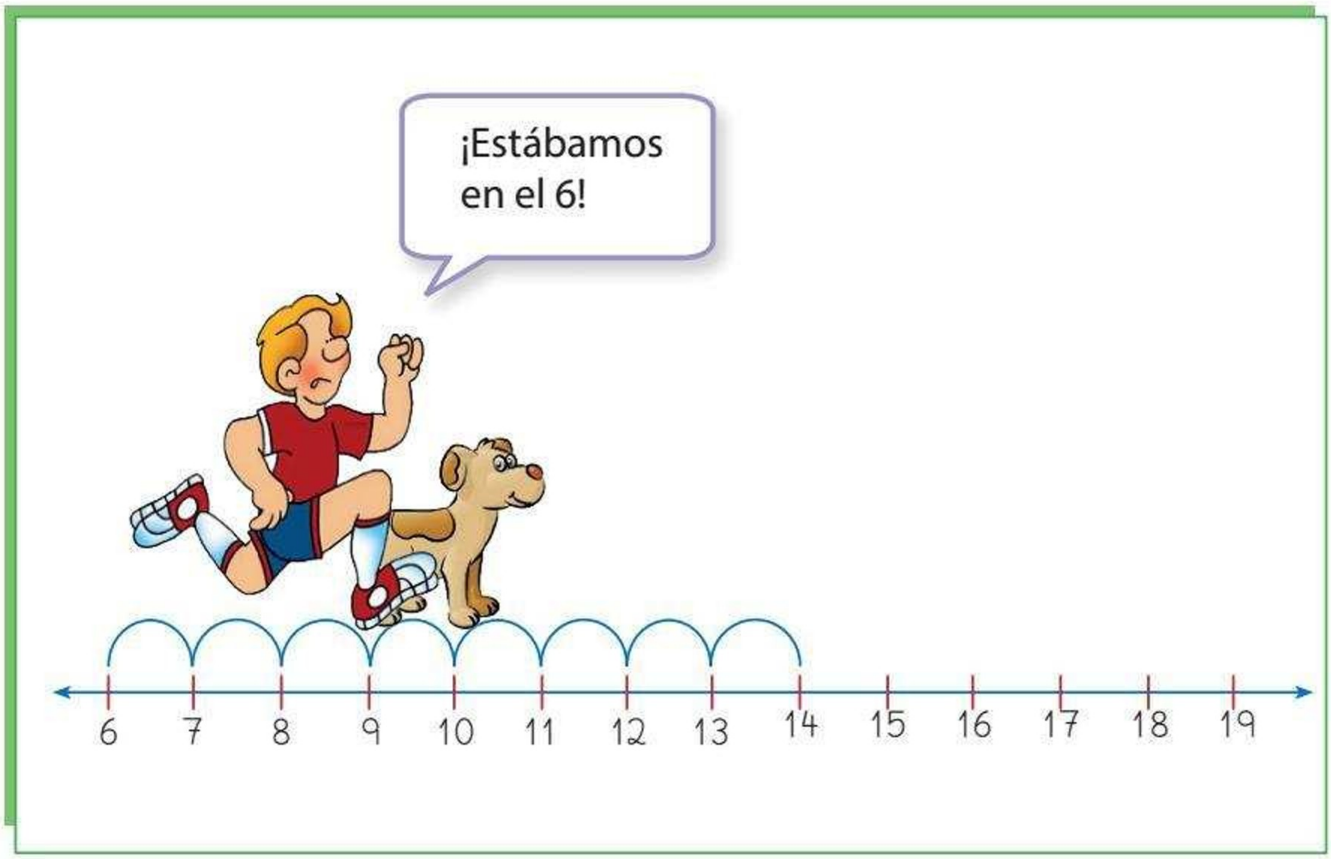

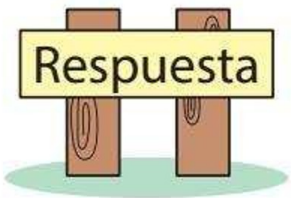

¿A qué número llegaron el niño y el perro si dieron 8 saltos?

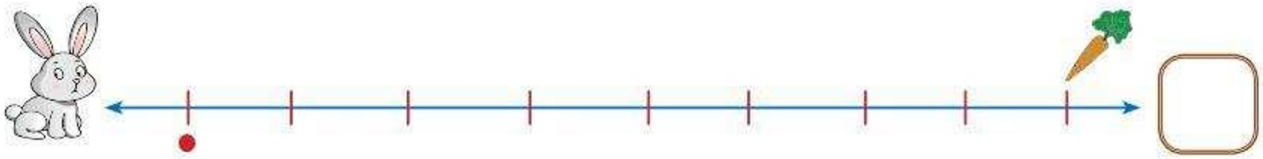

¿Cuántos saltos debe dar el conejo para llegar a la zanahoria?

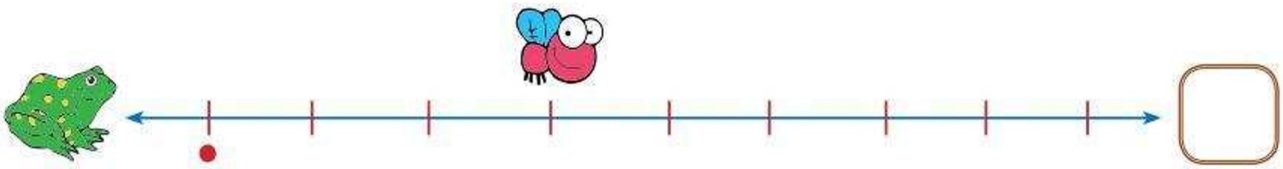

¿Cuántos saltos debe dar la rana para llegar a la mosca?

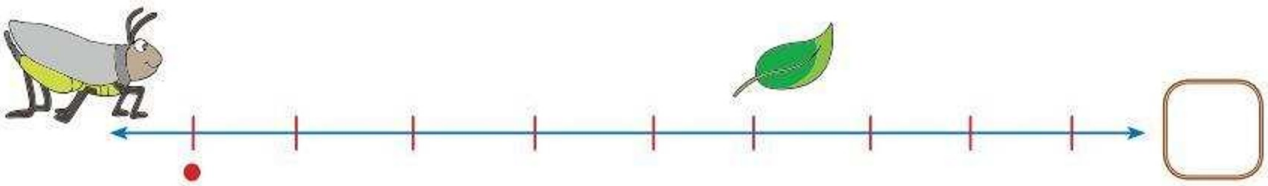

¿Cuántos saltos debe dar el grillo para llegar a la hoja?

Recta numérica

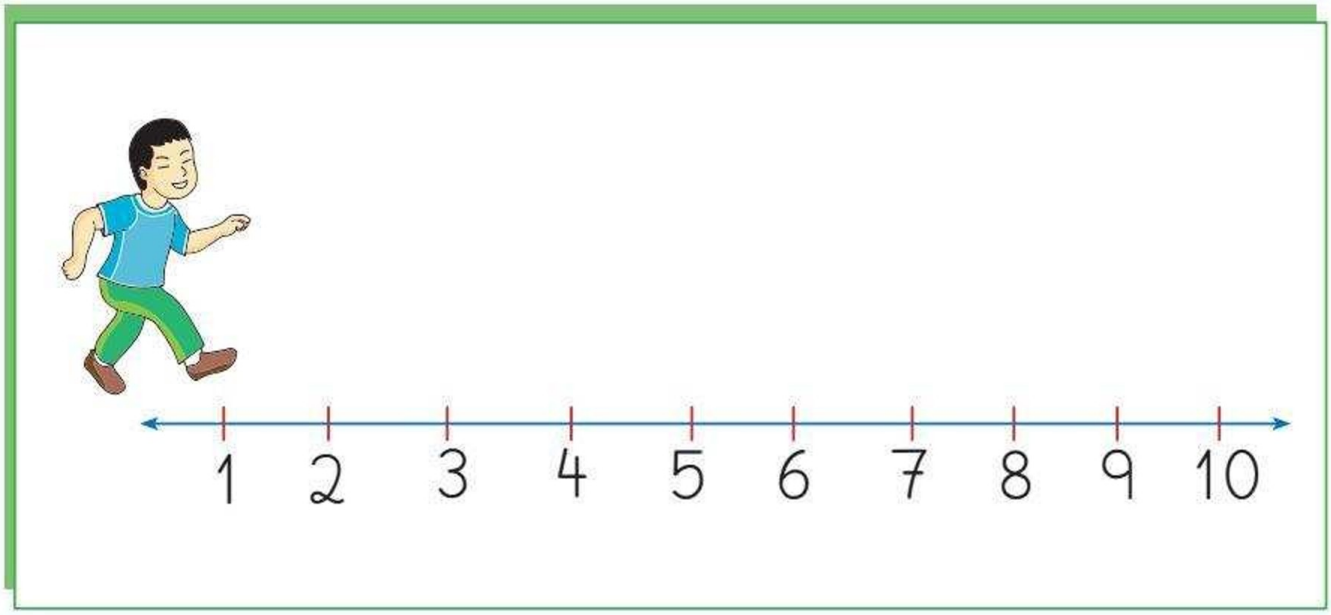

Completa la recta numérica y ayuda al sapo a saltar hasta el número 8.

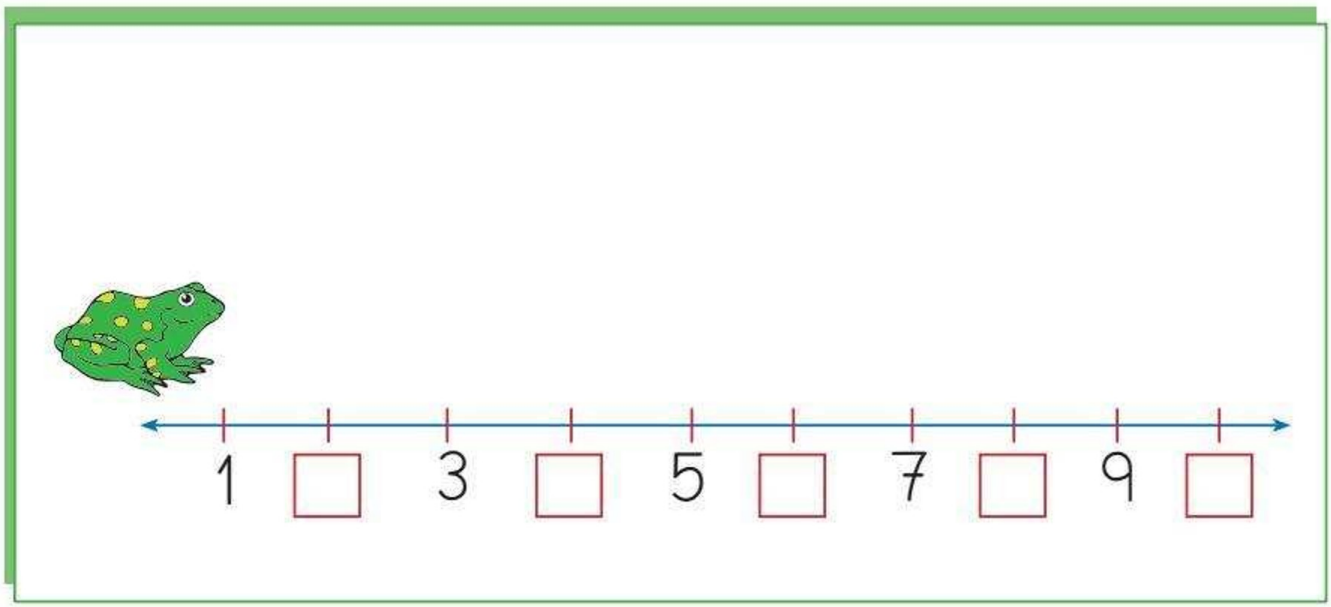

Saltando en la recta numérica

❖ Ayuda a llegar a la abeja al número 20.

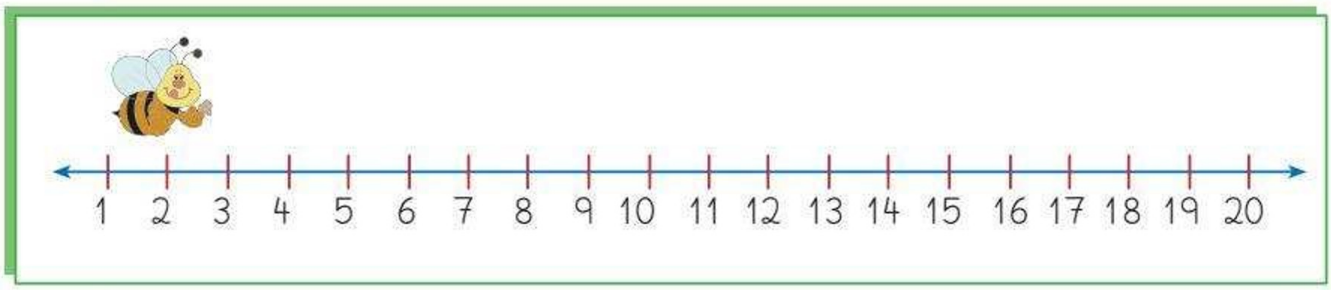

❖ Ayuda a llegar al niño al número 7 luego pinta tantos cuadros como saltos distes.

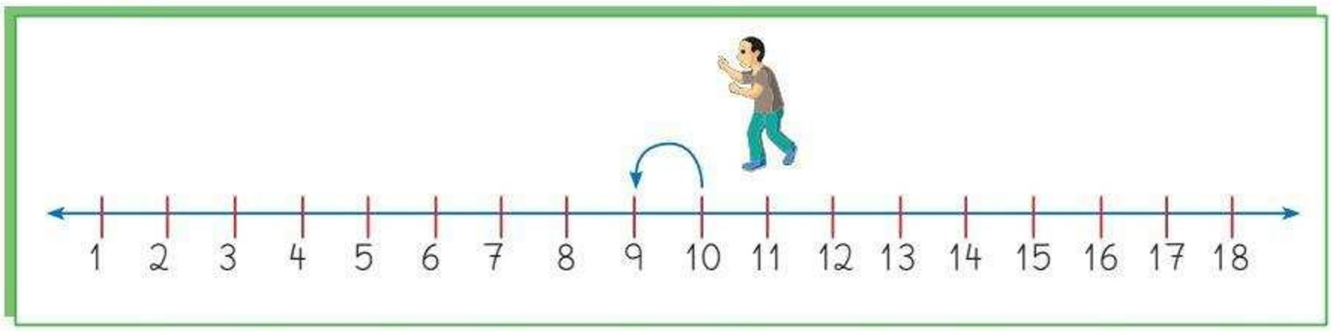

❖ Ayuda al conejo a llegar al número 19 luego pinta tantos cuadros como saltos distes.

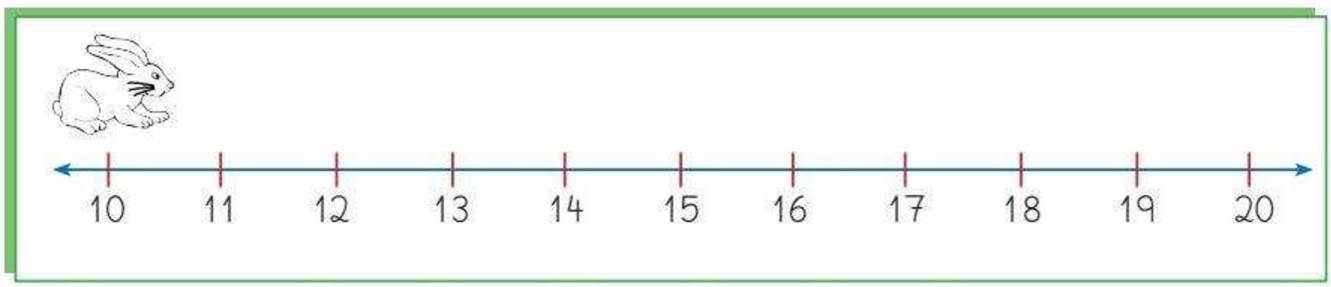

Direccionalidad

Cerca – Lejos

Nuestro cuerpo está en constante movimiento y por ello podemos ubicar los objetos que nos rodean en diferentes posiciones y direcciones.

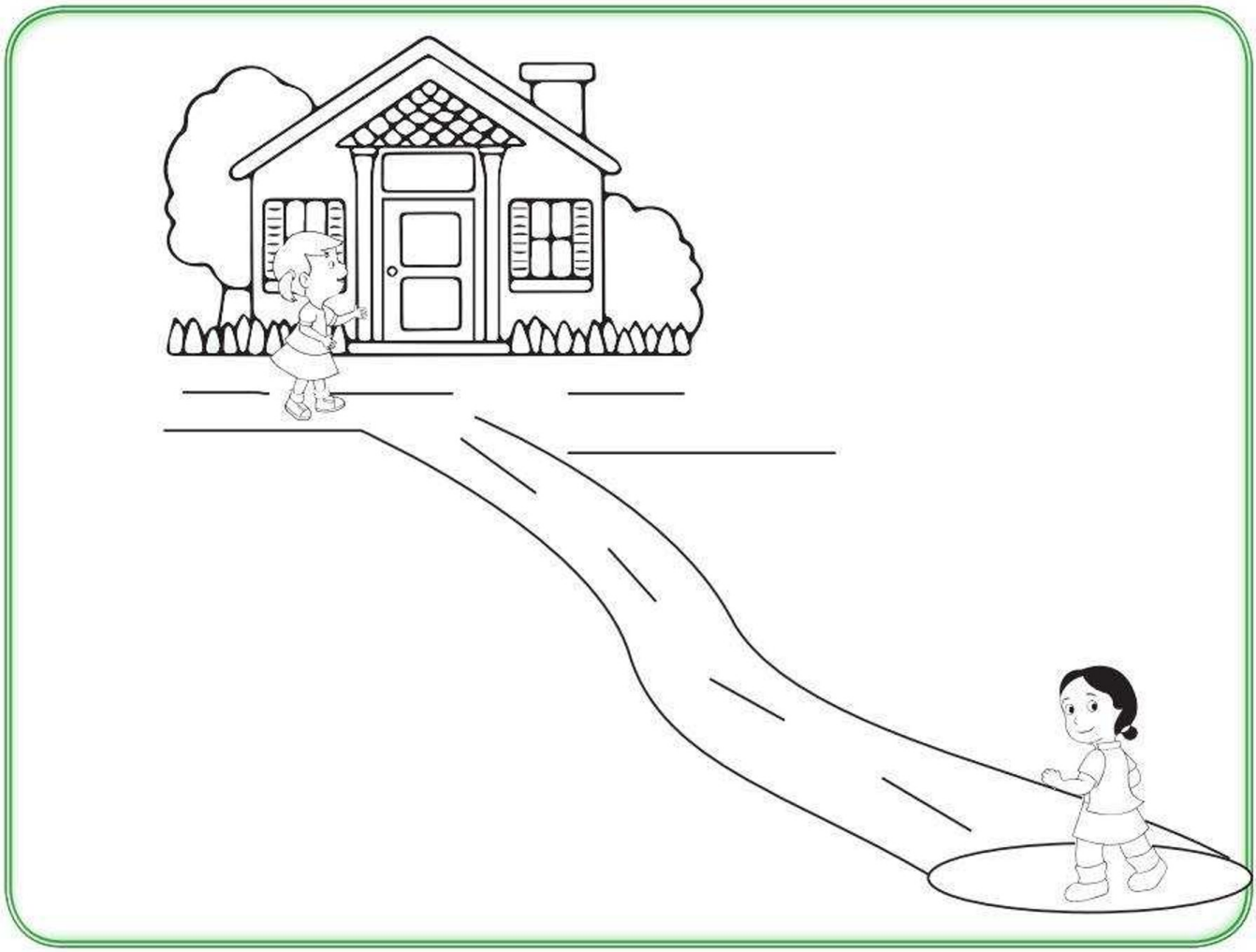

❖ Colorea a la niña que está cerca de la casa. Marca con un aspa (X) a la niña que está lejos.

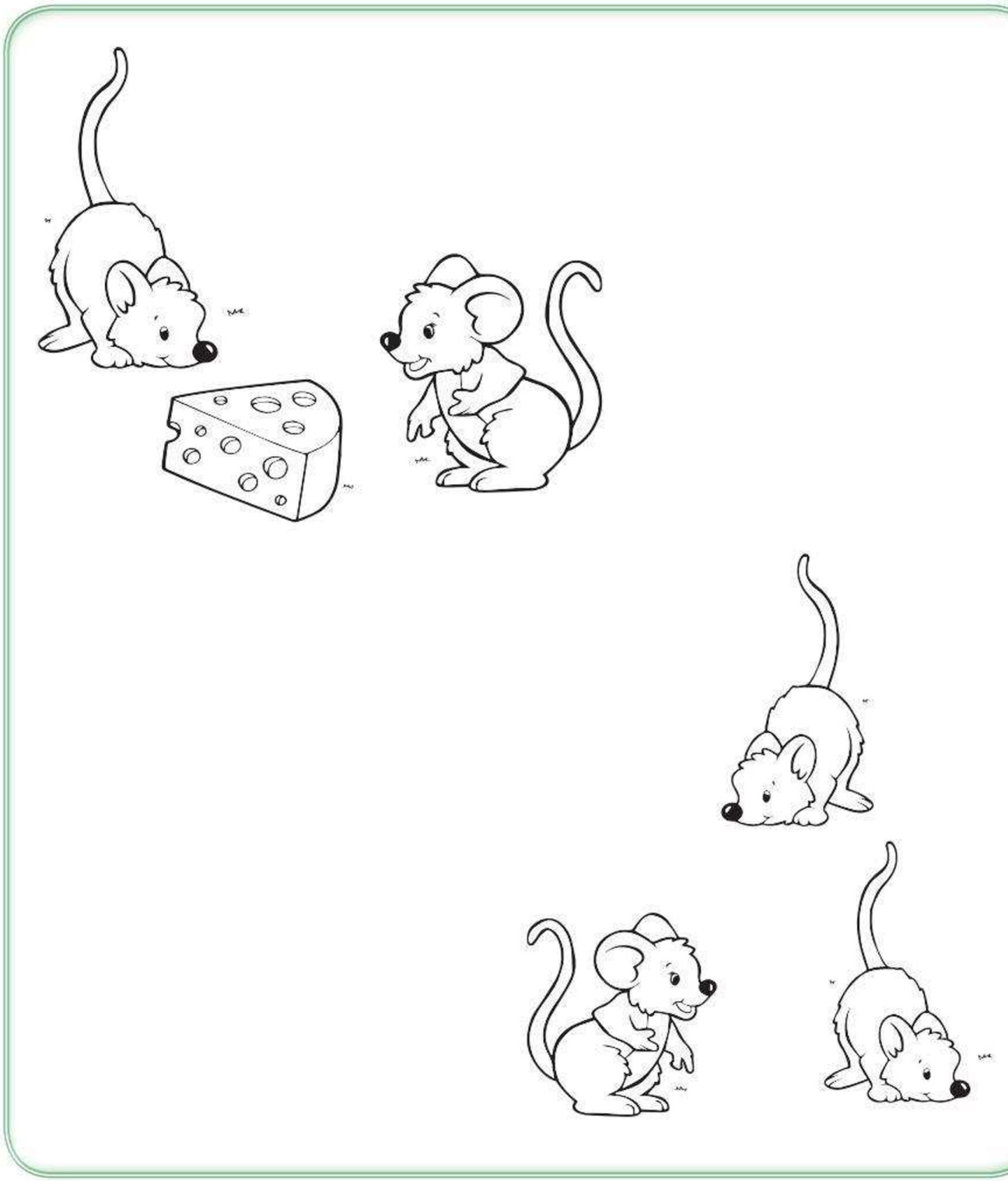

Figura – Fondo

Colorea a los ratones que están cerca del queso.
Marca con un aspa (X) los que están lejos.

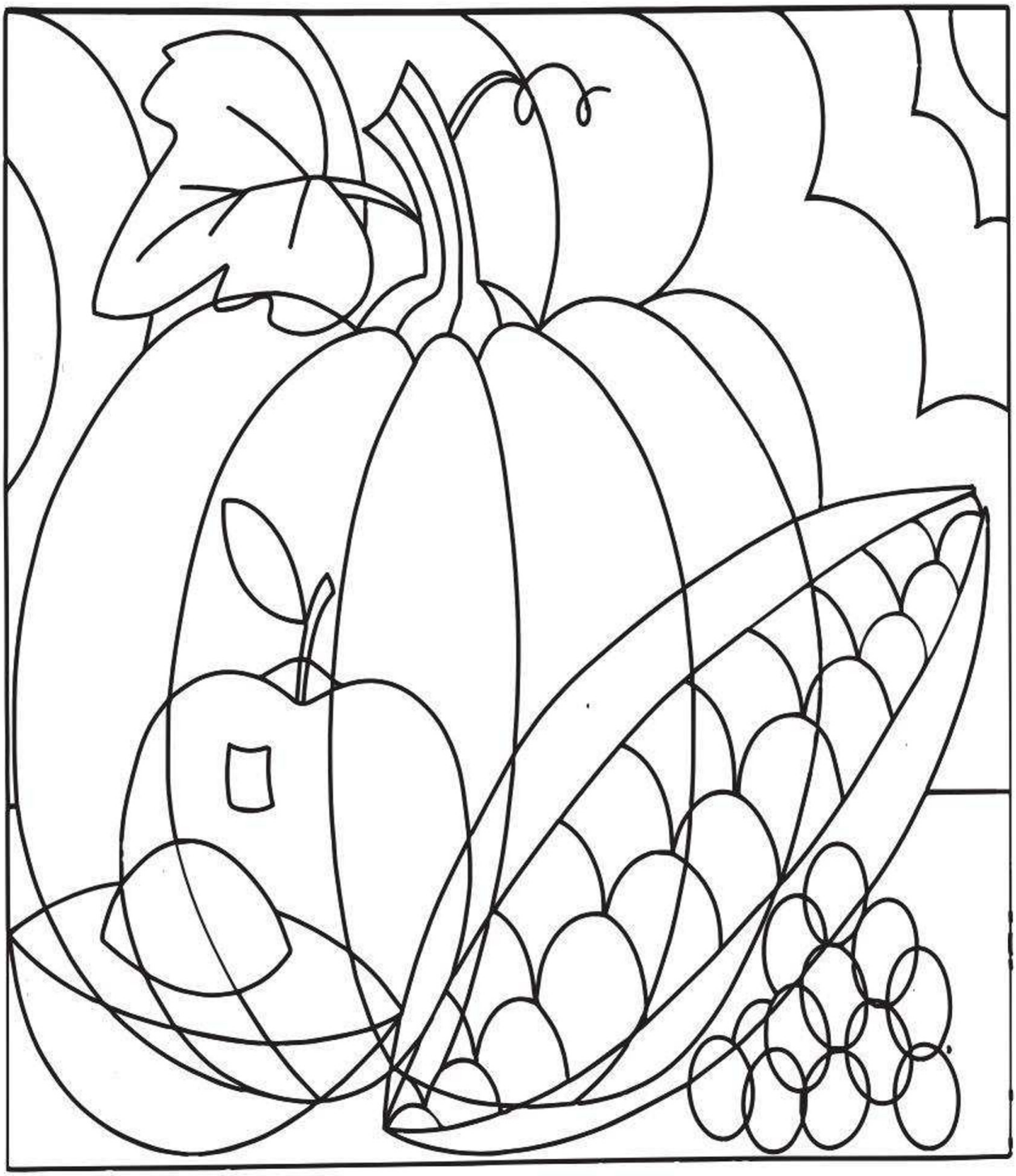

Busca el choclo y colorea.

Matemática

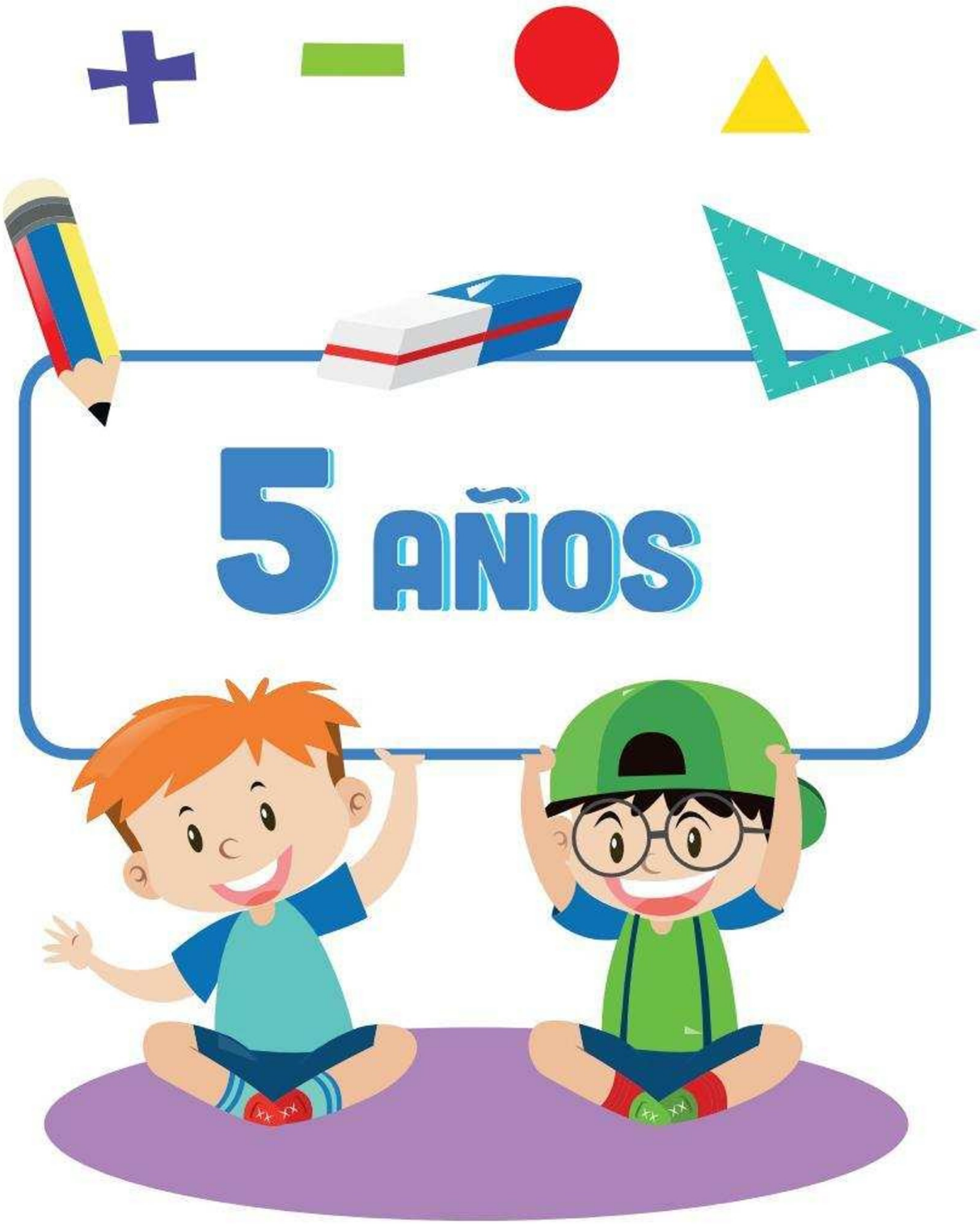

Contenido

Figura – Fondo 70
Lleno – Vacío 73
Cuenta.....86
Suave 87
Áspero.....88
Áspero.....88
La carrera.....90
Noción de conjuntos y elementos 91
Elementos: Uno más y uno menos.....92
Anterior 100
Cerca – Lejos.....126
Izquierda.....127
Arriba.....127
A Sumar.....135

Lleno – Vacío

Pinta la piscina llena y marca (X) la piscina vacia.

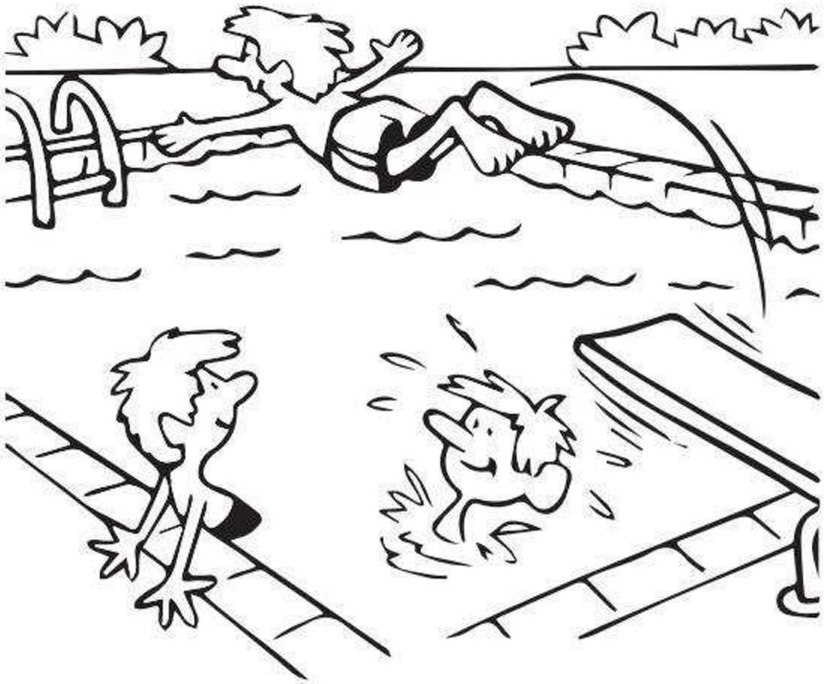

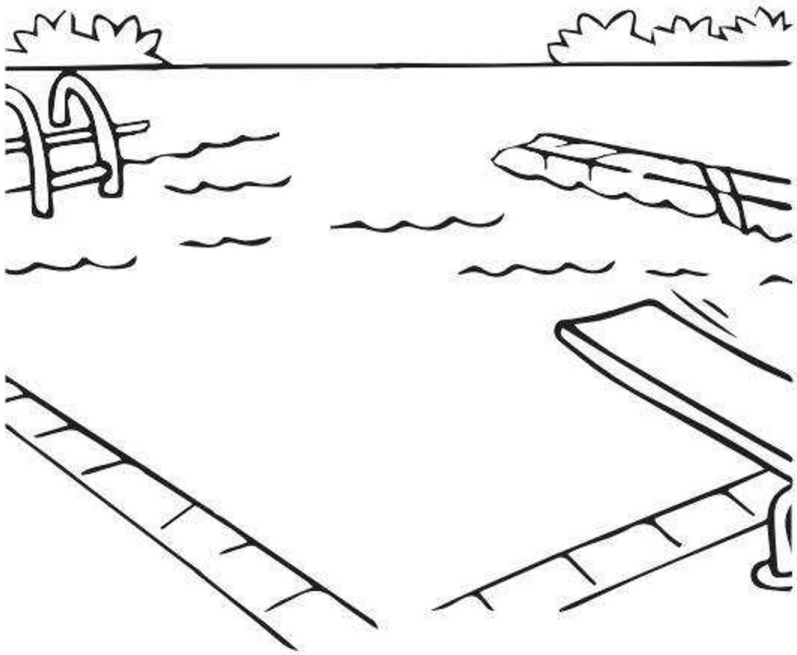

Repasa y pinta los 17 triángulos.

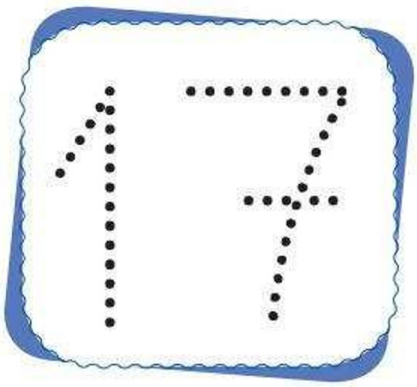

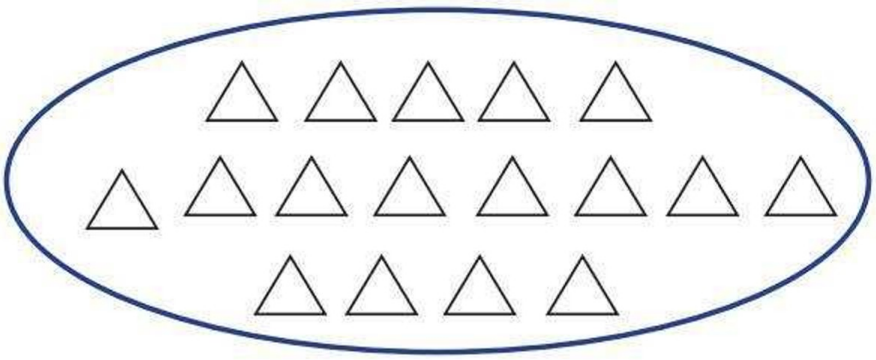

17 – 17 – 17

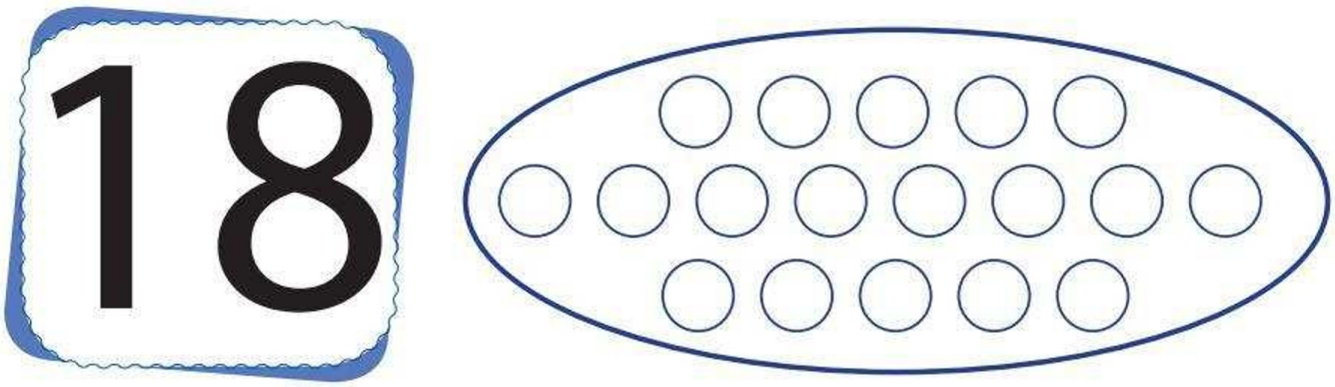

Embolilla en el número 18 y colorea los círculos.

18 – 18 – 18

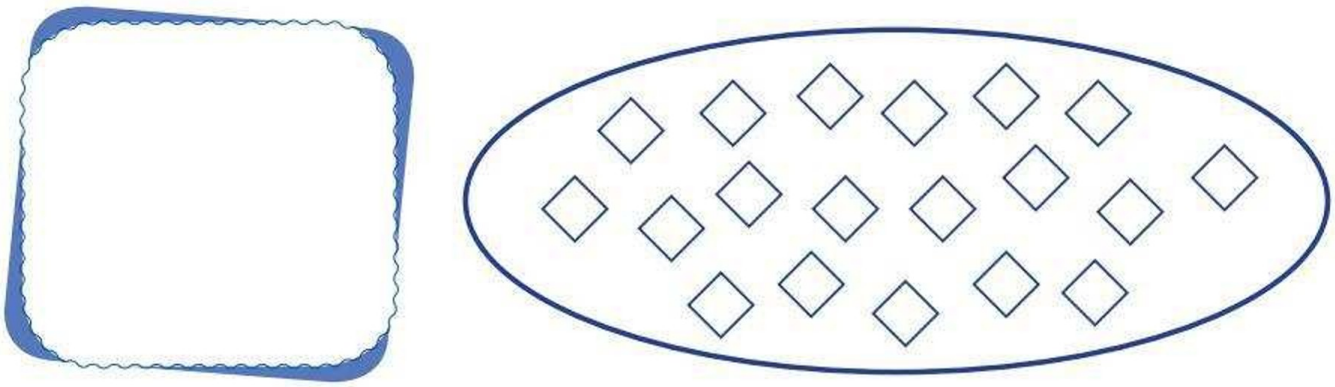

Deja tus huellitas con tempera en el número 19. Colorea los rombos.

19 – 19 – 19

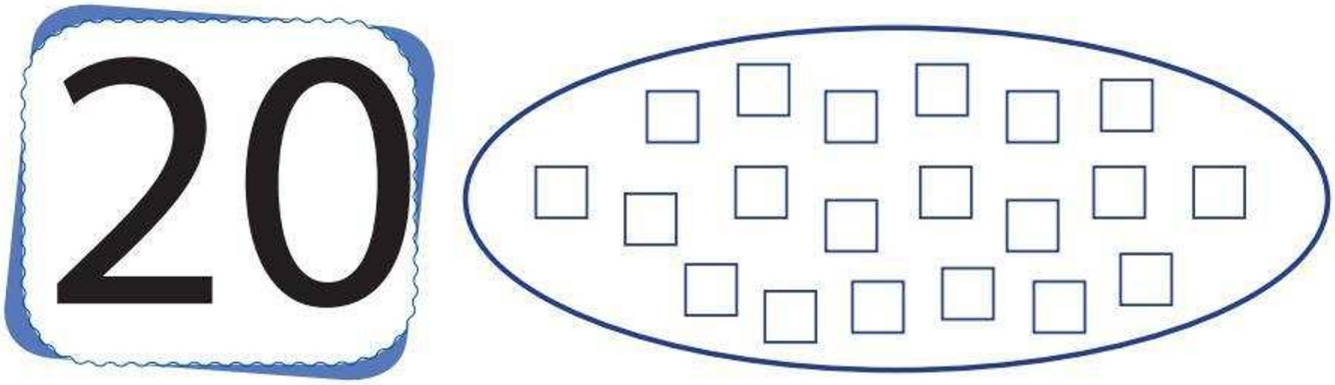

Pega serpentina en el número 20. Escribe y colorea los cuadrados.

20 – 20 – 20

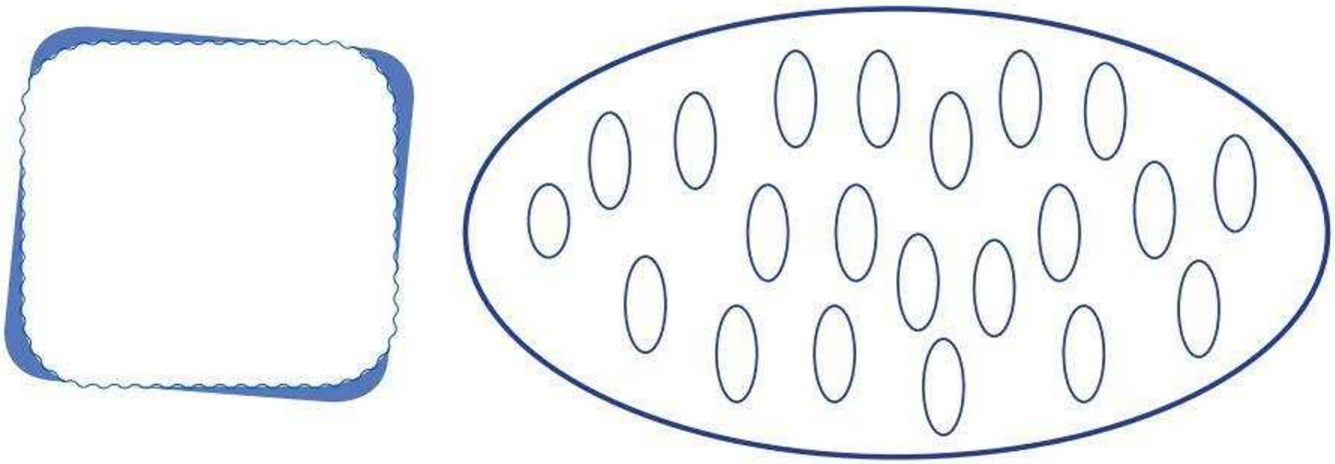

Cuenta y pinta los ovalos, escribe el numero 21.

21 – 21 – 21

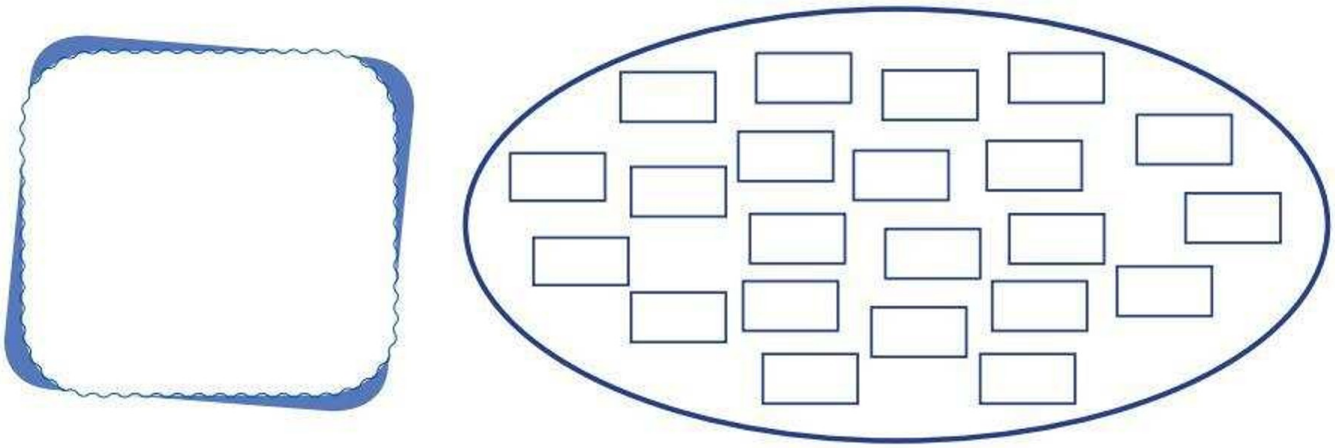

Pinta los 22 rectángulos y escribe el número 22.

22 – 22 – 22

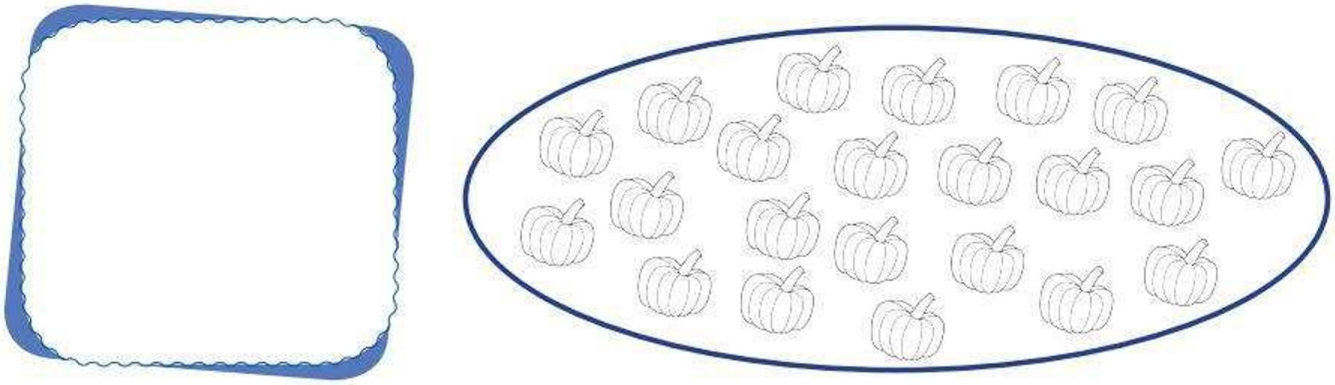

Escribe y colorea.

23 – 23 – 23

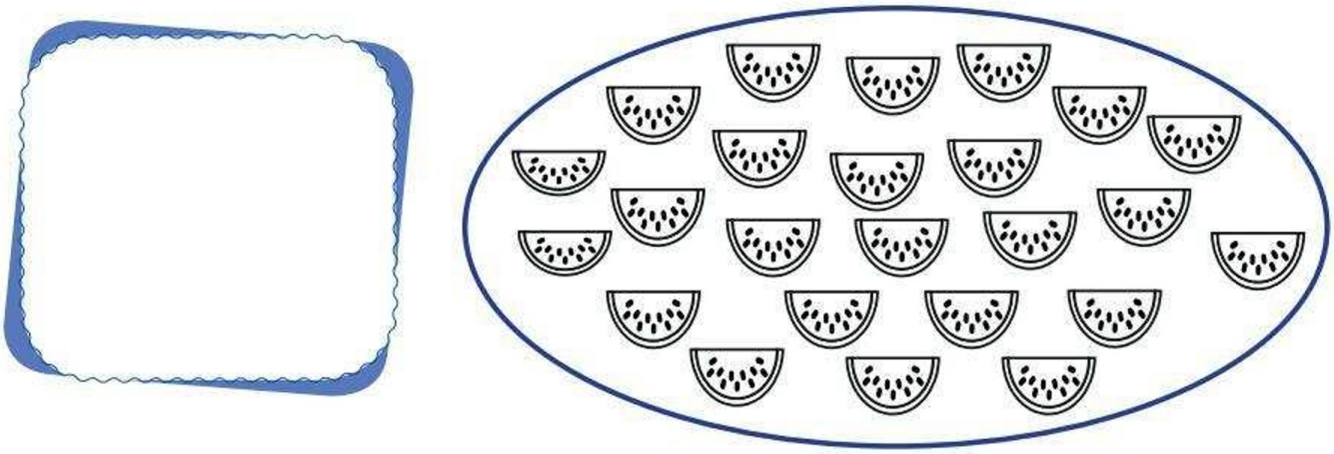

Escribe y colorea.

24 – 24 – 24

Escribe los números en forma ascendente.

16 17 18 19 20

16 17 18 19 20

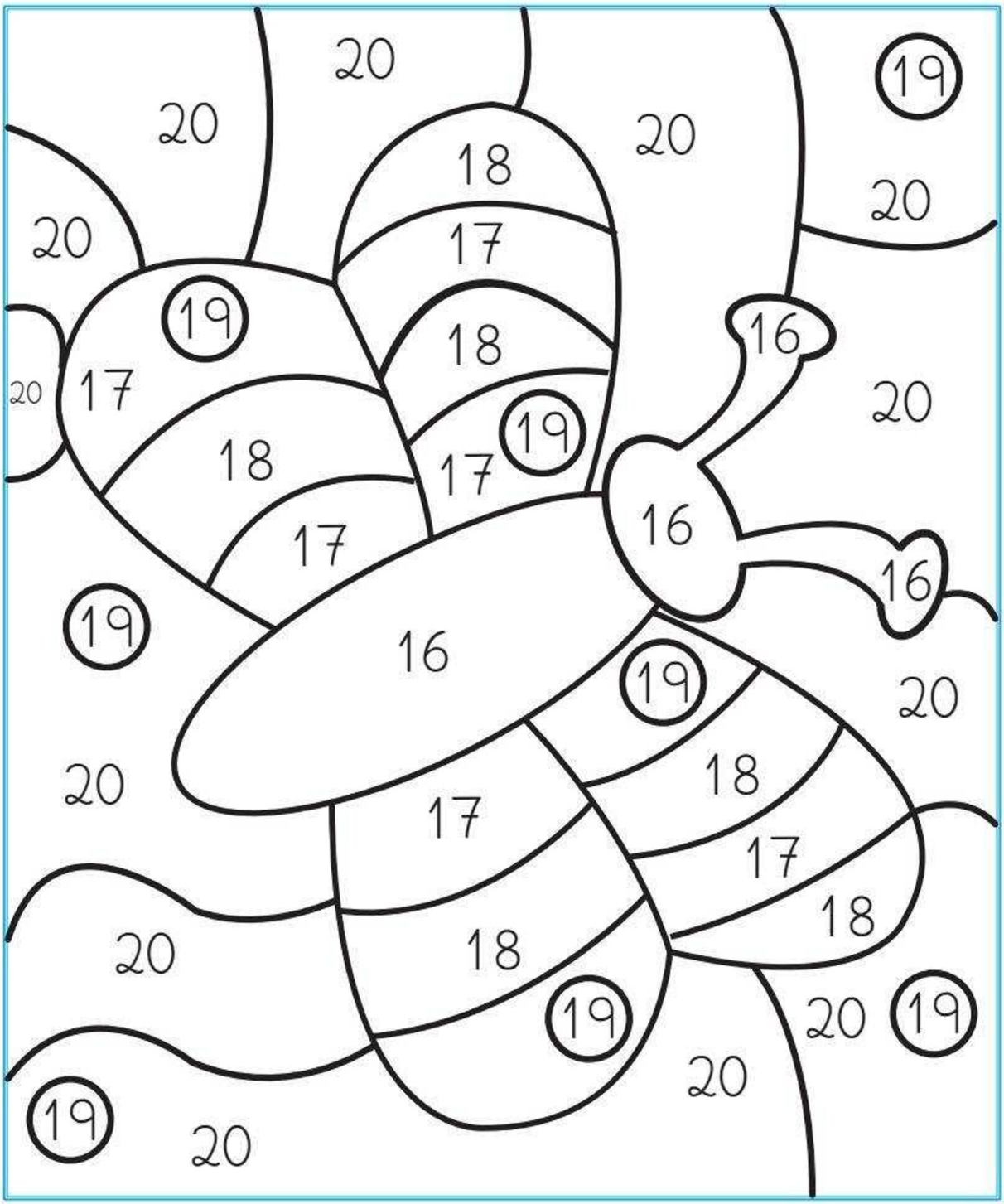

Colorear de ▲ el número 16, de ▲ el 17, de ▲ el 18, de ▲ el 19 de ▲ el número 20 de ▲.

Dictado 123

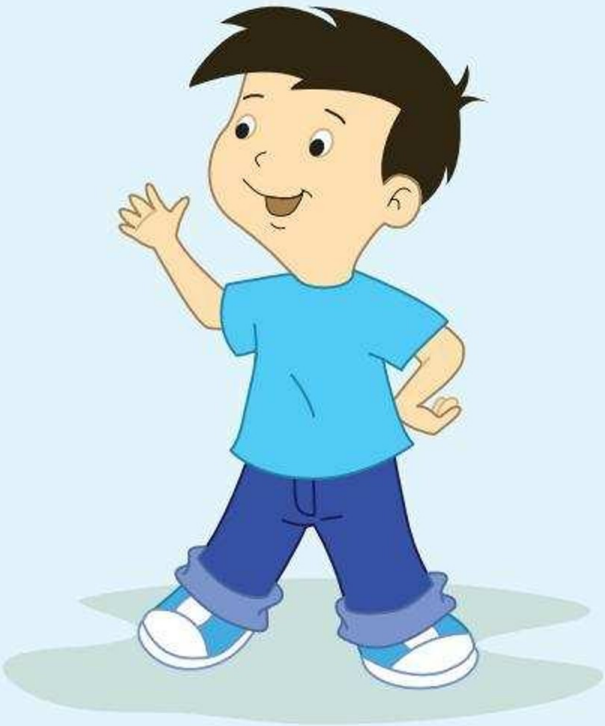

Rosado

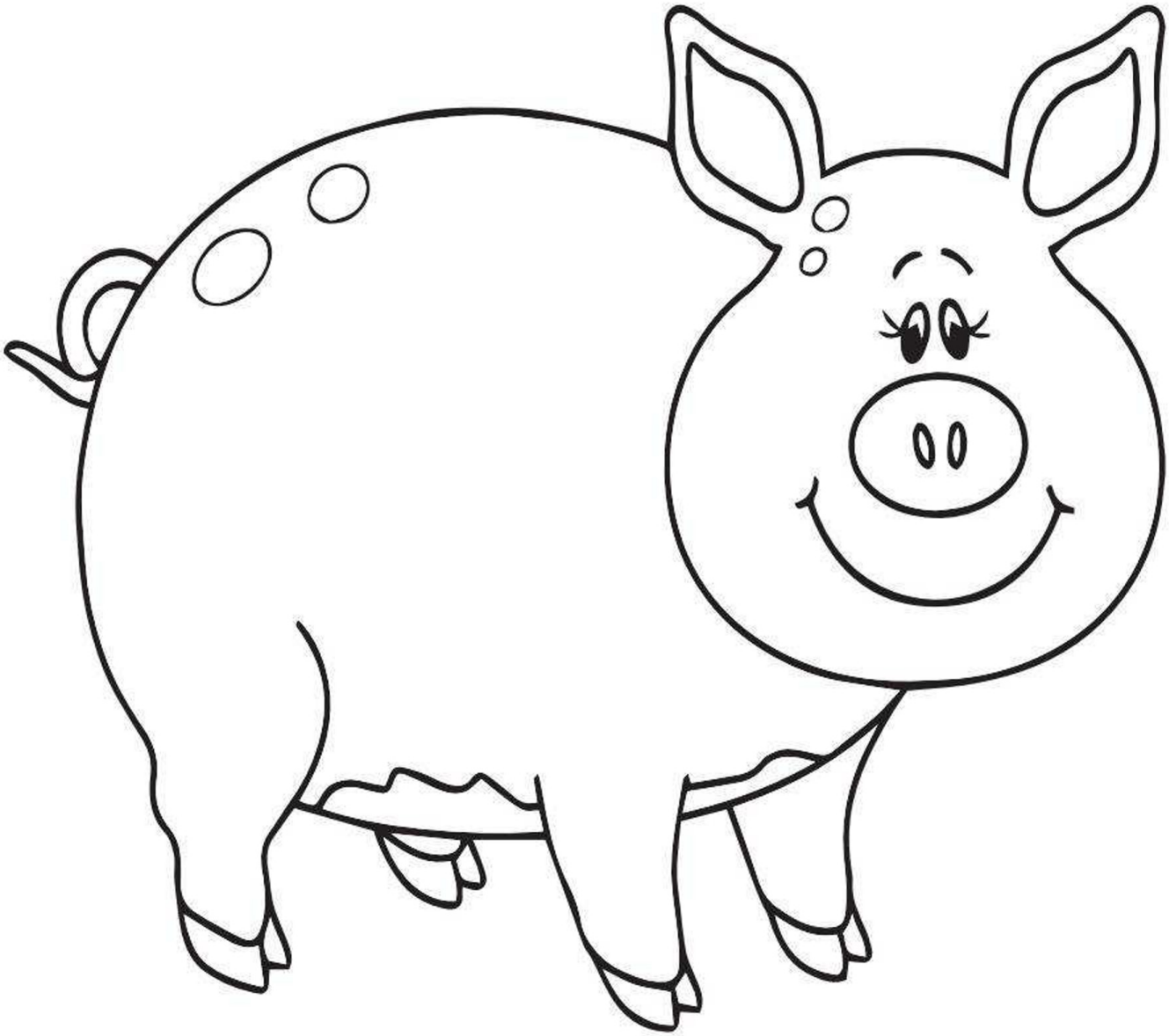

Rasga papel rosado y pégalo en el cerdito.

Cuenta

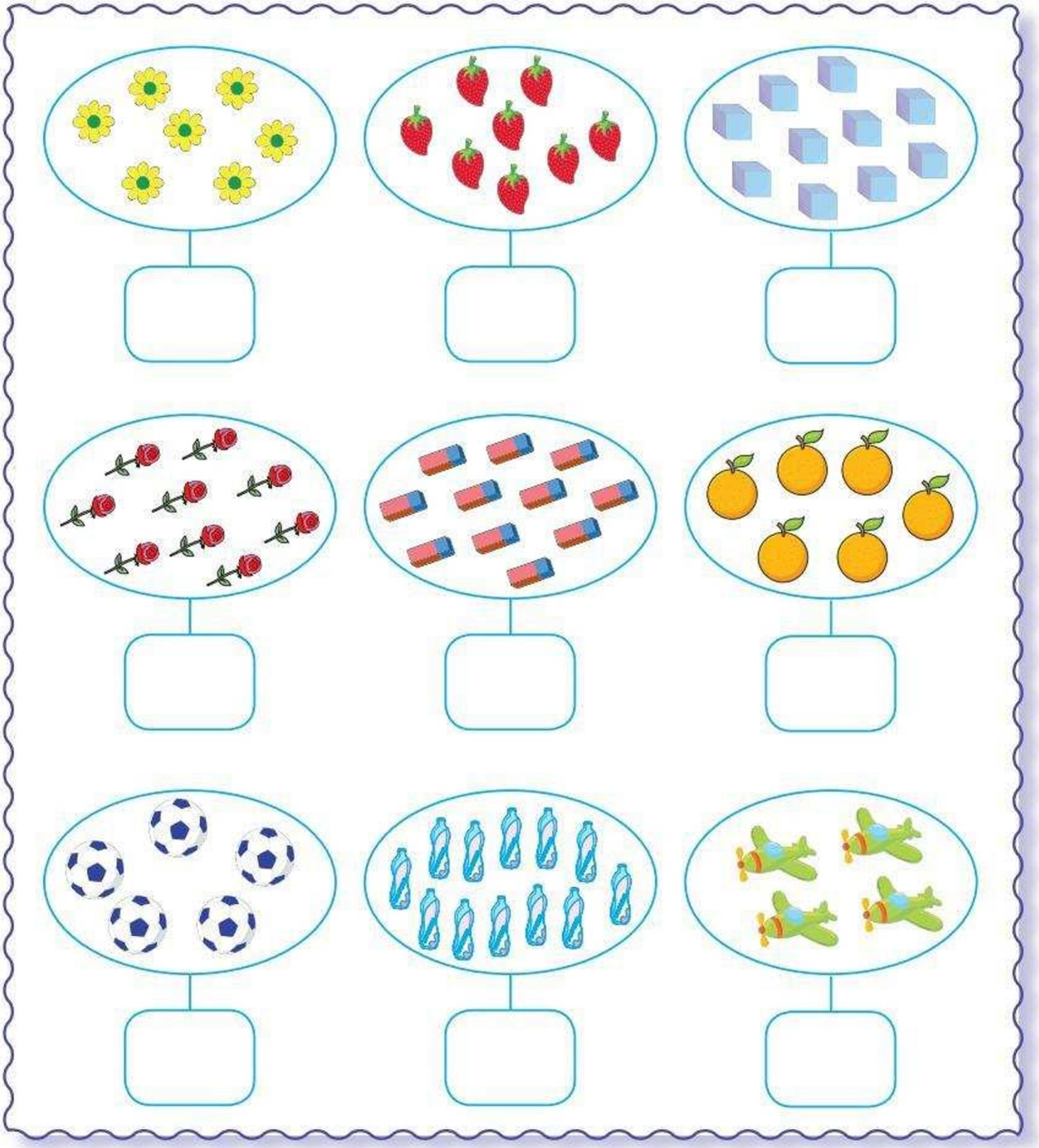

Cuenta los elementos de cada conjunto de figuras y escribe en el recuadro el número correspondiente.

Suave

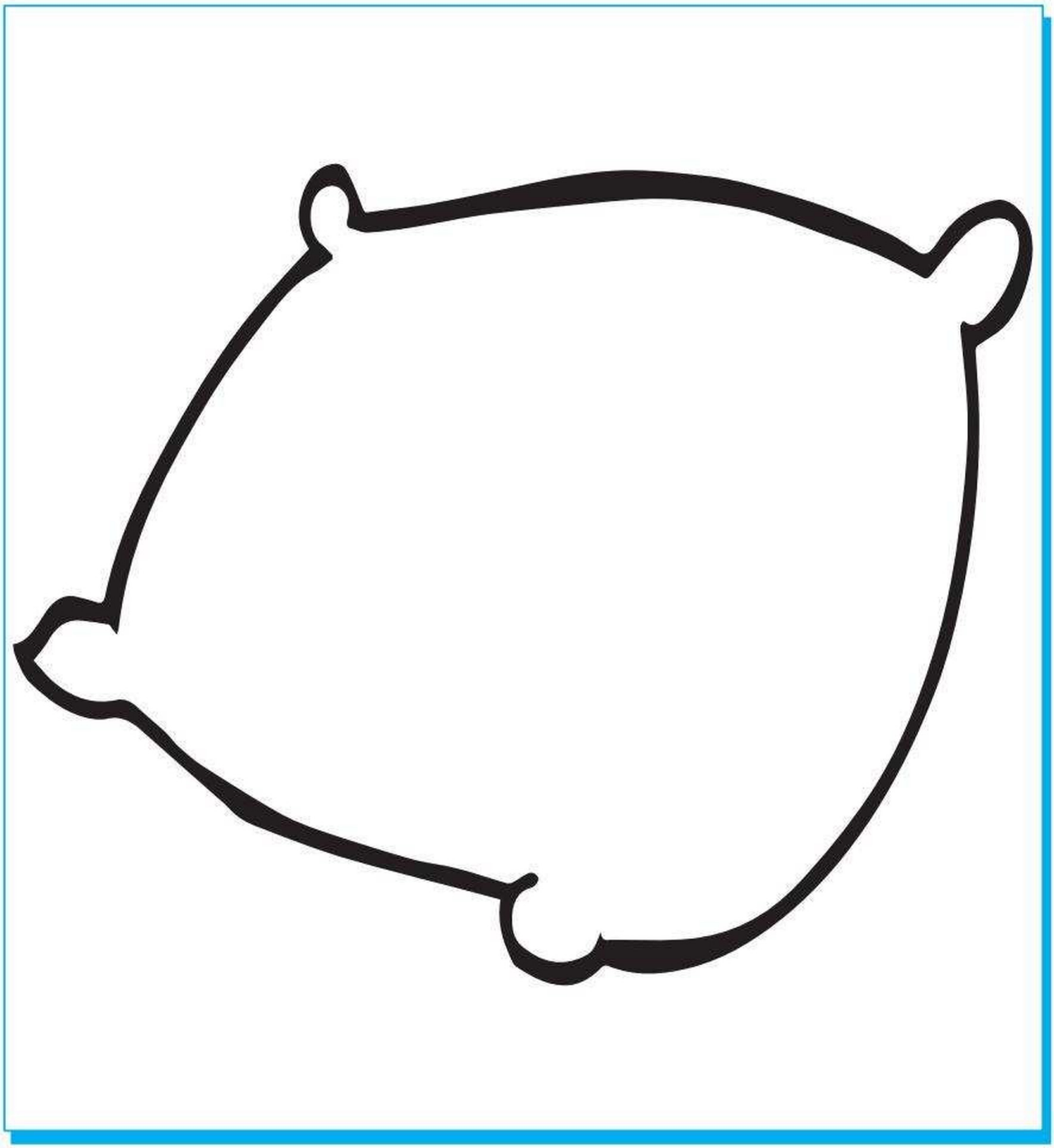

Pega algodón en la almohada.

Áspero

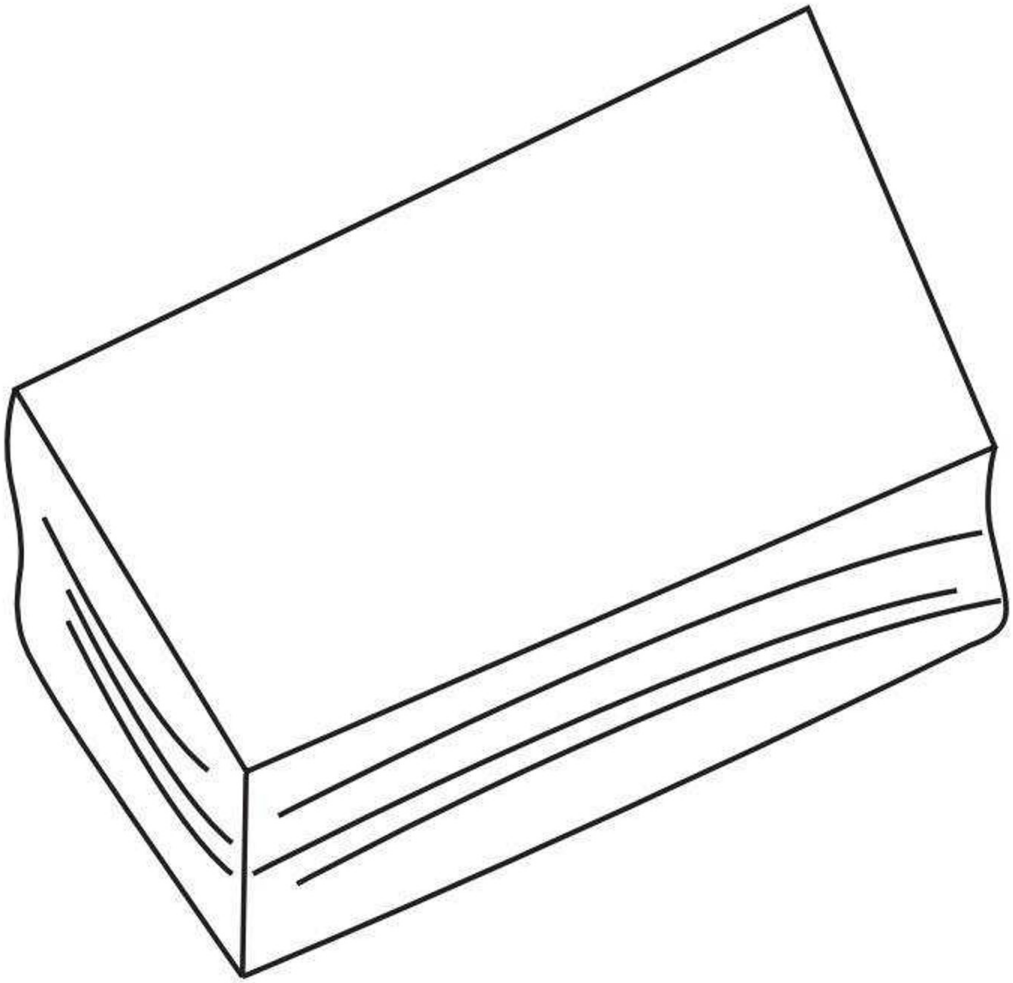

Pega la parte áspera de la esponja.

Números ordinales

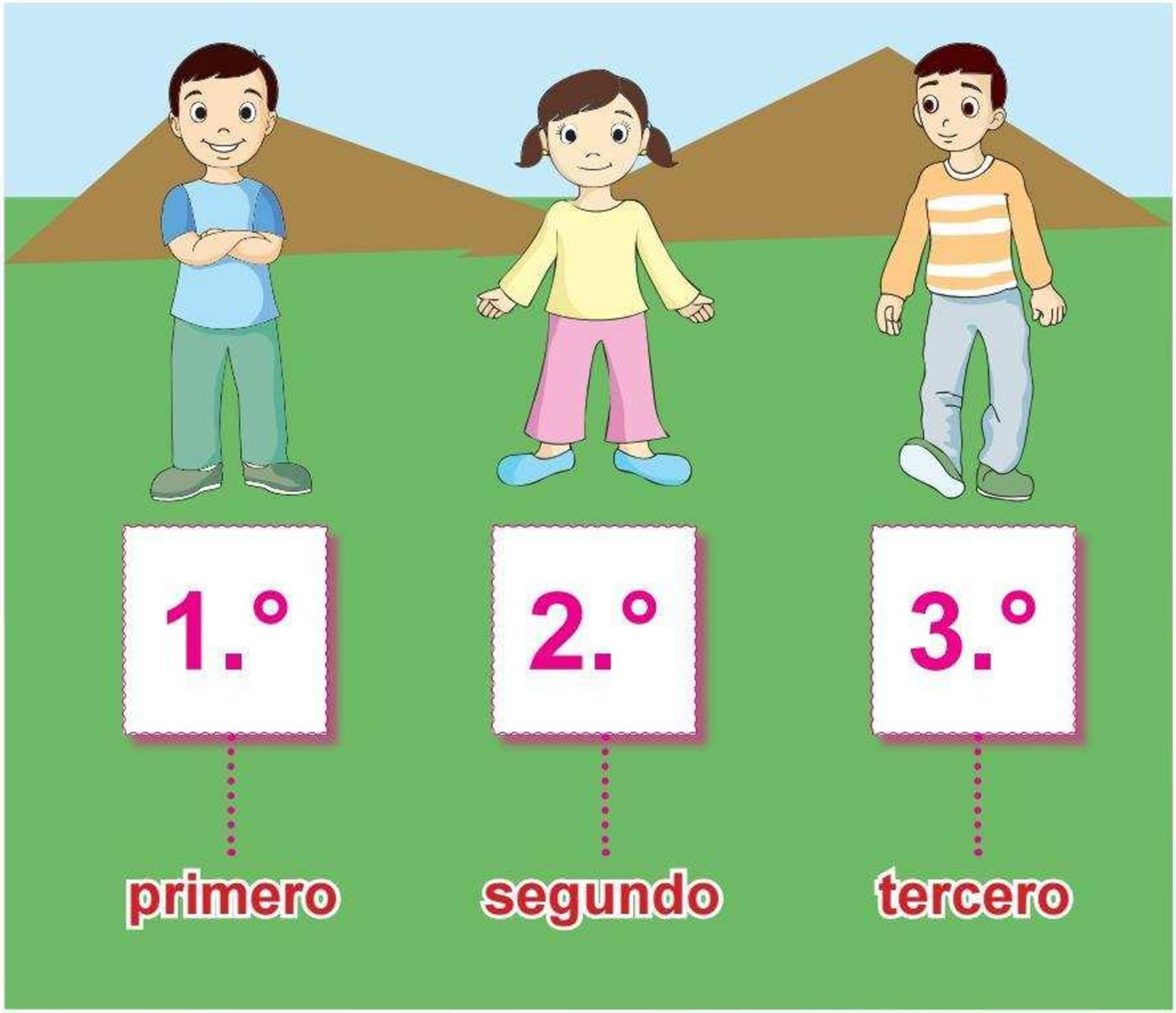

¿Qué lugar ocupa cada niño?

La carrera

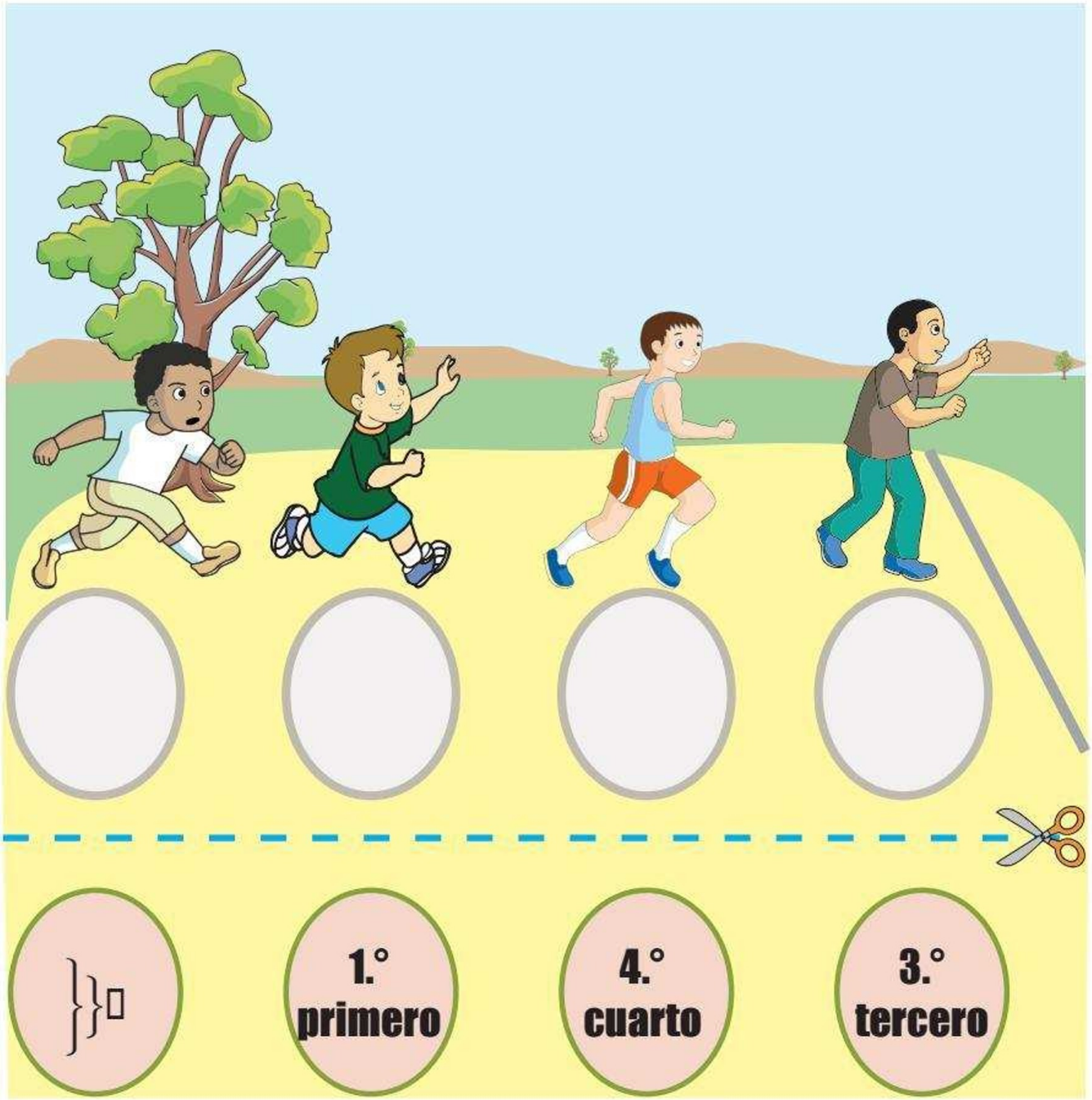

Los alumnos de 5 años realizaron una carrera. Coloca a cada uno la medalla que merece. (recorta y pega).

Idea de conjuntos

Noción de conjuntos y elementos

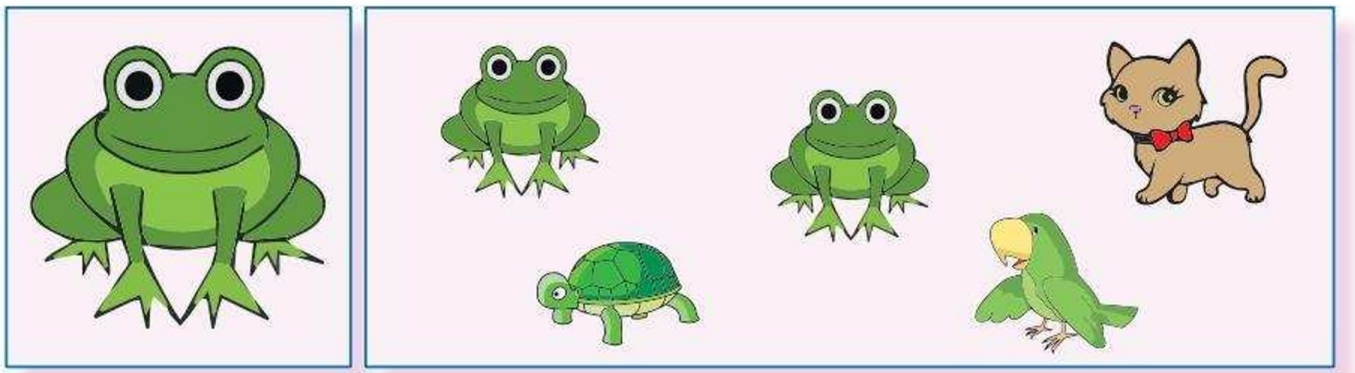

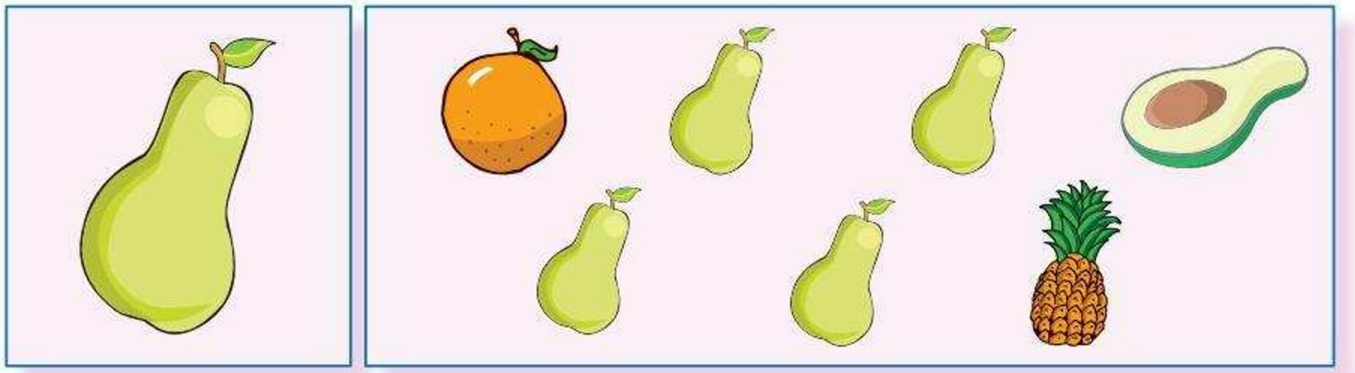

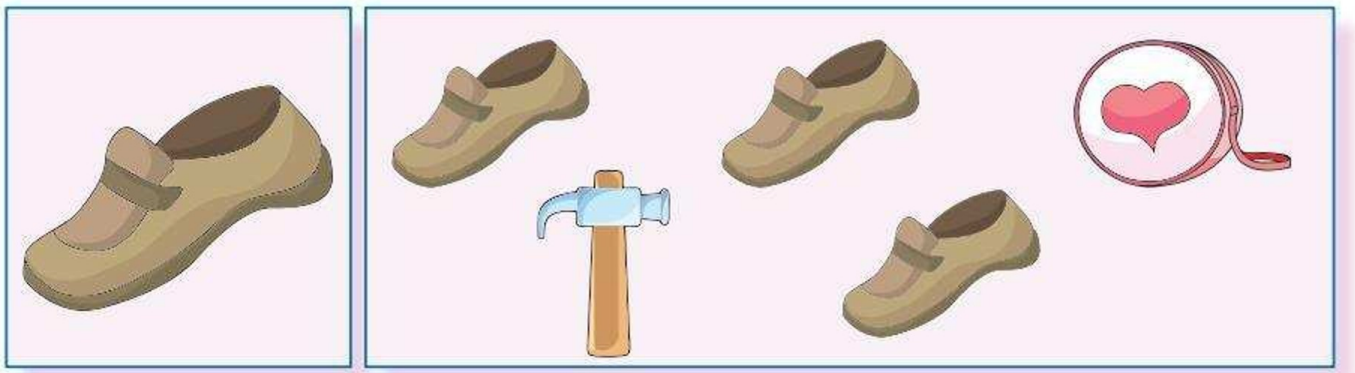

❖ Encierra, con una cuerda, los elementos iguales a la base.

Elementos: Uno más y uno menos

Colorea el conjunto que tiene un elemento más.

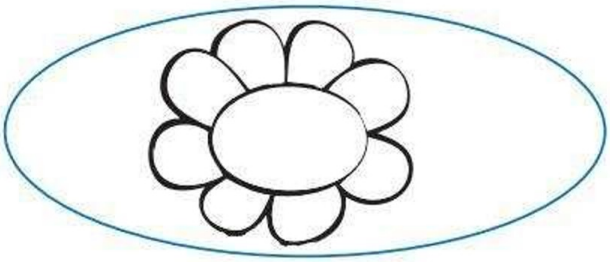

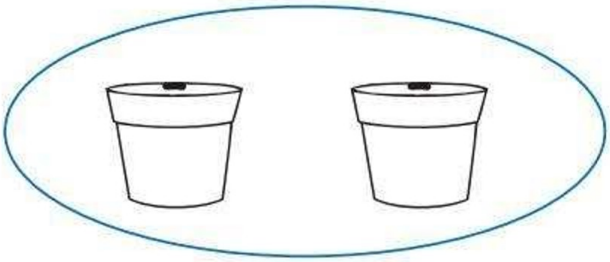

Colorea el conjunto que tiene un elemento más.

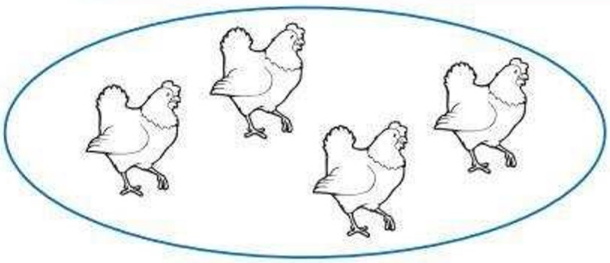

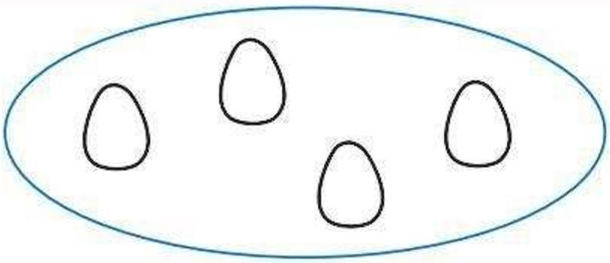

Colorea el conjunto que tiene un elemento menos.

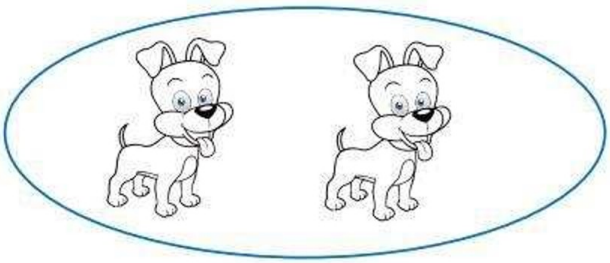

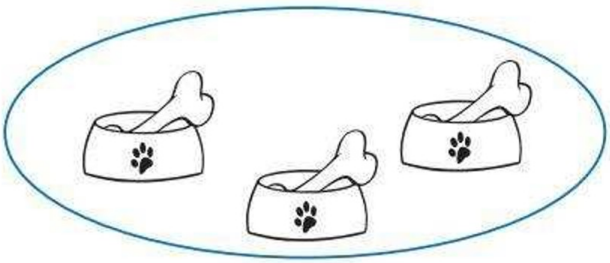

Colorea el conjunto que tiene un elemento menos.

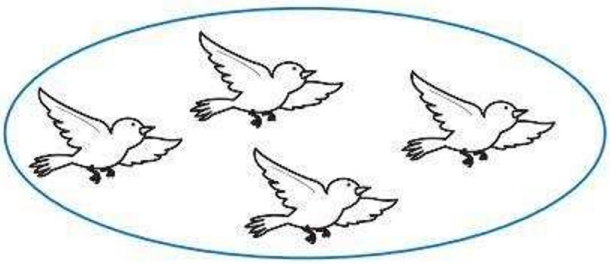

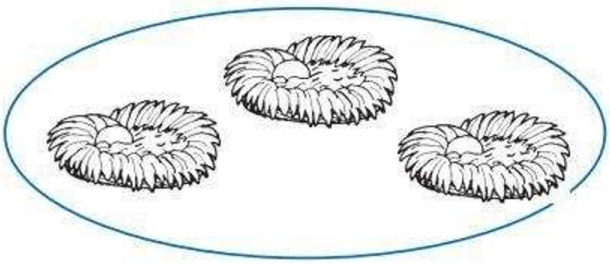

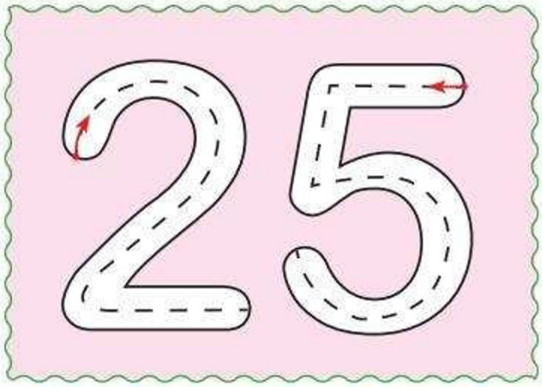

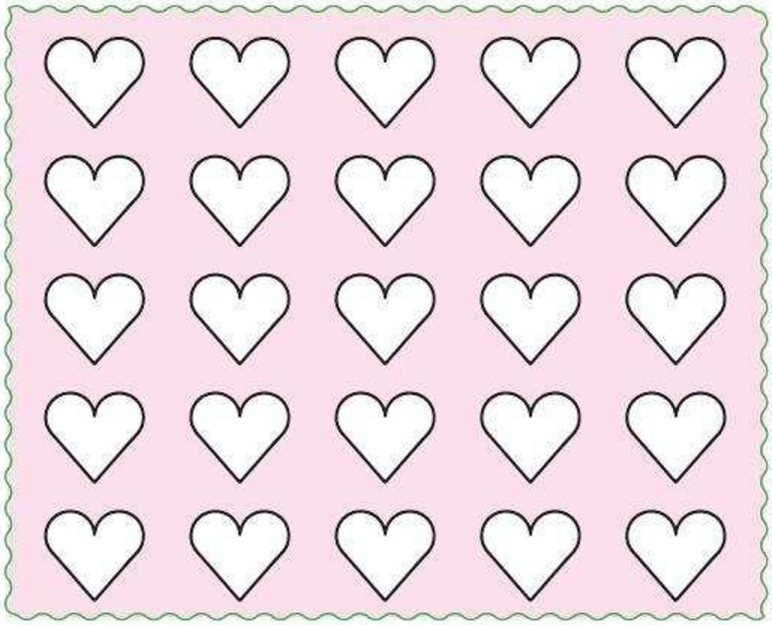

- Traza con plumón delgado.
- Pinto 25 ♥.
- Escribe el numeral 25.

25 25 25 25 25

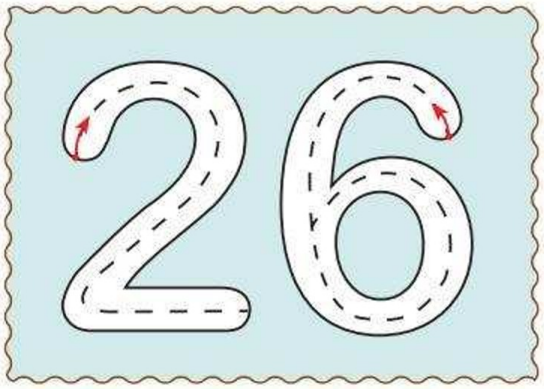

- Traza con plumón delgado.
- Deja dentro del 26 huellas de tu dedo índice.
- Escribe el numeral 26.

26 26 26 26 26

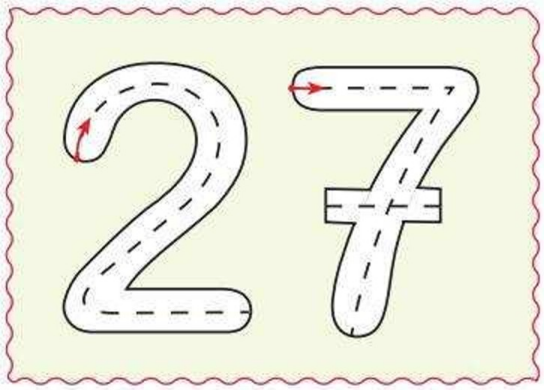

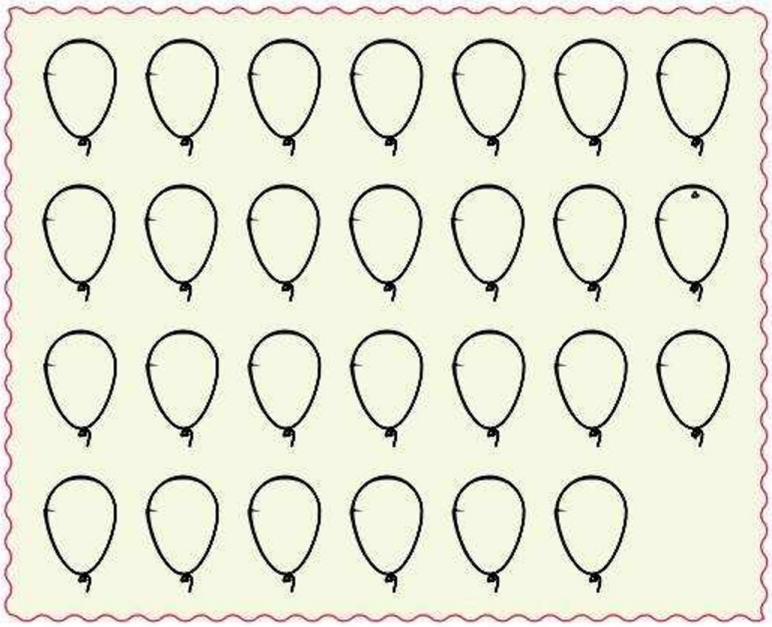

- Traza y escribe con lápiz.
- Pinta 27 globos.

2 7 2 7 2 7 2 7 2 7

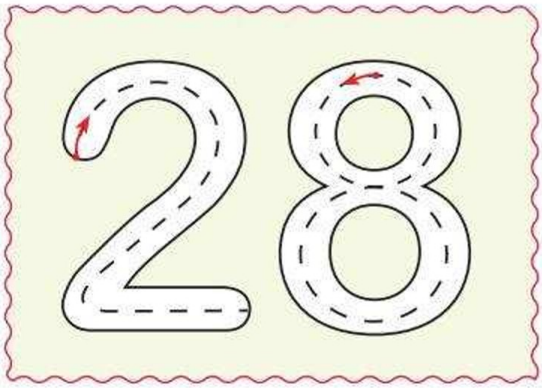

- Traza con plumón.
- Embolilla papel y pega 28 bolitas.
- Escribe el 28 con lápiz.

28 28 28 28 28

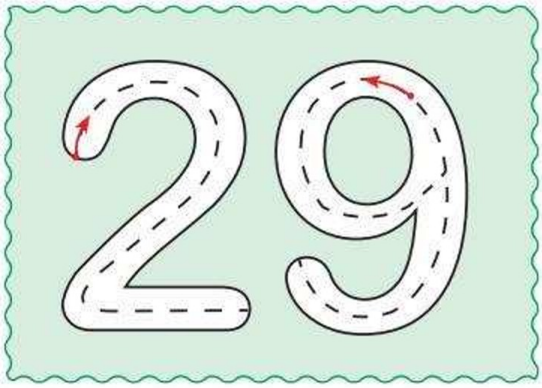

- Traza con plumón.
- Pega dentro de 29 bolitas de plastilina.
- Escribe el 29.

29 29 29 29 29

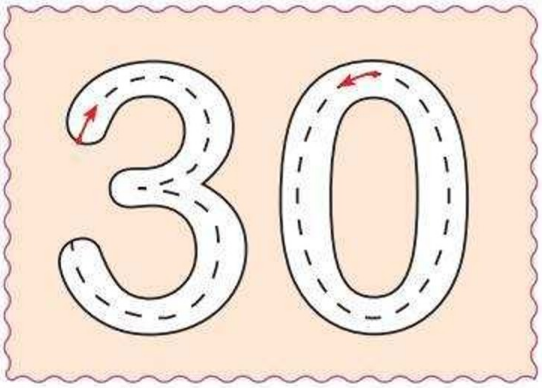

- Traza con plumón.
- Con plumón grueso deja 30 puntitos en el
- Escribe el 30,

30 30 30 30 30

Antes – Después

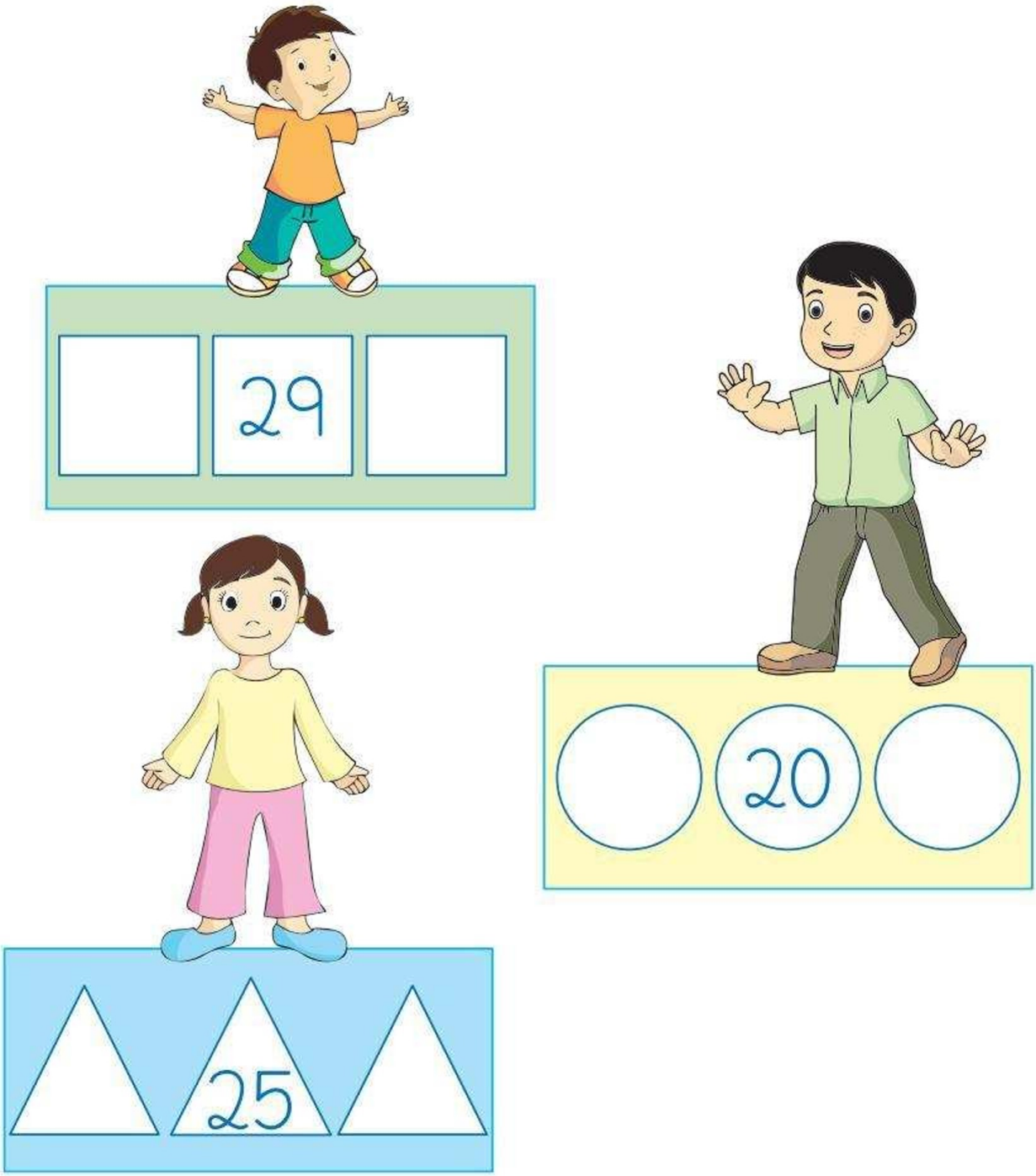

Escribe el número anterior o posterior que falta.

Anterior

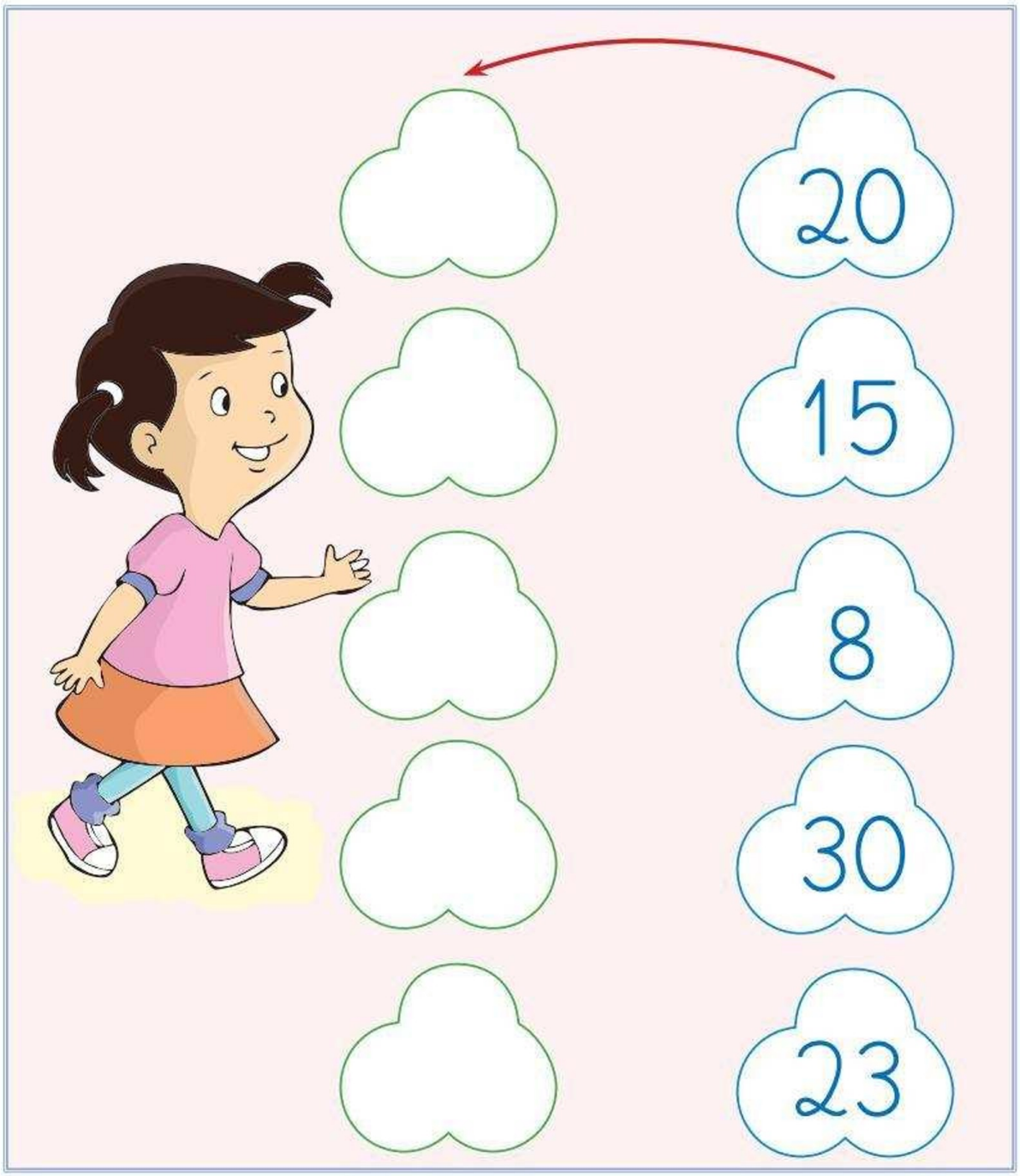

Escribe el numeral anterior.

Posterior

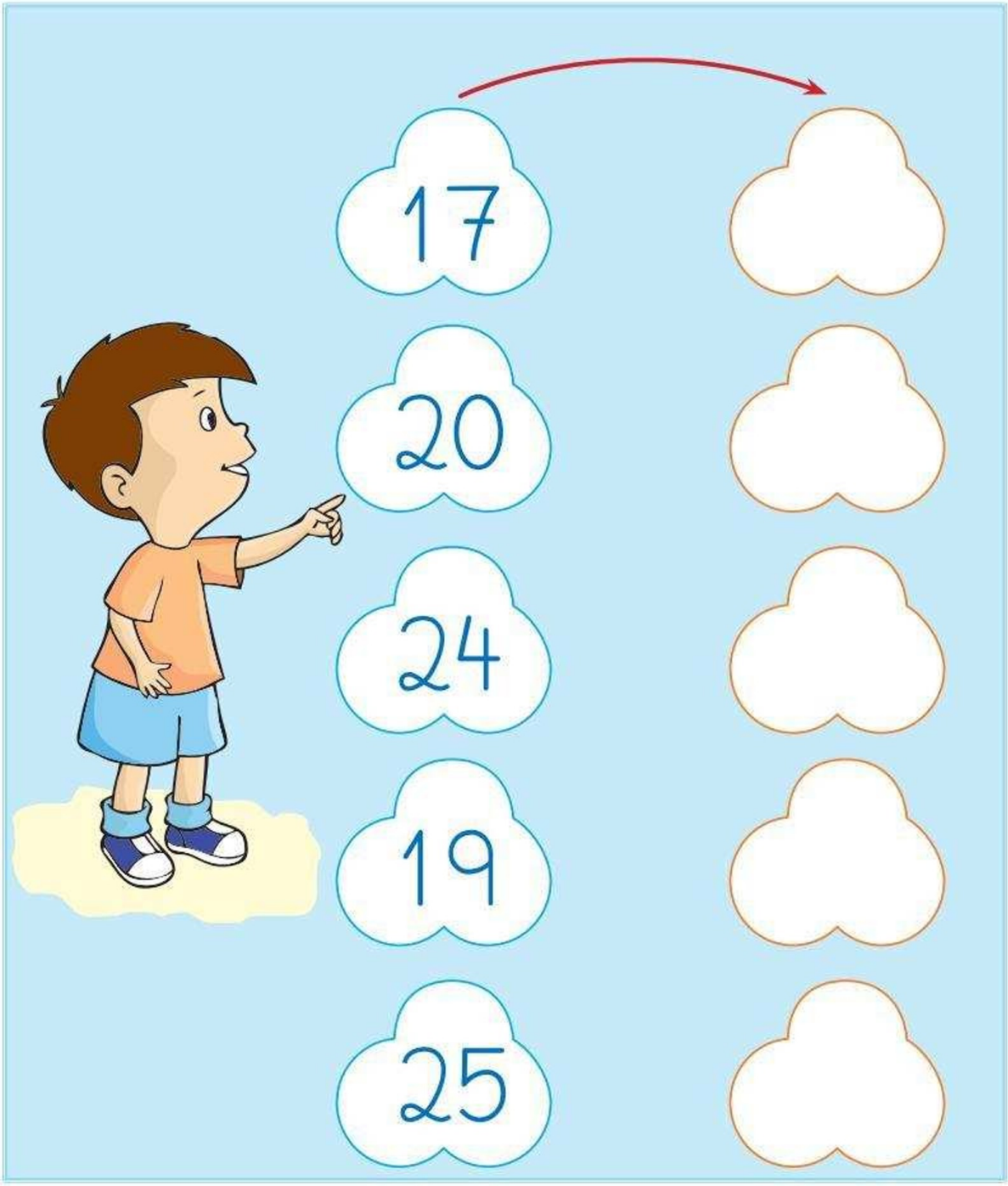

Escribe el numeral posterior.

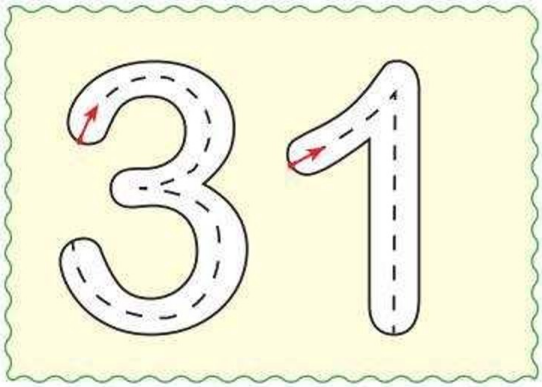

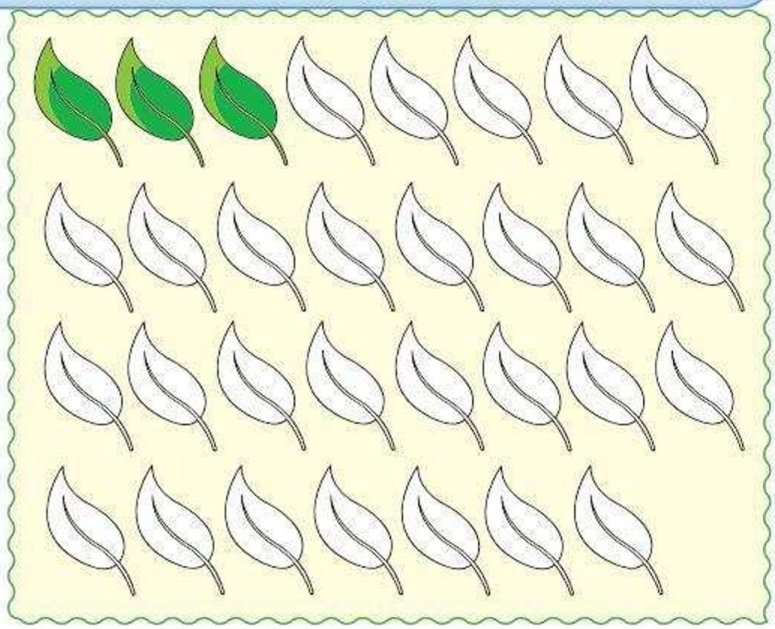

- Traza con plumón.
- Pinta 31 hojas
- Escribe el 31.

3 1 3 1 3 1 3 1 3 1

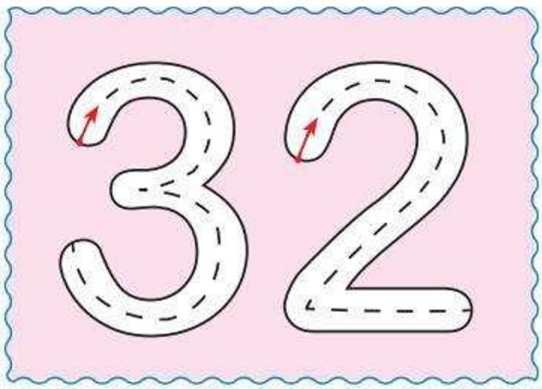

- Traza con plumón.
- Pega 32 lentejuelas
- Escribe el 32.

32 32 32 32 32

El que busca, encuentra

Pinta de rojo el techo de la primera y de la quinta casa.

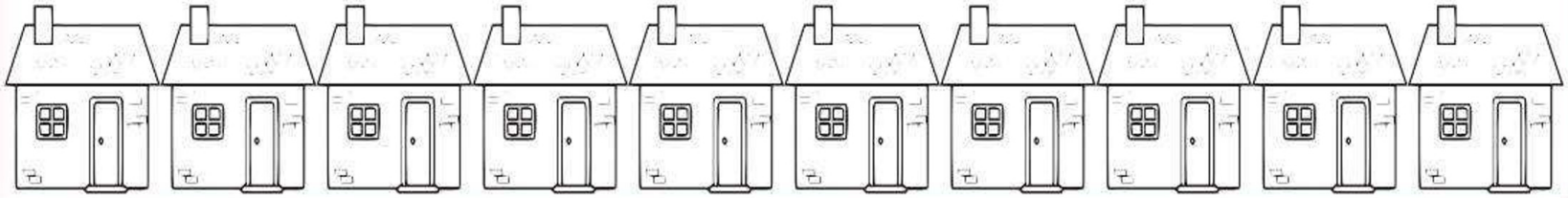

Coloca las velitas al sexto y noveno pastel.

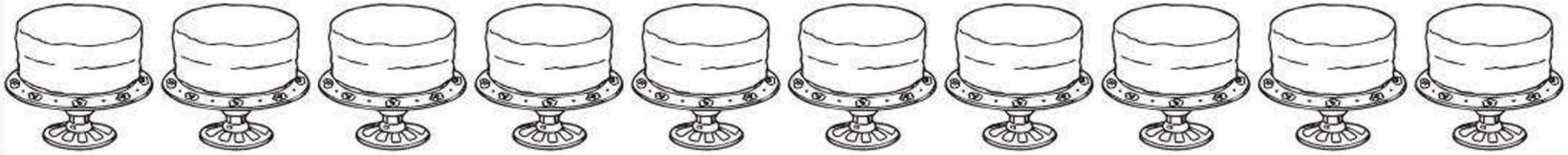

Dibuja globos en el tercero y séptimo de los payasos.

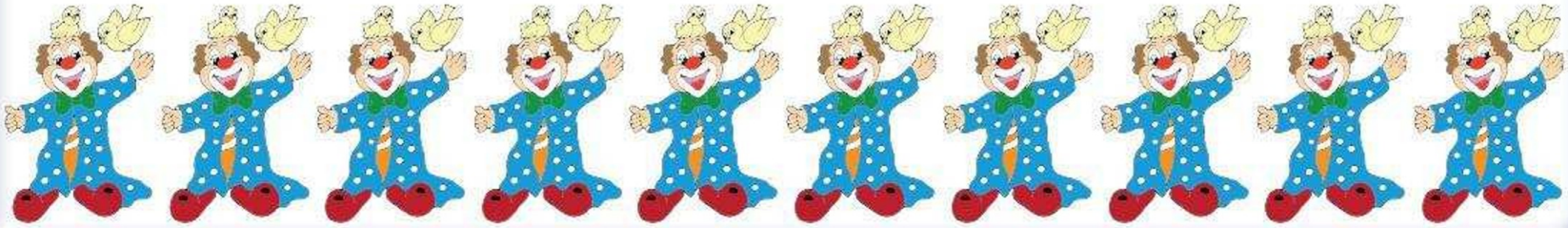

Cuerpos geométricos

- Son aquellos que presentan volumen y tamaño como por ejemplo el cubo, pirámide, el cilindro.

cubo

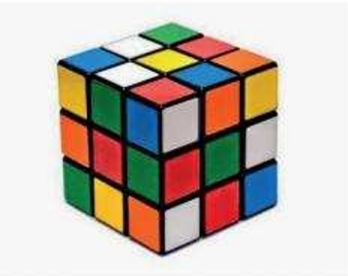

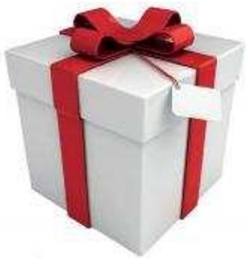

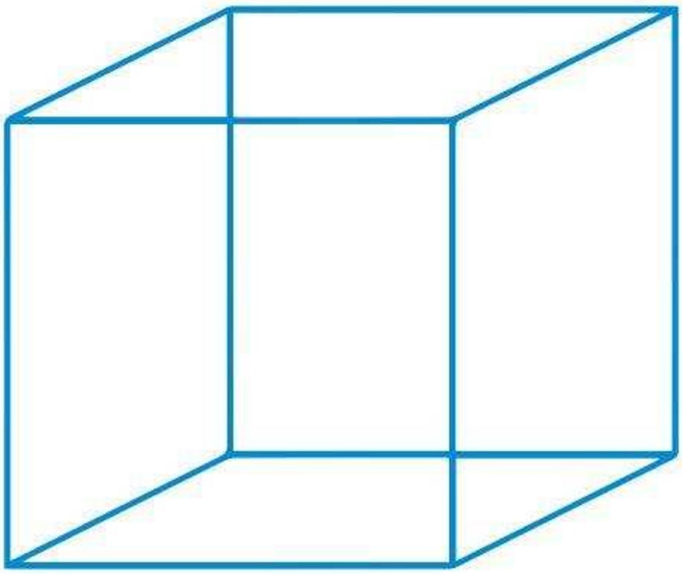

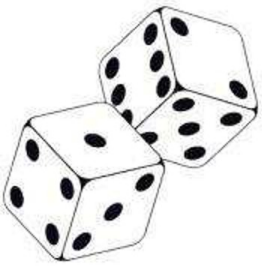

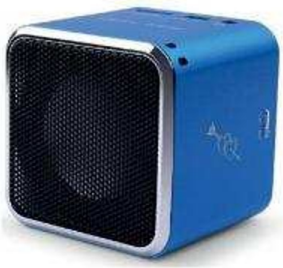

Elabora un cubo.

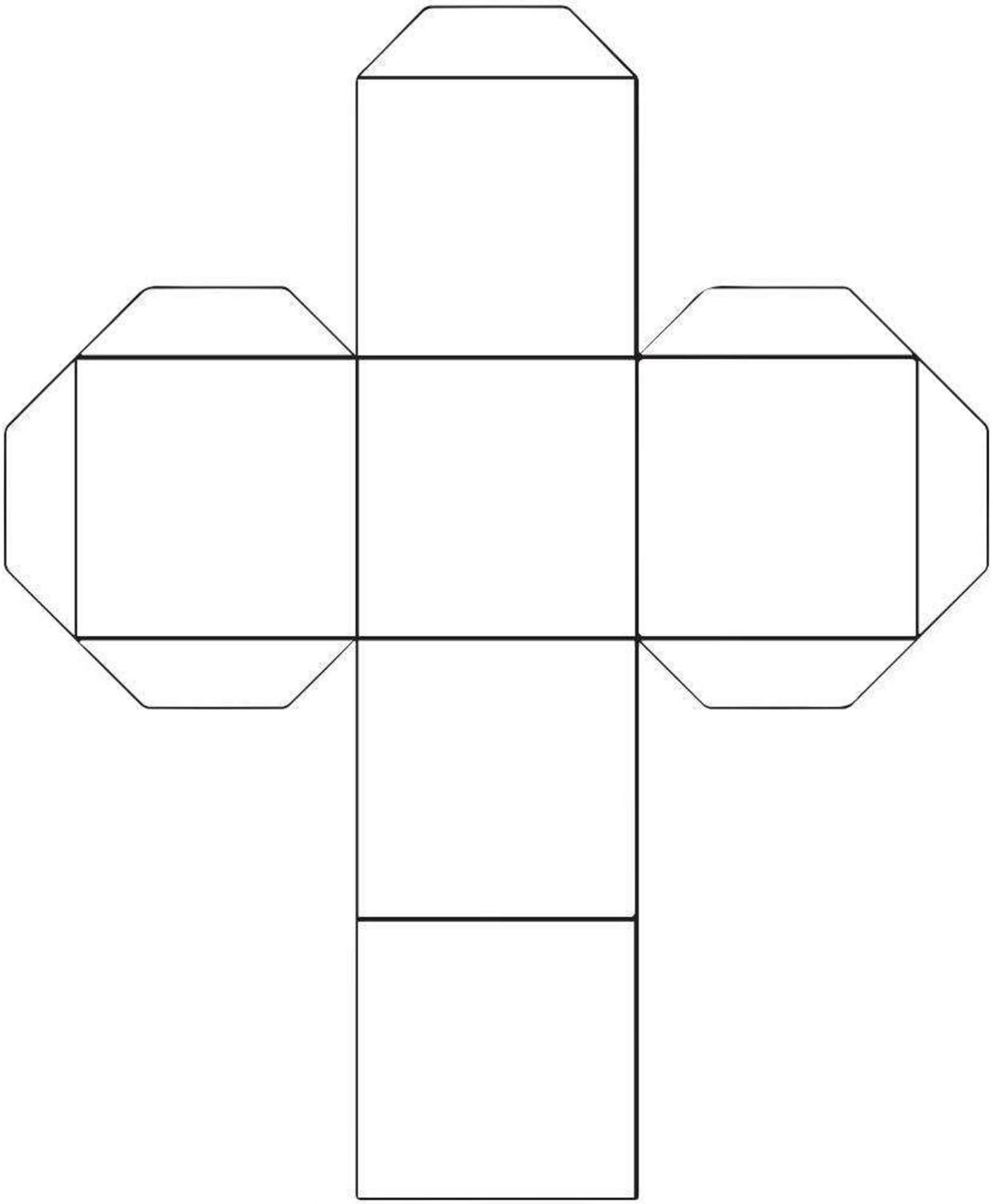

Pirámide

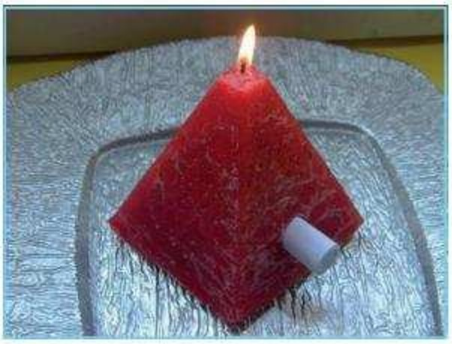

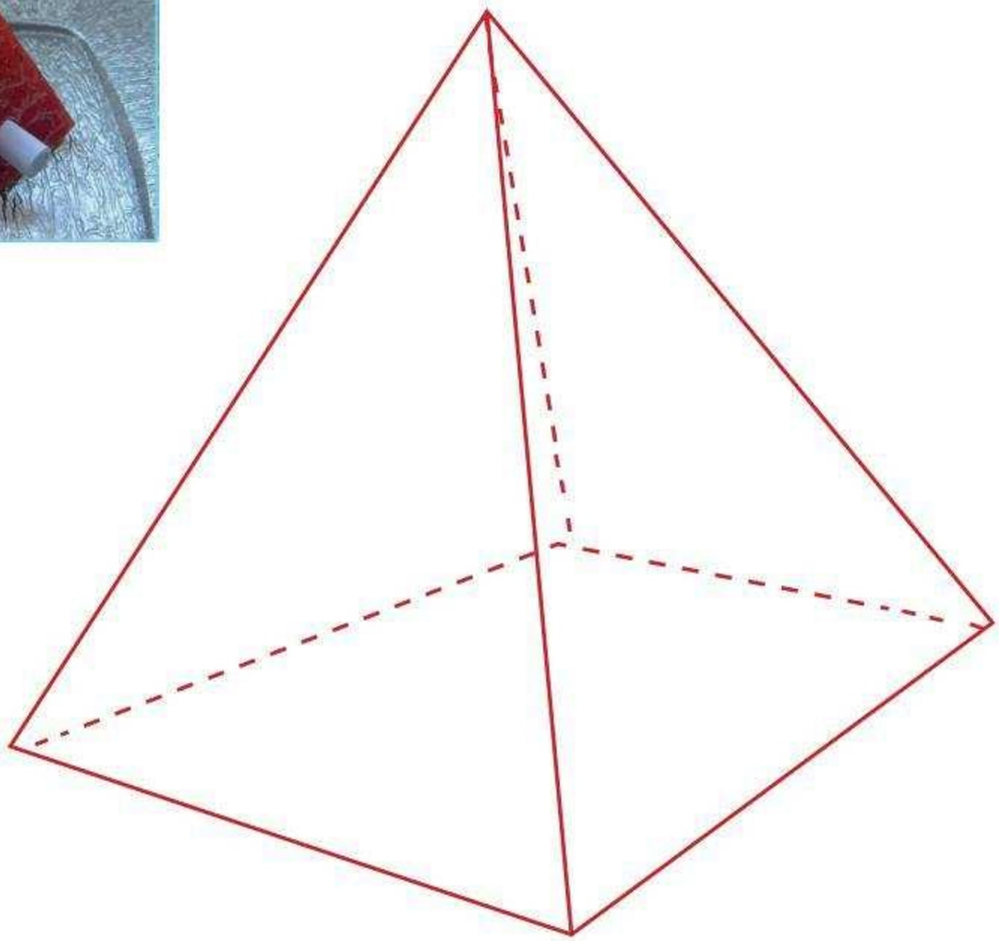

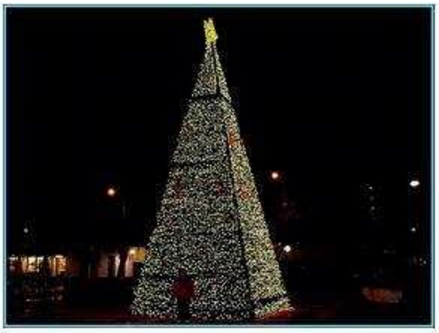

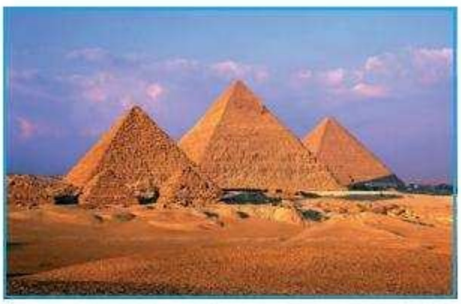

Elabora un pirámide.

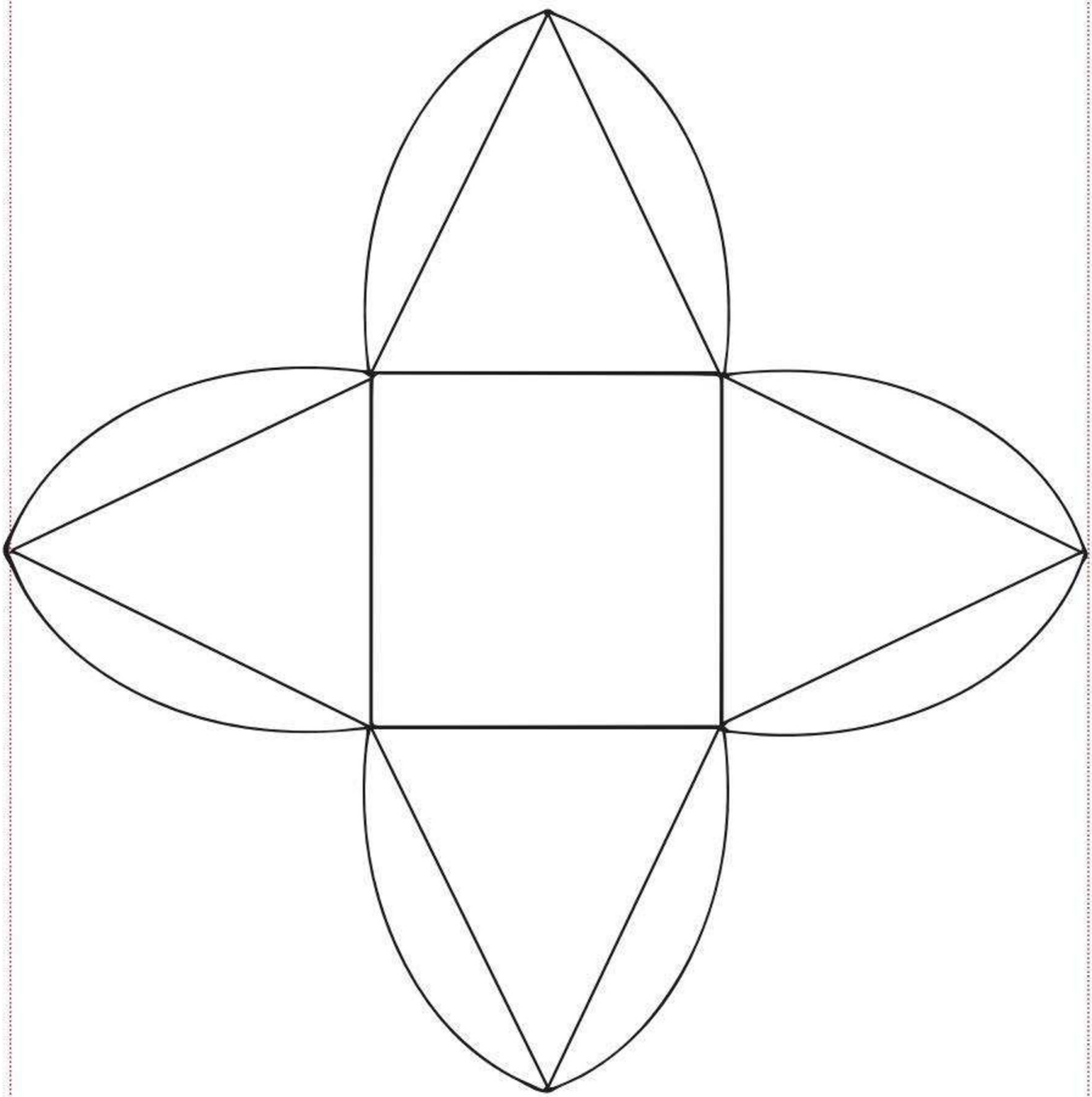

Cilindro

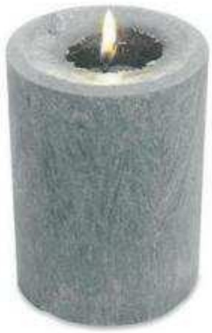

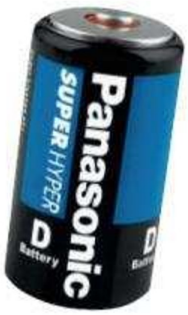

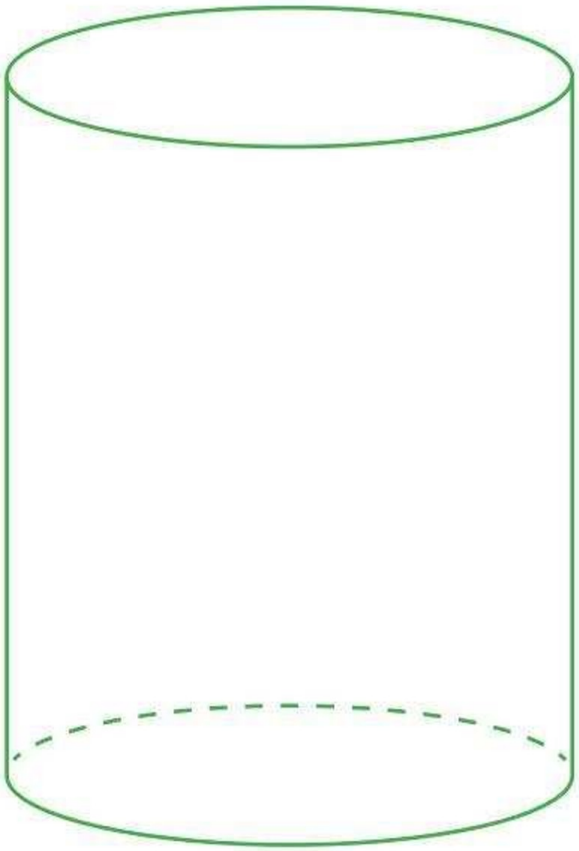

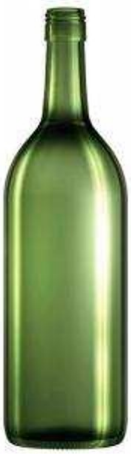

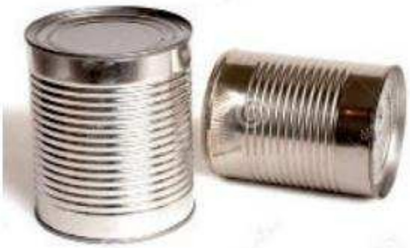

Elabora un cilindro.

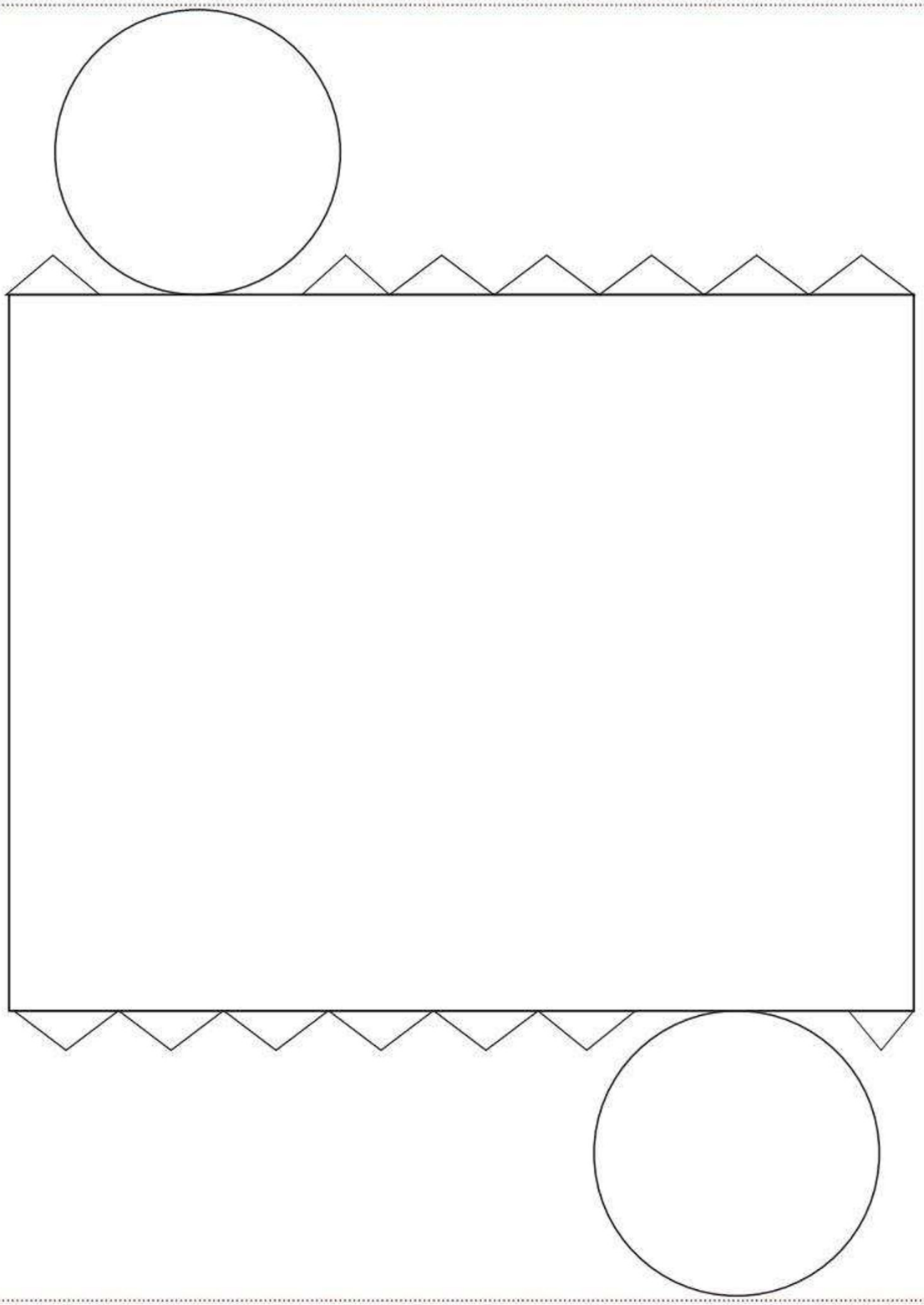

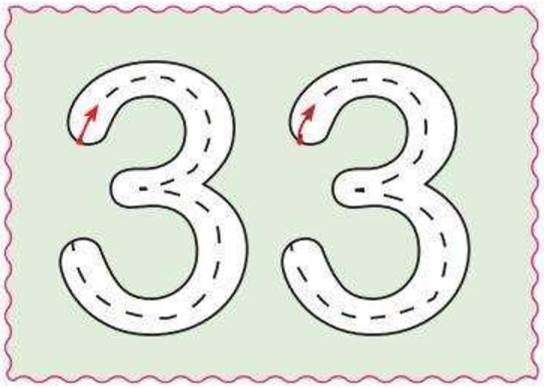

- Traza con plumón.
- Pega dentro de 33 lentejuelas grandes.
- Escribe el 33.

33 33 33 33 33

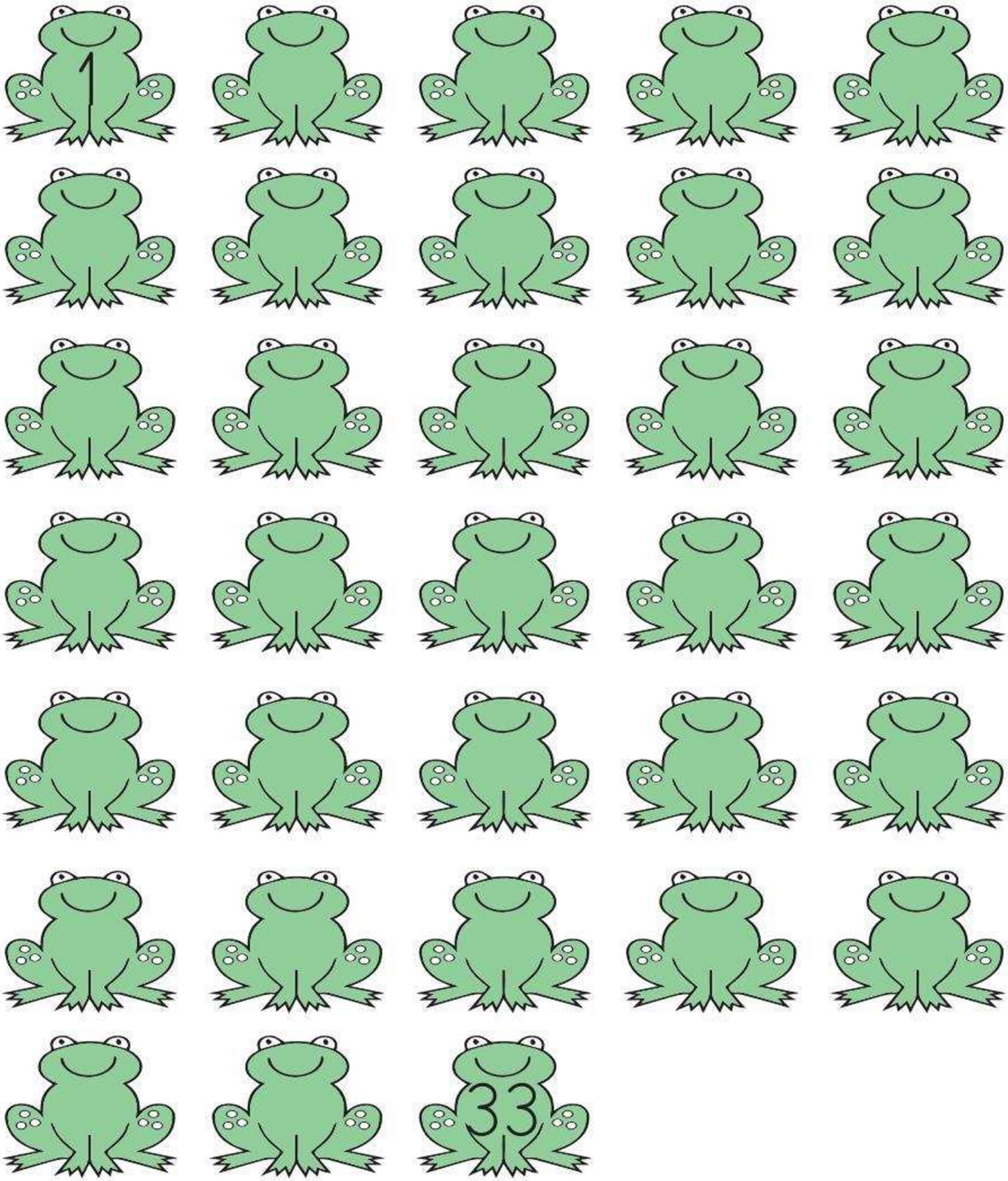

Completa.

Completa según el numeral.

31	32	33
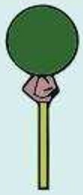	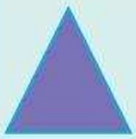	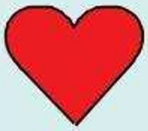

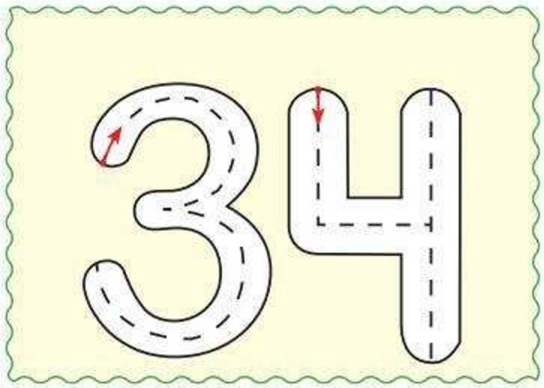

- Traza con plumón.
- Pega dentro de ☐ 34 frijoles.
- Escribe el 34.

3 4 3 4 3 4 3 4 3 4

Dibuja objetos según la cantidad que te indica el conjunto.

33

34

32

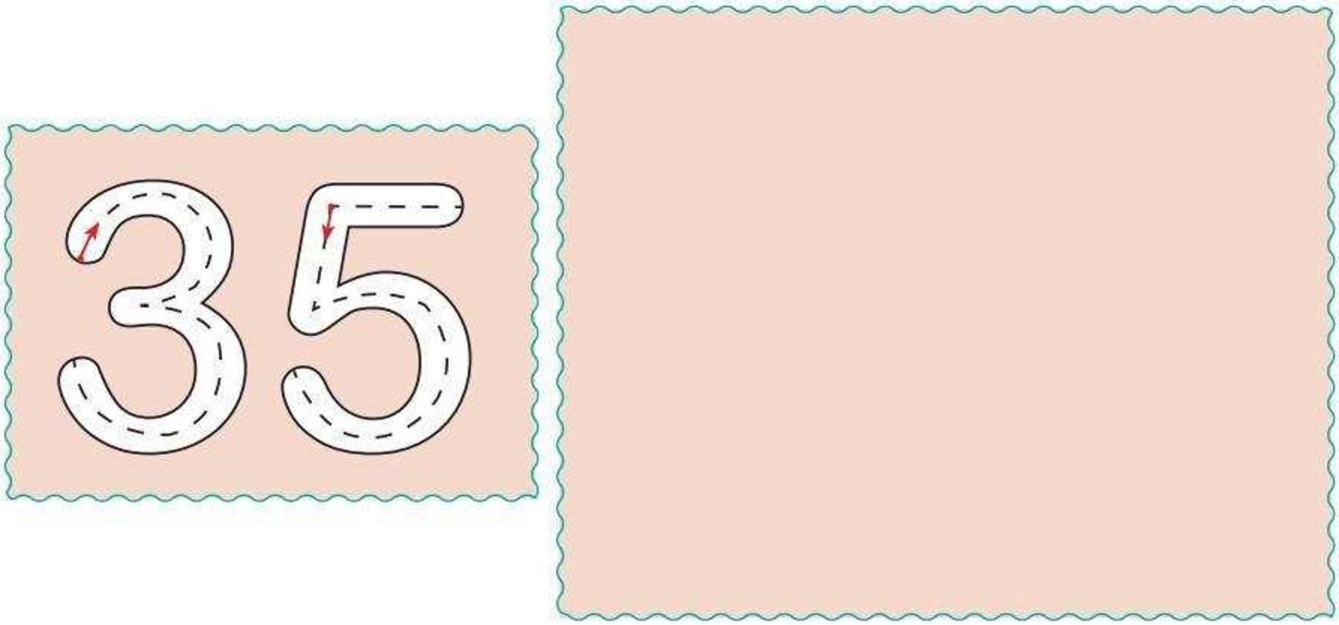

- Traza con plumón delgado.
- Pega dentro de 35 cuadrados de papel lustre.
- Escribe el 35.

35 35 35 35 35

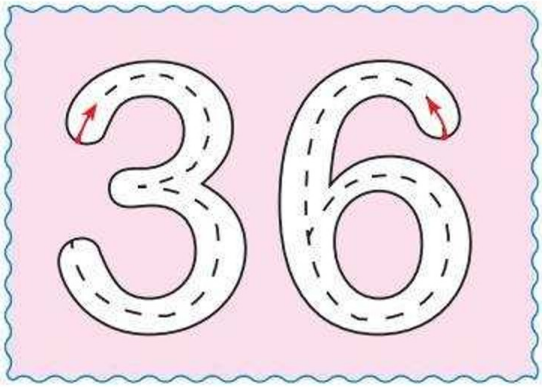

- Traza con plumón.
- Pega dentro de 36 bolitas de plastilina.
- Escribe el 36, realiza.

36 36 36 36 36

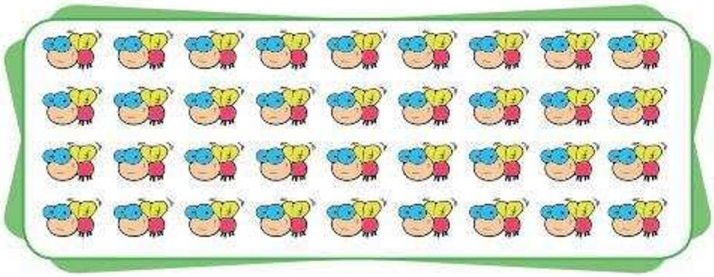

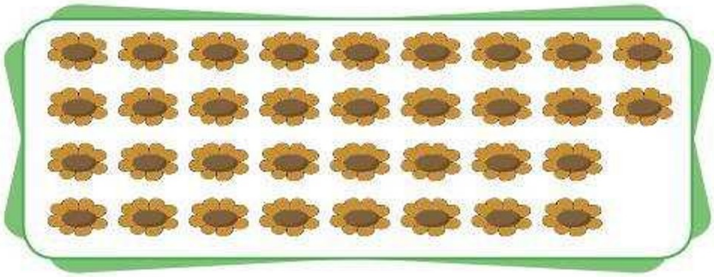

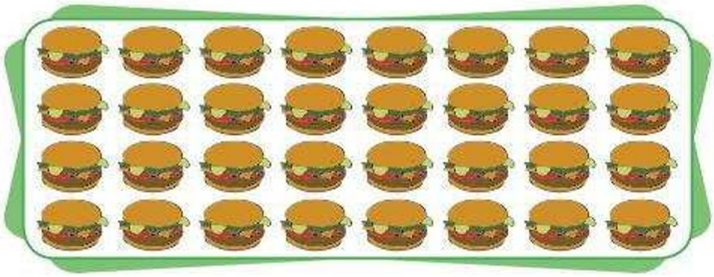

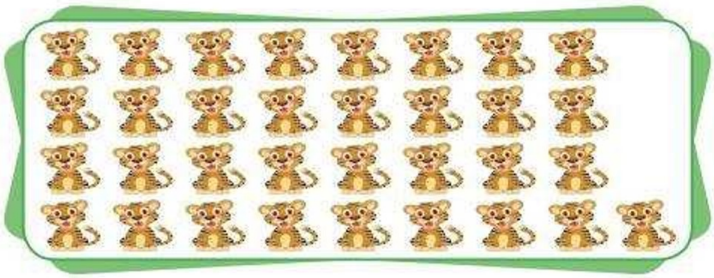

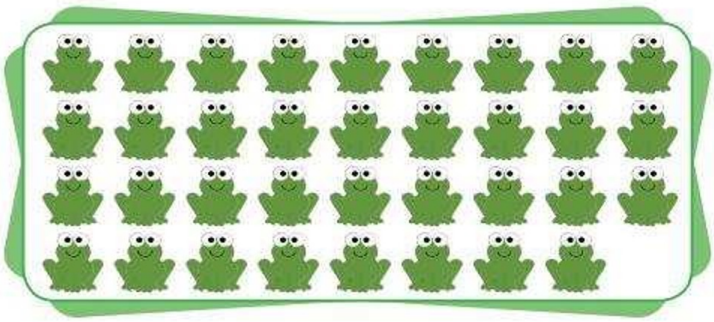

Une según la cantidad.

32

33

34

35

36

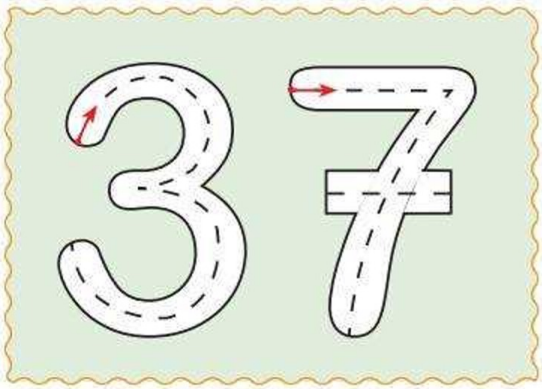

- Traza con plumón.
- Pega dentro de 37 pica - pica.
- Escribe el 37.

3 7 3 7 3 7 3 7 3 7

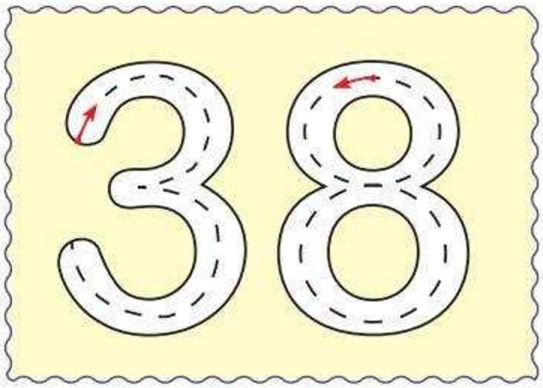

- Traza con plumón.
- Dibuja 38 círculos.
- Escribe el 38.

38 38 38 38 38

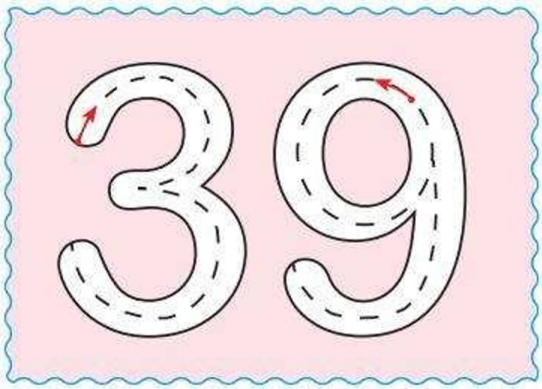

Traza con plumón.
Pega y recorta dentro de 39 lápiz.
Escribe el 39.

39 39 39 39 39

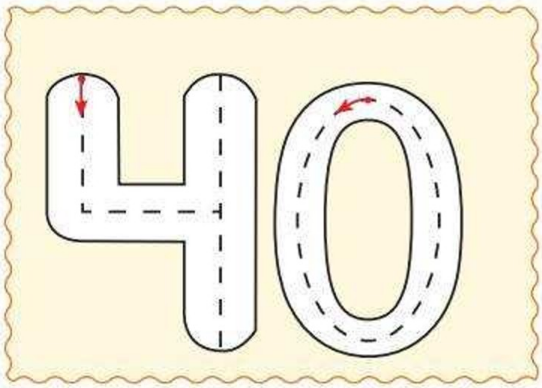

Traza con plumón.
Pega 40 ▭ de papel lustre.
Escribe el 40.

40 40 40 40 40

Somos la familia del 40

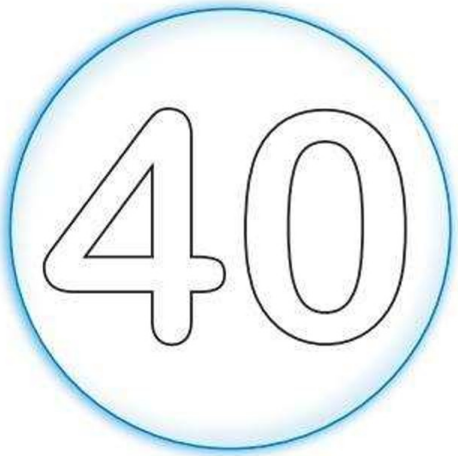

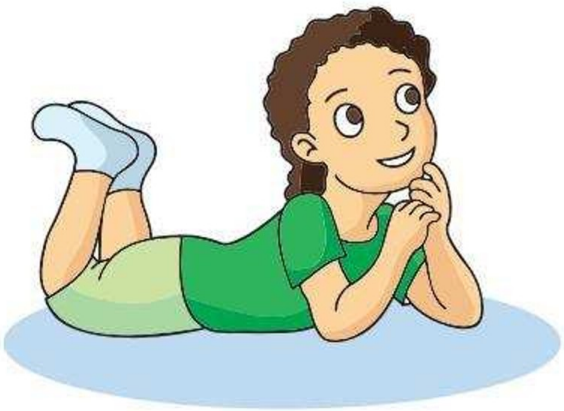

Completa el siguiente esquema con ayuda de tu maestra.

+ 0 =	
+ 1	
+ 2 =	
+ 3 =	
+ 4 =	
+ 5 =	
+ 6 =	
+ 7 =	
+ 8 =	
+ 9 =	

40									

Reconoce números mayores que 10.

Recta Numérica

Salta en la recta numérica según indica.

10 al 20

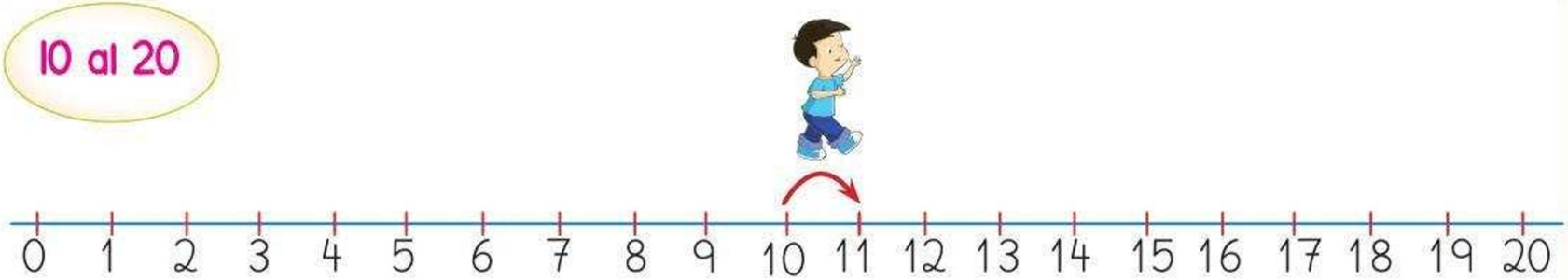

1 al 17

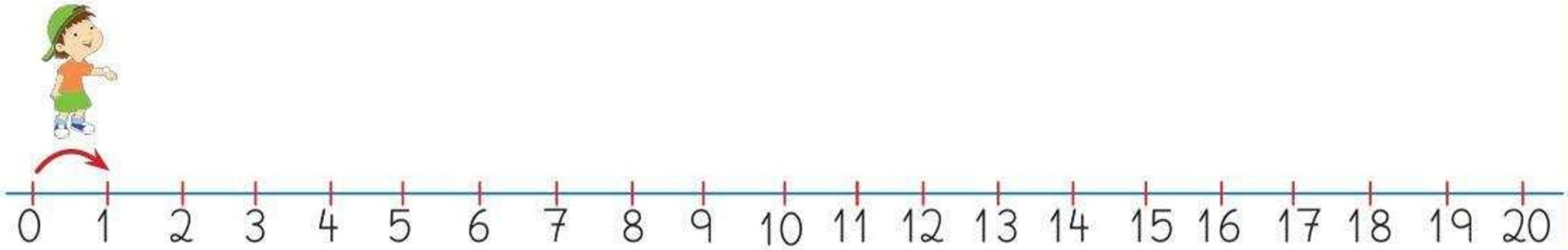

Recta Numérica

Saltamos en la recta numérica.

0 al 9

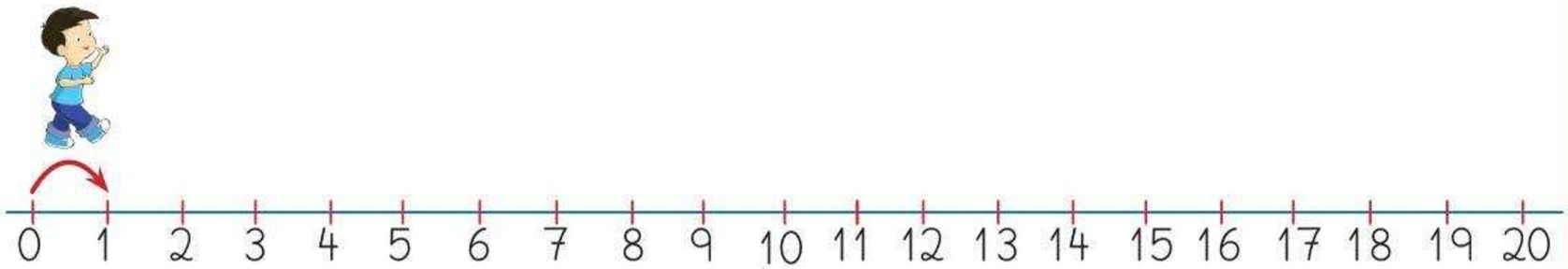

1 al 20

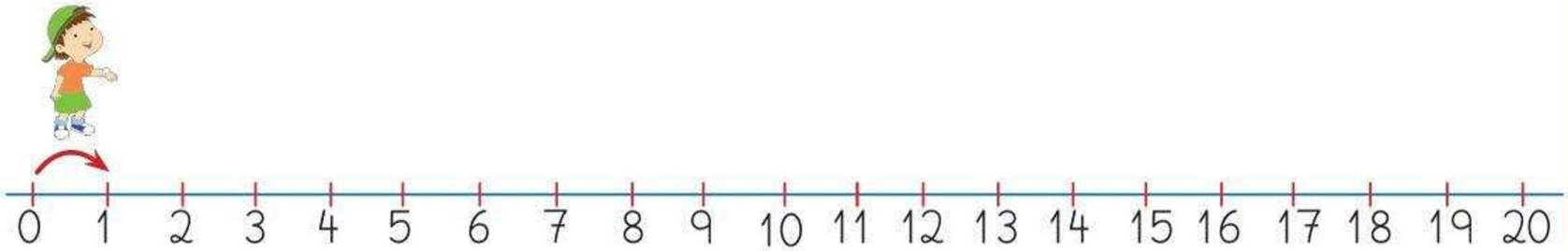

Trayectoria

Cerca – Lejos

Reconoce diferentes direccionalidades al desplazarse: hacia adelante, hacia atrás, hacia arriba y hacia abajo.

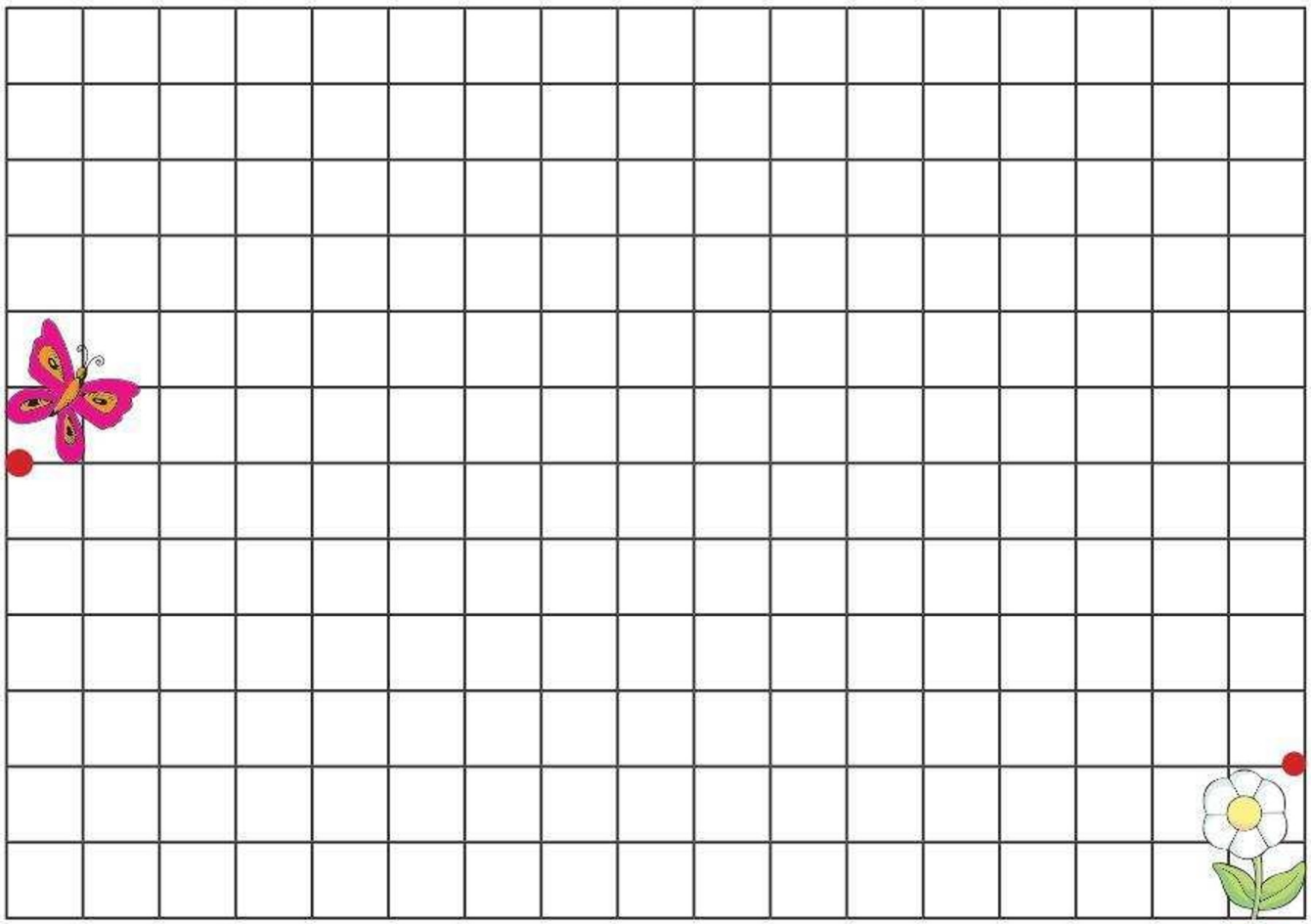

Traza el camino de la mariposa, según el siguiente código.

3→ 4↑ 6→ 5↓ 2→ 3↓ 6→

Desplazamiento en cuadrículas

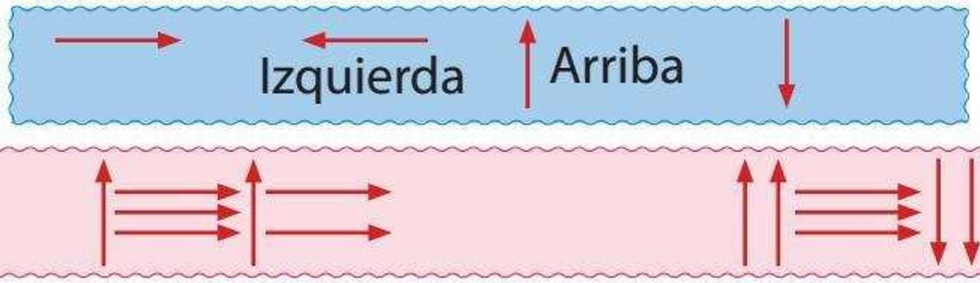

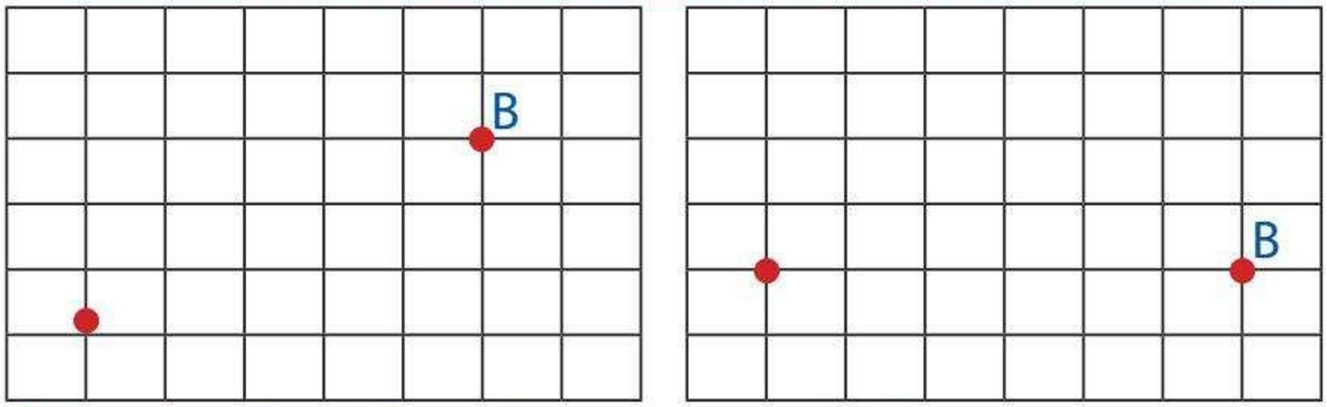

I.

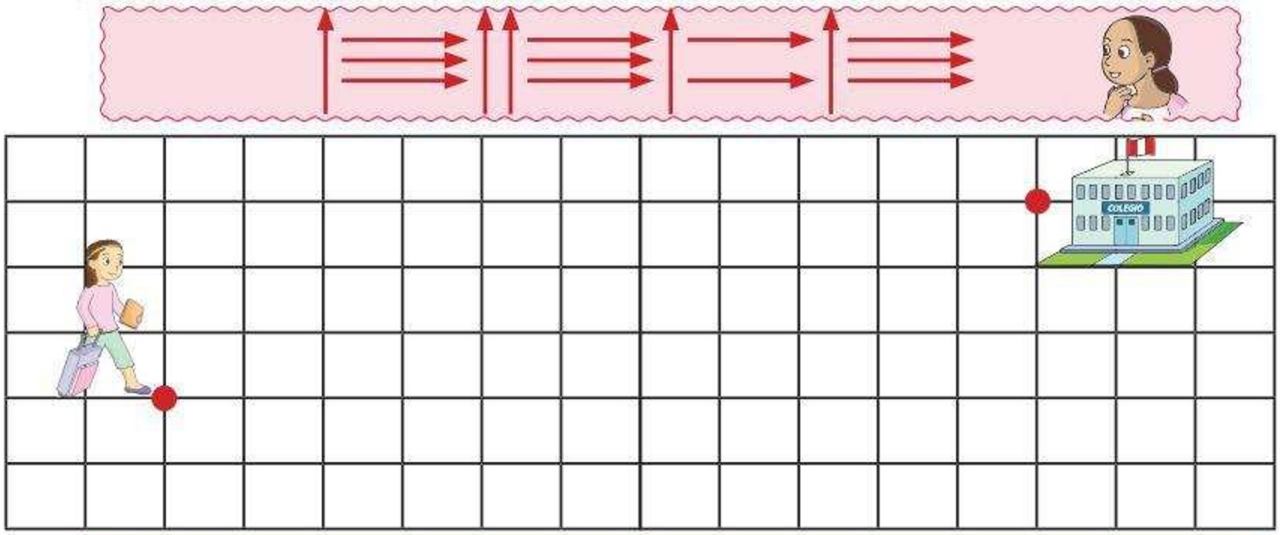

Ayuda a la niña a llegar a su colegio.

❖ Reproduce movimientos o desplazamientos de personas, animales u objetos, con su cuerpo, material concreto, dibujo, modelado.

Liviano - Pesado

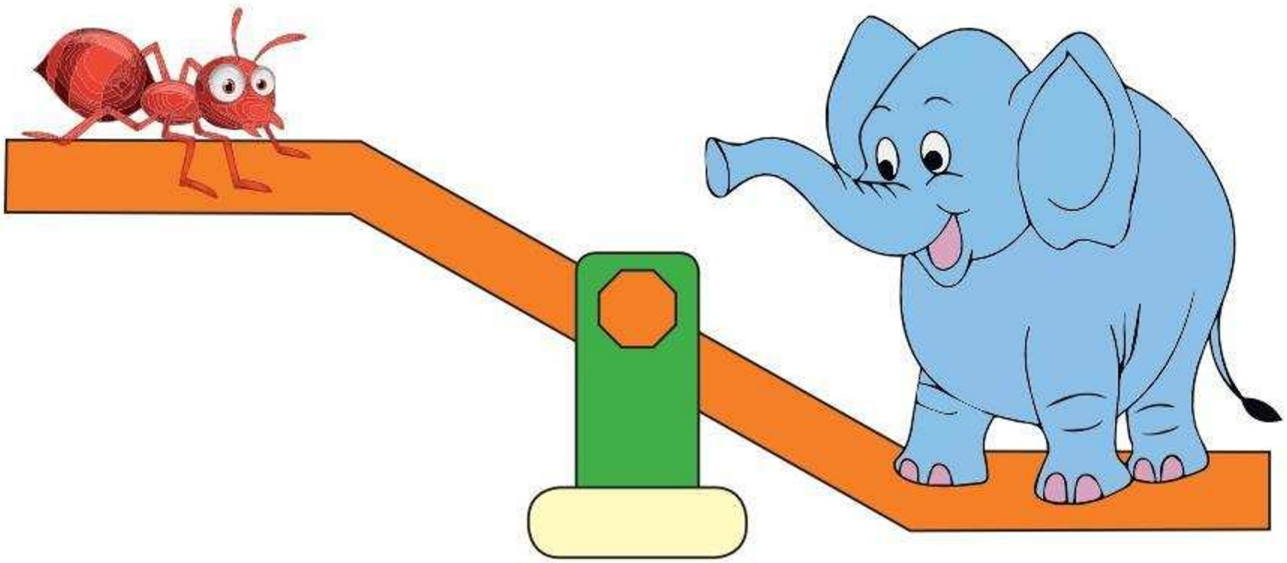

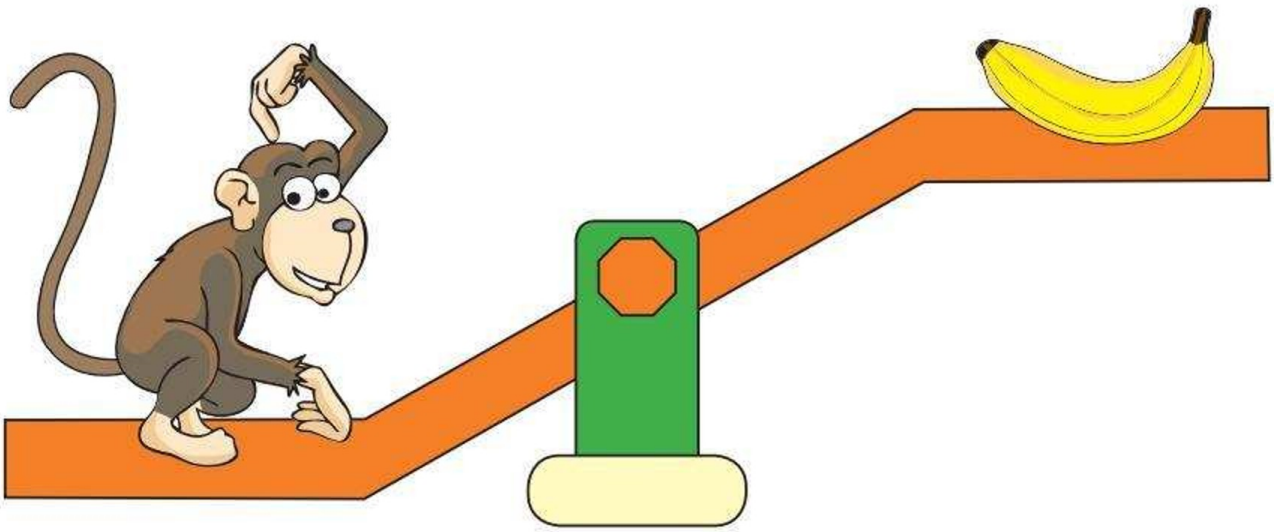

Rodea en círculo al más liviano, y marca con una (X) al más pesado.

Pertenece

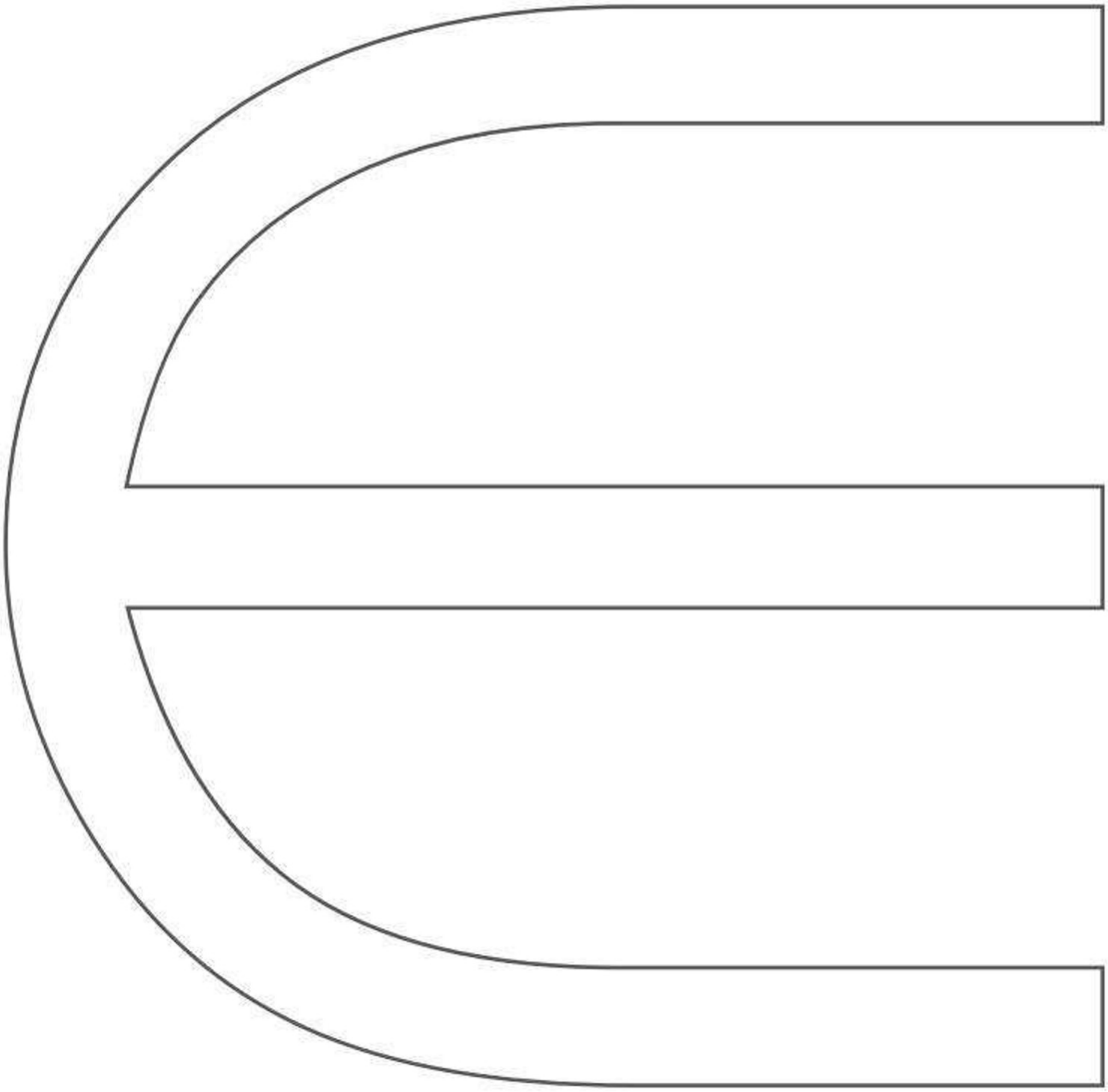

Embolilla papel rojo en el signo $\in$

NO Pertenece

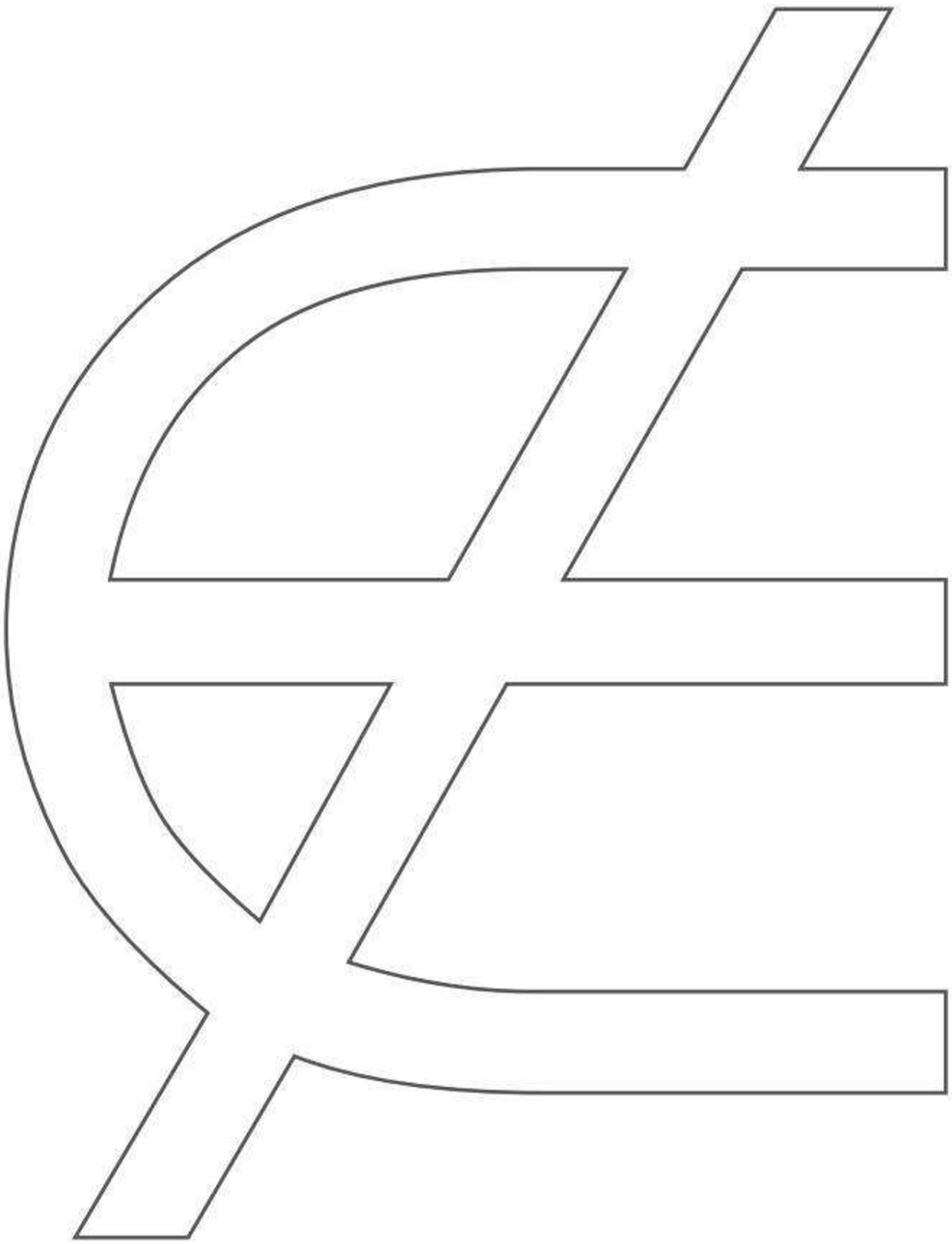

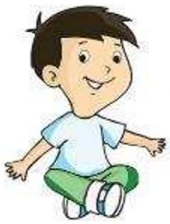

Deja tus huellitas de tempera rojo en el signo $\notin$

El signo ($\in$) se lee: **"PERTENECE"** y ($\notin$) se lee: **"NO PERTENECE"**

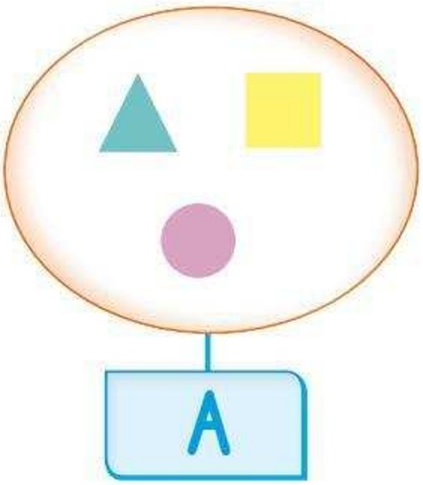

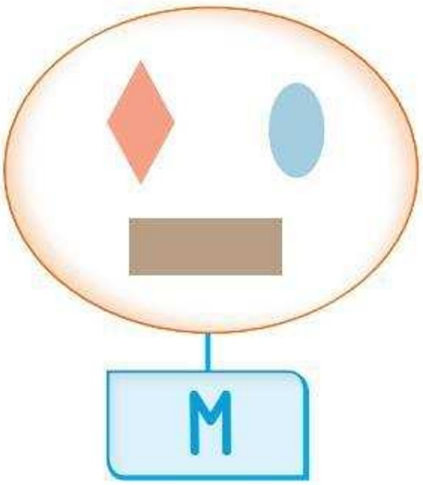

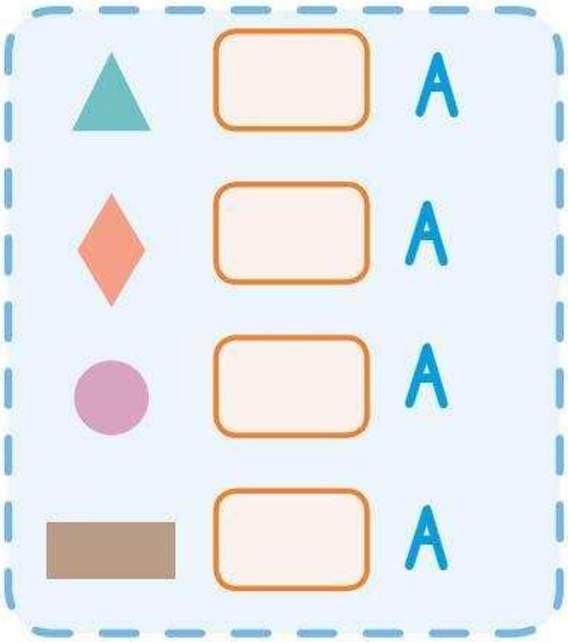

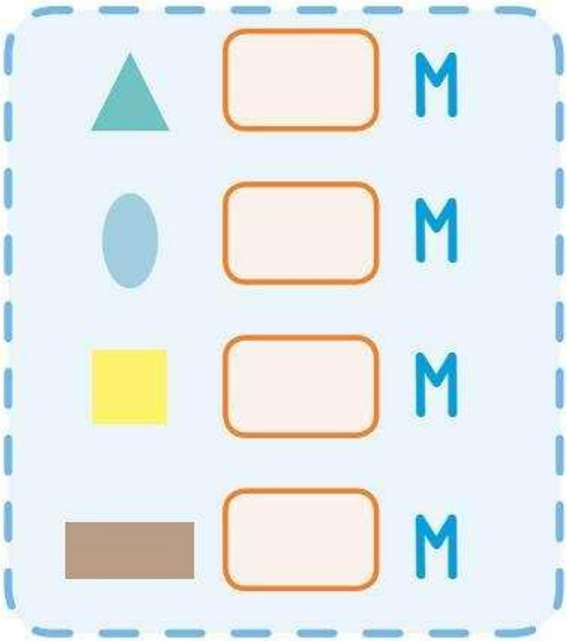

Observo y escribo si el elemento pertenece ($\in$) o no pertenece ($\notin$) al conjunto.

SUMAR

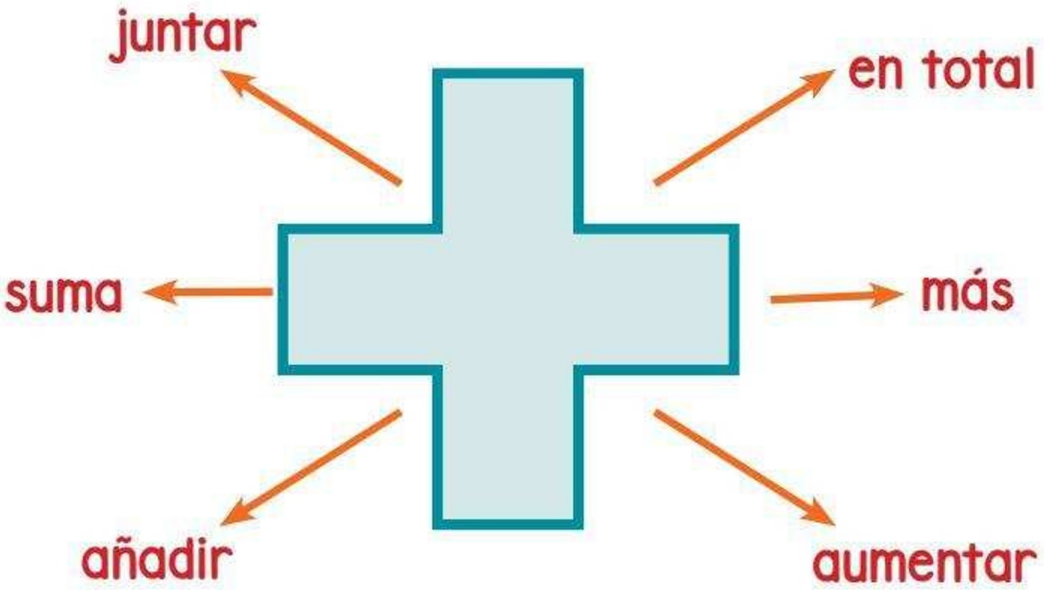

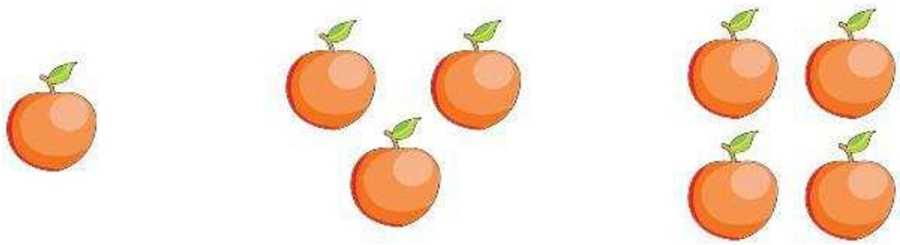

¿Qué aspecto tiene?

1 3 4

Nos divertimos con las sumas

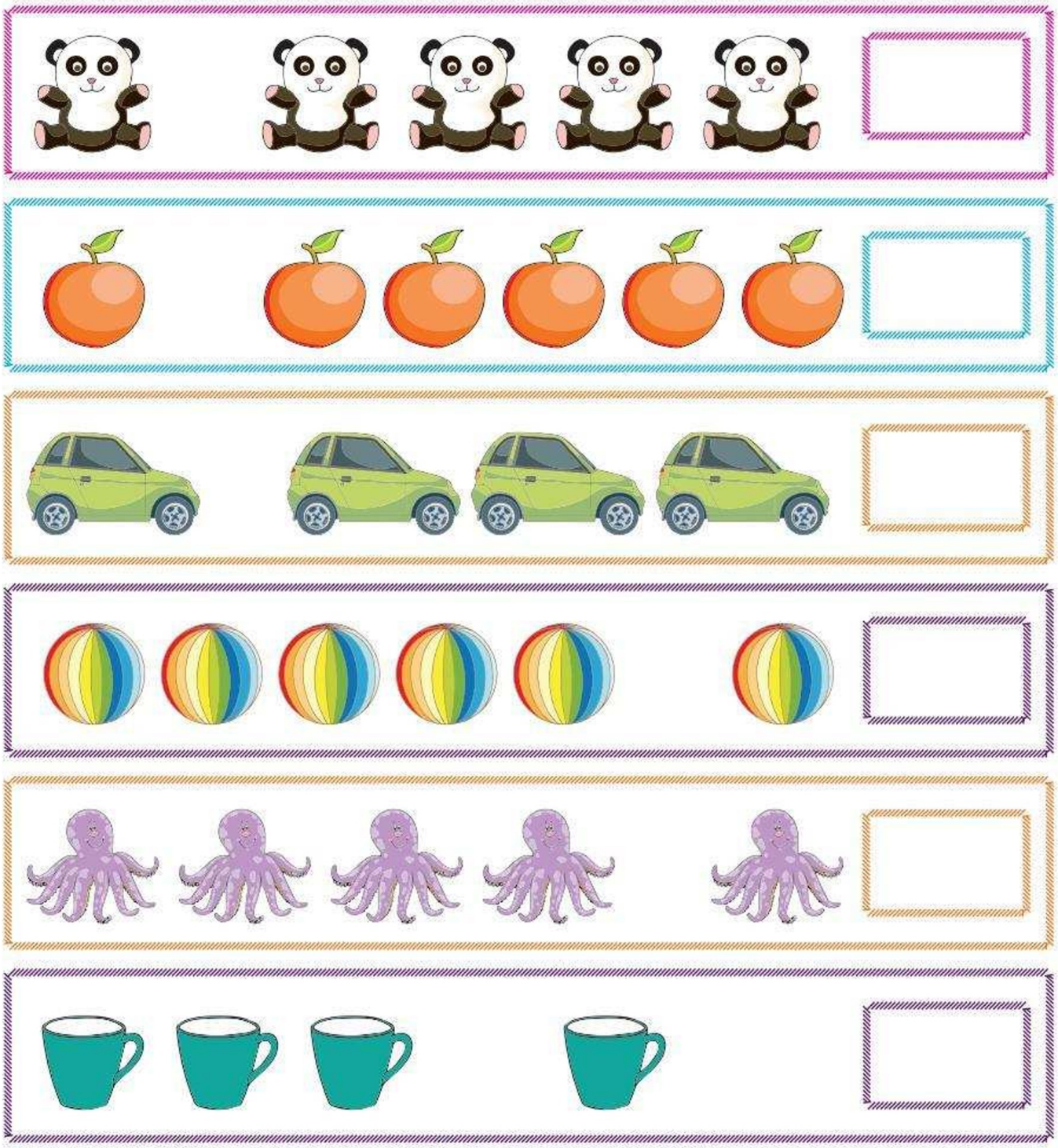

Cuenta y suma.

Realiza las sumas y colorea según el código

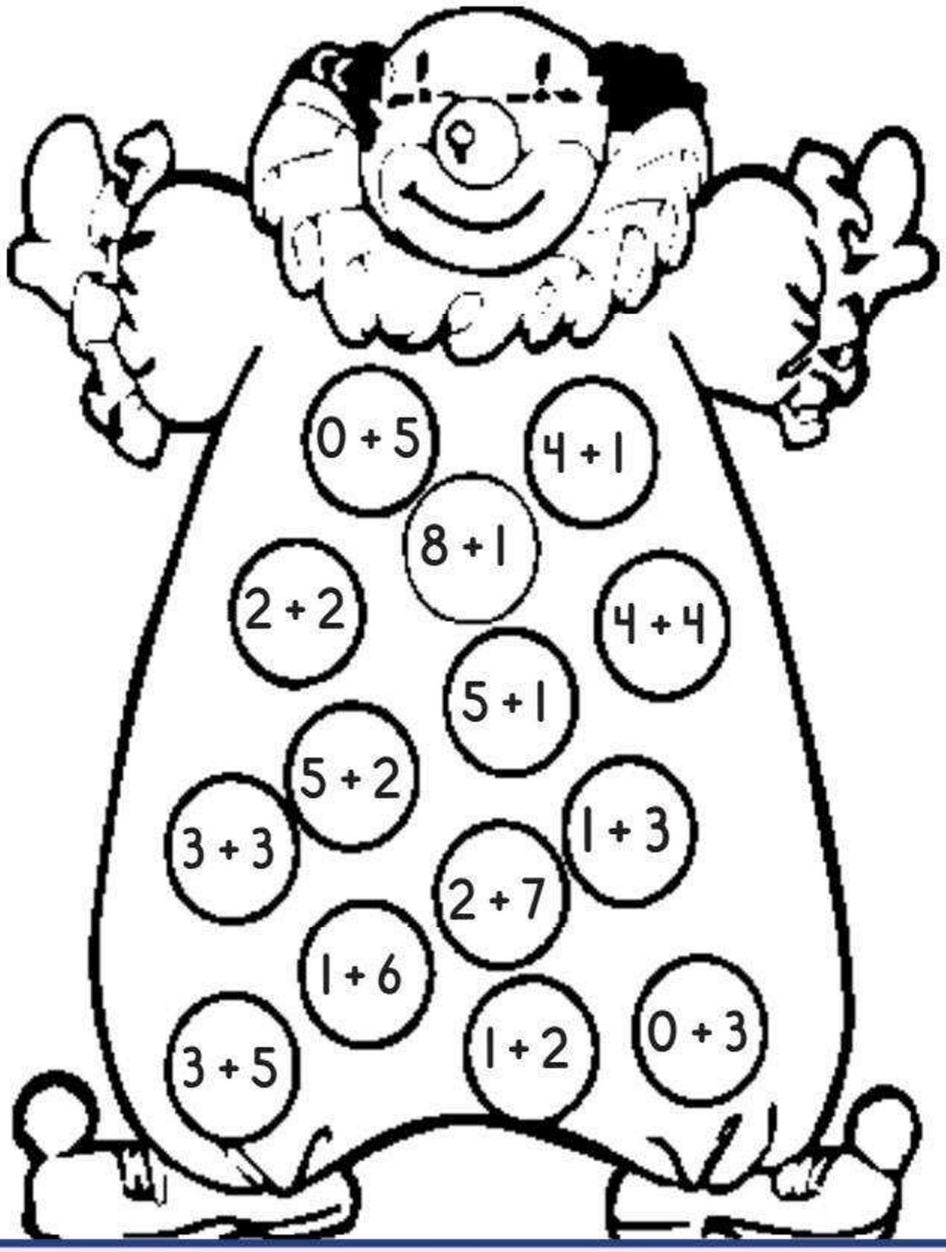

ROJO	AMARILLO	AZUL	VERDE	MA-	LILA	GRIS
3	4	5	6	7	8	9

A Sumar

1 +	2 +	1 +
1	3	3
4 +	2 +	3 +
2	2	4
2 +	5 +	7 +
2	1	2

¿Qué hora es?

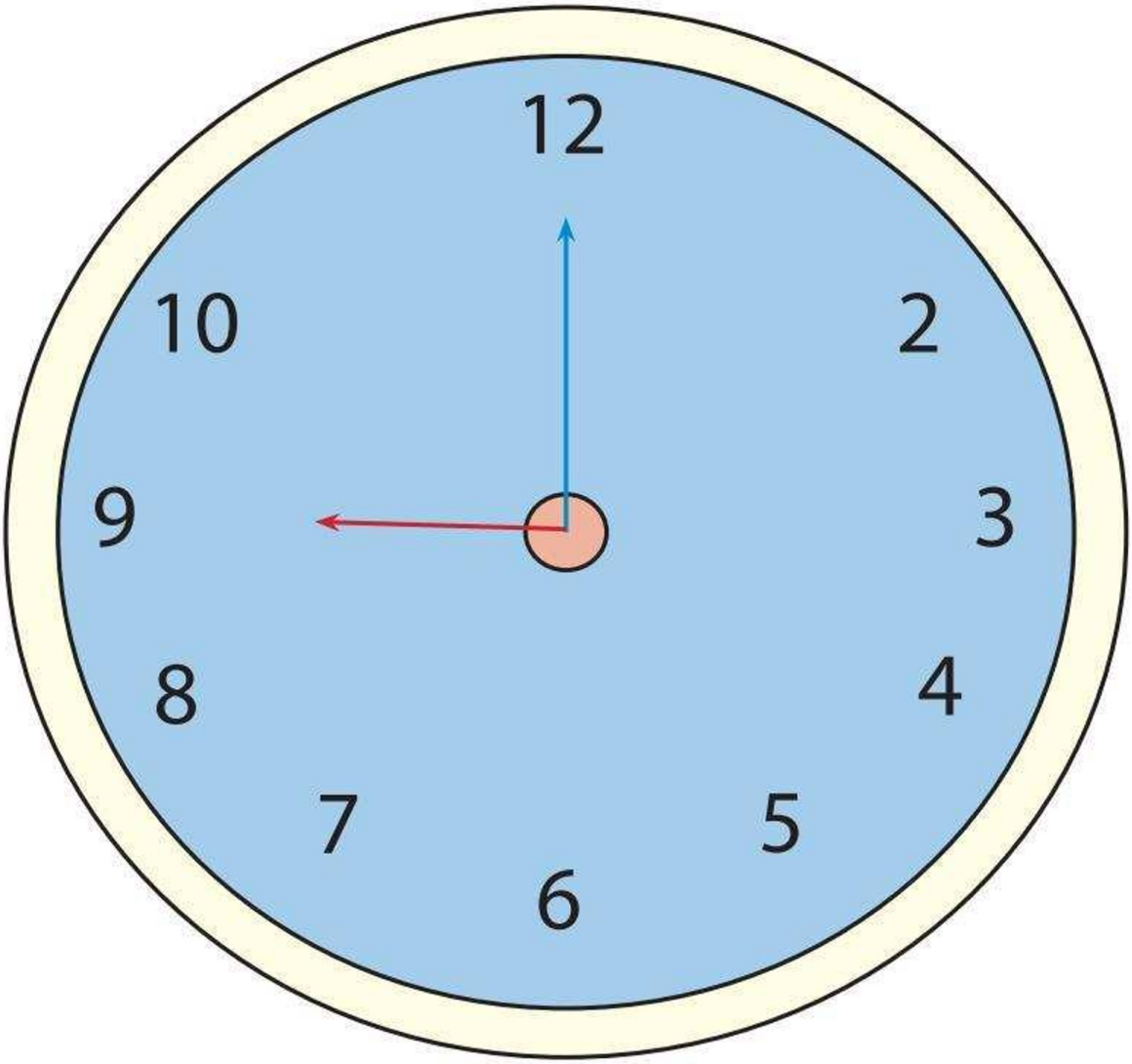

Embolilla alrededor del reloj.

9 : 00

¿Sabes que hora es?

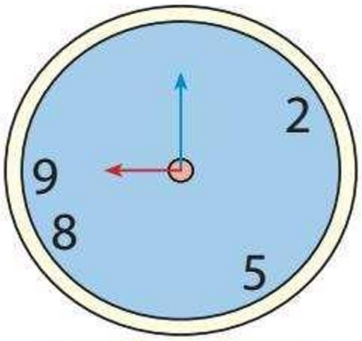

:

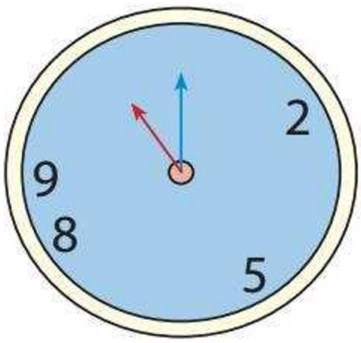

:

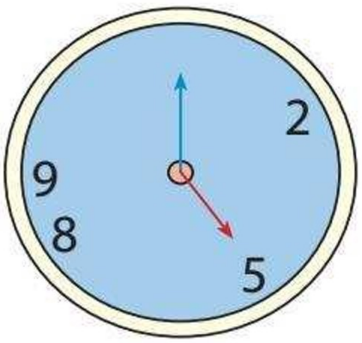

:

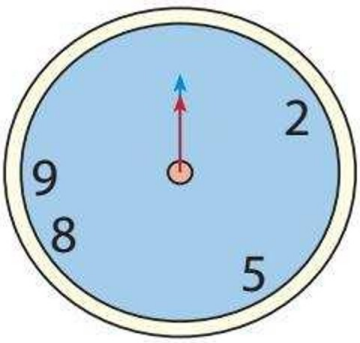

:

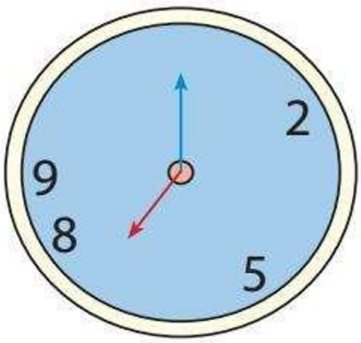

:

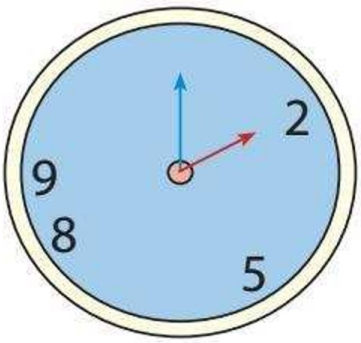

:

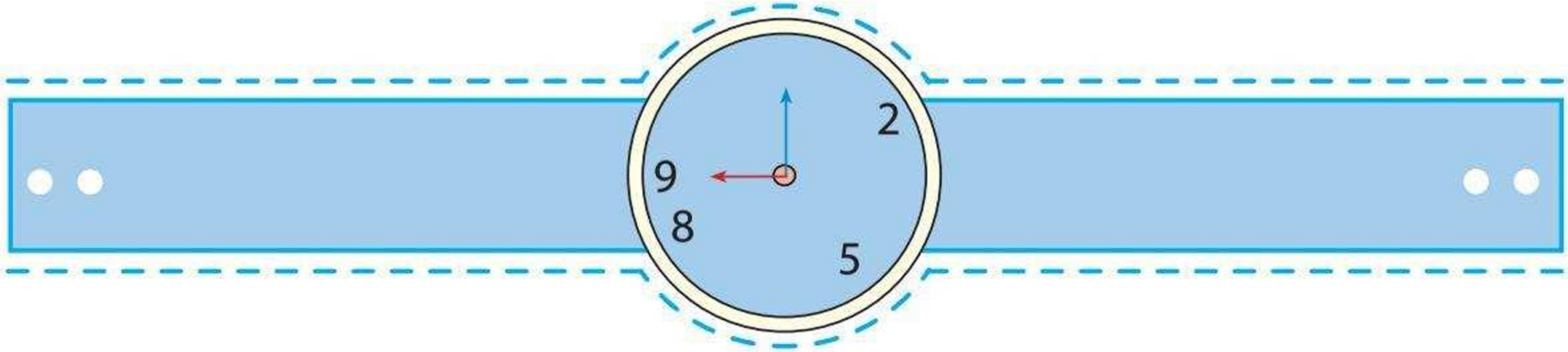

Recorta el reloj, para luego ponertelo.

Cuadro de doble entrada

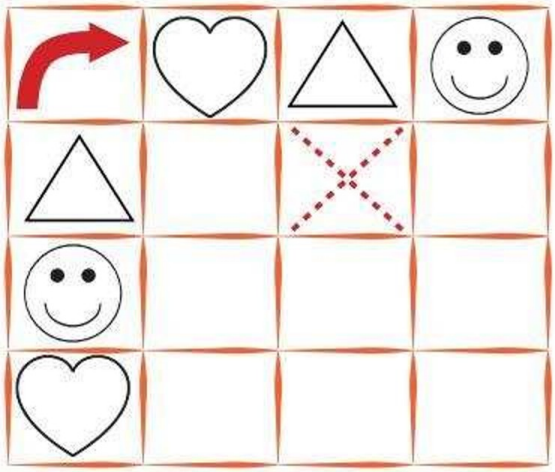

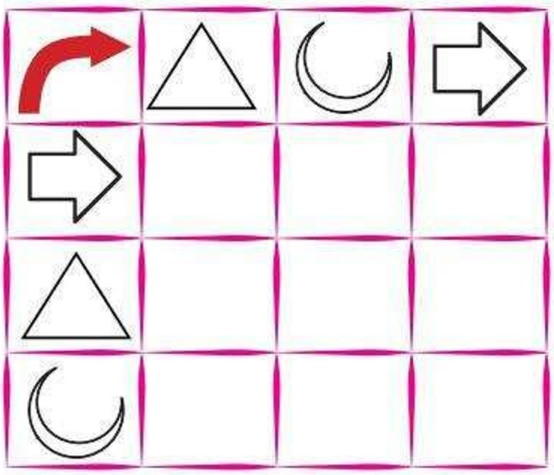

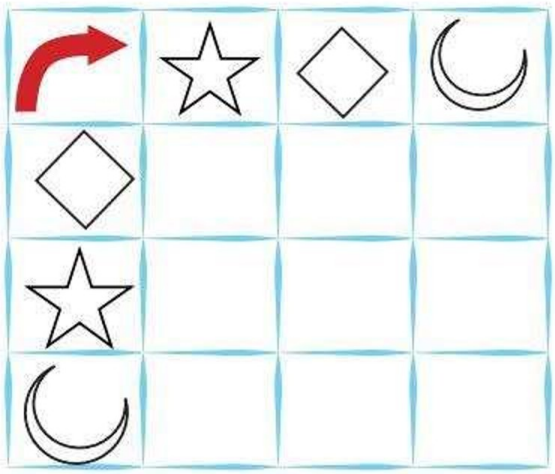

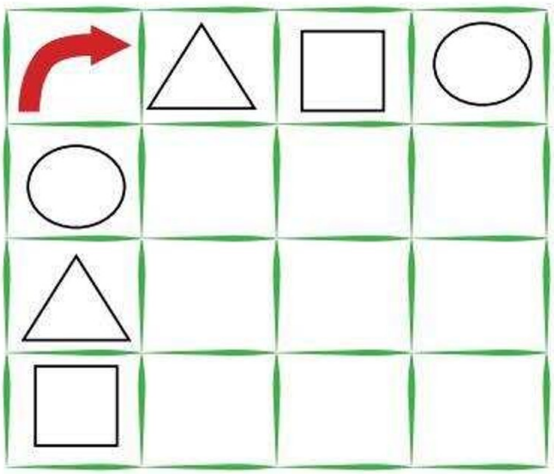

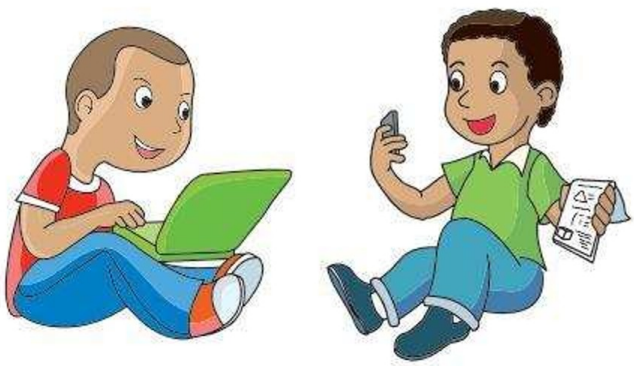

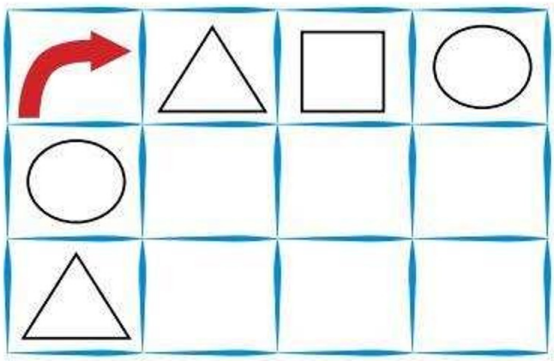

En el recuadro marca el espacio que coincidan las figuras.

Cuadro de doble entrada

Completa las siguientes tablas:

+	3
2	5
5	
6	

+	7
2	
8	
6	

+	1
2	
4	

+	6
2	
4	

+	5
2	

+	2
2	
5	

+	4
0	
2	
4	
5	

+	3
2	
6	

Cuadro de doble entrada

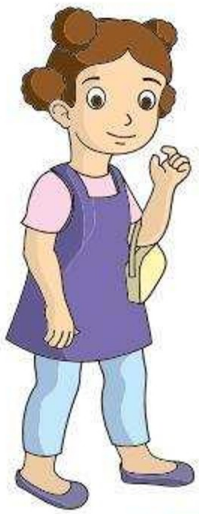

Realiza las sumas y completa en el casillero correspondiente.

	2	
3		
2		

			5
2			

	2
5	

	6

	2		
5			
2			

2	

	2
5	

2	
8	

3			
6			

Ancho, angosto

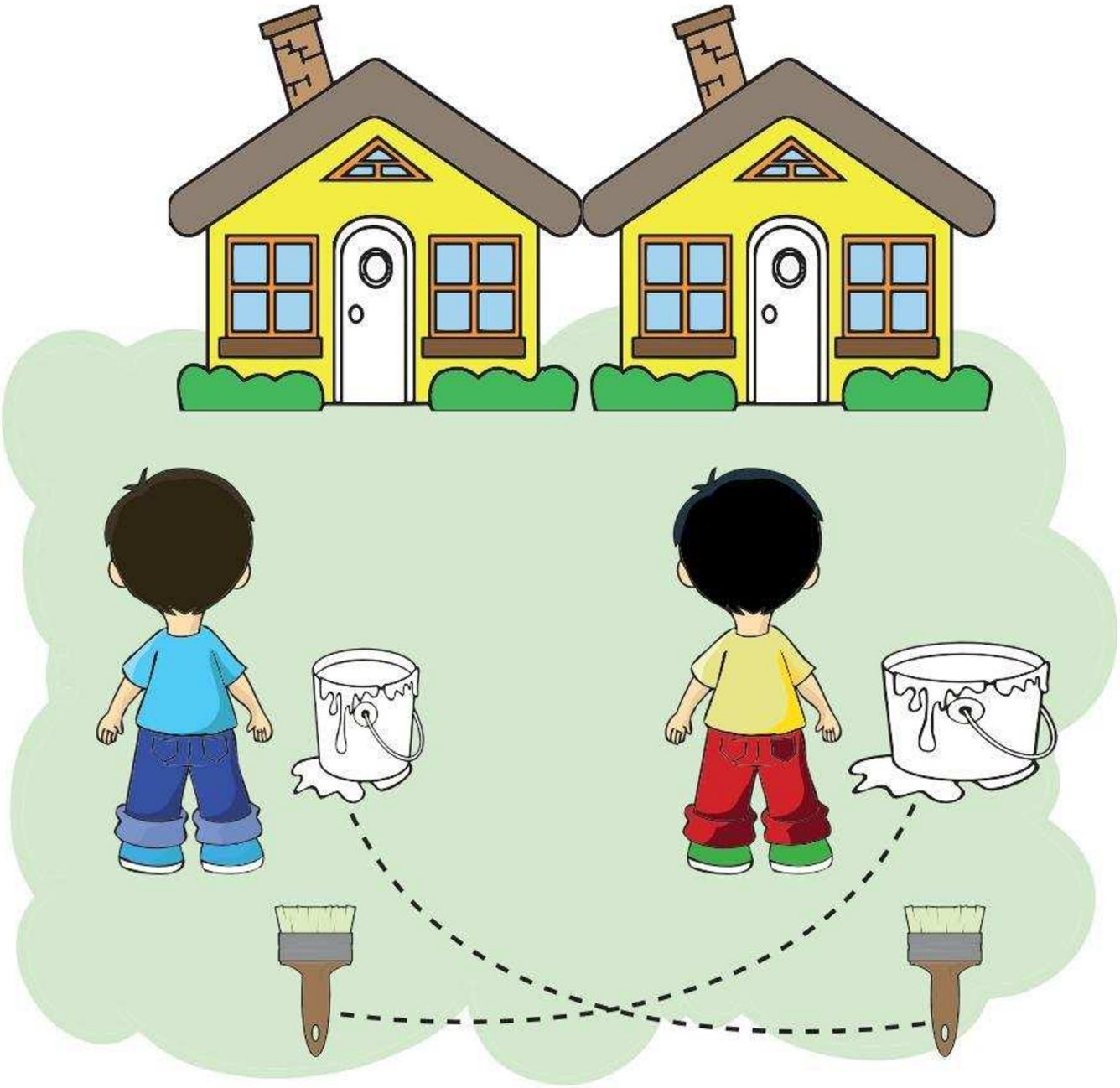

- Colorea el balde que es ancho de color amarillo y el que es angosto de color anaranjado.
- Une los baldes con las brochas correspondientes (ancho/angosto).
- Colorea la puerta angosta de color anaranjado y la ancha de color amarillo.

Secuencia numérica

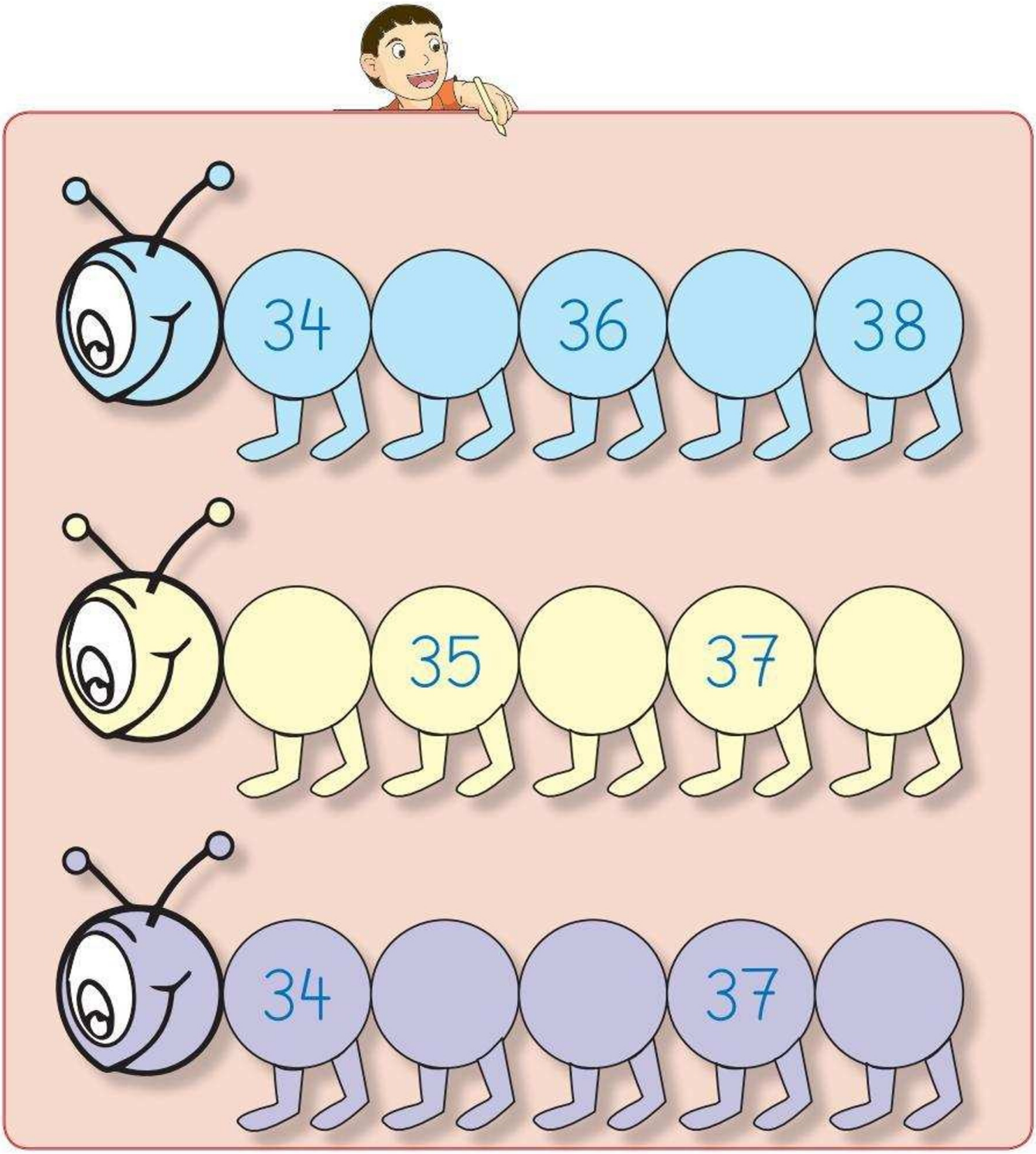

Completa:

Secuencia numérica en forma descendente

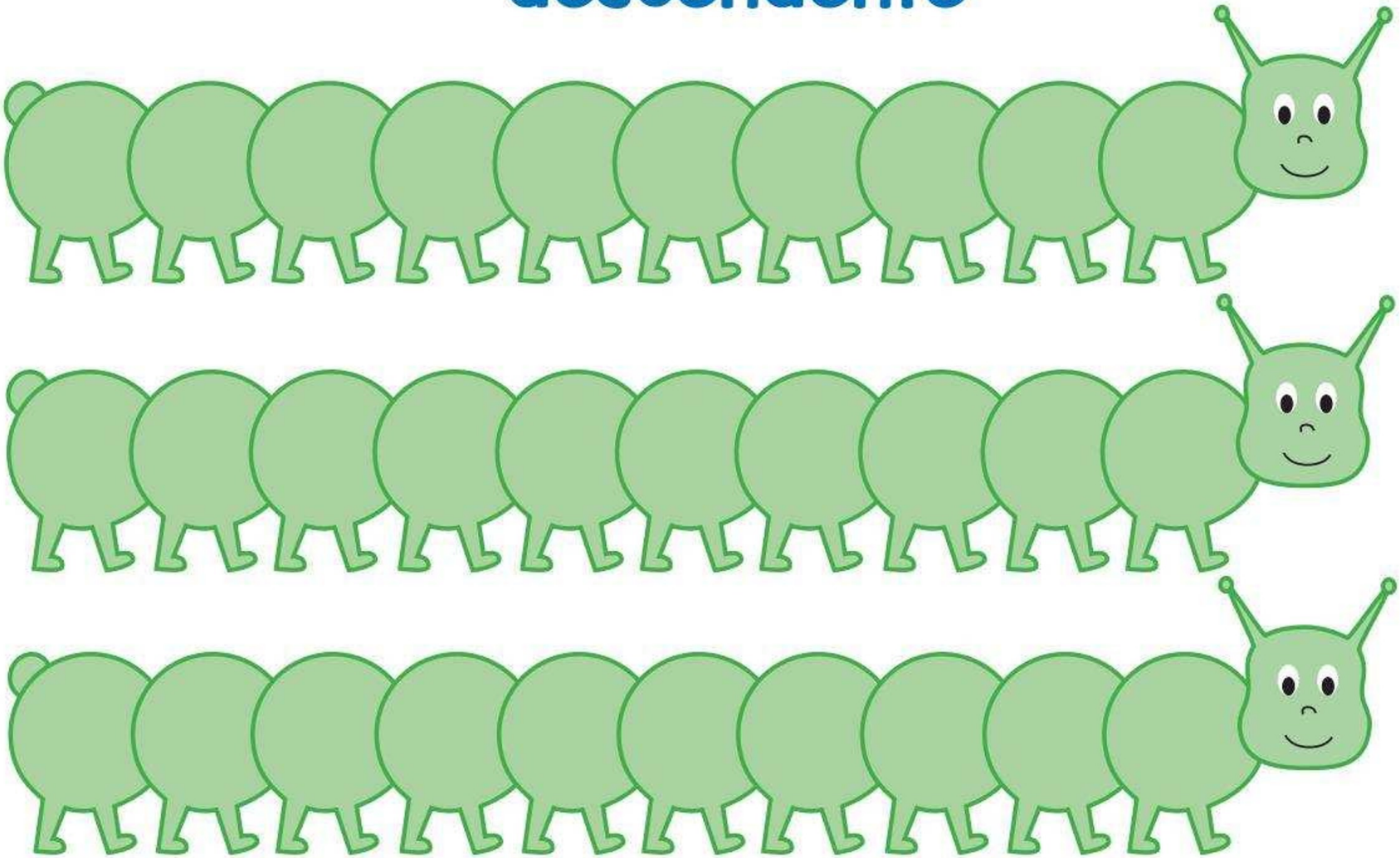

completa.

Medición

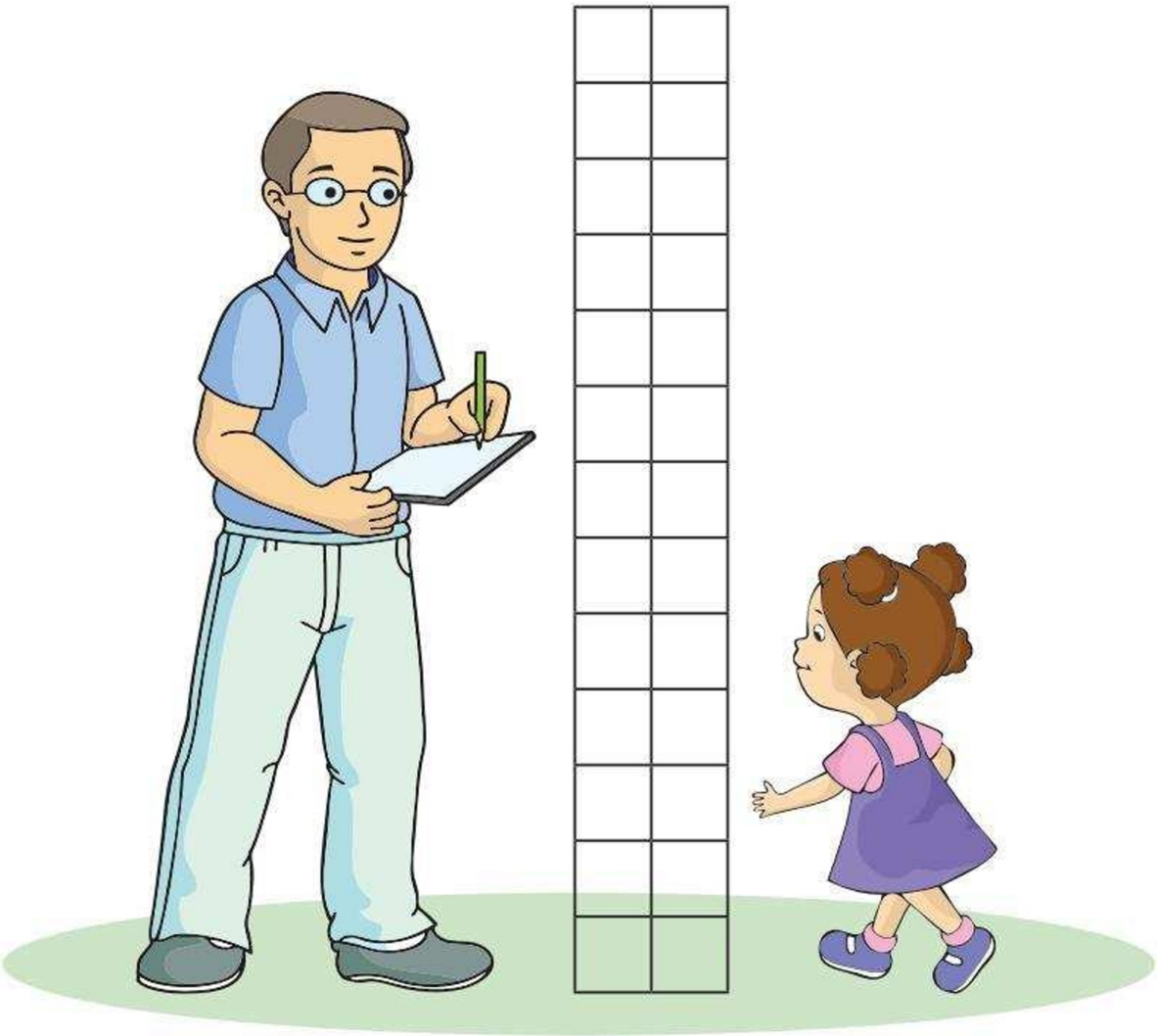

¿Cuántos ☐ mide el 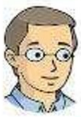 ?

¿Cuántos ☐ mide la 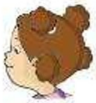 ?

- Colorea los cuadrados según la altura del papá y de la niña.
- Cuenta los cuadrados y escribe las respuestas.

Series en forma ascendente y descendente

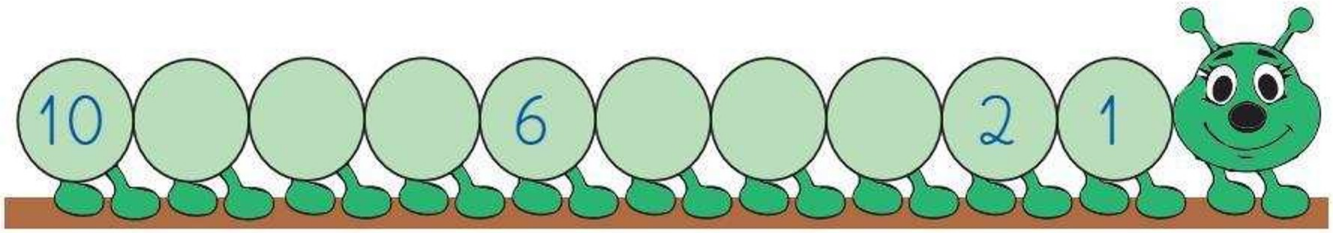

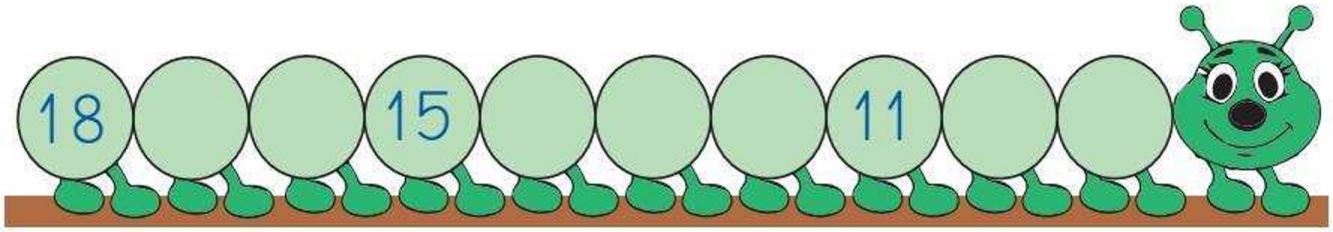

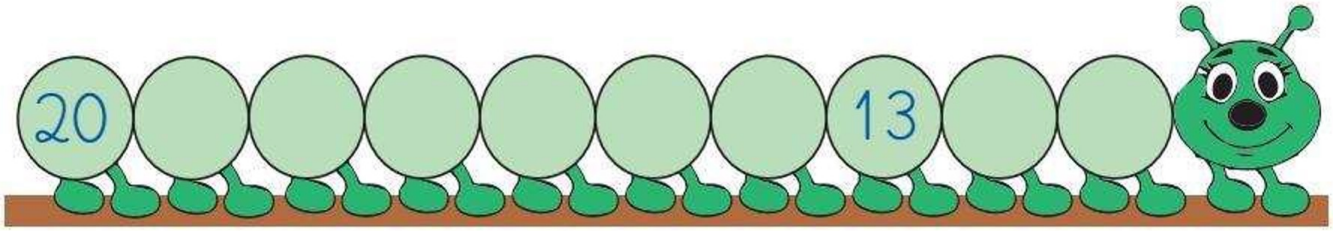

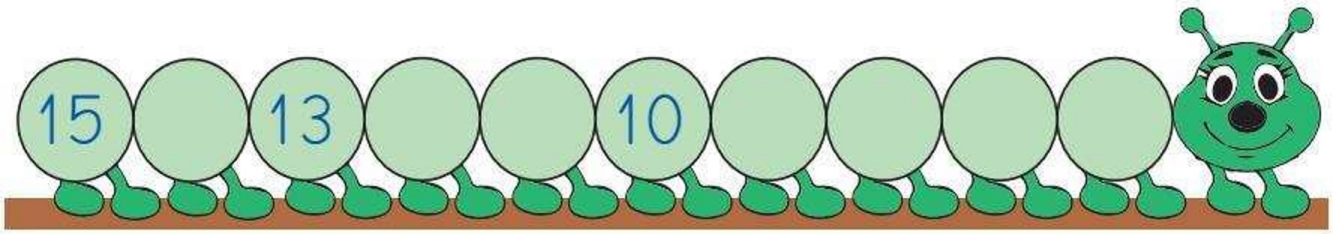

Completa la serie descendente.

Somos la familia del 50

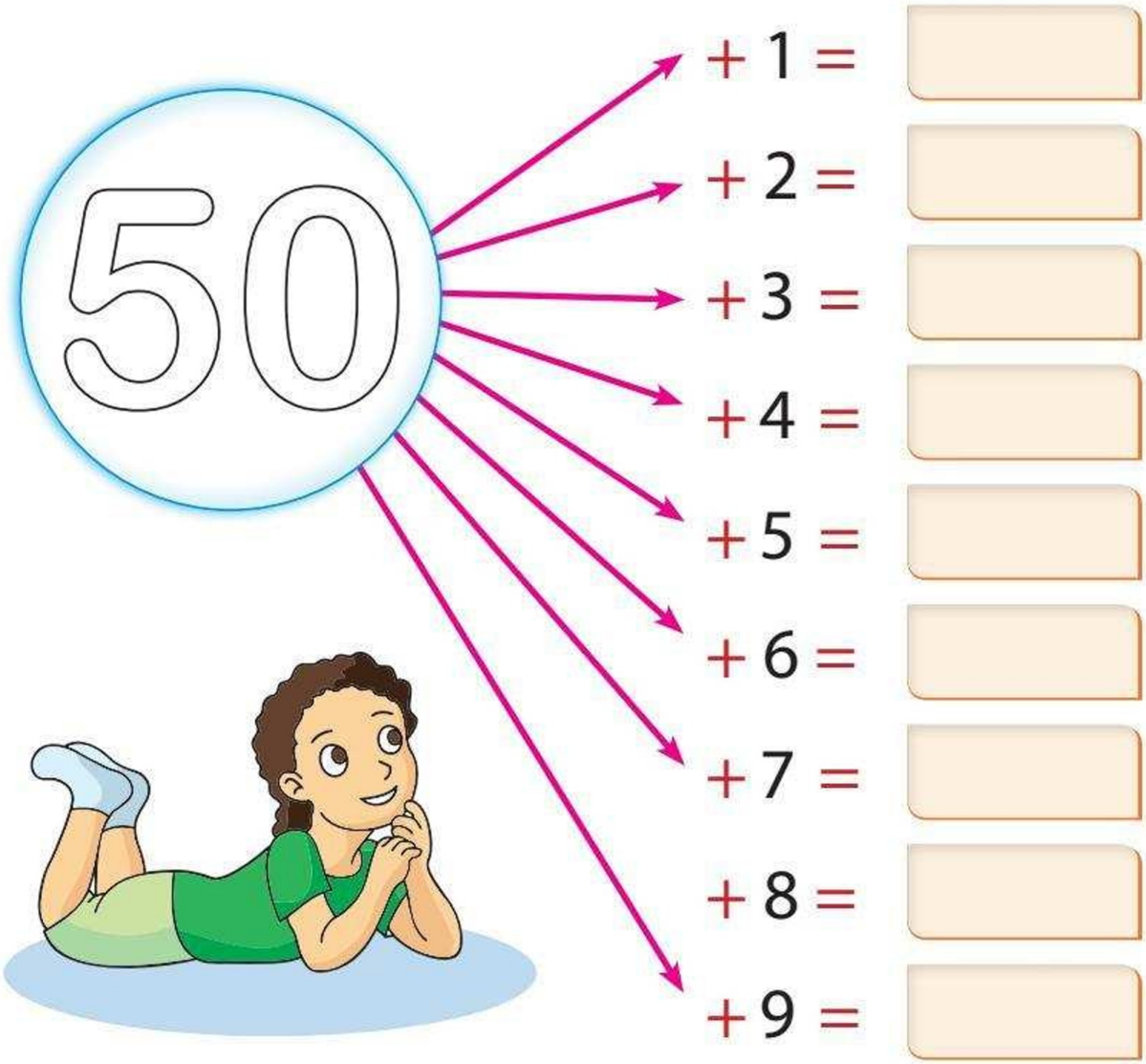

Completa.

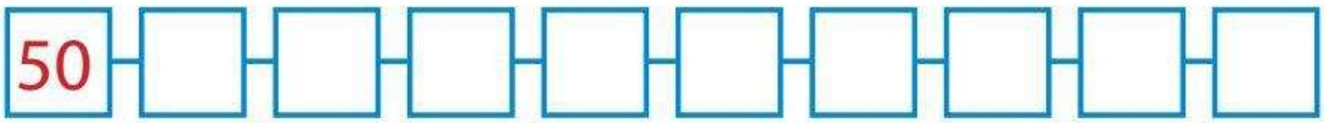

Manualidades Educativas

BANCO DE MATERIALES GRATIS

INGRESAR A NUESTRA WEB:

www.manualidadeseducativas.com

ME Manualidades Educativas

https://www.facebook.com/MEmanualidadeseducativas

Material Educativo

https://www.facebook.com/MEmaterialeducativope